Get SSC MTS Study Notes at : https://sscportal.in/notes

Multi Tasking Non Technical Staff and Havaldar CBIC and CBN Examination 2024

Roll Number	
Candidate Name	
Venue Name	iON Digital Zone iDZ Tirunelveli
Exam Date	30/09/2024
Exam Time	9:00 AM - 11:00 AM
Subject	MTS Non Tech Havaldar CBIC and CBN Examination 2024

Section : **Numerical and Mathematical Ability**

Q.1 Atul sold two sacks of rice for ₹19,200 each. On one, he gained 20% and on the other, he lost 20%. Find his gain or loss percentage in the whole transaction.

Ans
✗ 1. 7% profit
✗ 2. 8% profit
✗ 3. 5% loss
✓ 4. 4% loss

Question Type : **MCQ**
Question ID : **630680108523**
Option 1 ID : **630680421053**
Option 2 ID : **630680421055**
Option 3 ID : **630680421052**
Option 4 ID : **630680421054**
Status : **Answered**
Chosen Option : **4**

Q.2 Riya offers 12% discount on all her goods and offers an additional discount of 6% to those customers who pay in cash. How much will a customer have to pay for a fan marked for ₹2,400 if he pays in cash?

Ans
✗ 1. ₹2,300.50
✗ 2. ₹2,122.50
✓ 3. ₹1,985.28
✗ 4. ₹1,900

Question Type : **MCQ**
Question ID : **630680131128**
Option 1 ID : **630680507782**
Option 2 ID : **630680507783**
Option 3 ID : **630680507784**
Option 4 ID : **630680507785**
Status : **Answered**
Chosen Option : **3**

FREE! Download SSC CGL, CHSL E-BOOKS CLICK HERE

Q.3 Rice worth₹43/kg and₹67/kg are mixed with a third variety in the ratio 2 : 1 : 5. If the mixture is worth₹96/kg, the price (in ₹

Get SSC MTS Study Notes at : https://sscportal.in/notes

Q.5

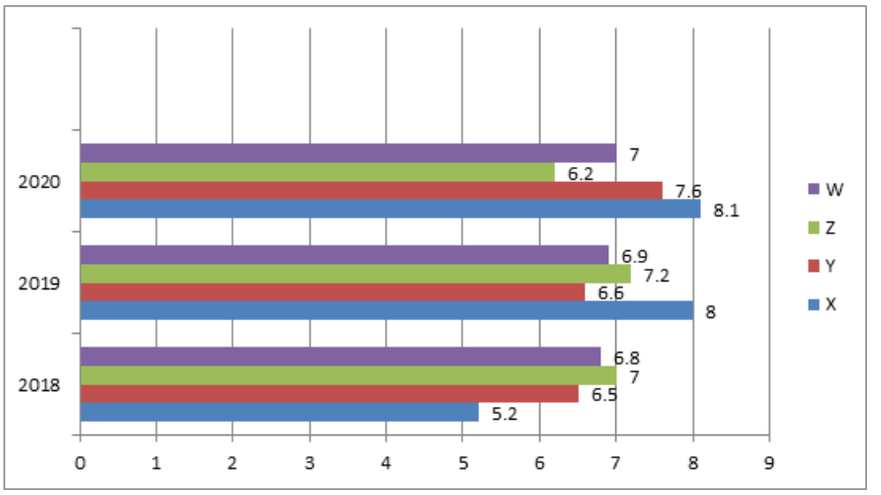

The following bar graph shows the production of cement (in 10,000 tones) by 4 companies X, Y, Z and W during the period 2018 - 2020. Study the bar graph carefully and answer the question.
Which company has the maximum average production over the course of 3 years?

Ans
✔ 1. X
✘ 2. W
✘ 3. Z
✘ 4. Y

Question Type : **MCQ**
Question ID : **630680430674**
Option 1 ID : **6306801680722**
Option 2 ID : **6306801680721**
Option 3 ID : **6306801680720**
Option 4 ID : **6306801680719**
Status : **Answered**
Chosen Option : **1**

Q.6 **In a 100-marks test, the average of marks scored by 50 students was found to be 65. Later on, it was discovered that a score of 88 was misread as 68. Find the correct average.**

Ans
✘ 1. 65.60
✔ 2. 65.40
✘ 3. 65.70
✘ 4. 65.50

Question Type : **MCQ**
Question ID : **630680447418**
Option 1 ID : **6306801746927**
Option 2 ID : **6306801746925**
Option 3 ID : **6306801746928**
Option 4 ID : **6306801746926**
Status : **Answered**
Chosen Option : **2**

FREE! Download SSC CGL, CHSL E-BOOKS CLICK HERE

Get SSC MTS Study Notes at : https://sscportal.in/notes

Q.7 **A thief saw a policeman, and he started running at a speed of 18 m/s. After 12 seconds, the policeman starts running behind the thief at a certain speed. If the policeman covered 864 meters distance to reach the thief, then the speed (in m/s) of the policeman is:**

Ans
✗ 1. 15
✗ 2. 30
✓ 3. 24
✗ 4. 28

Question Type : **MCQ**
Question ID : **630680227098**
Option 1 ID : **630680881083**
Option 2 ID : **630680881086**
Option 3 ID : **630680881084**
Option 4 ID : **630680881085**
Status : **Answered**
Chosen Option : **3**

Q.8 **Three numbers are in the ratio of 6:7:3 and their LCM is 3654.Their HCF is:**

Ans
✗ 1. 27
✓ 2. 87
✗ 3. 29
✗ 4. 28

Question Type : **MCQ**
Question ID : **630680108517**
Option 1 ID : **630680421030**
Option 2 ID : **630680421029**
Option 3 ID : **630680421031**
Option 4 ID : **630680421028**
Status : **Answered**
Chosen Option : **3**

Q.9 **Two trains, 148 m and 152 m long, are running towards each other on parallel lines at 62 km/h and 46km/h, respectively. In what time will they be clear of each other from the moment they meet?**

Ans
✓ 1. 10 sec
✗ 2. 5 sec
✗ 3. 15 sec
✗ 4. 20 sec

Question Type : **MCQ**
Question ID : **630680102067**
Option 1 ID : **630680396625**
Option 2 ID : **630680396624**
Option 3 ID : **630680396626**
Option 4 ID : **630680396627**
Status : **Answered**
Chosen Option : **1**

FREE! Download SSC CGL, CHSL E-BOOKS CLICK HERE

Get SSC MTS Study Notes at : https://sscportal.in/notes

Q.10 The area of an equilateral triangle is $\frac{\sqrt{5043}}{4}$ $sq.cm.$ The side of the equilateral triangle is:

Ans

✗ 1. $\sqrt{29}$ cm

✓ 2. $\sqrt{41}$ cm

✗ 3. $\sqrt{23}$ cm

✗ 4. $\sqrt{47}$ cm

Question Type : **MCQ**
Question ID : **630680104052**
Option 1 ID : **630680404425**
Option 2 ID : **630680404426**
Option 3 ID : **630680404424**
Option 4 ID : **630680404423**
Status : **Answered**
Chosen Option : **2**

Q.11 Find the simple interest (in ₹) on ₹3500 as a sum borrowed at 7% per year rate of interest for 6 years.

Ans

✗ 1. 1410

✓ 2. 1470

✗ 3. 1510

✗ 4. 1430

Question Type : **MCQ**
Question ID : **630680591982**
Option 1 ID : **6306802316397**
Option 2 ID : **6306802316395**
Option 3 ID : **6306802316396**
Option 4 ID : **6306802316398**
Status : **Answered**
Chosen Option : **2**

FREE! Download SSC CGL, CHSL E-BOOKS CLICK HERE

Get SSC MTS Study Notes at : https://sscportal.in/notes

Q.12 Study the given table and answer the question that follows.
The given table shows the number of new employees added to different categories of employees in a company for four years and the number of employees from these categories who left the company every year.

Year	Managers		Technicians		Accountants	
	New	Left	New	Left	New	Left
2001	280	120	260	50	200	100
2002	300	92	340	160	228	95
2003	310	150	450	200	254	125
2004	420	120	480	180	260	120

During the period between 2001 and 2004, the total number of Technicians who left the Company is what percentage (rounded off to the nearest integer) of the total number of Technicians who joined the Company?

Ans
✗ 1. 35%
✗ 2. 24%
✗ 3. 29%
✓ 4. 39%

Question Type : **MCQ**
Question ID : **630680523749**
Option 1 ID : **6306802047147**
Option 2 ID : **6306802047149**
Option 3 ID : **6306802047150**
Option 4 ID : **6306802047148**
Status : **Answered**
Chosen Option : **4**

Q.13 In a college, 20% of the number of boys are equal to the three-fourth of the number of girls. What is the ratio of boys and girls in that college ?

Ans
✗ 1. 5 : 3
✗ 2. 13 : 4
✗ 3. 7 : 6
✓ 4. 15 : 4

Question Type : **MCQ**
Question ID : **630680464536**
Option 1 ID : **6306801814179**
Option 2 ID : **6306801814180**
Option 3 ID : **6306801814181**
Option 4 ID : **6306801814182**
Status : **Answered**
Chosen Option : **4**

Q.14 The ratio of the present age of A and B is 3 : 1. Five years ago, the ratio of their ages was 5 : 1. The age of A (in years) after eight years will be:

Ans
✗ 1. 22
✓ 2. 38
✗ 3. 30
✗ 4. 40

Question Type : **MCQ**
Question ID : **630680493801**
Option 1 ID : **6306801928933**
Option 2 ID : **6306801928936**
Option 3 ID : **6306801928935**
Option 4 ID : **6306801928934**
Status : **Answered**
Chosen Option : **2**

FREE! Download SSC CGL, CHSL E-BOOKS CLICK HERE

Get SSC MTS Study Notes at : https://sscportal.in/notes

Q.15 **The average monthly expenditure of a family was ₹8,600 during the first three months, ₹9,750 during the next four months and ₹9,920 during the last five months of a year. If the total savings during the year was ₹65,300, the average monthly income (in ₹) of the family was:**

Ans
✗ 1. 14,597
✗ 2. 15,794
✗ 3. 15,479
✓ 4. 14,975

Question Type : **MCQ**
Question ID : **630680468478**
Option 1 ID : **6306801829711**
Option 2 ID : **6306801829713**
Option 3 ID : **6306801829712**
Option 4 ID : **6306801829710**
Status : **Answered**
Chosen Option : **4**

Q.16 **A sum invested at 5% simple interest per annum grows to ₹806 in 6 years. If the amount remains the same, how much will it grow at a 12% simple interest rate in 5 years?**

Ans
✗ 1. ₹1,120
✓ 2. ₹992
✗ 3. ₹1,000
✗ 4. ₹985

Question Type : **MCQ**
Question ID : **630680401360**
Option 1 ID : **6306801565244**
Option 2 ID : **6306801565241**
Option 3 ID : **6306801565243**
Option 4 ID : **6306801565242**
Status : **Answered**
Chosen Option : **3**

Q.17 **Find the simple interest (in ₹) on ₹3000 as a sum borrowed at 7% per year rate of interest for 5 years.**

Ans
✗ 1. 1090
✗ 2. 1010
✗ 3. 990
✓ 4. 1050

Question Type : **MCQ**
Question ID : **630680591946**
Option 1 ID : **6306802316252**
Option 2 ID : **6306802316254**
Option 3 ID : **6306802316253**
Option 4 ID : **6306802316251**
Status : **Answered**
Chosen Option : **4**

FREE! Download SSC CGL, CHSL E-BOOKS CLICK HERE

Get SSC MTS Study Notes at : https://sscportal.in/notes

Q.18 **The average monthly income of A and B is ₹3,590. The average monthly income of B and C is ₹4,250. The average monthly income of A and C is ₹6,500. What is the monthly income of C?**

Ans
✗ 1. ₹7,545
✗ 2. ₹6,984
✗ 3. ₹8,190
✓ 4. ₹7,160

Question Type : **MCQ**
Question ID : **630680488636**
Option 1 ID : **6306801908566**
Option 2 ID : **6306801908564**
Option 3 ID : **6306801908563**
Option 4 ID : **6306801908565**
Status : **Answered**
Chosen Option : **4**

Q.19 **A man sells an article at a certain price and suffers a loss of 20%. If he sells the article at ₹100 more, he gets a profit of 30%. Find the cost price of the article (in ₹).**

Ans
✓ 1. 200
✗ 2. 400
✗ 3. 300
✗ 4. 250

Question Type : **MCQ**
Question ID : **630680107392**
Option 1 ID : **630680416935**
Option 2 ID : **630680416932**
Option 3 ID : **630680416934**
Option 4 ID : **630680416933**
Status : **Answered**
Chosen Option : **1**

Q.20 The area of a regular hexagon is $2048\sqrt{3}$ cm^2. What is the length (in cm) of each side of the hexagon?

Ans
✓ 1. $\frac{64\sqrt{3}}{3}$
✗ 2. $\frac{32\sqrt{3}}{3}$
✗ 3. $64\sqrt{3}$
✗ 4. $32\sqrt{3}$

Question Type : **MCQ**
Question ID : **630680381298**
Option 1 ID : **6306801486143**
Option 2 ID : **6306801486146**
Option 3 ID : **6306801486144**
Option 4 ID : **6306801486145**
Status : **Answered**
Chosen Option : **1**

Section : **Reasoning Ability and Problem Solving**

FREE! Download SSC CGL, CHSL E-BOOKS CLICK HERE

Get SSC MTS Study Notes at : https://sscportal.in/notes

Q.1 **What should come in place of ? in the given series based on the English alphabetical order?**

ACE ,FHJ, KMO, PRT , ?

Ans
✗ 1. BCD
✗ 2. NOP
✗ 3. GJK
✓ 4. UWY

Question Type : **MCQ**
Question ID : **630680399428**
Option 1 ID : **6306801557623**
Option 2 ID : **6306801557625**
Option 3 ID : **6306801557624**
Option 4 ID : **6306801557626**
Status : **Answered**
Chosen Option : **4**

Q.2 **Seven people A, B, C, D, E, F and G are sitting around a circular table, facing the center (but not necessarily in the same order). C is sitting to the immediate right of E. D is sitting third to the left of C. A is the immediate neighbour of B and C. F is not the immediate neighbour of E.**

What is the position of G with respect to A?

Ans
✗ 1. To the immediate left
✗ 2. Second to the left
✗ 3. Second to the right
✓ 4. Third to the left

Question Type : **MCQ**
Question ID : **630680379511**
Option 1 ID : **6306801479088**
Option 2 ID : **6306801479089**
Option 3 ID : **6306801479087**
Option 4 ID : **6306801479090**
Status : **Answered**
Chosen Option : **4**

Q.3 **Seven people A, B, C, D, E, F and G are sitting around a circular table, facing the centre (but not necessarily in the same order). A is sitting second to the right of E. Only one person is sitting between D and A. B is sitting third to the right of G. F is an immediate neighbour of B. How many people are sitting between D and E when counted from the left of E?**

Ans
✗ 1. One
✓ 2. Two
✗ 3. Four
✗ 4. Three

Question Type : **MCQ**
Question ID : **630680382731**
Option 1 ID : **6306801491839**
Option 2 ID : **6306801491840**
Option 3 ID : **6306801491842**
Option 4 ID : **6306801491841**
Status : **Answered**
Chosen Option : **2**

FREE! Download SSC CGL, CHSL E-BOOKS CLICK HERE

Get SSC MTS Study Notes at : https://sscportal.in/notes

Q.4 **Read the given statements and conclusions carefully. Assuming that the information given in the statements is true, even if it appears to be at variance with commonly known facts, decide which of the given conclusions logically follow(s) from the statements.**

Statements:
Some chickens are hens.
No hen is an egg.

Conclusions:
(I) No chicken is an egg.
(II) All hens are chickens.

Ans
✗ 1. Both conclusions I and II follow
✗ 2. Only conclusion II follows
✓ 3. Neither conclusion I nor II follows
✗ 4. Only conclusion I follows

Question Type : **MCQ**
Question ID : **630680815662**
Option 1 ID : **6306803195951**
Option 2 ID : **6306803195950**
Option 3 ID : **6306803195952**
Option 4 ID : **6306803195949**
Status : **Answered**
Chosen Option : **3**

Q.5 **HFLI is related to OMSP in a certain way based on the English alphabetical order. In the same way, KIOL is related to RPVS. To which of the following is MKQN related, following the same logic?**

Ans
✗ 1. RTUX
✗ 2. RTXU
✓ 3. TRXU
✗ 4. TRUX

Question Type : **MCQ**
Question ID : **630680435588**
Option 1 ID : **6306801700288**
Option 2 ID : **6306801700287**
Option 3 ID : **6306801700285**
Option 4 ID : **6306801700286**
Status : **Answered**
Chosen Option : **3**

Q.6 **What should come in place of '?' in the given series?**

-12, +24, -48, +96, ?, +384

Ans
✓ 1. -192
✗ 2. 96
✗ 3. -108
✗ 4. 108

Question Type : **MCQ**
Question ID : **630680799060**
Option 1 ID : **6306803131043**
Option 2 ID : **6306803131042**
Option 3 ID : **6306803131045**
Option 4 ID : **6306803131044**
Status : **Answered**
Chosen Option : **1**

FREE! Download SSC CGL, CHSL E-BOOKS CLICK HERE

Get SSC MTS Study Notes at : https://sscportal.in/notes

Q.7

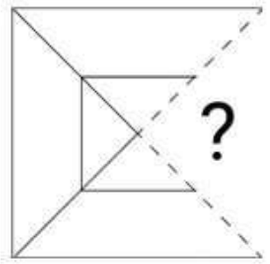

Select the option figure that will replace the question mark (?) in the figure given below to complete the pattern.

Ans

✗ 1.

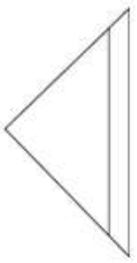

✓ 2.

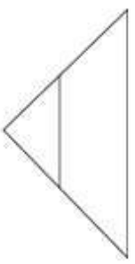

✗ 3.

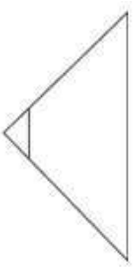

✗ 4.

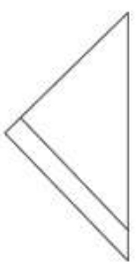

Question Type : **MCQ**
Question ID : **630680524704**
Option 1 ID : **6306802050916**
Option 2 ID : **6306802050917**
Option 3 ID : **6306802050915**
Option 4 ID : **6306802050918**
Status : **Answered**
Chosen Option : **2**

FREE! Download SSC CGL, CHSL E-BOOKS CLICK HERE

Get SSC MTS Study Notes at : https://sscportal.in/notes

Q.8 **In a code language, 'COLONY' is coded as '48' and 'INTERCHANGE' is coded as '88'. How will 'MOUNTAIN' be coded in the same language?**

Ans
✗ 1. 66
✗ 2. 84
✓ 3. 64
✗ 4. 86

Question Type : **MCQ**
Question ID : **630680465225**
Option 1 ID : **6306801816936**
Option 2 ID : **6306801816935**
Option 3 ID : **6306801816938**
Option 4 ID : **6306801816937**
Status : **Answered**
Chosen Option : **3**

Q.9 **Read the given statements and conclusions carefully. Assuming that the information given in the statements is true, even if it appears to be at variance with commonly known facts, decide which of the given conclusion(s) logically follow(s) from the statement(s).**

Statements:
No bus is a car.
No car is a truck.

Conclusions:
(I) No car is a bus.
(II) No truck is a car.

Ans
✓ 1. Both conclusions I and II follow.
✗ 2. Only conclusion I follows.
✗ 3. Neither conclusion I nor II follows.
✗ 4. Only conclusion II follows.

Question Type : **MCQ**
Question ID : **630680832800**
Option 1 ID : **6306803262173**
Option 2 ID : **6306803262174**
Option 3 ID : **6306803262176**
Option 4 ID : **6306803262175**
Status : **Answered**
Chosen Option : **1**

Q.10 **What will come in the place of '?' in the following equation, if '+' and '–' are interchanged and '×' and '÷' are interchanged?**
39 ÷ 3 – 24 + 60 × 12 = ?

Ans
✗ 1. 163
✗ 2. 190
✗ 3. 86
✓ 4. 136

Question Type : **MCQ**
Question ID : **630680388342**
Option 1 ID : **6306801513888**
Option 2 ID : **6306801513889**
Option 3 ID : **6306801513886**
Option 4 ID : **6306801513887**
Status : **Answered**
Chosen Option : **4**

FREE! Download SSC CGL, CHSL E-BOOKS CLICK HERE

Get SSC MTS Study Notes at : https://sscportal.in/notes

Q.11 **In a certain code language, 'WING' is coded as '2618' and 'NEAT' is coded as '3469'. What is the code for 'N' in that language?**

Ans
✗ 1. 1
✗ 2. 3
✓ 3. 6
✗ 4. 8

Question Type : **MCQ**
Question ID : **630680435781**
Option 1 ID : **6306801701038**
Option 2 ID : **6306801701039**
Option 3 ID : **6306801701037**
Option 4 ID : **6306801701040**
Status : **Answered**
Chosen Option : **3**

Q.12 **JM12 is related to EH15 in a certain way. In the same way, QT34 is related to LO37. To which of the following is SV 23 related following the same logic?**

Ans
✗ 1. MP26
✗ 2. NP27
✓ 3. NQ26
✗ 4. MQ27

Question Type : **MCQ**
Question ID : **630680438840**
Option 1 ID : **6306801713172**
Option 2 ID : **6306801713174**
Option 3 ID : **6306801713173**
Option 4 ID : **6306801713175**
Status : **Answered**
Chosen Option : **3**

FREE! Download SSC CGL, CHSL E-BOOKS CLICK HERE

Get SSC MTS Study Notes at : https://sscportal.in/notes

Q.13

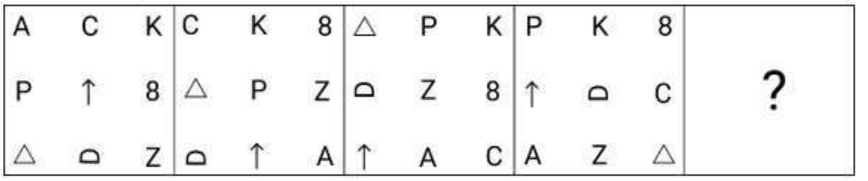

Select the figure from among the given options that can replace the question mark (?) in the following series and complete the pattern.

Ans

✗ 1.
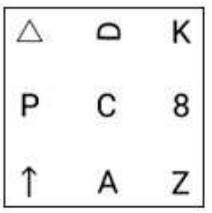

✗ 2.
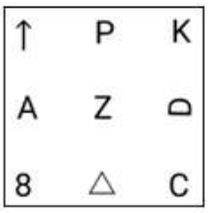

✗ 3.
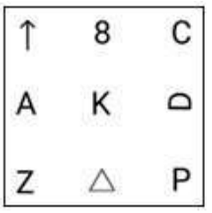

✓ 4.
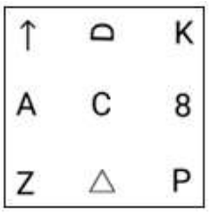

Question Type : **MCQ**
Question ID : **630680441065**
Option 1 ID : **6306801721917**
Option 2 ID : **6306801721914**
Option 3 ID : **6306801721916**
Option 4 ID : **6306801721915**
Status : **Answered**
Chosen Option : **3**

FREE! Download SSC CGL, CHSL E-BOOKS CLICK HERE

Get SSC MTS Study Notes at : https://sscportal.in/notes

Q.14 **7 is related to 30 following a certain logic. Following the same logic, 14 is related to 100. To which of the following is 22 related following the same logic?**

(NOTE: Operations should be performed on the whole numbers, without breaking down the numbers into its constituent digits. E.g. 13 – Operations on 13 such as adding /subtracting /multiplying etc. to 13 can be performed. Breaking down 13 into 1 and 3 and then performing mathematical operations on 1 and 3 is not allowed.)

Ans
✗ 1. 170
✓ 2. 180
✗ 3. 190
✗ 4. 189

Question Type : **MCQ**
Question ID : **630680450187**
Option 1 ID : **6306801757898**
Option 2 ID : **6306801757896**
Option 3 ID : **6306801757897**
Option 4 ID : **6306801757895**
Status : **Answered**
Chosen Option : **3**

Q.15 **In a certain code language, 'I swim fast' is coded as 'cp lk bs' and 'may I go' is coded as 'ap sb lk'. How is 'I' coded in that code language?**

Ans
✗ 1. cp
✓ 2. lk
✗ 3. sb
✗ 4. bs

Question Type : **MCQ**
Question ID : **630680382352**
Option 1 ID : **6306801490325**
Option 2 ID : **6306801490323**
Option 3 ID : **6306801490324**
Option 4 ID : **6306801490326**
Status : **Answered**
Chosen Option : **2**

Q.16 **In a code language, 'CAKE' is written as 'ACIG' and 'GOLD' is written as 'EQJF'. How will 'WIRE' be written in that language?**

Ans
✓ 1. UKPG
✗ 2. GUKP
✗ 3. GPUK
✗ 4. GUPK

Question Type : **MCQ**
Question ID : **630680465371**
Option 1 ID : **6306801817519**
Option 2 ID : **6306801817520**
Option 3 ID : **6306801817522**
Option 4 ID : **6306801817521**
Status : **Answered**
Chosen Option : **1**

FREE! Download SSC CGL, CHSL E-BOOKS CLICK HERE

Get SSC MTS Study Notes at : https://sscportal.in/notes

Q.17 **Select the set in which the numbers are related in the same way as are the numbers of the following sets.**

(NOTE: Operations should be performed on the whole numbers, without breaking down the numbers into their constituent digits. E.g. 13 – Operations on 13 such as adding/subtracting/multiplying etc. to 13, can be performed. Breaking down 13 into 1 and 3 and then performing mathematical operations on 1 and 3 is not allowed.)
(4, 35, 11)
(1, 82, 61)

Ans
✗ 1. (2, 53, 6)
✓ 2. (13, 53, 20)
✗ 3. (8, 33, 15)
✗ 4. (21, 310, 23)

Question Type : **MCQ**
Question ID : **630680404791**
Option 1 ID : **6306801578672**
Option 2 ID : **6306801578673**
Option 3 ID : **6306801578674**
Option 4 ID : **6306801578671**
Status : **Answered**
Chosen Option : **2**

Q.18

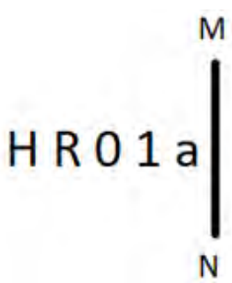

Select the correct mirror image of the given figure when the mirror is placed at MN as shown below.

Ans
✓ 1. 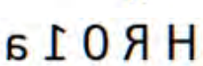
✗ 2. 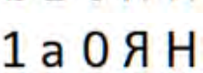
✗ 3. 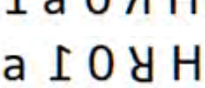
✗ 4. 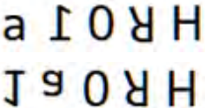

Question Type : **MCQ**
Question ID : **630680525252**
Option 1 ID : **6306802053093**
Option 2 ID : **6306802053094**
Option 3 ID : **6306802053092**
Option 4 ID : **6306802053095**
Status : **Answered**
Chosen Option : **1**

FREE! Download SSC CGL, CHSL E-BOOKS CLICK HERE

Get SSC MTS Study Notes at : https://sscportal.in/notes

Q.19 What will come in place of the question mark (?) in the following equation if '+' and '–' are interchanged and '×' and '÷' are interchanged?

5 ÷ 6 × 3 – 4 + 11 = ?

Ans

✗ 1. 7

✗ 2. 14

✗ 3. 11

✓ 4. 3

Question Type : **MCQ**
Question ID : **630680378862**
Option 1 ID : **6306801476496**
Option 2 ID : **6306801476498**
Option 3 ID : **6306801476497**
Option 4 ID : **6306801476495**
Status : **Answered**
Chosen Option : **4**

FREE! Download SSC CGL, CHSL E-BOOKS CLICK HERE

Get SSC MTS Study Notes at : https://sscportal.in/notes

Q.20

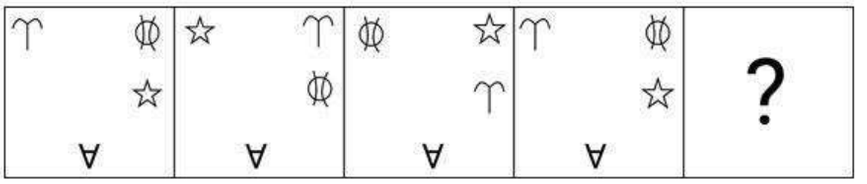

Identify the figure from the given options that when put in place of the question mark (?) will logically complete the series.

Ans

✗ 1.

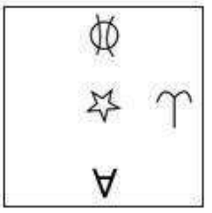

✓ 2.

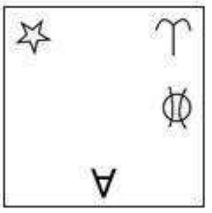

✗ 3.

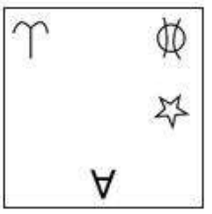

✗ 4.

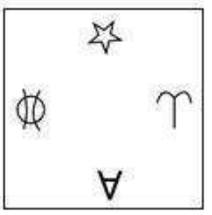

Question Type : **MCQ**
Question ID : **630680287254**
Option 1 ID : **6306801116925**
Option 2 ID : **6306801116924**
Option 3 ID : **6306801116923**
Option 4 ID : **6306801116926**
Status : **Answered**
Chosen Option : **2**

Section : **General Awareness**

FREE! Download SSC CGL, CHSL E-BOOKS CLICK HERE

Get SSC MTS Study Notes at : https://sscportal.in/notes

Q.1 **In which state/union territory is Losar celebrated to mark the start of the new year in that region?**

Ans
- ✗ 1. Kerala
- ✓ 2. Ladakh
- ✗ 3. New Delhi
- ✗ 4. Bihar

Question Type : **MCQ**
Question ID : **630680449780**
Option 1 ID : **6306801756265**
Option 2 ID : **6306801756266**
Option 3 ID : **6306801756264**
Option 4 ID : **6306801756267**
Status : **Answered**
Chosen Option : **2**

Q.2 **Who was the captain of Royal Challengers Bangalore in the Women's Premier League event 2023?**

Ans
- ✗ 1. Harmanpreet Kaur
- ✗ 2. Shafali Verma
- ✗ 3. Deepti Sharma
- ✓ 4. Smriti Mandhana

Question Type : **MCQ**
Question ID : **630680571836**
Option 1 ID : **6306802236247**
Option 2 ID : **6306802236244**
Option 3 ID : **6306802236245**
Option 4 ID : **6306802236246**
Status : **Answered**
Chosen Option : **4**

Q.3 **As of 31st October 2023, the senior-most member (in terms of age) in the 17th Lok Sabha, Shafiqur Rahman Barq represents which political party?**

Ans
- ✓ 1. Samajwadi Party
- ✗ 2. Bharatiya Janata Party
- ✗ 3. Indian National Congress
- ✗ 4. Rashtriya Janata Dal

Question Type : **MCQ**
Question ID : **630680468930**
Option 1 ID : **6306801831489**
Option 2 ID : **6306801831487**
Option 3 ID : **6306801831488**
Option 4 ID : **6306801831490**
Status : **Answered**
Chosen Option : **1**

FREE! Download SSC CGL, CHSL E-BOOKS CLICK HERE

Get SSC MTS Study Notes at : https://sscportal.in/notes

Q.4 With reference to medieval Indian architecture style, what is 'Pietra Dura'?

Ans
✔ 1. Decorating the walls with floral designs made of semi-precious stones
✘ 2. Oil paintings on the walls of Taj Mahal
✘ 3. Fine quality clothes used by the Mughals
✘ 4. Sculpture art of the Mauryan period

Question Type : **MCQ**
Question ID : **630680511909**
Option 1 ID : **6306802000606**
Option 2 ID : **6306802000607**
Option 3 ID : **6306802000609**
Option 4 ID : **6306802000608**
Status : **Answered**
Chosen Option : **1**

Q.5 What is the chemical formula for sodium bicarbonate?

Ans
✘ 1. NaOH
✘ 2. NaCl
✔ 3. $NaHCO_3$
✘ 4. Na_2CO_3

Question Type : **MCQ**
Question ID : **630680411172**
Option 1 ID : **6306801603446**
Option 2 ID : **6306801603445**
Option 3 ID : **6306801603447**
Option 4 ID : **6306801603444**
Status : **Answered**
Chosen Option : **4**

Q.6 How many countries share their land borders with India?

Ans
✘ 1. Nine
✔ 2. Seven
✘ 3. Eight
✘ 4. Six

Question Type : **MCQ**
Question ID : **63068068848**
Option 1 ID : **630680266082**
Option 2 ID : **630680266083**
Option 3 ID : **630680266084**
Option 4 ID : **630680266085**
Status : **Answered**
Chosen Option : **2**

FREE! Download SSC CGL, CHSL E-BOOKS CLICK HERE

Get SSC MTS Study Notes at : https://sscportal.in/notes

Q.7 Which of the following books is written by Dadabhai Naoroji?

Ans
✗ 1. Economics History of India
✓ 2. Poverty and Un-British Rule in India
✗ 3. Poverty and India
✗ 4. Important Chapters of Poverty

Question Type : **MCQ**
Question ID : **630680511600**
Option 1 ID : **6306801999522**
Option 2 ID : **6306801999524**
Option 3 ID : **6306801999523**
Option 4 ID : **6306801999525**
Status : **Answered**
Chosen Option : **2**

Q.8 The chemical compound present in turmeric is:

Ans
✓ 1. curcumin
✗ 2. capsaicin
✗ 3. carotene
✗ 4. tartaric acid

Question Type : **MCQ**
Question ID : **630680270027**
Option 1 ID : **6306801049359**
Option 2 ID : **6306801049362**
Option 3 ID : **6306801049360**
Option 4 ID : **6306801049361**
Status : **Answered**
Chosen Option : **1**

Q.9 Which of the following dynasties established the Vijayanagara kingdom in fourteenth century?

Ans
✓ 1. Sangama dynasty
✗ 2. Saluva dynasty
✗ 3. Tuluva dynasty
✗ 4. Aravidu dynasty

Question Type : **MCQ**
Question ID : **630680302805**
Option 1 ID : **6306801177883**
Option 2 ID : **6306801177884**
Option 3 ID : **6306801177882**
Option 4 ID : **6306801177885**
Status : **Answered**
Chosen Option : **1**

FREE! Download SSC CGL, CHSL E-BOOKS CLICK HERE

Get SSC MTS Study Notes at : https://sscportal.in/notes

Q.10 With which sport is Sanjana Bathula associated?

Ans
✔ 1. Roller skating
✘ 2. Shooting
✘ 3. Squash
✘ 4. Badminton

Question Type : **MCQ**
Question ID : **630680560698**
Option 1 ID : **6306802191772**
Option 2 ID : **6306802191775**
Option 3 ID : **6306802191773**
Option 4 ID : **6306802191774**
Status : **Answered**
Chosen Option : **2**

Q.11 The historical fiction 'The Glory of Patan' by KM Munshi was originally written in which Indian language?

Ans
✘ 1. Bengali
✘ 2. Tamil
✘ 3. Malayalam
✔ 4. Gujarati

Question Type : **MCQ**
Question ID : **630680512102**
Option 1 ID : **6306802001378**
Option 2 ID : **6306802001380**
Option 3 ID : **6306802001381**
Option 4 ID : **6306802001379**
Status : **Answered**
Chosen Option : **1**

Q.12 The Rabi season of agriculture begins in October-November and ends in _____.

Ans
✘ 1. May-June
✘ 2. June-July
✔ 3. March-April
✘ 4. January-February

Question Type : **MCQ**
Question ID : **630680511134**
Option 1 ID : **6306801997666**
Option 2 ID : **6306801997667**
Option 3 ID : **6306801997668**
Option 4 ID : **6306801997669**
Status : **Answered**
Chosen Option : **3**

FREE! Download SSC CGL, CHSL E-BOOKS CLICK HERE

Get SSC MTS Study Notes at : https://sscportal.in/notes

Q.13 On which date did Punjab abolish the Legislative Council?

Ans
✗ 1. 1 January 1971
✗ 2. 1 January 1975
✓ 3. 1 January 1970
✗ 4. 1 January 1977

Question Type : **MCQ**
Question ID : **630680146200**
Option 1 ID : **630680565691**
Option 2 ID : **630680565692**
Option 3 ID : **630680565690**
Option 4 ID : **630680565693**
Status : **Answered**
Chosen Option : **1**

Q.14 Which Union Territory had minimum literacy rate as per 2011 Census?

Ans
✗ 1. Chandigarh
✗ 2. Lakshadweep
✗ 3. Delhi
✓ 4. Dadra and Nagar Haveli

Question Type : **MCQ**
Question ID : **630680511287**
Option 1 ID : **6306801998279**
Option 2 ID : **6306801998280**
Option 3 ID : **6306801998278**
Option 4 ID : **6306801998281**
Status : **Answered**
Chosen Option : **2**

Q.15 Kanak Rele, who established Nalanda Dance Research Centre, was a performer of which of the following classical dance forms of India?

Ans
✓ 1. Mohiniyattam
✗ 2. Manipuri
✗ 3. Kathak
✗ 4. Sattriya

Question Type : **MCQ**
Question ID : **630680309163**
Option 1 ID : **6306801202829**
Option 2 ID : **6306801202832**
Option 3 ID : **6306801202830**
Option 4 ID : **6306801202831**
Status : **Answered**
Chosen Option : **1**

FREE! Download SSC CGL, CHSL E-BOOKS CLICK HERE

Get SSC MTS Study Notes at : https://sscportal.in/notes

Q.16 Who among the following established the Indore gharana?

Ans
✗ 1. Ustad Ghaghe Khuda Baksh
✗ 2. Tansen
✓ 3. Ustad Amir Khan
✗ 4. Bhimsen Joshi

Question Type : **MCQ**
Question ID : **630680487678**
Option 1 ID : **6306801904783**
Option 2 ID : **6306801904784**
Option 3 ID : **6306801904785**
Option 4 ID : **6306801904782**
Status : **Answered**
Chosen Option : **1**

Q.17 The red colour of tomatoes is due to the presence of:

Ans
✗ 1. limonene
✗ 2. beta carotene
✗ 3. alizarin
✓ 4. lycopene

Question Type : **MCQ**
Question ID : **630680270025**
Option 1 ID : **6306801049352**
Option 2 ID : **6306801049354**
Option 3 ID : **6306801049353**
Option 4 ID : **6306801049351**
Status : **Answered**
Chosen Option : **4**

Q.18 Which of the following is one of the features of capital goods?

Ans
✓ 1. They are durable.
✗ 2. They are Giffen goods.
✗ 3. They are inferior goods.
✗ 4. They are inexpensive.

Question Type : **MCQ**
Question ID : **630680302533**
Option 1 ID : **6306801176802**
Option 2 ID : **6306801176804**
Option 3 ID : **6306801176803**
Option 4 ID : **6306801176805**
Status : **Answered**
Chosen Option : **4**

FREE! Download SSC CGL, CHSL E-BOOKS CLICK HERE

Get SSC MTS Study Notes at : https://sscportal.in/notes

Q.19 In 1976, in which Part of the Indian Constitution under Article 51A were Fundamental Duties added?

Ans
✔ 1. IV A
✘ 2. III
✘ 3. VI
✘ 4. V

Question Type : **MCQ**
Question ID : **630680406183**
Option 1 ID : **6306801583813**
Option 2 ID : **6306801583812**
Option 3 ID : **6306801583815**
Option 4 ID : **6306801583814**
Status : **Answered**
Chosen Option : **1**

Q.20 What is the decreasing order of the Padma awards?

Ans
✘ 1. Padma Shri, Padma Bhushan, Padma Vibhushan
✘ 2. Padma Shri, Padma Vibhushan, Padma Bhushan
✘ 3. Padma Bhushan, Padma Shri, Padma Vibhushan
✔ 4. Padma Vibhushan, Padma Bhushan, Padma Shri

Question Type : **MCQ**
Question ID : **630680512003**
Option 1 ID : **6306802000985**
Option 2 ID : **6306802000982**
Option 3 ID : **6306802000984**
Option 4 ID : **6306802000983**
Status : **Answered**
Chosen Option : **4**

Q.21 Which of the following acts introduced the system of dyarchy in the provincial administration in India?

Ans
✘ 1. The Government of India Act of 1909
✘ 2. The Government of India Act of 1947
✘ 3. The Government of India Act of 1935
✔ 4. The Government of India Act of 1919

Question Type : **MCQ**
Question ID : **630680682825**
Option 1 ID : **6306802674044**
Option 2 ID : **6306802674046**
Option 3 ID : **6306802674045**
Option 4 ID : **6306802674043**
Status : **Answered**
Chosen Option : **3**

FREE! Download SSC CGL, CHSL E-BOOKS CLICK HERE

Get SSC MTS Study Notes at : https://sscportal.in/notes

Q.22 Which of the following statements is/are correct about the famous place Mawsynram?
A. It is the wettest place on the earth.
B. It is located in Meghalaya state of India.

Ans
✗ 1. Only A is correct.
✗ 2. Only B is correct.
✗ 3. Neither A nor B is correct.
✓ 4. A and B both are correct.

Question Type : **MCQ**
Question ID : **630680476086**
Option 1 ID : **6306801859615**
Option 2 ID : **6306801859616**
Option 3 ID : **6306801859618**
Option 4 ID : **6306801859617**
Status : **Answered**
Chosen Option : **4**

Q.23 Who was the founder of the Mauryan dynasty?

Ans
✗ 1. Bindusara
✗ 2. Ashoka
✗ 3. Vikramaditya
✓ 4. Chandragupta Maurya

Question Type : **MCQ**
Question ID : **630680339494**
Option 1 ID : **6306801320546**
Option 2 ID : **6306801320547**
Option 3 ID : **6306801320548**
Option 4 ID : **6306801320545**
Status : **Answered**
Chosen Option : **4**

Q.24 In which part of India is cool mountain climate observed?

Ans
✓ 1. North
✗ 2. South
✗ 3. East
✗ 4. West

Question Type : **MCQ**
Question ID : **630680456429**
Option 1 ID : **6306801782687**
Option 2 ID : **6306801782688**
Option 3 ID : **6306801782689**
Option 4 ID : **6306801782690**
Status : **Answered**
Chosen Option : **1**

FREE! Download SSC CGL, CHSL E-BOOKS CLICK HERE

Get SSC MTS Study Notes at : https://sscportal.in/notes

Q.25 **The Pharmacy (Amendment) Bill, 2023 was introduced in Lok Sabha on 3 August 2023, which amends the _____.**

Ans
✗ 1. Pharmacy Act, 1947
✓ 2. Pharmacy Act, 1948
✗ 3. Pharmacy Act, 1950
✗ 4. Pharmacy Act, 1949

Question Type : **MCQ**
Question ID : **630680466783**
Option 1 ID : **6306801823112**
Option 2 ID : **6306801823113**
Option 3 ID : **6306801823115**
Option 4 ID : **6306801823114**
Status : **Answered**
Chosen Option : **3**

Section : **English Language and Comprehension**

Q.1 **Select the option that correctly rectifies the underlined spelling error.**
The accideent on the highway caused a long traffic jam.

Ans
✗ 1. accidnt
✓ 2. accident
✗ 3. acicdent
✗ 4. acident

Question Type : **MCQ**
Question ID : **630680545748**
Option 1 ID : **6306802133579**
Option 2 ID : **6306802133576**
Option 3 ID : **6306802133578**
Option 4 ID : **6306802133577**
Status : **Answered**
Chosen Option : **2**

Q.2 **Select the most appropriate option to fill in the blank.**
Accepting how wonderful you truly are and incorporating this _____ into your attitude and personality is perhaps one of the most difficult things to do in life.

Ans
✓ 1. insight
✗ 2. folly
✗ 3. craziness
✗ 4. glitch

Question Type : **MCQ**
Question ID : **630680515254**
Option 1 ID : **6306802013483**
Option 2 ID : **6306802013481**
Option 3 ID : **6306802013484**
Option 4 ID : **6306802013482**
Status : **Answered**
Chosen Option : **1**

FREE! Download SSC CGL, CHSL E-BOOKS CLICK HERE

Get SSC MTS Study Notes at : https://sscportal.in/notes

Q.3 **Select the option that correctly rectifies the underlined spelling error.**
The rainbow only appears after a hurican.

Ans
✗ 1. hurrecain
✓ 2. hurricane
✗ 3. hurrican
✗ 4. hurrecane

Question Type : **MCQ**
Question ID : **6306801106836**
Option 1 ID : **6306804347811**
Option 2 ID : **6306804347810**
Option 3 ID : **6306804347808**
Option 4 ID : **6306804347809**
Status : **Answered**
Chosen Option : **2**

Q.4 **Select the most appropriate meaning of the given idiom.**
A piece of cake

Ans
✓ 1. Easy to do or achieve
✗ 2. A cake that broke into pieces
✗ 3. A cake which is sold as a piece
✗ 4. A slice of cake for eating

Question Type : **MCQ**
Question ID : **63068066303**
Option 1 ID : **630680256128**
Option 2 ID : **630680256127**
Option 3 ID : **630680256129**
Option 4 ID : **630680256126**
Status : **Answered**
Chosen Option : **1**

Q.5 **Select the most appropriate option to fill in the blank.**
Cultural heritage is the lifeblood of any _____ and serves as a link between generations.

Ans
✗ 1. lethargy
✗ 2. birthright
✗ 3. believe
✓ 4. civilisation

Question Type : **MCQ**
Question ID : **630680515248**
Option 1 ID : **6306802013460**
Option 2 ID : **6306802013458**
Option 3 ID : **6306802013457**
Option 4 ID : **6306802013459**
Status : **Answered**
Chosen Option : **4**

FREE! Download SSC CGL, CHSL E-BOOKS CLICK HERE

Get SSC MTS Study Notes at : https://sscportal.in/notes

Q.6 Select the INCORRECTLY spelt word.

Ans
1. Disgust
2. Surrender
3. Consicstent
4. Trifle

Question Type : **MCQ**
Question ID : **630680129530**
Option 1 ID : **630680501739**
Option 2 ID : **630680501738**
Option 3 ID : **630680501741**
Option 4 ID : **630680501740**
Status : **Answered**
Chosen Option : **3**

Q.7 Select the most appropriate synonym of the word 'pursue' from the given sentence.
Dr. Kalam's success in the field of science has inspired young Indians to dream big and chase those dreams with immense hard work.

Ans
1. success
2. immense
3. inspired
4. chase

Question Type : **MCQ**
Question ID : **630680426295**
Option 1 ID : **6306801663281**
Option 2 ID : **6306801663279**
Option 3 ID : **6306801663280**
Option 4 ID : **6306801663282**
Status : **Answered**
Chosen Option : **4**

Q.8 The following sentence has been split into four segments. Identify the segment that contains a phrasal verb error.

Mrs. Premlatha asked / Malini to hand down / all the / payment slips.

Ans
1. all the
2. payment slips
3. Mrs. Premlatha asked
4. Malini to hand down

Question Type : **MCQ**
Question ID : **630680540771**
Option 1 ID : **6306802114128**
Option 2 ID : **6306802114129**
Option 3 ID : **6306802114126**
Option 4 ID : **6306802114127**
Status : **Answered**
Chosen Option : **4**

FREE! Download SSC CGL, CHSL E-BOOKS CLICK HERE

Get SSC MTS Study Notes at : https://sscportal.in/notes

Q.9 **The following sentence has been split into four segments. Identify the segment that contains a grammatical error.**
My secretary is disposed of / discuss everything in great detail / before she begins / the actual work.

Ans
✗ 1. the actual work.
✗ 2. before she begins
✗ 3. discuss everything in great detail
✓ 4. My secretary is disposed of

Question Type : **MCQ**
Question ID : **630680146326**
Option 1 ID : **630680566197**
Option 2 ID : **630680566196**
Option 3 ID : **630680566195**
Option 4 ID : **630680566194**
Status : **Answered**
Chosen Option : **4**

Q.10 **Select the most appropriate option to fill in the blank.**
Please listen to all announcements _____.

Ans
✗ 1. generally
✗ 2. easily
✗ 3. hungrily
✓ 4. attentively

Question Type : **MCQ**
Question ID : **630680515294**
Option 1 ID : **6306802013632**
Option 2 ID : **6306802013631**
Option 3 ID : **6306802013629**
Option 4 ID : **6306802013630**
Status : **Answered**
Chosen Option : **4**

Q.11 **Select the most appropriate option to fill in the blank.**

He is _____ tired to finish his homework.

Ans
✗ 1. to
✗ 2. more
✓ 3. too
✗ 4. most

Question Type : **MCQ**
Question ID : **630680490344**
Option 1 ID : **6306801915292**
Option 2 ID : **6306801915294**
Option 3 ID : **6306801915291**
Option 4 ID : **6306801915293**
Status : **Answered**
Chosen Option : **3**

FREE! Download SSC CGL, CHSL E-BOOKS CLICK HERE

Get SSC MTS Study Notes at : https://sscportal.in/notes

Q.12 Select the most appropriate synonym of the given word.
Energy

Ans
✗ 1. Speed
✓ 2. Power
✗ 3. Frailty
✗ 4. strife

Question Type : **MCQ**
Question ID : **630680726537**
Option 1 ID : **6306802847157**
Option 2 ID : **6306802847154**
Option 3 ID : **6306802847156**
Option 4 ID : **6306802847155**
Status : **Answered**
Chosen Option : **2**

Q.13 The following sentence has been divided into four segments. One of them contains an error. Select the segment that contains the error from the given options.
Neither Smith / nor Rose / were in / the classroom.

Ans
✗ 1. the classroom
✗ 2. Neither Smith
✗ 3. nor Rose
✓ 4. were in

Question Type : **MCQ**
Question ID : **630680156644**
Option 1 ID : **630680606235**
Option 2 ID : **630680606232**
Option 3 ID : **630680606233**
Option 4 ID : **630680606234**
Status : **Answered**
Chosen Option : **4**

Q.14 Select the sentence that has a grammatical error.

Ans
✗ 1. He works as a software developer.
✗ 2. She always eats healthy meals.
✗ 3. The sun rises in the east.
✓ 4. We watches movies every Friday night.

Question Type : **MCQ**
Question ID : **630680543802**
Option 1 ID : **6306802126003**
Option 2 ID : **6306802126002**
Option 3 ID : **6306802126001**
Option 4 ID : **6306802126000**
Status : **Answered**
Chosen Option : **4**

FREE! Download SSC CGL, CHSL E-BOOKS CLICK HERE

Get SSC MTS Study Notes at : https://sscportal.in/notes

Q.15 Select the most appropriate synonym of the underlined word.
The detective's job was to <u>discern</u> the truth from the web of lies.

Ans
✔ 1. Perceive
✘ 2. Ignore
✘ 3. Confuse
✘ 4. Fabricate

Question Type : **MCQ**
Question ID : **630680726515**
Option 1 ID : **6306802847068**
Option 2 ID : **6306802847066**
Option 3 ID : **6306802847067**
Option 4 ID : **6306802847069**
Status : **Answered**
Chosen Option : **1**

Q.16 The following sentence has been split into four segments. Identify the segment that contains a grammatical error.

The workers had been repairing / the mall road in / town for / several days now.

Ans
✘ 1. several days now
✘ 2. town for
✔ 3. The workers had been repairing
✘ 4. the mall road in

Question Type : **MCQ**
Question ID : **630680533292**
Option 1 ID : **6306802084652**
Option 2 ID : **6306802084651**
Option 3 ID : **6306802084649**
Option 4 ID : **6306802084650**
Status : **Answered**
Chosen Option : **1**

Q.17 Select the most appropriate synonym of the given word.
Ecstatic

Ans
✔ 1. Happy
✘ 2. Shocked
✘ 3. Interested
✘ 4. Angry

Question Type : **MCQ**
Question ID : **630680726521**
Option 1 ID : **6306802847091**
Option 2 ID : **6306802847092**
Option 3 ID : **6306802847093**
Option 4 ID : **6306802847090**
Status : **Answered**
Chosen Option : **1**

FREE! Download SSC CGL, CHSL E-BOOKS CLICK HERE

Get SSC MTS Study Notes at : https://sscportal.in/notes

Q.18 Select the most appropriate synonym of the underlined word
The project's tight deadline and complex requirements made it a gruelling task for the team.

Ans
✗ 1. Empowering
✗ 2. Accessible
✓ 3. Challenging
✗ 4. Inclusive

Question Type : **MCQ**
Question ID : **630680435575**
Option 1 ID : **6306801700234**
Option 2 ID : **6306801700233**
Option 3 ID : **6306801700236**
Option 4 ID : **6306801700235**
Status : **Answered**
Chosen Option : **3**

Q.19 Select the most appropriate verb form to fill in the blank.

Arun _____ his bicycle to school every day.

Ans
✓ 1. rides
✗ 2. rode
✗ 3. riding
✗ 4. ride

Question Type : **MCQ**
Question ID : **630680733753**
Option 1 ID : **6306802875835**
Option 2 ID : **6306802875838**
Option 3 ID : **6306802875837**
Option 4 ID : **6306802875836**
Status : **Answered**
Chosen Option : **1**

Q.20 What does it imply when people say to 'read between the lines'?

Ans
✗ 1. To avoid detailed information
✗ 2. To skip initial and final lines in a paragraph
✓ 3. To read with an ability to infer the meaning
✗ 4. To read something fast

Question Type : **MCQ**
Question ID : **630680542612**
Option 1 ID : **6306802121379**
Option 2 ID : **6306802121377**
Option 3 ID : **6306802121378**
Option 4 ID : **6306802121380**
Status : **Answered**
Chosen Option : **3**

FREE! Download SSC CGL, CHSL E-BOOKS CLICK HERE

Get SSC MTS Study Notes at : https://sscportal.in/notes

Comprehension:

In the following passage, some words have been deleted. Read the passage carefully and select the most appropriate option to fill in each blank.

My next pet, Ari, was a pigeon. He became convinced that he was not a bird at all and refused to ____ 1 ___. If he wanted to get on a table or a chair, he stood below it, cooing until someone picked him up. He would even try to come ____ 2____ walks with us. This, however, we had to stop for, _____ 3____ you carried him on your shoulder or else you let him walk behind. If you let him walk, you had to slow down your own _____ 4_____ to suit his, for should you get too far ahead, you would find him running after you, cooing frantically, his chest pouted out with _____5_____.

SubQuestion No : 21

Q.21 Select the most appropriate option to fill in blank number 1.

Ans

✗ 1. file

✗ 2. flea

✗ 3. read

✓ 4. fly

Question Type : **MCQ**
Question ID : **630680726575**
Option 1 ID : **6306802847303**
Option 2 ID : **6306802847304**
Option 3 ID : **6306802847302**
Option 4 ID : **6306802847305**
Status : **Answered**
Chosen Option : **4**

Comprehension:

In the following passage, some words have been deleted. Read the passage carefully and select the most appropriate option to fill in each blank.

My next pet, Ari, was a pigeon. He became convinced that he was not a bird at all and refused to ____ 1 ___. If he wanted to get on a table or a chair, he stood below it, cooing until someone picked him up. He would even try to come ____ 2____ walks with us. This, however, we had to stop for, _____ 3____ you carried him on your shoulder or else you let him walk behind. If you let him walk, you had to slow down your own _____ 4_____ to suit his, for should you get too far ahead, you would find him running after you, cooing frantically, his chest pouted out with _____5_____.

SubQuestion No : 22

Q.22 Select the most appropriate option to fill in blank number 2.

Ans

✗ 1. in

✓ 2. on

✗ 3. at

✗ 4. by

Question Type : **MCQ**
Question ID : **630680726576**
Option 1 ID : **6306802847307**
Option 2 ID : **6306802847306**
Option 3 ID : **6306802847308**
Option 4 ID : **6306802847309**
Status : **Answered**
Chosen Option : **2**

FREE! Download SSC CGL, CHSL E-BOOKS CLICK HERE

Get SSC MTS Study Notes at : https://sscportal.in/notes

Comprehension:

In the following passage, some words have been deleted. Read the passage carefully and select the most appropriate option to fill in each blank.

My next pet, Ari, was a pigeon. He became convinced that he was not a bird at all and refused to ____ 1 ___. If he wanted to get on a table or a chair, he stood below it, cooing until someone picked him up. He would even try to come ____ 2____ walks with us. This, however, we had to stop for, _____ 3____ you carried him on your shoulder or else you let him walk behind. If you let him walk, you had to slow down your own _____ 4_____ to suit his, for should you get too far ahead, you would find him running after you, cooing frantically, his chest pouted out with _____5_____.

SubQuestion No : 23

Q.23 Select the most appropriate option to fill in blank number 3.

Ans
✔ 1. either
✘ 2. neither
✘ 3. never
✘ 4. ever

Question Type : **MCQ**
Question ID : **630680726577**
Option 1 ID : **6306802847312**
Option 2 ID : **6306802847310**
Option 3 ID : **6306802847313**
Option 4 ID : **6306802847311**
Status : **Answered**
Chosen Option : **1**

Comprehension:

In the following passage, some words have been deleted. Read the passage carefully and select the most appropriate option to fill in each blank.

My next pet, Ari, was a pigeon. He became convinced that he was not a bird at all and refused to ____ 1 ___. If he wanted to get on a table or a chair, he stood below it, cooing until someone picked him up. He would even try to come ____ 2____ walks with us. This, however, we had to stop for, _____ 3____ you carried him on your shoulder or else you let him walk behind. If you let him walk, you had to slow down your own _____ 4_____ to suit his, for should you get too far ahead, you would find him running after you, cooing frantically, his chest pouted out with _____5_____.

SubQuestion No : 24

Q.24 Select the most appropriate option to fill in blank number 4.

Ans
✘ 1. peace
✔ 2. pace
✘ 3. piece
✘ 4. space

Question Type : **MCQ**
Question ID : **630680726578**
Option 1 ID : **6306802847316**
Option 2 ID : **6306802847315**
Option 3 ID : **6306802847317**
Option 4 ID : **6306802847314**
Status : **Answered**
Chosen Option : **2**

FREE! Download SSC CGL, CHSL E-BOOKS CLICK HERE

Get SSC MTS Study Notes at : https://sscportal.in/notes

Comprehension:

In the following passage, some words have been deleted. Read the passage carefully and select the most appropriate option to fill in each blank.

My next pet, Ari, was a pigeon. He became convinced that he was not a bird at all and refused to ____ 1 ___. If he wanted to get on a table or a chair, he stood below it, cooing until someone picked him up. He would even try to come ____ 2____ walks with us. This, however, we had to stop for, _____ 3____ you carried him on your shoulder or else you let him walk behind. If you let him walk, you had to slow down your own _____ 4_____ to suit his, for should you get too far ahead, you would find him running after you, cooing frantically, his chest pouted out with _____5_____.

SubQuestion No : 25

Q.25 Select the most appropriate option to fill in blank number 5.

Ans

✔ 1. indignation

✘ 2. inclination

✘ 3. intimation

✘ 4. ignition

Question Type : **MCQ**
Question ID : **630680726579**
Option 1 ID : **6306802847318**
Option 2 ID : **6306802847320**
Option 3 ID : **6306802847321**
Option 4 ID : **6306802847319**
Status : **Answered**
Chosen Option : **1**

FREE! Download SSC CGL, CHSL E-BOOKS CLICK HERE