Get SSC MTS Study Notes at : https://sscportal.in/notes

Multi Tasking Non Technical Staff Havaldar CBIC and CBN Examination 2021

Roll Number	
Candidate Name	
Venue Name	
Exam Date	25/07/2022
Exam Time	5:00 PM - 6:30 PM
Subject	MTS Non technical and Havaldar Examination 2021

Section : **General English**

Q.1 Select the most appropriate option to fill in the blank.

The peanut stove, which is so often seen on the _____, just outside the fruit-shops, makes us think of the familiar street scene at home.

Ans
✗ 1. Runway
✗ 2. Building
✗ 3. Market
✓ 4. Footpath

Question ID : **26433051338**
Status : **Answered**
Chosen Option : **4**

Q.2 Select the most appropriate option to fill in the blank.

Yesterday, I _____ to be on a street with a few modest restaurants.

Ans
✓ 1. happened
✗ 2. have happen
✗ 3. am happening
✗ 4. happening

Question ID : **26433051624**
Status : **Answered**
Chosen Option : **1**

Q.3 Select the most appropriate meaning of the underlined idiom in the given sentence.

You better <u>gird up your loins</u> as we are going to meet my family.

Ans
✗ 1. To earn more money
✗ 2. To look smart and charming
✓ 3. To prepare oneself for a difficult situation
✗ 4. To ask for someone's help

Question ID : **26433050673**
Status : **Answered**
Chosen Option : **3**

FREE! Download SSC CGL, CHSL E-BOOKS CLICK HERE

Get SSC MTS Study Notes at : https://sscportal.in/notes

Q.4 **Select the most appropriate option to fill in the blank.**

Three hours should be _____ to finish the work.

Ans
✗ 1. majestic
✗ 2. voluminous
✓ 3. sufficient
✗ 4. grand

Question ID : **26433050844**
Status : **Answered**
Chosen Option : **3**

Q.5 **Select the most appropriate option to fill in the blank.**

I walked out _____ I wanted to breathe some fresh air.

Ans
✗ 1. but
✗ 2. that
✓ 3. because
✗ 4. yet

Question ID : **26433050631**
Status : **Answered**
Chosen Option : **3**

Q.6 **Select the option that will improve the underlined part of the given sentence. In case no improvement is needed, select 'No improvement required'.**

He knows <u>how bad</u> I wanted a baby.

Ans
✓ 1. how badly
✗ 2. what bad
✗ 3. No improvement required
✗ 4. badly how

Question ID : **26433050987**
Status : **Answered**
Chosen Option : **1**

Q.7 **Parts of the following sentence have been given as options. One of them contains an error. Select the part that contains the error from the given options.**

The thin wire that giving off light is called the filament.

Ans
✓ 1. that giving off
✗ 2. the filament
✗ 3. The thin wire
✗ 4. light is called

Question ID : **26433051185**
Status : **Answered**
Chosen Option : **1**

FREE! Download SSC CGL, CHSL E-BOOKS CLICK HERE

Get SSC MTS Study Notes at : https://sscportal.in/notes

Q.8 **Select the most appropriate synonym of the underlined word in the given sentence.**

Many celebrities <u>encourage</u> young children to aspire for greatness.

Ans
✗ 1. daunt
✓ 2. stimulate
✗ 3. undermine
✗ 4. abate

Question ID : **26433050645**
Status : **Answered**
Chosen Option : **2**

Q.9 **Select the correctly spelt word.**

Ans
✗ 1. Livelyhood
✗ 2. Verittable
✗ 3. Purposfully
✓ 4. Penetrate

Question ID : **26433051205**
Status : **Answered**
Chosen Option : **4**

Q.10 **Select the most appropriate synonym of the given word.**

Emphatic

Ans
✓ 1. Vigorous
✗ 2. Restrained
✗ 3. Hesitant
✗ 4. Moderate

Question ID : **26433051226**
Status : **Answered**
Chosen Option : **4**

Q.11 **Select the option that can be used as a one-word substitute for the given group of words.**

An unlikely chance or occurrence, especially a piece of good luck

Ans
✗ 1. Pauper
✗ 2. Messiah
✓ 3. Fluke
✗ 4. Masquerade

Question ID : **26433051224**
Status : **Answered**
Chosen Option : **3**

FREE! Download SSC CGL, CHSL E-BOOKS CLICK HERE

Get SSC MTS Study Notes at : https://sscportal.in/notes

Q.12 Select the most appropriate option to fill in the blank.

I want to enrol myself for this management _____.

Ans
✗ 1. cause
✗ 2. caws
✓ 3. course
✗ 4. coarse

Question ID : **26433050652**
Status : **Answered**
Chosen Option : **3**

Q.13 Select the most appropriate option to substitute the underlined segment in the given sentence. If there is no need to substitute it, select 'No substitution required'.

The range of flavours is determined by where the plant species is grown and how <u>it is processed.</u>

Ans
✗ 1. it was processing
✗ 2. it is processing
✓ 3. No substitution required
✗ 4. it was processed

Question ID : **26433051136**
Status : **Answered**
Chosen Option : **3**

Q.14 Select the most appropriate meaning of the given idiom.

An eye opener

Ans
✗ 1. A tough decision
✓ 2. A shocking revelation
✗ 3. A difficult task
✗ 4. A small opening

Question ID : **26433051515**
Status : **Answered**
Chosen Option : **2**

Q.15 Select the most appropriate option to fill in the blank.

A _____ girl is missing from my Colony.

Ans
✗ 1. less
✗ 2. so
✓ 3. little
✗ 4. few

Question ID : **26433050528**
Status : **Answered**
Chosen Option : **3**

FREE! Download SSC CGL, CHSL E-BOOKS CLICK HERE

Get SSC MTS Study Notes at : https://sscportal.in/notes

Q.16 Select the most appropriate ANTONYM of the given word.

Obscure

Ans
✔ 1. Obvious
✘ 2. Complementary
✘ 3. Moody
✘ 4. Difficult

Question ID : **26433051202**
Status : **Answered**
Chosen Option : **1**

Q.17 Select the correctly spelt word.

Ans
✔ 1. Propensity
✘ 2. Constituensy
✘ 3. Demoalish
✘ 4. Patranise

Question ID : **26433051206**
Status : **Answered**
Chosen Option : **1**

Q.18 Parts of the following sentence have been given as options. One of them may contain an error. Select the part that contains the error from the given options. If you don't find any error, mark 'No error' as your answer.

I initially thought of including both the mother and the child, but the woman was reluctant to have their pictures take.

Ans
✘ 1. both the mother and the child, but the woman
✔ 2. was reluctant to have their pictures take
✘ 3. I initially thought of including
✘ 4. No error

Question ID : **26433051209**
Status : **Answered**
Chosen Option : **2**

Q.19 The following sentence has been divided into parts. One of them may contain an error. Select the part that contains the error from the given options. If you don't find any error, mark 'No error' as your answer.

We needing to kept / a close eye on / the rising prices of fuel.

Ans
✔ 1. We needing to kept
✘ 2. the rising prices of fuel
✘ 3. No error
✘ 4. a close eye on

Question ID : **26433050873**
Status : **Answered**
Chosen Option : **1**

FREE! Download SSC CGL, CHSL E-BOOKS CLICK HERE

SSC MTS (Non Technical) EXAM STUDY KIT

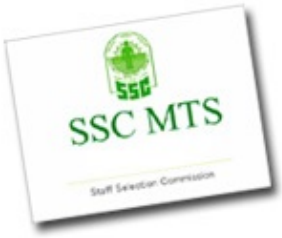

- 100% SSC MTS Exam Syllabus Covered
- PRINTED Notes
- 8 Books, 700+ Pages
- 2500+ MCQs
- Practice Papers
- 1 Year Current Affairs

50% OFF

FREE SHIPPING

SSCPORTAL.IN

SSC MTS

PDF NOTES

100% Syllabus Covered

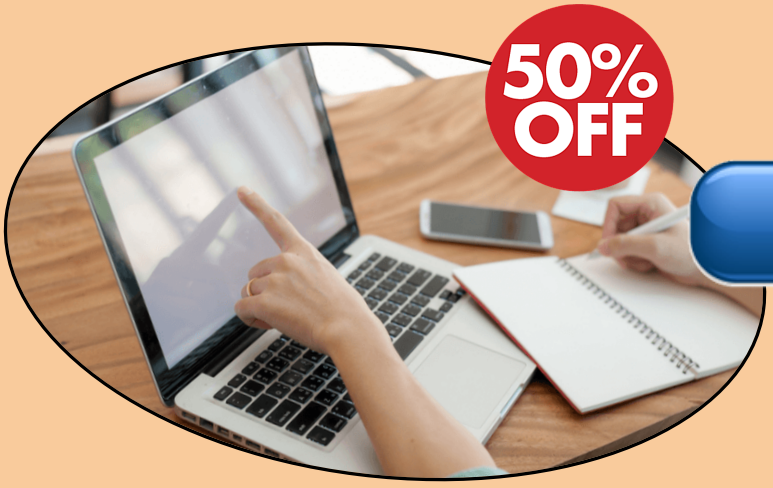

50% OFF

CLICK HERE

https://sscportal.in/study-kit/mts

Get SSC MTS Study Notes at : https://sscportal.in/notes

Q.20 Select the most appropriate option to fill in the blank.

Farmers are urged to _____ to good agricultural practices in the disposal and spreading of agricultural wastes such as slurry.

Ans
✔ 1. Adhere
✘ 2. Disturb
✘ 3. Gather
✘ 4. Worship

Question ID : **26433051675**
Status : **Answered**
Chosen Option : **1**

Comprehension:

In the following passage, some words have been deleted. Read the passage carefully and select the most appropriate option to fill in each blank.

In order to fall asleep (1) _____ night, strive to turn off all electronic devices at least 30 minutes (2) _____ getting into bed. Allow your eyes to relax and take a break from the (3) _____ of a lit screen. Read a book, write in a journal, or write (4) _____ your to-do list for the (5) _____ day.

SubQuestion No : 21

Q.21 Select the most appropriate option to fill in blank number 1.

Ans
✘ 1. in
✘ 2. into
✔ 3. at
✘ 4. to

Question ID : **26433050634**
Status : **Answered**
Chosen Option : **3**

Comprehension:

In the following passage, some words have been deleted. Read the passage carefully and select the most appropriate option to fill in each blank.

In order to fall asleep (1) _____ night, strive to turn off all electronic devices at least 30 minutes (2) _____ getting into bed. Allow your eyes to relax and take a break from the (3) _____ of a lit screen. Read a book, write in a journal, or write (4) _____ your to-do list for the (5) _____ day.

SubQuestion No : 22

Q.22 Select the most appropriate option to fill in blank number 2.

Ans
✘ 1. former
✔ 2. before
✘ 3. previous
✘ 4. latter

Question ID : **26433050635**
Status : **Answered**
Chosen Option : **2**

FREE! Download SSC CGL, CHSL E-BOOKS CLICK HERE

Get SSC MTS Study Notes at : https://sscportal.in/notes

Comprehension:

In the following passage, some words have been deleted. Read the passage carefully and select the most appropriate option to fill in each blank.

In order to fall asleep (1) _____ night, strive to turn off all electronic devices at least 30 minutes (2) _____ getting into bed. Allow your eyes to relax and take a break from the (3) _____ of a lit screen. Read a book, write in a journal, or write (4) _____ your to-do list for the (5) _____ day.

SubQuestion No : 23

Q.23 Select the most appropriate option to fill in blank number 3.

Ans

✗ 1. stimulation

✓ 2. spark

✗ 3. energy

✗ 4. illustration

Question ID : **26433050636**
Status : **Answered**
Chosen Option : **2**

Comprehension:

In the following passage, some words have been deleted. Read the passage carefully and select the most appropriate option to fill in each blank.

In order to fall asleep (1) _____ night, strive to turn off all electronic devices at least 30 minutes (2) _____ getting into bed. Allow your eyes to relax and take a break from the (3) _____ of a lit screen. Read a book, write in a journal, or write (4) _____ your to-do list for the (5) _____ day.

SubQuestion No : 24

Q.24 Select the most appropriate option to fill in blank number 4.

Ans

✗ 1. on

✓ 2. down

✗ 3. of

✗ 4. onto

Question ID : **26433050637**
Status : **Answered**
Chosen Option : **2**

FREE! Download SSC CGL, CHSL E-BOOKS CLICK HERE

Get SSC MTS Study Notes at : https://sscportal.in/notes

Comprehension:

In the following passage, some words have been deleted. Read the passage carefully and select the most appropriate option to fill in each blank.

In order to fall asleep (1) _____ night, strive to turn off all electronic devices at least 30 minutes (2) _____ getting into bed. Allow your eyes to relax and take a break from the (3) _____ of a lit screen. Read a book, write in a journal, or write (4) _____ your to-do list for the (5) _____ day.

SubQuestion No : 25

Q.25 Select the most appropriate option to fill in blank number 5.

Ans
✗ 1. present
✗ 2. previous
✓ 3. following
✗ 4. preceding

Question ID : **26433050638**
Status : **Answered**
Chosen Option : **3**

Section : **General Intelligence and Reasoning**

Q.1 Which two signs should be interchanged to make the following equation correct?

6 ÷ 24 + 6 × 7 − 5 = 29

Ans
✗ 1. ÷ and ×
✓ 2. ÷ and +
✗ 3. ÷ and −
✗ 4. × and +

Question ID : **26433048260**
Status : **Answered**
Chosen Option : **2**

Q.2 Read the given statements and conclusions carefully. Assuming that the information given in the statements is true, even if it appears to be at variance with commonly known facts, decide which of the given conclusions logically follow(s) from the statements.

Statement I: All brothers are sisters.
Statement II: All sisters are wives and all wives are sons.

Conclusion I: All brothers are sons.
Conclusion II: Some sons are wives.

Ans
✗ 1. Neither conclusion I nor II follows.
✓ 2. Both conclusions I and II follows.
✗ 3. Only conclusion II follows.
✗ 4. Only conclusion I follows.

Question ID : **26433048029**
Status : **Answered**
Chosen Option : **2**

FREE! Download SSC CGL, CHSL E-BOOKS CLICK HERE

Get SSC MTS Study Notes at : https://sscportal.in/notes

Q.3 **In a certain code language, 'CRICKET' is written as 'FULFNHW', 'STYLE' is written as 'VWBOH' and 'RISE' is written as 'ULVH'. What is the code for the word 'GO' in that code language?**

Ans
✗ 1. IQ
✗ 2. IR
✓ 3. JR
✗ 4. DL

Question ID : **26433048199**
Status : **Answered**
Chosen Option : **3**

Q.4 **Select the option that is related to the third letter-cluster in the same way as the second letter-cluster is related to the first letter-cluster.**

TON : YTS :: LAR : ?

Ans
✗ 1. REW
✗ 2. RFW
✗ 3. QEW
✓ 4. QFW

Question ID : **26433048599**
Status : **Answered**
Chosen Option : **4**

Q.5 **Select the number from among the given options that can replace the question mark (?) in the following series.**

31, 41, 55, 73, 95, ?

Ans
✓ 1. 121
✗ 2. 111
✗ 3. 123
✗ 4. 143

Question ID : **26433048568**
Status : **Answered**
Chosen Option : **1**

FREE! Download SSC CGL, CHSL E-BOOKS CLICK HERE

Get SSC MTS Study Notes at : https://sscportal.in/notes

Q.6

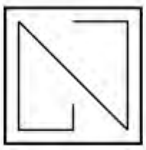

Select the option in which the given figure is embedded (rotation is NOT allowed).

Ans

✗ 1.

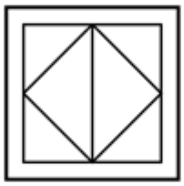

✓ 2.

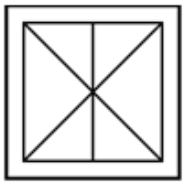

✗ 3.

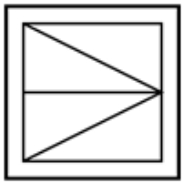

✗ 4.

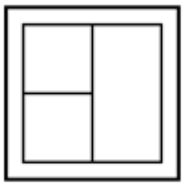

Question ID : **26433048039**
Status : **Answered**
Chosen Option : **2**

Q.7 **Among five friends, Puneet, Qazir, Raman, Suresh and Tinku, Tinku is shorter than only one friend. Raman is the tallest among all the friends. Qazir is taller than only one person. Only two persons are shorter than Puneet. Who is the shortest among all the friends?**

Ans

✗ 1. Puneet

✓ 2. Suresh

✗ 3. Tinku

✗ 4. Qazir

Question ID : **26433048253**
Status : **Answered**
Chosen Option : **2**

FREE! Download SSC CGL, CHSL E-BOOKS CLICK HERE

Get SSC MTS Study Notes at : https://sscportal.in/notes

Q.8 **Read the given statements and conclusions carefully. Assuming that the information given in the statements is true, even if it appears to be at variance with commonly known facts, decide which of the given conclusions logically follow(s) from the statements.**

Statements:
I. No X is C.II. Some A are C.

Conclusions:
I. Some C are not X.
II. Some A are X is a possibility.
III. All C are A.

Ans
✔ 1. Only conclusions I and II follow
✘ 2. All the conclusions follow
✘ 3. Only conclusions II and III follow
✘ 4. Only conclusion III follows

Question ID : **26433048579**
Status : **Answered**
Chosen Option : **3**

Q.9

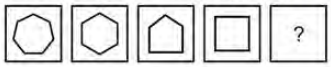

Select the figure from among the given options that can replace the question mark (?) in the following series.

Ans
✔ 1. 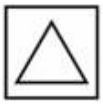
✘ 2. 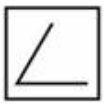
✘ 3. 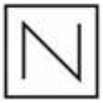
✘ 4. 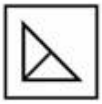

Question ID : **26433048583**
Status : **Answered**
Chosen Option : **1**

Q.10 **Select the option that is related to the fifth number in the same way as the second number is related to the first number and the fourth number is related to the third number.**

16 : 49 :: 18 : 55 :: 36 : ?

Ans
✘ 1. 119
✔ 2. 109
✘ 3. 107
✘ 4. 113

Question ID : **26433048566**
Status : **Answered**
Chosen Option : **2**

FREE! Download SSC CGL, CHSL E-BOOKS CLICK HERE

Get SSC MTS Study Notes at : https://sscportal.in/notes

Q.11 **In a certain code language, 'HORNS' is written as 'SLIMH', and 'PIRTA' is written as 'KRIGZ'. How will 'SONG' be written in that language?**

Ans

✗ 1. HLNT

✗ 2. HLOS

✗ 3. HMLS

✓ 4. HLMT

Question ID : **26433048595**
Status : **Answered**
Chosen Option : **4**

Q.12 **Select the letter-cluster from among the given options that can replace the question mark (?) in the following series.**

GRAM, EPYK, CNWI, ?

Ans

✗ 1. AMVH

✗ 2. AMUG

✓ 3. ALUG

✗ 4. ALVG

Question ID : **26433048602**
Status : **Answered**
Chosen Option : **3**

Q.13

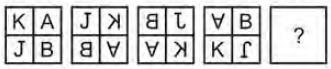

Select the figure from among the given options that can replace the question mark (?) in the following series.

Ans

✓ 1. 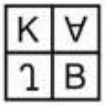

✗ 2. 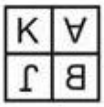

✗ 3. 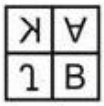

✗ 4. 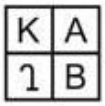

Question ID : **26433048584**
Status : **Answered**
Chosen Option : **1**

FREE! Download SSC CGL, CHSL E-BOOKS CLICK HERE

Get SSC MTS Study Notes at : https://sscportal.in/notes

Q.14 **Six friends, Himan, Bablu, Manoj, Erica, Pawan and Chaman, are sitting in two rows facing each other, with three friends in each row. Himan and Chaman are in the same row but are not neighbours. Bablu sits exactly opposite to Erica. Bablu sits to the immediate left of Himan facing south. Pawan sits exactly opposite to Chaman.Who sits exactly opposite to Himan?**

Ans
✗ 1. Erica
✗ 2. Chaman
✗ 3. Bablu
✓ 4. Manoj

Question ID : **26433048252**
Status : **Answered**
Chosen Option : **4**

Q.15 **By interchanging the given two signs, which of the following equations will NOT be correct?**

+ and ×
I. 180 – 32 + 3 × 148 ÷ 37 = 88
II. 204 ÷ 17 × 23 + 5 – 97 = 50

Ans
✗ 1. Both I and II
✗ 2. Only I
✗ 3. Neither I nor II
✓ 4. Only II

Question ID : **26433048590**
Status : **Answered**
Chosen Option : **4**

Q.16 **In a certain code language, 'ISHTY' is written as '15789', 'PLEM' is written as '2304' and 'QPT' is written as '628' . Which word will be coded as '63781' in that code language?**

Ans
✗ 1. QTLSP
✗ 2. PETYL
✓ 3. QLHTI
✗ 4. THLPS

Question ID : **26433048222**
Status : **Answered**
Chosen Option : **3**

Q.17 **Five girls A, B, C, Z and U are sitting in a row, facing towards the south (but not necessarily in the same order). No one is sitting to the right of A. Three girls are sitting to the left of U. B is second to the left of C. Who is sitting second to the left of U?**

Ans
✗ 1. U
✓ 2. Z
✗ 3. A
✗ 4. B

Question ID : **26433048580**
Status : **Answered**
Chosen Option : **2**

FREE! Download SSC CGL, CHSL E-BOOKS CLICK HERE

Get SSC MTS Study Notes at : https://sscportal.in/notes

Q.18 **Select the number from among the given options that can replace the question mark (?) in the following series.**

17, 25, 52, 116, 241, ?

Ans

✔ 1. 457

✘ 2. 467

✘ 3. 461

✘ 4. 447

Question ID : **26433048256**
Status : **Answered**
Chosen Option : **1**

Q.19

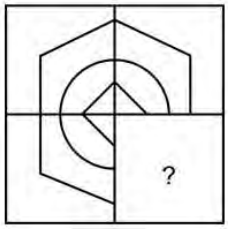

Select the figure from the options that can replace the question mark (?) and complete the given pattern.

Ans

✘ 1.
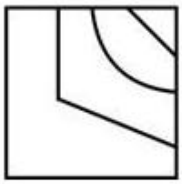

✘ 2.
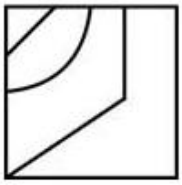

✔ 3.
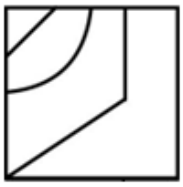

✘ 4.
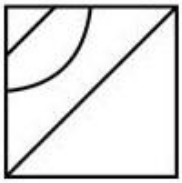

Question ID : **26433048438**
Status : **Answered**
Chosen Option : **2**

FREE! Download SSC CGL, CHSL E-BOOKS CLICK HERE

Get SSC MTS Study Notes at : https://sscportal.in/notes

Q.20

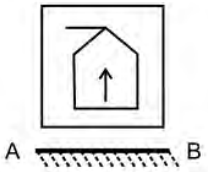

Select the correct mirror image of the given figure when the mirror is placed at line AB as shown.

Ans

✔ 1. 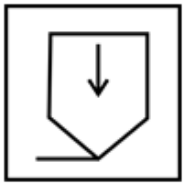

✘ 2. 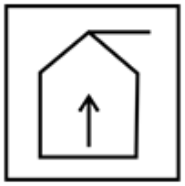

✘ 3. 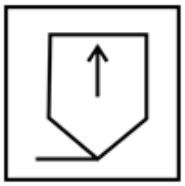

✘ 4. 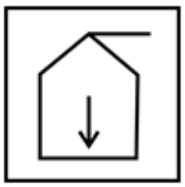

Question ID : **26433048115**
Status : **Answered**
Chosen Option : **1**

FREE! Download SSC CGL, CHSL E-BOOKS CLICK HERE

SSC MTS (Non Technical) EXAM STUDY KIT

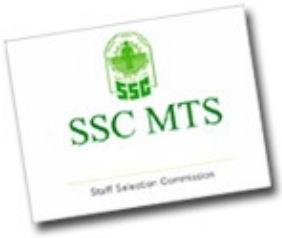

- 100% SSC MTS Exam Syllabus Covered
- PRINTED Notes
- 8 Books, 700+ Pages
- 2500+ MCQs
- Practice Papers
- 1 Year Current Affairs

50% OFF

FREE SHIPPING

SSCPORTAL.IN

SSC MTS

PDF NOTES

100% Syllabus Covered

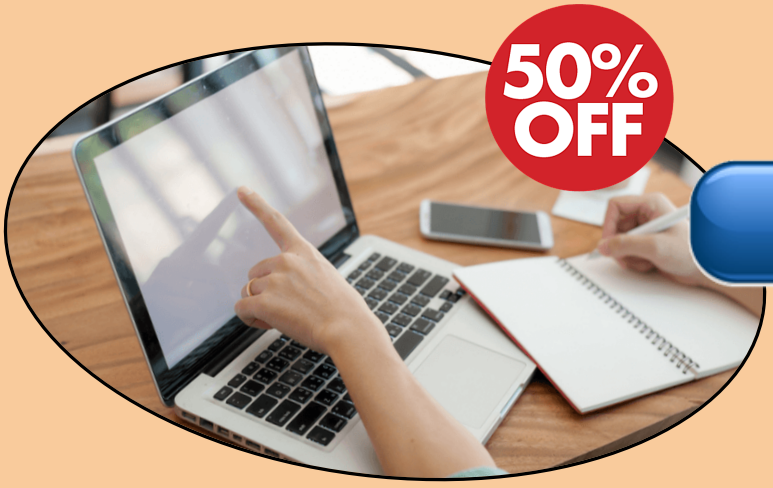

50% OFF

CLICK HERE

https://sscportal.in/study-kit/mts

Get SSC MTS Study Notes at : https://sscportal.in/notes

Q.21

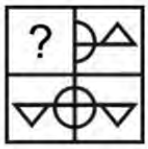

Select the figure from the options that can replace the question mark (?) and complete the pattern. (Rotation is not allowed)

Ans

✔ 1. 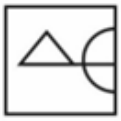

✘ 2. 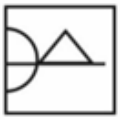

✘ 3. 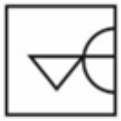

✘ 4. 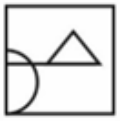

Question ID : **26433048963**
Status : **Answered**
Chosen Option : **1**

Q.22 Select the option that is related to the third letter-cluster in the same way as the second letter-cluster is related to the first letter-cluster.

POND : WMLK :: RAMP : ?

Ans

✘ 1. KZNI

✘ 2. KMZI

✔ 3. KNZI

✘ 4. IZNK

Question ID : **26433048576**
Status : **Answered**
Chosen Option : **3**

Q.23 Select the set in which the numbers are related in the same way as are the numbers of the following sets.

(68, 46, 22) (242, 160, 82)

Ans

✔ 1. (108, 75, 33)

✘ 2. (38, 12, 18)

✘ 3. (176, 55, 148)

✘ 4. (88, 24, 48)

Question ID : **26433048034**
Status : **Answered**
Chosen Option : **1**

FREE! Download SSC CGL, CHSL E-BOOKS CLICK HERE

Get SSC MTS Study Notes at : https://sscportal.in/notes

Q.24 **In a certain code language, 'GBTMS' is written as 'HNGYT' and 'PONDEK' is written as 'PVWMLK'. How will 'VIGOUR' be written in that code language?**

Ans
✗ 1. IELTRF
✗ 2. ILFTRE
✓ 3. IFLTRE
✗ 4. ILETRF

Question ID : **26433048848**
Status : **Answered**
Chosen Option : **3**

Q.25 **Select the option that is related to the fifth word in the same way as the second word is related to the first word and the fourth word is related to the third word.**

Snake : Reptile :: Frog : Amphibian :: Orchid : ?

Ans
✗ 1. Petals
✗ 2. Animal
✗ 3. Stem
✓ 4. Flower

Question ID : **26433048219**
Status : **Answered**
Chosen Option : **4**

Section : **Numerical Aptitude**

Q.1 The compound interest on ₹18,000 at 7% per annum, compounded annually, is ₹1,260. What is the period of time?

Ans
✓ 1. 1 year
✗ 2. 2 years
✗ 3. 3 years
✗ 4. 4 years

Question ID : **26433049382**
Status : **Answered**
Chosen Option : **1**

Q.2 When a watch is sold at $\frac{7}{8}$th of the marked price, there is a profit of 25%. At what percentage more than the cost price has the marked price of the watch been fixed? [Give your answer correct to 2 decimal places.]

Ans
✗ 1. 34.46%
✓ 2. 42.86%
✗ 3. 37.15%
✗ 4. 30%

Question ID : **26433049924**
Status : **Answered**
Chosen Option : **2**

FREE! Download SSC CGL, CHSL E-BOOKS CLICK HERE

Get SSC MTS Study Notes at : https://sscportal.in/notes

Q.3 The average of a set of 15 consecutive even numbers is 64. What is the difference between the largest and the smallest numbers belonging to this set?

Ans
✗ 1. 26
✗ 2. 27
✗ 3. 25
✓ 4. 28

Question ID : **26433049929**
Status : **Answered**
Chosen Option : **4**

Q.4 Aman goes from A to B at a speed of 40 km/h. Using the same route, he comes back from B to A, at a speed of 55 km/h. What is his approximate average speed for the whole journey?

Ans
✗ 1. 47.5 km/h
✗ 2. 48.11 km/h
✓ 3. 46.32 km/h
✗ 4. 46.24 km/h

Question ID : **26433049895**
Status : **Answered**
Chosen Option : **3**

Q.5 A, B and C can do a piece of work in 10, 20 and 30 days, respectively. In how many days can A do the work if he is assisted by B and C on every third day?

Ans
✗ 1. 9 days
✗ 2. $8\frac{5}{11}$ days
✓ 3. $8\frac{2}{11}$ days
✗ 4. $6\frac{5}{11}$ days

Question ID : **26433049310**
Status : **Answered**
Chosen Option : **3**

Q.6 The perimeter of a rectangle is 40 cm. If its breadth is 8 cm, then what is the difference between the length and breadth of this rectangle?

Ans
✗ 1. 3 cm
✓ 2. 4 cm
✗ 3. 5 cm
✗ 4. 6 cm

Question ID : **26433049909**
Status : **Answered**
Chosen Option : **2**

FREE! Download SSC CGL, CHSL E-BOOKS CLICK HERE

Get SSC MTS Study Notes at : https://sscportal.in/notes

Q.7 What is the value of $\dfrac{\left[\left(\frac{5}{7} \text{ of } \frac{1}{12}\times\frac{1}{4}-\frac{1}{2}\times\frac{1}{8}\right)+\frac{5}{4}\times\frac{8}{15}-\frac{2}{3}\right]}{\frac{1}{2}\div\frac{1}{4}+\frac{1}{2}}$?

Ans

✗ 1. $\dfrac{-5}{108}$

✗ 2. $\dfrac{-4}{103}$

✗ 3. $\dfrac{-4}{105}$

✓ 4. $\dfrac{-2}{105}$

Question ID : **26433049914**
Status : **Answered**
Chosen Option : **4**

Q.8 If A : B = 5 : 4, B : C = 6 : 5, C : D = 7 : 10, then what is the value of A : D?

Ans

✗ 1. 21 : 25

✗ 2. 7 : 3

✓ 3. 21 : 20

✗ 4. 25 : 24

Question ID : **26433049606**
Status : **Answered**
Chosen Option : **3**

Q.9 A 750 metres long train crosses a stationary pole in 15 sec. Travelling at the same speed, this train crosses a bridge completely in 25 sec. What is the length of this bridge?

Ans

✗ 1. 1000 m

✗ 2. 750 m

✗ 3. 1250 m

✓ 4. 500 m

Question ID : **26433049596**
Status : **Answered**
Chosen Option : **4**

FREE! Download SSC CGL, CHSL E-BOOKS CLICK HERE

Get SSC MTS Study Notes at : https://sscportal.in/notes

Q.10

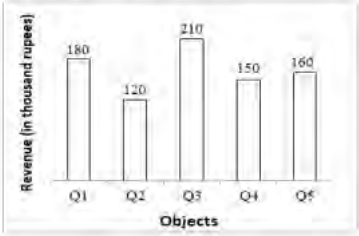

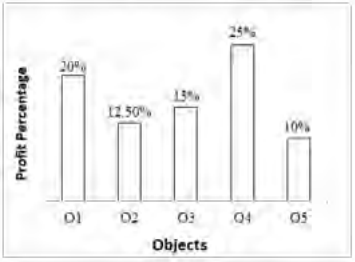

The following bar chart shows the revenue (in thousand rupees) generated from the sale of 5 different objects, O1 to O5.

The following bar chart shows the profit percentage gained through the sales of these 5 objects.

$$\text{Profit percentage} = \frac{\text{Revenue} - \text{Cost}}{\text{Cost}} \times 100$$

What is the cost incurred in the procurement and sale of O1?

Ans

✗ 1. ₹1,40,000

✗ 2. ₹1,20,000

✓ 3. ₹1,50,000

✗ 4. ₹1,60,000

Question ID : **26433049916**
Status : **Answered**
Chosen Option : **3**

Q.11 If Chetan's present income is ₹40,000 and it increases by 1% annually, then what will be his income 2 years from now?

Ans

✗ 1. ₹50,800

✗ 2. ₹58,000

✓ 3. ₹40,804

✗ 4. ₹44,854

Question ID : **26433049400**
Status : **Answered**
Chosen Option : **3**

FREE! Download SSC CGL, CHSL E-BOOKS CLICK HERE

Get SSC MTS Study Notes at : https://sscportal.in/notes

Q.12 $A = 7 \times 21 \div 49 - 8 \times 7 \div 16$ and $B = 12 \div 6 - 3 \times 2 + 5 \times 3$. What is the value of $(A \times B)$

Ans
✗ 1. -7
✗ 2. -4.5
✗ 3. -6
✓ 4. -5.5

Question ID : **26433049913**
Status : **Answered**
Chosen Option : **4**

Q.13 Aman gave 30% of his monthly income to his father and of the remaining income he gave 30% to his daughter and 25% to his wife. Aman invested the amount of money still remaining from his monthly income equally in three schemes. If he invested ₹42,000 in each scheme, what is Aman's monthly income (in ₹ thousand)?

Ans
✗ 1. 300
✓ 2. 400
✗ 3. 200
✗ 4. 500

Question ID : **26433050199**
Status : **Answered**
Chosen Option : **2**

Q.14 The following table shows the number of bottles of 6 different colours sold by a shop in a month.

Colour	Bottles
C1	46
C2	34
C3	50
C4	42
C5	28
C6	40

The total number of bottles of C4 and C5 sold in that month is approximately what percentage of the total number of bottles of all the 6 colours taken together sold in that month?

Ans
✗ 1. 21.33%
✗ 2. 24.13%
✓ 3. 29.17%
✗ 4. 32.66%

Question ID : **26433049615**
Status : **Answered**
Chosen Option : **3**

FREE! Download SSC CGL, CHSL E-BOOKS CLICK HERE

Get SSC MTS Study Notes at : https://sscportal.in/notes

Q.15 The average weight of 20 boxes of oranges is 2 kg, and the average weight of 30 boxes of mangoes is 3 kg. Find the average weight of these boxes of fruits, taken together.

Ans
✔ 1. 2.6 kg
✘ 2. 3.2 kg
✘ 3. 1.8 kg
✘ 4. 2.4 kg

Question ID : **26433049547**
Status : **Answered**
Chosen Option : **1**

Q.16 The lengths of the diagonals of a rhombus are 48 cm and 20 cm. What is the perimeter of the rhombus?

Ans
✘ 1. 200 cm
✘ 2. 120 cm
✘ 3. 100 cm
✔ 4. 104 cm

Question ID : **26433050036**
Status : **Answered**
Chosen Option : **4**

Q.17 A hollow spherical shell is made of a metal of density 2.5 g/cm³. If the external and the internal radii of the given sphere are 35 cm and 14 cm, respectively, find the mass of the shell. [Use $\pi = \frac{22}{7}$]

Ans
✘ 1. 398567 g
✘ 2. 324120 g
✘ 3. 440040 g
✔ 4. 420420 g

Question ID : **26433049567**
Status : **Answered**
Chosen Option : **4**

Q.18 The product of two positive numbers is 240. If the ratio of the two numbers is 3 : 5, then what is the sum of the two numbers?

Ans
✘ 1. 46
✘ 2. 45
✔ 3. 32
✘ 4. 42

Question ID : **26433049905**
Status : **Answered**
Chosen Option : **3**

FREE! Download SSC CGL, CHSL E-BOOKS CLICK HERE

Get SSC MTS Study Notes at : https://sscportal.in/notes

Q.19 **six bells commence tolling together at 7:59 am. They toll at intervals of 3,6,9,12 and 15 seconds respectively. How many time will they toll together till 8:16 am? (excluding the toll at 7:59 am)**

Ans
✗ 1. 5
✓ 2. 6
✗ 3. 3
✗ 4. 4

Question ID : **26433049370**
Status : **Answered**
Chosen Option : **1**

Q.20 A person sold a carpet for ₹360 and incurred a loss of 10%. At what price should it have been sold to make a gain of 20%?

Ans
✗ 1. ₹400
✗ 2. ₹390
✓ 3. ₹480
✗ 4. ₹420

Question ID : **26433049376**
Status : **Answered**
Chosen Option : **3**

Q.21 40 people were employed who could together make 60 toys in 8 hours, but 8 people left just before work was to begin. How many toys could then be made in 12 hours?

Ans
✗ 1. 70
✗ 2. 52
✗ 3. 60
✓ 4. 72

Question ID : **26433050186**
Status : **Answered**
Chosen Option : **4**

Q.22 What is the simple interest on ₹2,000 for 4 years at the rate of 10% per annum?

Ans
✗ 1. ₹500
✓ 2. ₹800
✗ 3. ₹600
✗ 4. ₹1,000

Question ID : **26433049932**
Status : **Answered**
Chosen Option : **2**

FREE! Download SSC CGL, CHSL E-BOOKS CLICK HERE

Get SSC MTS Study Notes at : https://sscportal.in/notes

Q.23 A helmet is sold for ₹1,650 at a profit of 10%. If the selling price is ₹2,100, then what will be the profit percentage?

Ans
✗ 1. 30%
✗ 2. 25%
✓ 3. 40%
✗ 4. 60%

Question ID : **26433049898**
Status : **Answered**
Chosen Option : **3**

Q.24

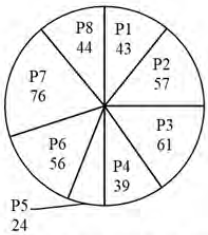

The following pie chart shows the number of emails (in hundreds) received by 8 different persons, P1 to P8.

P5 and P8 together have received what percentage of the total emails received by these 8 persons taken together?

Ans
✗ 1. 19%
✗ 2. 21%
✗ 3. 16%
✓ 4. 17%

Question ID : **26433049917**
Status : **Answered**
Chosen Option : **4**

Q.25 There are two numbers such that the first number is three times of the second number. If the average of these two numbers is 72, then what is the first number?

Ans
✓ 1. 108
✗ 2. 54
✗ 3. 36
✗ 4. 64

Question ID : **26433050028**
Status : **Answered**
Chosen Option : **1**

Section : **General Awareness**

FREE! Download SSC CGL, CHSL E-BOOKS CLICK HERE

Get SSC MTS Study Notes at : https://sscportal.in/notes

Q.1 Who was the Governor-General of India when the permanent settlement was introduced in 1793?

Ans
✗ 1. Warren Hastings
✓ 2. Charles Cornwallis
✗ 3. Thomas Munro
✗ 4. Robert Clive

Question ID : **26433047309**
Status : **Answered**
Chosen Option : **2**

Q.2 Which of the following is/are example(s) of cold-blooded animals?

I. Turtles
II. Snakes

Ans
✓ 1. Both I and II
✗ 2. Neither I nor II
✗ 3. Only I
✗ 4. Only II

Question ID : **26433047299**
Status : **Answered**
Chosen Option : **1**

Q.3 The Mahakali Caves are a group of 19 rock cut monuments located in _____.

Ans
✓ 1. Maharashtra
✗ 2. Madhya Pradesh
✗ 3. Tamil Nadu
✗ 4. West Bengal

Question ID : **26433046772**
Status : **Answered**
Chosen Option : **4**

Q.4 Who is the author of the book 'Defending India'?

Ans
✗ 1. Atal Bihari Vajpayee
✗ 2. Pranab Mukherjee
✓ 3. Jaswant Singh
✗ 4. Sitaram Yechury

Question ID : **26433047335**
Status : **Not Answered**
Chosen Option : **--**

FREE! Download SSC CGL, CHSL E-BOOKS CLICK HERE

Get SSC MTS Study Notes at : https://sscportal.in/notes

Q.5 **In which year did Mahatma Gandhi lead a successful mill workers strike in Ahmedabad?**

Ans
✗ 1. 1917
✓ 2. 1918
✗ 3. 1916
✗ 4. 1919

Question ID : **26433047308**
Status : **Answered**
Chosen Option : **2**

Q.6 **How many states and union territories of India did the Census 2011 cover?**

Ans
✗ 1. 40
✗ 2. 45
✗ 3. 28
✓ 4. 35

Question ID : **26433046955**
Status : **Answered**
Chosen Option : **4**

Q.7 **Which of the following rights is NOT a fundamental right under the Indian Constitution?**

Ans
✗ 1. Right to Equality
✗ 2. Right Against Exploitation
✗ 3. Right to Freedom
✓ 4. Right to Property

Question ID : **26433046788**
Status : **Answered**
Chosen Option : **4**

Q.8 **केंद्रीय शिखर या गुंबद जैसी संरचना से अलग-अलग दिशाओं में धाराओं के प्रवाहित होने पर कौन-सा जल निकासी पैटर्न बनता है?**

Ans
✗ 1. आयताकार पैटर्न
✗ 2. वृक्ष समान (डेनड्रिटिक) पैटर्न
✗ 3. सलाखें (ट्रेलिस) पैटर्न
✓ 4. अरीय (रेडिअल) पैटर्न

Question ID : **26433047303**
Status : **Answered**
Chosen Option : **2**

FREE! Download SSC CGL, CHSL E-BOOKS CLICK HERE

Get SSC MTS Study Notes at : https://sscportal.in/notes

Q.9 'Maach' is the traditional theatre form of which Indian state?

Ans
✔ 1. Madhya Pradesh
✘ 2. Karnataka
✘ 3. Nagaland
✘ 4. Assam

Question ID : **26433047295**
Status : **Answered**
Chosen Option : **1**

Q.10 Tsomgo Lake is a glacial lake located in which of the following states?

Ans
✘ 1. Meghalaya
✘ 2. Punjab
✔ 3. Sikkim
✘ 4. Gujarat

Question ID : **26433046776**
Status : **Answered**
Chosen Option : **3**

Q.11 What chemical element does 'N' stand for in the periodic table?

Ans
✘ 1. Neptunium
✔ 2. Nitrogen
✘ 3. Neon
✘ 4. Neodymium

Question ID : **26433046998**
Status : **Answered**
Chosen Option : **2**

Q.12 Which of the following commissions is mentioned in the Indian Constitution?

Ans
✔ 1. Union Public Service Commission
✘ 2. National Commission for Women
✘ 3. Competition Commission of India
✘ 4. National Human Rights Commission

Question ID : **26433047314**
Status : **Answered**
Chosen Option : **1**

Q.13 With which of the following musical instruments was Pandit Ravi Shankar primarily associated?

Ans
✘ 1. Flute
✘ 2. Guitar
✘ 3. Tabla
✔ 4. Sitar

Question ID : **26433047336**
Status : **Answered**

FREE! Download SSC CGL, CHSL E-BOOKS CLICK HERE

Get SSC MTS Study Notes at : https://sscportal.in/notes

Q.14 The longest National Highway is NH44, which runs from Jammu and Kashmir to _____.

Ans
1. Telangana
2. Andhra Pradesh
3. Tamil Nadu
4. Karnataka

Question ID : **26433046777**
Status : **Answered**
Chosen Option : **3**

Q.15 Who among the following was voted the ICC player of the Month for February 2022 in Men's category?

Ans
1. Vriitya Arvind
2. Shreyas Iyer
3. Dipendra Singh Airee
4. Virat Kohli

Question ID : **26433046816**
Status : **Answered**
Chosen Option : **2**

Q.16 Which of the following Indian festivals is celebrated to pay reverence to Lord Jagannath?

Ans
1. Ratha Yatra
2. Thrissur Pooram
3. Hemis
4. Losar

Question ID : **26433046996**
Status : **Answered**
Chosen Option : **1**

Q.17 Vempati Chinna Satyam was known for which classical dance form?

Ans
1. Kuchipudi
2. Bihu
3. Manipuri
4. Odissi

Question ID : **26433047312**
Status : **Not Answered**
Chosen Option : **--**

FREE! Download SSC CGL, CHSL E-BOOKS CLICK HERE

Get SSC MTS Study Notes at : https://sscportal.in/notes

Q.18 _____ is the difference between the government's total expenditure and its total receipts, excluding borrowings.

Ans
- ✗ 1. Credit flow
- ✓ 2. Fiscal deficit
- ✗ 3. Debt burden
- ✗ 4. Market equilibrium

Question ID : **26433047342**
Status : **Answered**
Chosen Option : **2**

Q.19 Who among the following founded the city of Tughlaqabad?

Ans
- ✗ 1. Ala-ud-din Khilji
- ✓ 2. Ghiyas ud-din Tughluq
- ✗ 3. Firoz Shah Tughlaq
- ✗ 4. Muhammad bin Tughluq

Question ID : **26433046782**
Status : **Answered**
Chosen Option : **2**

Q.20 Which cricket player won the Man of the Series Award for T20I series on Sri Lanka tour of India, 2022?

Ans
- ✗ 1. Rishabh Pant
- ✗ 2. Avesh Khan
- ✓ 3. Shreyas Iyer
- ✗ 4. Mohammad Siraj

Question ID : **26433047615**
Status : **Not Answered**
Chosen Option : **--**

Q.21 Who among the following won the BBC Indian Sportswoman of the Year Award 2021?

Ans
- ✗ 1. Lovlina Borgohain
- ✓ 2. Mirabai Chanu
- ✗ 3. Aditi Ashok
- ✗ 4. PV Sindhu

Question ID : **26433047319**
Status : **Answered**
Chosen Option : **1**

FREE! Download SSC CGL, CHSL E-BOOKS CLICK HERE

SSC MTS (Non Technical) EXAM STUDY KIT

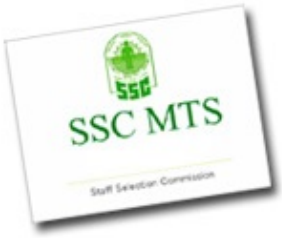

- 100% SSC MTS Exam Syllabus Covered
- PRINTED Notes
- 8 Books, 700+ Pages
- 2500+ MCQs
- Practice Papers
- 1 Year Current Affairs

50% OFF

FREE SHIPPING

SSCPORTAL.IN

SSC MTS

PDF NOTES

100% Syllabus Covered

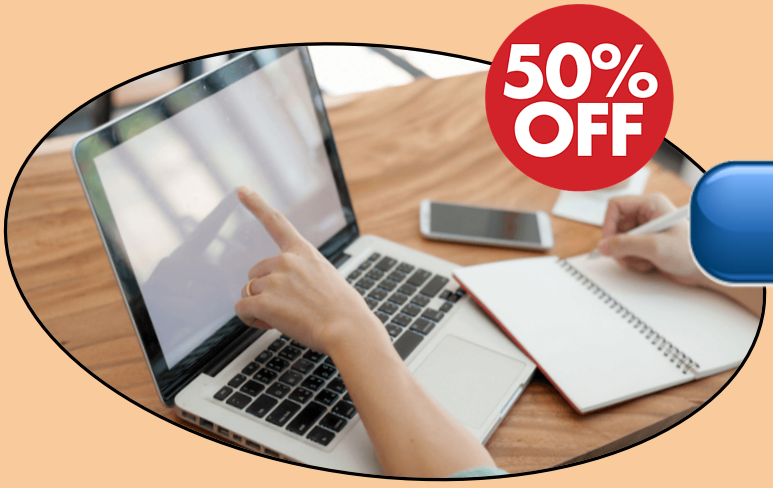

50% OFF

CLICK HERE

https://sscportal.in/study-kit/mts

Get SSC MTS Study Notes at : https://sscportal.in/notes

Q.22 Banabhatta was the court poet of _____.

Ans
✔ 1. Harshavardhana
✘ 2. Ashoka
✘ 3. Kumaragupta
✘ 4. Bindusara

Question ID : **26433047331**
Status : **Not Answered**
Chosen Option : **--**

Q.23 Which of the following are the two island neighbours of India?

Ans
✔ 1. Sri Lanka and Maldives
✘ 2. Philippines and Sri Lanka
✘ 3. Taiwan and Singapore
✘ 4. New Zealand and Maldives

Question ID : **26433047430**
Status : **Answered**
Chosen Option : **1**

Q.24 When the bread rises and bakes, _____creates thousands of bubbles in the dough.

Ans
✘ 1. phosphorus
✘ 2. nitrogen
✘ 3. oxygen
✔ 4. carbon dioxide

Question ID : **26433047300**
Status : **Answered**
Chosen Option : **2**

Q.25 The _____ was presented by Nirmala Sitharaman on 1 February 2022, proposing various changes in the provisions of Income Tax Act, 1961 (the Act).

Ans
✘ 1. Appropriation Bill
✔ 2. Finance Bill
✘ 3. Mediation Bill
✘ 4. Indian Antarctic Bill

Question ID : **26433046768**
Status : **Answered**
Chosen Option : **2**

FREE! Download SSC CGL, CHSL E-BOOKS CLICK HERE