CICK TO DOWNLOAD : SSC JUNIOR ENGINEER PDF NOTES

Junior Engineer Civil Mechanical and Electrical Examination 2024 Paper I

Roll Number	
Candidate Name	
Venue Name	
Exam Date	05/06/2024
Exam Time	9:00 AM - 11:00 AM
Subject	Junior Engineer 2024 Civil Paper I

Q.1 Which numbers should come in place of the two question marks '?' in the same sequence to make the series logically complete?
2, 3, 5, 8, 13, ?, 34, ?

Ans
✔ 1. 21, 55
✘ 2. 19, 53
✘ 3. 22, 56
✘ 4. 20, 54

Question ID : **630680388868**
Option 1 ID : **6306801515937**
Option 2 ID : **6306801515935**
Option 3 ID : **6306801515934**
Option 4 ID : **6306801515936**
Status : **Answered**
Chosen Option : **1**

Q.2 What should come in place of the question mark (?) in the given series?
82, 83, 80, 81, 78, ?

Ans
✘ 1. 81
✘ 2. 77
✔ 3. 79
✘ 4. 76

Question ID : **630680387691**
Option 1 ID : **6306801511417**
Option 2 ID : **6306801511415**
Option 3 ID : **6306801511416**
Option 4 ID : **6306801511414**
Status : **Answered**
Chosen Option : **3**

FREE! Download SSC CGL, CHSL E-BOOKS CLICK HERE

CICK TO DOWNLOAD : SSC JUNIOR ENGINEER PDF NOTES

Q.3 11 is related to 66 following a certain logic. Following the same logic, 22 is related to 132. To which of the following is 41 related, following the same logic?

(NOTE: Operations should be performed on the whole numbers, without breaking down the numbers into its constituent digits. E.g. 13 – Operations on 13 such as adding/subtracting/multiplying etc. to 13 can be performed. Breaking down 13 into 1 and 3 and then performing mathematical operations on 1 and 3 is not allowed.)

Ans
✗ 1. 250
✓ 2. 246
✗ 3. 248
✗ 4. 242

Question ID : **630680403569**
Option 1 ID : **6306801573784**
Option 2 ID : **6306801573782**
Option 3 ID : **6306801573785**
Option 4 ID : **6306801573783**
Status : **Answered**
Chosen Option : **2**

Q.4 In a certain code language,
'K + L' means 'K is the mother of L',
'K – L' means 'K is the sister of L',
'K × L' means 'K is the husband of L',
'K ÷ L' means 'K is the father of L'.
How is R related to U if 'P × Q – R ÷ S + T – U'?

Ans
✗ 1. son
✗ 2. Father's father
✗ 3. father
✓ 4. Mother's father

Question ID : **630680377895**
Option 1 ID : **6306801472641**
Option 2 ID : **6306801472642**
Option 3 ID : **6306801472640**
Option 4 ID : **6306801472639**
Status : **Answered**
Chosen Option : **4**

Q.5 In a certain code language, 'don't worry you' is coded as 'ab kl gy' and 'you have no' is coded as 'gy ad mn'. How is 'you' coded in the given language?

Ans
✓ 1. gy
✗ 2. mn
✗ 3. ab
✗ 4. kl

Question ID : **630680377687**
Option 1 ID : **6306801471809**
Option 2 ID : **6306801471810**
Option 3 ID : **6306801471807**
Option 4 ID : **6306801471808**
Status : **Answered**
Chosen Option : **1**

FREE! Download SSC CGL, CHSL E-BOOKS CLICK HERE

CICK TO DOWNLOAD : SSC JUNIOR ENGINEER PDF NOTES

Q.6 L, A, N, T, E, R, and S are sitting around a circular table, facing the centre (not necessarily in the same order). L sits third to the right of E. E sits second to the right of T. S sits third to the left T. N sits third to the left of A.
Who is sitting to the immediate left of A?

Ans
✗ 1. E
✗ 2. T
✓ 3. L
✗ 4. N

Question ID : **630680377626**
Option 1 ID : **6306801471565**
Option 2 ID : **6306801471564**
Option 3 ID : **6306801471563**
Option 4 ID : **6306801471566**
Status : **Answered**
Chosen Option : **3**

Q.7 Select the set in which the numbers are related in the same way as are the numbers of the following sets.
(NOTE: Operations should be performed on the whole numbers, without breaking down the numbers into its constituent digits. E.g. 13 – Operations on 13 such as adding/subtracting/multiplying etc. to 13 can be performed. Breaking down 13 into 1 and 3 and then performing mathematical operations on 1 and 3 is not allowed.)
(48, 23, 47)
(22, 27, 38)

Ans
✗ 1. (14, 30, 41)
✗ 2. (26, 14, 32)
✓ 3. (16, 31, 39)
✗ 4. (18, 22, 28)

Question ID : **630680376818**
Option 1 ID : **6306801468337**
Option 2 ID : **6306801468336**
Option 3 ID : **6306801468335**
Option 4 ID : **6306801468338**
Status : **Not Answered**
Chosen Option : **--**

Q.8 उस सही विकल्प का चयन कीजिए जो निम्नलिखित शब्दों की व्यवस्था को तार्किक और सार्थक क्रम में दर्शाता है।
1. जड़
2. शाखा
3. टहनी
4. तना
5. पत्ती

Ans
✓ 1. 1, 4, 2, 3, 5
✗ 2. 1, 2, 5, 4, 3
✗ 3. 1, 3, 4, 5, 2
✗ 4. 1, 5, 3, 2, 4

Question ID : **630680565840**
Option 1 ID : **6306802212318**
Option 2 ID : **6306802212316**
Option 3 ID : **6306802212317**
Option 4 ID : **6306802212319**
Status : **Answered**
Chosen Option : **1**

FREE! Download SSC CGL, CHSL E-BOOKS CLICK HERE

CICK TO DOWNLOAD : SSC JUNIOR ENGINEER PDF NOTES

Q.9 **Read the given statements and conclusions carefully. You have to take the given statements to be true even if they seem to be at variance from commonly known facts. You have to decide which conclusion/s logically follow/s from the given statements.**

Statements: All lions are tigers. All lions are pigeons. All tigers are apes.

Conclusions:

(I) All pigeons are apes.

(II) At least some tigers are pigeons.

Ans
✔ 1. Only conclusion (II) follows.
✘ 2. Both conclusions (I) and (II) follow.
✘ 3. Only conclusion (I) follows.
✘ 4. Neither conclusion (I) nor (II) follows.

Question ID : **630680376865**
Option 1 ID : **6306801468524**
Option 2 ID : **6306801468526**
Option 3 ID : **6306801468523**
Option 4 ID : **6306801468525**
Status : **Answered**
Chosen Option : **2**

Q.10 **14 is related to 42 following a certain logic. Following the same logic, 25 is related to 75. To which of the following is 44 related, following the same logic?**

(NOTE: Operations should be performed on the whole numbers, without breaking down the numbers into its constituent digits. E.g. 13 – Operations on 13 such as adding/subtracting/multiplying etc. to 13 can be performed. Breaking down 13 into 1 and 3 and then performing mathematical operations on 1 and 3 is not allowed.)

Ans
✘ 1. 133
✔ 2. 132
✘ 3. 131
✘ 4. 134

Question ID : **630680407837**
Option 1 ID : **6306801590288**
Option 2 ID : **6306801590286**
Option 3 ID : **6306801590287**
Option 4 ID : **6306801590289**
Status : **Answered**
Chosen Option : **2**

Q.11 **What should come in place of the question mark (?) in the given series based on the English alphabetical order?**
YXB, FEI, MLP, TSW, AZD, ?

Ans
✔ 1. HGK
✘ 2. HKL
✘ 3. GKM
✘ 4. JKL

Question ID : **630680378629**
Option 1 ID : **6306801475565**
Option 2 ID : **6306801475564**
Option 3 ID : **6306801475563**
Option 4 ID : **6306801475566**
Status : **Answered**
Chosen Option : **1**

FREE! Download SSC CGL, CHSL E-BOOKS CLICK HERE

CICK TO DOWNLOAD : SSC JUNIOR ENGINEER PDF NOTES

Q.12 **13 is related to 190 following a certain logic. Following the same logic, 10 is related to 145. To which of the following is 20 related following the same logic?**
(NOTE: Operations should be performed on the whole numbers, without breaking down the numbers into their constituent digits. E.g. 13 – Operations on 13 such as adding / subtracting /multiplying to 13 can be performed. Breaking down 13 into 1 and 3 and then performing mathematical operations on 1 and 3 is not allowed.)

Ans
✔ 1. 295
✘ 2. 298
✘ 3. 290
✘ 4. 294

Question ID : **630680451709**
Option 1 ID : **6306801763922**
Option 2 ID : **6306801763923**
Option 3 ID : **6306801763924**
Option 4 ID : **6306801763925**
Status : **Answered**
Chosen Option : **1**

Q.13 **Pillar E is to the east of Pillar D. Pillar A is to the west of Pillar D. Pillar B is to the north of Pillar A. Pillar C is to the south of Pillar A. Pillar E is to the south of F. Pillar G is to the South of E. What is the position of Pillar F with respect to Pillar C?**

Ans
✘ 1. South - West
✘ 2. North
✔ 3. North – East
✘ 4. South

Question ID : **630680382481**
Option 1 ID : **6306801490842**
Option 2 ID : **6306801490839**
Option 3 ID : **6306801490840**
Option 4 ID : **6306801490841**
Status : **Answered**
Chosen Option : **3**

FREE! Download SSC CGL, CHSL E-BOOKS CLICK HERE

CICK TO DOWNLOAD : SSC JUNIOR ENGINEER PDF NOTES

Q.14

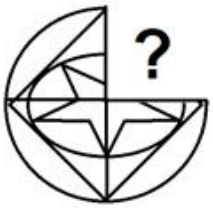

Select the option figure that will replace the question mark (?) in the figure given below to complete the pattern.

Ans

✔ 1. 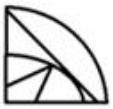

✘ 2. 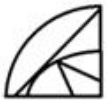

✘ 3. 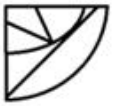

✘ 4. 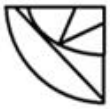

Question ID : **630680525604**
Option 1 ID : **6306802054503**
Option 2 ID : **6306802054500**
Option 3 ID : **6306802054501**
Option 4 ID : **6306802054502**
Status : **Answered**
Chosen Option : **1**

Q.15 What should come in place of the question mark (?) in the given series based on the English alphabetical order?
BFA, EIE, HLI, KOM, NRQ, ?

Ans

✘ 1. QVV

✔ 2. QUU

✘ 3. QUV

✘ 4. QVW

Question ID : **630680378786**
Option 1 ID : **6306801476193**
Option 2 ID : **6306801476192**
Option 3 ID : **6306801476191**
Option 4 ID : **6306801476194**
Status : **Answered**
Chosen Option : **2**

FREE! Download SSC CGL, CHSL E-BOOKS CLICK HERE

CICK TO DOWNLOAD : SSC JUNIOR ENGINEER PDF NOTES

Q.16 A, B, C, D, P, Q, and R are sitting around a circular table, facing the centre (not necessarily in the same order) .R sits fourth to the left of B. D sits second to the right of B.A is an immediate neighbour of B and D. Q sits third to the left of A.P is an immediate neighbour of Q and R.
Who is sitting third to the right of R?

Ans
✔ 1. C
✘ 2. A
✘ 3. D
✘ 4. Q

Question ID : **630680376656**
Option 1 ID : **6306801467688**
Option 2 ID : **6306801467690**
Option 3 ID : **6306801467687**
Option 4 ID : **6306801467689**
Status : **Answered**
Chosen Option : **1**

Q.17 The position(s) of how many letters will remain unchanged if each of the letters in the word REWINDS is arranged in the English alphabetical order?

Ans
✘ 1. Zero
✘ 2. Three
✔ 3. One
✘ 4. Two

Question ID : **630680396637**
Option 1 ID : **6306801546644**
Option 2 ID : **6306801546645**
Option 3 ID : **6306801546646**
Option 4 ID : **6306801546647**
Status : **Answered**
Chosen Option : **3**

Q.18 What should come in place of the question mark (?) in the given series based on the English alphabetical order?

TOJ, NID, HCX, BWR, ?

Ans
✔ 1. VQL
✘ 2. VLQ
✘ 3. QLV
✘ 4. QVL

Question ID : **630680528609**
Option 1 ID : **6306802066445**
Option 2 ID : **6306802066446**
Option 3 ID : **6306802066447**
Option 4 ID : **6306802066448**
Status : **Answered**
Chosen Option : **1**

FREE! Download SSC CGL, CHSL E-BOOKS CLICK HERE

CICK TO DOWNLOAD : SSC JUNIOR ENGINEER PDF NOTES

Q.19 **QTRU is related to SVTW in a certain way based on the English alphabetical order. In the same way, TWUX is related to VYWZ. To which of the following is LOMP related, following the same logic?**

Ans
- ✗ 1. NQRO
- ✓ 2. NQOR
- ✗ 3. QNOR
- ✗ 4. QNRO

Question ID : **630680376719**
Option 1 ID : **6306801467941**
Option 2 ID : **6306801467942**
Option 3 ID : **6306801467939**
Option 4 ID : **6306801467940**
Status : **Answered**
Chosen Option : **2**

Q.20 **MILK is related to OLPL in a certain way based on the English alphabetical order. In the same way, TILE is related to VLPF. To which of the following is STAR related, following the same logic?**

Ans
- ✗ 1. UWFS
- ✗ 2. VWES
- ✓ 3. UWES
- ✗ 4. VWFS

Question ID : **630680376879**
Option 1 ID : **6306801468580**
Option 2 ID : **6306801468582**
Option 3 ID : **6306801468581**
Option 4 ID : **6306801468579**
Status : **Answered**
Chosen Option : **3**

Q.21 **Ajay starts from his home and drives 5 km towards the south. He then takes a left turn, drives 6 km, turns right, and drives 4 km. He then takes a left turn and drives 5 km and reached his office.**
In which direction is the office with respect to his home?
(All turns are 90° turns only, unless specified.)

Ans
- ✓ 1. South-east
- ✗ 2. North-west
- ✗ 3. South-west
- ✗ 4. North-east

Question ID : **630680376872**
Option 1 ID : **6306801468552**
Option 2 ID : **6306801468553**
Option 3 ID : **6306801468554**
Option 4 ID : **6306801468551**
Status : **Answered**
Chosen Option : **1**

FREE! Download SSC CGL, CHSL E-BOOKS CLICK HERE

CICK TO DOWNLOAD : SSC JUNIOR ENGINEER PDF NOTES

Q.22 **'JK 2' is related to 'MN 12' in a certain way based on the English alphabetical and numerical order. In the same way, 'IJ 25' is related to 'LM 150'. To which of the following is 'RS 24' related following the same logic?**

Ans

✗ 1. TV 169

✗ 2. UV 169

✗ 3. TV 194

✓ 4. UV 144

Question ID : **630680377767**
Option 1 ID : **6306801472130**
Option 2 ID : **6306801472128**
Option 3 ID : **6306801472127**
Option 4 ID : **6306801472129**
Status : **Answered**
Chosen Option : **4**

Q.23

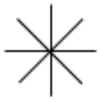

Select the option in which the given figure is embedded (rotation is NOT allowed).

Ans

✓ 1.

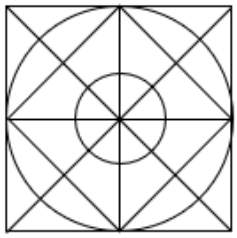

✗ 2.

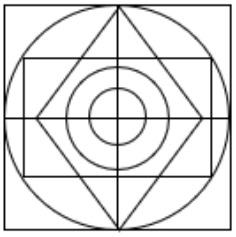

✗ 3.

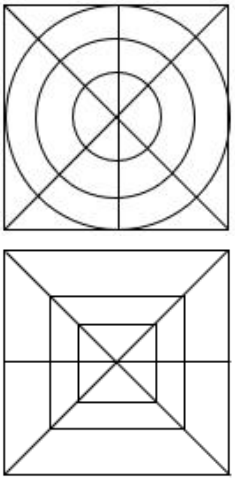

✗ 4.

Question ID : **630680422227**
Option 1 ID : **6306801647344**
Option 2 ID : **6306801647345**
Option 3 ID : **6306801647346**
Option 4 ID : **6306801647347**
Status : **Answered**
Chosen Option : **1**

FREE! Download SSC CGL, CHSL E-BOOKS CLICK HERE

CICK TO DOWNLOAD : SSC JUNIOR ENGINEER PDF NOTES

Q.24 What should come in place of the question mark (?) in the given series based on the English alphabetical order?
WLI, BJJ, GHK, LFL, QDM, ?

Ans
✔ 1. VBN
✘ 2. UCN
✘ 3. RBM
✘ 4. QBN

Question ID : **630680379364**
Option 1 ID : **6306801478500**
Option 2 ID : **6306801478501**
Option 3 ID : **6306801478502**
Option 4 ID : **6306801478499**
Status : **Answered**
Chosen Option : **1**

Q.25 इस प्रश्न में शब्दों का एक युग्म दिया गया है जो एक-दूसरे से एक निश्चित संबंध रखते हैं। समान संबंध रखने वाले शब्द-युग्म का चयन करें।

(शब्दों को सार्थक हिंदी शब्दों के रूप में माना जाना चाहिए और शब्द में अक्षरों की संख्या/व्यंजनों/स्वरों की संख्या के आधार पर शब्दों को एक दूसरे से संबंधित नहीं किया जाना चाहिए।)

करुणा : सहानुभूति (Compassion : Sympathy)

Ans
✘ 1. निर्बल : प्रबल (Feeble : Strong)
✘ 2. भव्य : नीरस (Gorgeous : Dull)
✔ 3. सुस्पष्ट : वाक्पटु (Lucid : Eloquent)
✘ 4. मजबूत बनाना : कमजोर करना (Consolidate : Weaken)

Question ID : **630680571434**
Option 1 ID : **6306802234774**
Option 2 ID : **6306802234775**
Option 3 ID : **6306802234776**
Option 4 ID : **6306802234773**
Status : **Answered**
Chosen Option : **1**

Q.26 What should come in place of the question mark (?) in the given series based on the English alphabetical order?
HXK, GWL, FVM, EUN, ?

Ans
✘ 1. ORP
✘ 2. FTO
✘ 3. DRO
✔ 4. DTO

Question ID : **630680378953**
Option 1 ID : **6306801476862**
Option 2 ID : **6306801476859**
Option 3 ID : **6306801476861**
Option 4 ID : **6306801476860**
Status : **Answered**
Chosen Option : **4**

FREE! Download SSC CGL, CHSL E-BOOKS CLICK HERE

CICK TO DOWNLOAD : SSC JUNIOR ENGINEER PDF NOTES

Q.27 **SX 27 is related to ZE 9 in a certain way. In the same way, KP 72 is related to RW 24. To which of the following is FK 3 related, following the same logic?**

Ans
- ✗ 1. NT 9
- ✗ 2. NS 1
- ✓ 3. MR 1
- ✗ 4. MP 9

Question ID : **630680395313**
Option 1 ID : **6306801541456**
Option 2 ID : **6306801541457**
Option 3 ID : **6306801541459**
Option 4 ID : **6306801541458**
Status : **Answered**
Chosen Option : **3**

Q.28 **In a certain code language, 'VALUES' is coded as '13579$' and 'VALUED' is coded as '573#91'. What is the code for 'D' in the given code language?**

Ans
- ✓ 1. #
- ✗ 2. 1
- ✗ 3. 9
- ✗ 4. $

Question ID : **630680384344**
Option 1 ID : **6306801498265**
Option 2 ID : **6306801498263**
Option 3 ID : **6306801498262**
Option 4 ID : **6306801498264**
Status : **Answered**
Chosen Option : **1**

Q.29 **In a certain code language, 'RICE' is coded as '5379' and 'COLD' is coded as '8432'. What is the code for 'C' in the given code language?**

Ans
- ✓ 1. 3
- ✗ 2. 2
- ✗ 3. 4
- ✗ 4. 5

Question ID : **630680377190**
Option 1 ID : **6306801469823**
Option 2 ID : **6306801469825**
Option 3 ID : **6306801469824**
Option 4 ID : **6306801469826**
Status : **Answered**
Chosen Option : **1**

FREE! Download SSC CGL, CHSL E-BOOKS CLICK HERE

CICK TO DOWNLOAD : SSC JUNIOR ENGINEER PDF NOTES

Q.30 Six babies Ria, Sia, Tia, Urja, Vani and Winnie are born one after the other but not necessarily in the same order. All of them were born in different cities. Only two babies were born before the one who was born in Raipur. Only one baby was born between Sia, who was born in Delhi and the baby born in Raipur. Tia was born before Urja and just after the baby born in Haridwar. Tia was not born in Raipur. Ria was born in Bhopal and just before Vani. Tia was born immediately before the baby born in Ballia. Winnie was not born in Pune.
Which baby was born in Raipur?

Ans
✗ 1. Urja
✓ 2. Vani
✗ 3. Tia
✗ 4. Ria

Question ID : **630680521123**
Option 1 ID : **6306802036920**
Option 2 ID : **6306802036919**
Option 3 ID : **6306802036918**
Option 4 ID : **6306802036917**
Status : **Not Answered**
Chosen Option : **--**

Q.31 What will come in place of the question mark (?) in the following equation if '+' and '–' are interchanged and '×' and '÷' are interchanged?
33 × 3 ÷ 2 + 10 – 5 = ?

Ans
✗ 1. 14
✓ 2. 17
✗ 3. 15
✗ 4. 16

Question ID : **630680377837**
Option 1 ID : **6306801472407**
Option 2 ID : **6306801472410**
Option 3 ID : **6306801472408**
Option 4 ID : **6306801472409**
Status : **Answered**
Chosen Option : **2**

Q.32 What will come in place of the question mark (?) in the following equation if '+' and '–' are interchanged and '×' and '÷' are interchanged?
13 ÷ 2 – 15 + 120 × 4 = ?

Ans
✗ 1. 7
✓ 2. 11
✗ 3. 15
✗ 4. 13

Question ID : **630680376799**
Option 1 ID : **6306801468259**
Option 2 ID : **6306801468260**
Option 3 ID : **6306801468262**
Option 4 ID : **6306801468261**
Status : **Answered**
Chosen Option : **2**

FREE! Download SSC CGL, CHSL E-BOOKS CLICK HERE

CICK TO DOWNLOAD : SSC JUNIOR ENGINEER PDF NOTES

Q.33 **What should come in place of the question mark (?) in the given series based on the English alphabetical order?**

MQU, JRT, GSS, DTR, ?

Ans
✔ 1. AUQ
✘ 2. ATQ
✘ 3. BUQ
✘ 4. AUP

Question ID : **630680387611**
Option 1 ID : **6306801511111**
Option 2 ID : **6306801511110**
Option 3 ID : **6306801511113**
Option 4 ID : **6306801511112**
Status : **Answered**
Chosen Option : **1**

Q.34 **In a certain code language, 'PFE' is coded as '54' and 'NUJ' is coded as '36'. What is the code for 'AZL' in the given language?**

Ans
✘ 1. 51
✘ 2. 53
✔ 3. 42
✘ 4. 47

Question ID : **630680375914**
Option 1 ID : **6306801464729**
Option 2 ID : **6306801464730**
Option 3 ID : **6306801464727**
Option 4 ID : **6306801464728**
Status : **Not Answered**
Chosen Option : **--**

Q.35 **What will come in place of the question mark (?) in the following equation if '÷' and '×' are interchanged?**
39 + 27 ÷ 108 × 9 – 16 = ?

Ans
✘ 1. 351
✘ 2. 342
✔ 3. 347
✘ 4. 339

Question ID : **630680376977**
Option 1 ID : **6306801468971**
Option 2 ID : **6306801468973**
Option 3 ID : **6306801468972**
Option 4 ID : **6306801468974**
Status : **Answered**
Chosen Option : **3**

FREE! Download SSC CGL, CHSL E-BOOKS CLICK HERE

CICK TO DOWNLOAD : SSC JUNIOR ENGINEER PDF NOTES

Q.36 **Read the given statements and conclusions carefully. Assuming that the information given in the statements is true, even if it appears to be at variance with commonly known facts, decide which of the given conclusions logically follow(s) from the statements.**
Statements: Some bikes are trucks. All trucks are planes.
Conclusion 1: Some bikes are planes.
Conclusion 2: No truck is a bike.

Ans
✔ 1. Only conclusion (1) follows
✘ 2. Both conclusion (1) and conclusion (2) follow
✘ 3. None of the conclusions follow
✘ 4. Only conclusion (2) follows

Question ID : **630680381548**
Option 1 ID : **6306801487123**
Option 2 ID : **6306801487125**
Option 3 ID : **6306801487126**
Option 4 ID : **6306801487124**
Status : **Answered**
Chosen Option : **1**

Q.37 **Select the set in which the numbers are related in the same way as are the numbers of the following sets.**
(NOTE : Operations should be performed on the whole numbers, without breaking down the numbers into its constituent digits. E.g. 13 – Operations on 13 such as adding /subtracting /multiplying etc. to 13 can be performed. Breaking down 13 into 1 and 3 and then performing mathematical operations on 1 and 3 is not allowed)
(5, 20)
(10, 90)

Ans
✔ 1. (9, 72)
✘ 2. (8, 40)
✘ 3. (7, 49)
✘ 4. (6, 24)

Question ID : **630680375855**
Option 1 ID : **6306801464494**
Option 2 ID : **6306801464493**
Option 3 ID : **6306801464492**
Option 4 ID : **6306801464491**
Status : **Answered**
Chosen Option : **1**

FREE! Download SSC CGL, CHSL E-BOOKS CLICK HERE

CICK TO DOWNLOAD : SSC JUNIOR ENGINEER PDF NOTES

Q.38

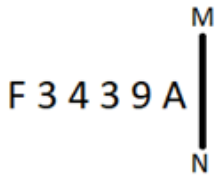

Select the correct mirror image of the given figure when the mirror is placed at MN as shown below.

Ans

✗ 1. 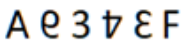

✗ 2. 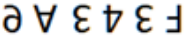

✓ 3. 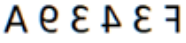

✗ 4. 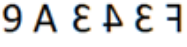

Question ID : **630680524862**
Option 1 ID : **6306802051550**
Option 2 ID : **6306802051549**
Option 3 ID : **6306802051548**
Option 4 ID : **6306802051547**
Status : **Answered**
Chosen Option : **3**

Q.39 **The position(s) of how many letters will remain unchanged if each of the letters in the word SHORTEN is arranged in the English alphabetical order?**

Ans

✗ 1. Two

✗ 2. Three

✓ 3. One

✗ 4. Zero

Question ID : **630680396644**
Option 1 ID : **6306801546668**
Option 2 ID : **6306801546669**
Option 3 ID : **6306801546670**
Option 4 ID : **6306801546671**
Status : **Answered**
Chosen Option : **3**

FREE! Download SSC CGL, CHSL E-BOOKS CLICK HERE

CICK TO DOWNLOAD : SSC JUNIOR ENGINEER PDF NOTES

Q.40

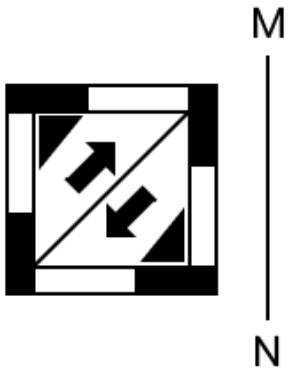

Select the correct mirror image of the given figure when the mirror is placed at MN as shown below.

Ans

✗ 1.

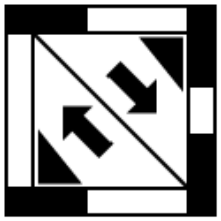

✗ 2.

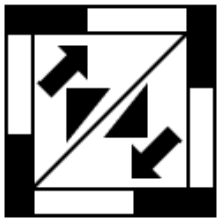

✓ 3.

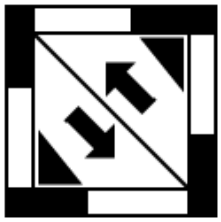

✗ 4.

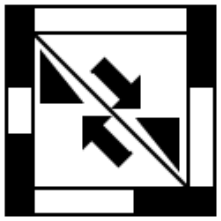

Question ID : **630680456659**
Option 1 ID : **6306801783599**
Option 2 ID : **6306801783600**
Option 3 ID : **6306801783601**
Option 4 ID : **6306801783602**
Status : **Answered**
Chosen Option : **3**

FREE! Download SSC CGL, CHSL E-BOOKS CLICK HERE

CICK TO DOWNLOAD : SSC JUNIOR ENGINEER PDF NOTES

Q.41 What should come in place of the question mark (?) in the given series?
16, 25, 34, 43, 52, ?

Ans
✗ 1. 62
✗ 2. 69
✗ 3. 60
✓ 4. 61

Question ID : **630680377842**
Option 1 ID : **6306801472430**
Option 2 ID : **6306801472427**
Option 3 ID : **6306801472428**
Option 4 ID : **6306801472429**
Status : **Answered**
Chosen Option : **4**

Q.42 उस विकल्प का चयन कीजिए जो निम्नलिखित शब्दों के सार्थक और तार्किक क्रम-विन्यास को दर्शाता है।

1. डॉक्टर
2. इलाज
3. दुर्घटना
4. चोट
5. दवा

Ans
✗ 1. 1, 3, 2, 4, 5
✗ 2. 2, 1, 5, 4, 3
✓ 3. 3, 4, 1, 5, 2
✗ 4. 4, 1, 3, 2, 5

Question ID : **630680404454**
Option 1 ID : **6306801577316**
Option 2 ID : **6306801577317**
Option 3 ID : **6306801577318**
Option 4 ID : **6306801577319**
Status : **Answered**
Chosen Option : **3**

Q.43

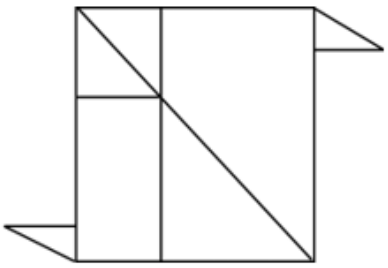

How many triangles are there in the given figure?

Ans
✗ 1. 10
✗ 2. 8
✓ 3. 7
✗ 4. 9

Question ID : **630680524414**
Option 1 ID : **6306802049758**
Option 2 ID : **6306802049756**
Option 3 ID : **6306802049755**
Option 4 ID : **6306802049757**
Status : **Answered**
Chosen Option : **3**

FREE! Download SSC CGL, CHSL E-BOOKS CLICK HERE

CICK TO DOWNLOAD : SSC JUNIOR ENGINEER PDF NOTES

Q.44

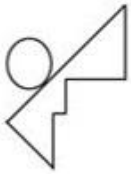

Select the option in which the given figure is embedded (rotation is NOT allowed).

Ans

✗ 1.

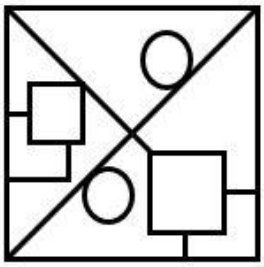

✗ 2.

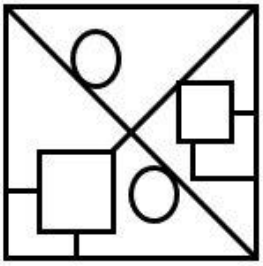

✗ 3.

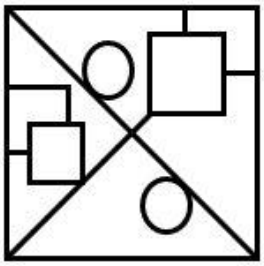

✓ 4.

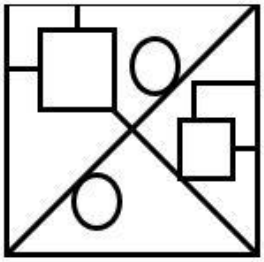

Question ID : **630680524472**
Option 1 ID : **6306802049989**
Option 2 ID : **6306802049990**
Option 3 ID : **6306802049987**
Option 4 ID : **6306802049988**
Status : **Answered**
Chosen Option : **4**

FREE! Download SSC CGL, CHSL E-BOOKS CLICK HERE

CICK TO DOWNLOAD : SSC JUNIOR ENGINEER PDF NOTES

Q.45

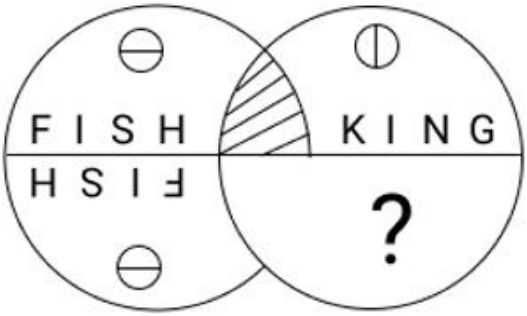

Select the figure from the options that can replace the question mark (?) and complete the given pattern.

Ans

✗ 1.
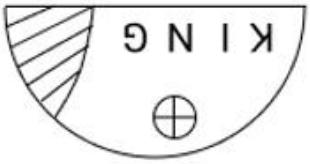

✓ 2.
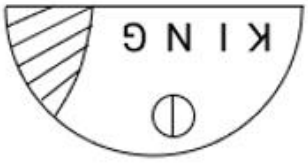

✗ 3.
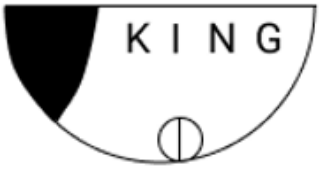

✗ 4.
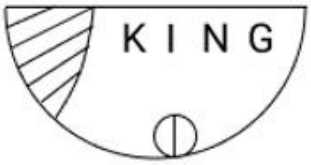

Question ID : **630680524807**
Option 1 ID : **6306802051330**
Option 2 ID : **6306802051327**
Option 3 ID : **6306802051329**
Option 4 ID : **6306802051328**
Status : **Answered**
Chosen Option : **2**

Q.46 **126 is related to 135 following a certain logic. Following the same logic, 214 is related to 223. To which of the following is 425 related following the same logic?**

(NOTE: Operations should be performed on the whole numbers, without breaking down the numbers into its constituent digits. E.g. 13 – Operations on 13 such as adding /subtracting /multiplying etc. to 13 can be performed. Breaking down 13 into 1 and 3 and then performing mathematical operations on 1 and 3 is not allowed.)

Ans
✗ 1. 424
✓ 2. 434
✗ 3. 444
✗ 4. 454

Question ID : **630680396929**
Option 1 ID : **6306801547780**
Option 2 ID : **6306801547781**
Option 3 ID : **6306801547782**
Option 4 ID : **6306801547783**
Status : **Answered**
Chosen Option : **2**

FREE! Download SSC CGL, CHSL E-BOOKS CLICK HERE

CICK TO DOWNLOAD : SSC JUNIOR ENGINEER PDF NOTES

Q.47 In a certain code language,
'A + B' means 'A is the mother of B',
'A − B' means 'A is the brother of B',
'A × B' means 'A is the sister of B', and
'A ÷ B' means 'A is the husband of B'.
How is K related to L if 'L + A − B ÷ K × G + F'?

Ans
✔ 1. Son's wife
✘ 2. Daughter's daughter
✘ 3. Daughter
✘ 4. Son's daughter

Question ID : **630680378718**
Option 1 ID : **6306801475922**
Option 2 ID : **6306801475921**
Option 3 ID : **6306801475920**
Option 4 ID : **6306801475919**
Status : **Answered**
Chosen Option : **1**

Q.48 If 'A' stands for '÷', 'B' stands for '×', 'C' stands for '+' and 'D' stands for '−', what will come in place of the question mark '?' in the following equation?

24 B 12 D 39 A 13 C 15 = ?

Ans
✘ 1. 310
✔ 2. 300
✘ 3. 299
✘ 4. 295

Question ID : **630680502798**
Option 1 ID : **6306801964773**
Option 2 ID : **6306801964774**
Option 3 ID : **6306801964775**
Option 4 ID : **6306801964776**
Status : **Answered**
Chosen Option : **2**

Q.49 ZX 9 is related to ML 3 in a certain way. In the same way, VT 12 is related to KJ 4. To which of the following is RP 15 related, following the same logic?

Ans
✘ 1. HE 7
✘ 2. HR 8
✘ 3. JH 6
✔ 4. IH 5

Question ID : **630680387607**
Option 1 ID : **6306801511094**
Option 2 ID : **6306801511095**
Option 3 ID : **6306801511096**
Option 4 ID : **6306801511097**
Status : **Answered**
Chosen Option : **4**

FREE! Download SSC CGL, CHSL E-BOOKS CLICK HERE

CICK TO DOWNLOAD : SSC JUNIOR ENGINEER PDF NOTES

Q.50 **OTNQ is related to SXRU in a certain way based on the English alphabetical order. In the same way, JOIL is related to NSMP. To which of the following is MRLO related, following the same logic?**

Ans
- ✗ 1. VQSP
- ✗ 2. VQPS
- ✓ 3. QVPS
- ✗ 4. QVSP

Question ID : **630680379502**
Option 1 ID : **6306801479051**
Option 2 ID : **6306801479052**
Option 3 ID : **6306801479054**
Option 4 ID : **6306801479053**
Status : **Answered**
Chosen Option : **3**

Section : **General Awareness**

Q.1 **In which of the following forms of government does the executive enjoy the right to dissolve the Legislature?**

Ans
- ✗ 1. Presidential form of government
- ✗ 2. Totalitarian government
- ✓ 3. Parliamentary form of government
- ✗ 4. Oligarchy

Question ID : **630680409036**
Option 1 ID : **6306801595069**
Option 2 ID : **6306801595070**
Option 3 ID : **6306801595071**
Option 4 ID : **6306801595072**
Status : **Answered**
Chosen Option : **3**

Q.2 **Most seawater has about how much salt in every 1,000 g (about a litre) of water?**

Ans
- ✗ 1. 100 g
- ✗ 2. 200 g
- ✗ 3. 15 g
- ✓ 4. 35 g

Question ID : **630680615269**
Option 1 ID : **6306802407750**
Option 2 ID : **6306802407751**
Option 3 ID : **6306802407752**
Option 4 ID : **6306802407753**
Status : **Not Answered**
Chosen Option : **--**

FREE! Download SSC CGL, CHSL E-BOOKS CLICK HERE

CICK TO DOWNLOAD : SSC JUNIOR ENGINEER PDF NOTES

Q.3 What does the term 'e-commerce' refer to?

Ans
- ✗ 1. Trading of commodities
- ✓ 2. Buying and selling of goods and services over the internet
- ✗ 3. Exchange of goods for services
- ✗ 4. Government-regulated commerce

Question ID : **630680460237**
Option 1 ID : **6306801797394**
Option 2 ID : **6306801797395**
Option 3 ID : **6306801797396**
Option 4 ID : **6306801797397**
Status : **Answered**
Chosen Option : **2**

Q.4 Which of the following dimensions of liberty is NOT mentioned in the Preamble of the Constitution of India?

Ans
- ✗ 1. Belief
- ✓ 2. Opportunity
- ✗ 3. Thought
- ✗ 4. Expression

Question ID : **630680411415**
Option 1 ID : **6306801604499**
Option 2 ID : **6306801604498**
Option 3 ID : **6306801604496**
Option 4 ID : **6306801604497**
Status : **Answered**
Chosen Option : **2**

Q.5 Since the attraction between molecules of gas is very low, what benefit do we get from this property of gas?

Ans
- ✓ 1. Compressed and stored in smaller cylinders
- ✗ 2. Burns easily
- ✗ 3. Does not move from one place to another
- ✗ 4. Does not change their shape easily

Question ID : **630680402649**
Option 1 ID : **6306801570195**
Option 2 ID : **6306801570196**
Option 3 ID : **6306801570197**
Option 4 ID : **6306801570198**
Status : **Answered**
Chosen Option : **1**

FREE! Download SSC CGL, CHSL E-BOOKS CLICK HERE

CICK TO DOWNLOAD : SSC JUNIOR ENGINEER PDF NOTES

Q.6 **Which phylum of the animal kingdom is made up of segmented insects like earthworms?**

Ans
- ✔ 1. Annelida
- ✘ 2. Porifera
- ✘ 3. Nematoda
- ✘ 4. Platyhelminthes

Question ID : **630680404147**
Option 1 ID : **6306801576077**
Option 2 ID : **6306801576076**
Option 3 ID : **6306801576074**
Option 4 ID : **6306801576075**
Status : **Not Attempted and Marked For Review**
Chosen Option : **--**

Q.7 **Who among the following was an Anglo-Indian teacher of the Hindu college of Calcutta to initiate the Young Bengal Movement?**

Ans
- ✘ 1. Charles wilkins
- ✘ 2. David Hare
- ✔ 3. Henry Vivian Derozio
- ✘ 4. Henry Colbert

Question ID : **630680511587**
Option 1 ID : **6306801999471**
Option 2 ID : **6306801999472**
Option 3 ID : **6306801999473**
Option 4 ID : **6306801999470**
Status : **Not Answered**
Chosen Option : **--**

Q.8 **Olefiant gas belongs to which of the following functional groups?**

Ans
- ✘ 1. Ketone
- ✘ 2. Halo alkane
- ✔ 3. Alkenes
- ✘ 4. Alkynes

Question ID : **630680403007**
Option 1 ID : **6306801571601**
Option 2 ID : **6306801571599**
Option 3 ID : **6306801571600**
Option 4 ID : **6306801571602**
Status : **Not Answered**
Chosen Option : **--**

FREE! Download SSC CGL, CHSL E-BOOKS CLICK HERE

CICK TO DOWNLOAD : SSC JUNIOR ENGINEER PDF NOTES

Q.9 **What is the name of the scheme under which the Government of India has planned to provide skill training for 2 crore women as announced in August 2023?**

Ans
- ✗ 1. Ladli Beti
- ✗ 2. Sudarshna Scheme
- ✓ 3. Lakhpati Didi
- ✗ 4. Meri Behan

Question ID : **630680453652**
Option 1 ID : **6306801771612**
Option 2 ID : **6306801771613**
Option 3 ID : **6306801771614**
Option 4 ID : **6306801771615**
Status : **Not Attempted and Marked For Review**
Chosen Option : **--**

Q.10 **Which of the following statements is/are correct?**
I.M0 is called broad money
II.M1 is called narrow money
III.M0 = Currency in Circulation + Bankers' Deposits with RBI + 'Other' Deposits with RBI

Ans
- ✗ 1. Only I
- ✓ 2. Only II and III
- ✗ 3. Only I and III
- ✗ 4. Only III

Question ID : **630680512401**
Option 1 ID : **6306802002574**
Option 2 ID : **6306802002576**
Option 3 ID : **6306802002577**
Option 4 ID : **6306802002575**
Status : **Not Answered**
Chosen Option : **--**

Q.11 **Who was appointed as the first woman Chair person of the Railway Board by the Government of India on 31 August 2023?**

Ans
- ✗ 1. Kanchan Chaudhary
- ✗ 2. Smriti Zubin Irani
- ✓ 3. Jaya Verma Sinha
- ✗ 4. Pooja Gupta

Question ID : **630680804276**
Option 1 ID : **6306803150838**
Option 2 ID : **6306803150835**
Option 3 ID : **6306803150836**
Option 4 ID : **6306803150837**
Status : **Answered**
Chosen Option : **3**

FREE! Download SSC CGL, CHSL E-BOOKS CLICK HERE

CICK TO DOWNLOAD : SSC JUNIOR ENGINEER PDF NOTES

Q.12 Which chemical reaction occurs when you mix vinegar (acetic acid) and baking soda (sodium bicarbonate)?

Ans
✗ 1. Oxidation
✗ 2. Precipitation
✓ 3. Neutralisation
✗ 4. Combustion

Question ID : **630680412111**
Option 1 ID : **6306801607267**
Option 2 ID : **6306801607268**
Option 3 ID : **6306801607269**
Option 4 ID : **6306801607270**
Status : **Not Attempted and Marked For Review**
Chosen Option : **--**

Q.13 Why cannot we write the chemical formula of a compound formed by chlorine and sodium as ClNa instead of NaCl?

Ans
✓ 1. The rule is to write the name of the metal first.
✗ 2. Both the formulas are correct.
✗ 3. Chlorine is lighter, hence is written at the end.
✗ 4. Chlorine is yellow in colour.

Question ID : **630680401855**
Option 1 ID : **6306801567190**
Option 2 ID : **6306801567191**
Option 3 ID : **6306801567192**
Option 4 ID : **6306801567193**
Status : **Answered**
Chosen Option : **1**

Q.14 On 1st September 2023, who was appointed as Chairman and CEO of Railway Board?

Ans
✗ 1. Naresh Lalwani
✗ 2. Amar Dwivedi
✗ 3. Manoj Sharma
✓ 4. Jaya Verma Sinha

Question ID : **630680493796**
Option 1 ID : **6306801928913**
Option 2 ID : **6306801928914**
Option 3 ID : **6306801928915**
Option 4 ID : **6306801928916**
Status : **Answered**
Chosen Option : **4**

Q.15 According to the Preamble, what does the promotion of fraternity assure?

Ans
✓ 1. Unity and integrity of the nation
✗ 2. Economic opportunities
✗ 3. Thought, expression, belief, faith and worship
✗ 4. Allows all to profess, preach and practice any religion

Question ID : **630680804338**
Option 1 ID : **6306803151084**
Option 2 ID : **6306803151085**
Option 3 ID : **6306803151083**
Option 4 ID : **6306803151086**
Status : **Answered**
Chosen Option : **1**

FREE! Download SSC CGL, CHSL E-BOOKS CLICK HERE

CICK TO DOWNLOAD : SSC JUNIOR ENGINEER PDF NOTES

Q.16 The Assam Darrang and Lakhimpur Districts (Assimilation of Laws on State Subjects) (Repealing) Act, 2022, received the Governor's assent in _____.

Ans
✗ 1. April 2023
✗ 2. March 2023
✓ 3. February 2023
✗ 4. January 2023

Question ID : **630680513774**
Option 1 ID : **6306802007721**
Option 2 ID : **6306802007722**
Option 3 ID : **6306802007724**
Option 4 ID : **6306802007723**
Status : **Not Answered**
Chosen Option : **--**

Q.17 Hemant Chauhan, who received the Padma Shri in 2023, is associated with:

Ans
✗ 1. Kannada music
✗ 2. Telugu music
✓ 3. Gujarati music
✗ 4. Bengali music

Question ID : **630680454080**
Option 1 ID : **6306801773258**
Option 2 ID : **6306801773257**
Option 3 ID : **6306801773255**
Option 4 ID : **6306801773256**
Status : **Not Answered**
Chosen Option : **--**

Q.18 Which of the following locations is known for lignite coal production?

Ans
✓ 1. Neyveli
✗ 2. Korba
✗ 3. Talcher
✗ 4. Bokaro

Question ID : **630680510932**
Option 1 ID : **6306801996861**
Option 2 ID : **6306801996858**
Option 3 ID : **6306801996860**
Option 4 ID : **6306801996859**
Status : **Not Answered**
Chosen Option : **--**

Q.19 Which of the following animals are endemic to Australia?

Ans
✗ 1. Dog
✗ 2. Elephant
✓ 3. Kangaroo
✗ 4. Giant Panda

Question ID : **630680539379**
Option 1 ID : **6306802108646**
Option 2 ID : **6306802108645**
Option 3 ID : **6306802108647**
Option 4 ID : **6306802108644**
Status : **Answered**
Chosen Option : **3**

FREE! Download SSC CGL, CHSL E-BOOKS CLICK HERE

CICK TO DOWNLOAD : SSC JUNIOR ENGINEER PDF NOTES

Q.20 **In which of the following cities of India was the 1st Mayor's Trophy International Grandmaster Chess Tournament - 2023 organised?**

Ans
- ✗ 1. Panaji
- ✗ 2. Patna
- ✓ 3. Indore
- ✗ 4. Chennai

Question ID : **630680460163**
Option 1 ID : **6306801797098**
Option 2 ID : **6306801797099**
Option 3 ID : **6306801797100**
Option 4 ID : **6306801797101**
Status : **Not Answered**
Chosen Option : **--**

Q.21 **What is the term for the process of water loss from plant leaves through tiny openings called stomata?**

Ans
- ✗ 1. Photosynthesis
- ✓ 2. Transpiration
- ✗ 3. Respiration
- ✗ 4. Germination

Question ID : **630680701427**
Option 1 ID : **6306802747645**
Option 2 ID : **6306802747646**
Option 3 ID : **6306802747647**
Option 4 ID : **6306802747648**
Status : **Answered**
Chosen Option : **2**

Q.22 **Which of the following organisms belong to the Phylum Protozoa?**

Ans
- ✗ 1. Amoeba, Paramecium, Taenia
- ✗ 2. Euglena, Paramecium, Jelly fish
- ✓ 3. Amoeba, Paramecium, Plasmodium
- ✗ 4. Amoeba, Paramecium, Jelly fish

Question ID : **630680542131**
Option 1 ID : **6306802119468**
Option 2 ID : **6306802119467**
Option 3 ID : **6306802119466**
Option 4 ID : **6306802119465**
Status : **Answered**
Chosen Option : **3**

Q.23 **In 2001, Eric A Cornell along with which two scientists received the Nobel Prize in Physics for achieving 'Bose-Einstein Condensation'?**

Ans
- ✓ 1. Wolfgang Ketterle and Carl E Wieman
- ✗ 2. William Crookes and Gemma Stephenson
- ✗ 3. Sergei Winogradsky and Arieh Warshel
- ✗ 4. Frank Wilczek and Harold Urey

Question ID : **630680403646**
Option 1 ID : **6306801574074**
Option 2 ID : **6306801574075**
Option 3 ID : **6306801574077**
Option 4 ID : **6306801574076**
Status : **Not Answered**
Chosen Option : **--**

FREE! Download SSC CGL, CHSL E-BOOKS CLICK HERE

CICK TO DOWNLOAD : SSC JUNIOR ENGINEER PDF NOTES

Q.24 **Sahil Sarabhai is standing in the middle. On one side, his wife Monisha is pulling him with a force of 100 N eastward, whereas his mother, Maya is pulling him with a force of 150 N westward. What will be the net force on Sahil and towards whom will he move in the end if at all?**

Ans
✗ 1. 50N, Monisha
✗ 2. 250N, will not move
✓ 3. 50N, Maya
✗ 4. −50N, Maya

Question ID : **630680401759**
Option 1 ID : **6306801566802**
Option 2 ID : **6306801566803**
Option 3 ID : **6306801566804**
Option 4 ID : **6306801566805**
Status : **Not Answered**
Chosen Option : **--**

Q.25 **According to Census of India 1901, what was the total population of India?**

Ans
✓ 1. 238.40 million
✗ 2. 360.23 million
✗ 3. 620.12 million
✗ 4. 845.80 million

Question ID : **630680477337**
Option 1 ID : **6306801864505**
Option 2 ID : **6306801864506**
Option 3 ID : **6306801864507**
Option 4 ID : **6306801864508**
Status : **Answered**
Chosen Option : **4**

Q.26 **Swaran Singh Committee was established by the government under which Prime Minister in 1976 to make recommendations regarding fundamental duties?**

Ans
✗ 1. Morarji Desai
✓ 2. Indira Gandhi
✗ 3. Jayaprakash Narayan
✗ 4. Chaudhary Charan Singh

Question ID : **630680493475**
Option 1 ID : **6306801927639**
Option 2 ID : **6306801927640**
Option 3 ID : **6306801927641**
Option 4 ID : **6306801927642**
Status : **Not Answered**
Chosen Option : **--**

FREE! Download SSC CGL, CHSL E-BOOKS CLICK HERE

CICK TO DOWNLOAD : SSC JUNIOR ENGINEER PDF NOTES

Q.27 The _____ is famous for 'Karewa' formations.

Ans
✗ 1. Coromandel Coast
✗ 2. Thar Desert
✓ 3. Kashmir Himalayas
✗ 4. Rann of Kutch

Question ID : **630680511007**
Option 1 ID : **6306801997159**
Option 2 ID : **6306801997158**
Option 3 ID : **6306801997161**
Option 4 ID : **6306801997160**
Status : **Not Answered**
Chosen Option : **--**

Q.28 What percentage of women were nominated to the panel of Vice-Chairpersons in the Upper House on 20 July 2023?

Ans
✗ 1. 15%
✗ 2. 25%
✓ 3. 50%
✗ 4. 75%

Question ID : **630680411232**
Option 1 ID : **6306801603680**
Option 2 ID : **6306801603681**
Option 3 ID : **6306801603682**
Option 4 ID : **6306801603683**
Status : **Answered**
Chosen Option : **1**

Q.29 Manish Desai was in the news for taking charge of which post in the Press Information Bureau in September 2023?

Ans
✓ 1. Principal Director General
✗ 2. Deputy Director
✗ 3. Additional Director General
✗ 4. Joint Director

Question ID : **630680412692**
Option 1 ID : **6306801609591**
Option 2 ID : **6306801609592**
Option 3 ID : **6306801609593**
Option 4 ID : **6306801609594**
Status : **Answered**
Chosen Option : **3**

Q.30 What is the chemical formula for ammonia?

Ans
✗ 1. H_2O
✗ 2. CO_2
✗ 3. NaCl
✓ 4. NH_3

Question ID : **630680407991**
Option 1 ID : **6306801590882**
Option 2 ID : **6306801590883**
Option 3 ID : **6306801590885**
Option 4 ID : **6306801590884**
Status : **Answered**
Chosen Option : **4**

FREE! Download SSC CGL, CHSL E-BOOKS CLICK HERE

CICK TO DOWNLOAD : SSC JUNIOR ENGINEER PDF NOTES

Q.31 Which keyboard shortcut can be used to Print the Microsoft Word document?

Ans
✔ 1. Ctrl + P
✘ 2. Ctrl + S
✘ 3. Ctrl + V
✘ 4. Ctrl + Z

Question ID : **630680571787**
Option 1 ID : **6306802236046**
Option 2 ID : **6306802236047**
Option 3 ID : **6306802236048**
Option 4 ID : **6306802236049**
Status : **Answered**
Chosen Option : **1**

Q.32 When did the new judicial system of setting up two courts (Criminal and civil) in each district start?

Ans
✔ 1. 1772 C.E.
✘ 2. 1756 C.E.
✘ 3. 1773 C.E.
✘ 4. 1774 C.E.

Question ID : **630680511549**
Option 1 ID : **6306801999319**
Option 2 ID : **6306801999318**
Option 3 ID : **6306801999320**
Option 4 ID : **6306801999321**
Status : **Not Answered**
Chosen Option : **--**

Q.33 Who among the following was forced to leave his ancestral throne due to the invasion of the Uzbeks?

Ans
✘ 1. Shershah Suri
✘ 2. Daulat Khan Lodi
✔ 3. Babur
✘ 4. Genghis Khan

Question ID : **630680511626**
Option 1 ID : **6306801999629**
Option 2 ID : **6306801999627**
Option 3 ID : **6306801999628**
Option 4 ID : **6306801999626**
Status : **Not Answered**
Chosen Option : **--**

FREE! Download SSC CGL, CHSL E-BOOKS CLICK HERE

CICK TO DOWNLOAD : SSC JUNIOR ENGINEER PDF NOTES

Q.34 **One characteristic of viruses is that they do not show any signs of life unless they enter a living host and start multiplying using the host's cell. What is the main reason behind this?**

Ans
✗ 1. They camouflage themselves as non-living to find a host.
✓ 2. They lack cell membrane and other organelles.
✗ 3. They lack DNA.
✗ 4. They need heat of the hosts body to multiply.

Question ID : **630680403322**
Option 1 ID : **6306801572797**
Option 2 ID : **6306801572798**
Option 3 ID : **6306801572799**
Option 4 ID : **6306801572800**
Status : **Answered**
Chosen Option : **1**

Q.35 **Which of the following organisations was founded by Jyotiba Phule to propagate caste equality?**

Ans
✓ 1. Satyashodhak Samaj
✗ 2. Prarthana Samaj
✗ 3. Vedanta Samaj
✗ 4. Brahmo Samaj

Question ID : **630680572362**
Option 1 ID : **6306802238288**
Option 2 ID : **6306802238289**
Option 3 ID : **6306802238290**
Option 4 ID : **6306802238291**
Status : **Not Answered**
Chosen Option : **--**

Q.36 **Which of the following is used to remove formatting from a selected paragraph in many word processing programs?**

Ans
✓ 1. Clear Formatting
✗ 2. Delete Paragraph
✗ 3. Format Painter
✗ 4. Remove Paragraph

Question ID : **630680571771**
Option 1 ID : **6306802235984**
Option 2 ID : **6306802235985**
Option 3 ID : **6306802235986**
Option 4 ID : **6306802235987**
Status : **Not Answered**
Chosen Option : **--**

FREE! Download SSC CGL, CHSL E-BOOKS CLICK HERE

CICK TO DOWNLOAD : SSC JUNIOR ENGINEER PDF NOTES

Q.37 Which ministry launched the KCC Ghar Ghar Abhiyaan in September 2023?

Ans
✔ 1. Ministry of Agriculture and Farmers Welfare
✘ 2. Ministry of Education
✘ 3. Ministry of Women and Child Development
✘ 4. Ministry of Housing and Urban Affairs

Question ID : **630680411157**
Option 1 ID : **6306801603384**
Option 2 ID : **6306801603385**
Option 3 ID : **6306801603386**
Option 4 ID : **6306801603387**
Status : **Answered**
Chosen Option : **4**

Q.38 _____ assumed the charge as Registrar General & Census Commissioner of India with effect from November 1, 2022.

Ans
✘ 1. Amit Shah
✔ 2. Mritunjay Kumar Narayan
✘ 3. Dr. C Chandramouli
✘ 4. Piyush Goyal

Question ID : **630680477193**
Option 1 ID : **6306801863941**
Option 2 ID : **6306801863942**
Option 3 ID : **6306801863943**
Option 4 ID : **6306801863944**
Status : **Not Answered**
Chosen Option : **--**

Q.39 Which of the following is a green alga found in vast masses of a variety of marine and fresh waters?

Ans
✘ 1. Porphyra
✘ 2. Gelidium
✘ 3. Sargassum
✔ 4. Cladophora

Question ID : **630680404151**
Option 1 ID : **6306801576090**
Option 2 ID : **6306801576091**
Option 3 ID : **6306801576092**
Option 4 ID : **6306801576093**
Status : **Not Answered**
Chosen Option : **--**

Q.40 Which of the following money supply measures is commonly known as the aggregate monetary resources?

Ans
✘ 1. M4
✔ 2. M3
✘ 3. M2
✘ 4. M1

Question ID : **630680701674**
Option 1 ID : **6306802748644**
Option 2 ID : **6306802748643**
Option 3 ID : **6306802748642**
Option 4 ID : **6306802748641**
Status : **Not Answered**
Chosen Option : **--**

FREE! Download SSC CGL, CHSL E-BOOKS CLICK HERE

CICK TO DOWNLOAD : SSC JUNIOR ENGINEER PDF NOTES

Q.41 Which of the following is the most common nutritional cause of anaemia?

Ans
✗ 1. Selenium deficiency
✗ 2. Calcium deficiency
✗ 3. Magnesium deficiency
✓ 4. Iron deficiency

Question ID : **630680404153**
Option 1 ID : **6306801576101**
Option 2 ID : **6306801576099**
Option 3 ID : **6306801576100**
Option 4 ID : **6306801576098**
Status : **Answered**
Chosen Option : **4**

Q.42 Who was the music director of the film Bees Saal Baad, which was released in 1962?

Ans
✗ 1. Bimal Roy
✗ 2. Shyamal Mitra
✗ 3. V Balsara
✓ 4. Hemant Kumar

Question ID : **630680701405**
Option 1 ID : **6306802747560**
Option 2 ID : **6306802747559**
Option 3 ID : **6306802747557**
Option 4 ID : **6306802747558**
Status : **Not Answered**
Chosen Option : **--**

Q.43 What is the reason behind the Indian peninsular region not showing drastic change during winters and having a moderate temperature?

Ans
✗ 1. moderating Influence of dense human population
✗ 2. moderating Influence of heavy monsoon
✓ 3. moderating Influence of the sea
✗ 4. moderating Influence of plateaus

Question ID : **630680565173**
Option 1 ID : **6306802209667**
Option 2 ID : **6306802209668**
Option 3 ID : **6306802209665**
Option 4 ID : **6306802209666**
Status : **Answered**
Chosen Option : **3**

Q.44 Which of the following statements is correct?

Ans
✓ 1. A neutron has no electrical charge.
✗ 2. The central part of an atom contains only protons.
✗ 3. The central part of an atom contains only neutrons.
✗ 4. The central part of an atom contains only electrons.

Question ID : **630680588559**
Option 1 ID : **6306802302711**
Option 2 ID : **6306802302712**
Option 3 ID : **6306802302713**
Option 4 ID : **6306802302714**
Status : **Answered**
Chosen Option : **1**

FREE! Download SSC CGL, CHSL E-BOOKS CLICK HERE

CICK TO DOWNLOAD : SSC JUNIOR ENGINEER PDF NOTES

Q.45 According to Census of India 2011, which state recorded the second lowest literacy rate in India?

Ans
✗ 1. Assam
✓ 2. Arunachal Pradesh
✗ 3. Manipur
✗ 4. Tripura

Question ID : **630680477343**
Option 1 ID : **6306801864529**
Option 2 ID : **6306801864530**
Option 3 ID : **6306801864531**
Option 4 ID : **6306801864532**
Status : **Not Answered**
Chosen Option : **--**

Q.46 Which juice is released in our gall bladder that facilitates the digestion of fats?

Ans
✗ 1. Saliva
✗ 2. Acetic Acid
✓ 3. Bile
✗ 4. Mucous

Question ID : **630680539634**
Option 1 ID : **6306802109661**
Option 2 ID : **6306802109662**
Option 3 ID : **6306802109663**
Option 4 ID : **6306802109664**
Status : **Answered**
Chosen Option : **3**

Q.47 Which of the following is the third largest ocean in the world and is present on the southern side of Asia?

Ans
✓ 1. Indian Ocean
✗ 2. Pacific Ocean
✗ 3. Bay of Bengal
✗ 4. Southern Ocean

Question ID : **630680546844**
Option 1 ID : **6306802137946**
Option 2 ID : **6306802137943**
Option 3 ID : **6306802137945**
Option 4 ID : **6306802137944**
Status : **Answered**
Chosen Option : **1**

FREE! Download SSC CGL, CHSL E-BOOKS CLICK HERE

CICK TO DOWNLOAD : SSC JUNIOR ENGINEER PDF NOTES

Q.48 Which constitutional authority is appointed by the President of India under Article 76 of the Indian Constitution?

Ans
✗ 1. Chief Election Commissioner
✓ 2. Attorney General of India
✗ 3. Comptroller & Auditor General of India
✗ 4. Chief Justice of India

Question ID : **630680493644**
Option 1 ID : **6306801928304**
Option 2 ID : **6306801928305**
Option 3 ID : **6306801928306**
Option 4 ID : **6306801928307**
Status : **Answered**
Chosen Option : **2**

Q.49 In which state is the 'Barauni' coal based power station located?

Ans
✗ 1. Goa
✗ 2. Assam
✓ 3. Bihar
✗ 4. Meghalaya

Question ID : **630680510982**
Option 1 ID : **6306801997061**
Option 2 ID : **6306801997060**
Option 3 ID : **6306801997058**
Option 4 ID : **6306801997059**
Status : **Not Answered**
Chosen Option : **--**

Q.50 Which of the following pairs is correctly matched?

Ans
✗ 1. Football – 13 players in a team
✓ 2. Cricket – 11 players in a team
✗ 3. Kabaddi – 9 players in a team
✗ 4. Hockey – 10 players in a team

Question ID : **630680510858**
Option 1 ID : **6306801996565**
Option 2 ID : **6306801996562**
Option 3 ID : **6306801996564**
Option 4 ID : **6306801996563**
Status : **Answered**
Chosen Option : **2**

Section : **General Engineering Civil and Structural**

FREE! Download SSC CGL, CHSL E-BOOKS CLICK HERE

CICK TO DOWNLOAD : SSC JUNIOR ENGINEER PDF NOTES

Q.1 **The value of nominal shear stress for beam of varying depth is given by _____.**

Ans

✗ 1. $\dfrac{V_u \mp \frac{d}{M_u}\tan\beta}{b}$

✗ 2. $\dfrac{V_u \mp \frac{d}{M_u}\tan\beta}{bd}$

✓ 3. $\dfrac{V_u \mp \frac{M_u}{d}\tan\beta}{bd}$

✗ 4. $\dfrac{V_u \mp \frac{M_u}{d}\tan\beta}{b}$

Question ID : **630680509671**
Option 1 ID : **6306801991892**
Option 2 ID : **6306801991891**
Option 3 ID : **6306801991889**
Option 4 ID : **6306801991890**
Status : **Answered**
Chosen Option : **3**

Q.2 **Which of the following signs does NOT fall into the category of regulatory signs?**
i. No Parking Signs
ii. Speed Limit Signs
iii. Stop Sign
iv. Slippery Road
v. Parking Sign

Ans

✓ 1. Both iv and v

✗ 2. Both ii and iii

✗ 3. Only i, iv and v

✗ 4. Both i and v

Question ID : **630680509079**
Option 1 ID : **6306801989613**
Option 2 ID : **6306801989614**
Option 3 ID : **6306801989612**
Option 4 ID : **6306801989611**
Status : **Answered**
Chosen Option : **4**

Q.3 **Surrounding atmospheric pressure is taken as datum to find_____**

Ans

✗ 1. Null pressure

✗ 2. absolute pressure

✗ 3. vacuum pressure

✓ 4. gauge pressure

Question ID : **630680506943**
Option 1 ID : **6306801981277**
Option 2 ID : **6306801981280**
Option 3 ID : **6306801981278**
Option 4 ID : **6306801981279**
Status : **Answered**
Chosen Option : **4**

FREE! Download SSC CGL, CHSL E-BOOKS CLICK HERE

CICK TO DOWNLOAD : SSC JUNIOR ENGINEER PDF NOTES

Q.4

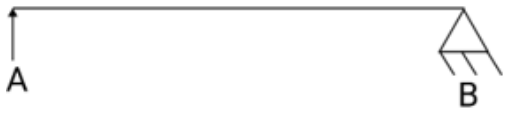

If a unit rotation is to be caused at end 'A' as shown in the figure, the far end being hinged support, a moment of _____ has to be applied at A, where, 'EI' is the flexural rigidity of beam. Take length of beam AB as 5 m.

Ans
- ✗ 1. 0.3 EI
- ✗ 2. 0.4 EI
- ✓ 3. 0.6 EI
- ✗ 4. 0.9 EI

Question ID : **630680405556**
Option 1 ID : **6306801581407**
Option 2 ID : **6306801581406**
Option 3 ID : **6306801581408**
Option 4 ID : **6306801581409**
Status : **Not Attempted and Marked For Review**
Chosen Option : **--**

Q.5 **The coefficient of permeability has the same unit as that of _____ .**

Ans
- ✗ 1. force
- ✗ 2. acceleration
- ✗ 3. hydraulic gradient
- ✓ 4. velocity

Question ID : **630680181877**
Option 1 ID : **630680704742**
Option 2 ID : **630680704743**
Option 3 ID : **630680704745**
Option 4 ID : **630680704744**
Status : **Answered**
Chosen Option : **4**

Q.6 **If water is flowing through a pipe of diameter 8 cm under 40 N/cm^2 of pressure and with 3 m/s of mean velocity, what will be the kinetic head? (Acceleration due to gravity is 10 m/s^2.)**

Ans
- ✓ 1. 0.45 m
- ✗ 2. 0.25 m
- ✗ 3. 0.53 m
- ✗ 4. 0.18 m

Question ID : **630680506946**
Option 1 ID : **6306801981290**
Option 2 ID : **6306801981291**
Option 3 ID : **6306801981289**
Option 4 ID : **6306801981292**
Status : **Answered**
Chosen Option : **1**

FREE! Download SSC CGL, CHSL E-BOOKS CLICK HERE

CICK TO DOWNLOAD : SSC JUNIOR ENGINEER PDF NOTES

Q.7 **In the case design of an axially loaded short RCC column, the meaning of axial loading refers to:**

Ans
- ✗ 1. non-uniform tensile strain distribution across the cross section
- ✗ 2. uniform tensile strain distribution across the cross section
- ✓ 3. uniform compressive strain distribution across the cross section
- ✗ 4. non-uniform compressive strain distribution across the cross section

Question ID : **630680509670**
Option 1 ID : **6306801991888**
Option 2 ID : **6306801991886**
Option 3 ID : **6306801991885**
Option 4 ID : **6306801991887**
Status : **Answered**
Chosen Option : **3**

Q.8 **If the load on an RCC lintel due to the wall above it is in the form of a triangular portion, then the angle subtended by a triangle at either end of the lintel shall be:**

Ans
- ✗ 1. 40 degrees each
- ✗ 2. 50 degrees each
- ✗ 3. 30 degrees each
- ✓ 4. 60 degrees each

Question ID : **630680509658**
Option 1 ID : **6306801991838**
Option 2 ID : **6306801991839**
Option 3 ID : **6306801991837**
Option 4 ID : **6306801991840**
Status : **Not Answered**
Chosen Option : **--**

Q.9 **For a very deep footing in loose sand, the type of soil failure will be:**

Ans
- ✗ 1. general shear failure
- ✗ 2. cracking shear failure
- ✗ 3. local shear failure
- ✓ 4. punching shear failure

Question ID : **630680504556**
Option 1 ID : **6306801971785**
Option 2 ID : **6306801971788**
Option 3 ID : **6306801971786**
Option 4 ID : **6306801971787**
Status : **Answered**
Chosen Option : **4**

Q.10 **What is the use of an electrostatic precipitator?**

Ans
- ✗ 1. Vehicular pollutant control
- ✗ 2. Gaseous pollutant control
- ✓ 3. Particulate pollutant control
- ✗ 4. Domestic pollutant control

Question ID : **630680509512**
Option 1 ID : **6306801991319**
Option 2 ID : **6306801991318**
Option 3 ID : **6306801991317**
Option 4 ID : **6306801991320**
Status : **Answered**
Chosen Option : **3**

FREE! Download SSC CGL, CHSL E-BOOKS CLICK HERE

CICK TO DOWNLOAD : SSC JUNIOR ENGINEER PDF NOTES

Q.11 Which of the following tools is used to check the difference in cross levels or the superelevation in a highaway?

Ans
✗ 1. Canne-a-boule
✓ 2. Cant board
✗ 3. Cant bar
✗ 4. Cow bar

Question ID : **630680191631**
Option 1 ID : **630680743148**
Option 2 ID : **630680743145**
Option 3 ID : **630680743146**
Option 4 ID : **630680743147**
Status : **Answered**
Chosen Option : **2**

Q.12 In which of the processes of manufacturing of cement is the limestone brought from the quarries first crushed into smaller fragments?

Ans
✗ 1. Wet process
✗ 2. Grinding process
✗ 3. Moist process
✓ 4. Dry process

Question ID : **630680509687**
Option 1 ID : **6306801991953**
Option 2 ID : **6306801991956**
Option 3 ID : **6306801991955**
Option 4 ID : **6306801991954**
Status : **Answered**
Chosen Option : **4**

Q.13 Which of the fallowing is the effect of lumps present in cement?

Ans
✗ 1. Enhanced durability of concrete
✗ 2. Decreased setting time of cement
✗ 3. Flash set of concrete
✓ 4. Decreased stregth in concrete

Question ID : **630680357629**
Option 1 ID : **6306801392508**
Option 2 ID : **6306801392505**
Option 3 ID : **6306801392506**
Option 4 ID : **6306801392507**
Status : **Marked For Review**
Chosen Option : **4**

Q.14 Which of the following consistency limit of soil is indicated by rolling the soil into a thread of 3 mm, and it begins to crumble.

Ans
✗ 1. Casagrande's limit
✗ 2. Shrinkage limit
✓ 3. Plastic limit
✗ 4. Liquid limit

Question ID : **630680504527**
Option 1 ID : **6306801971672**
Option 2 ID : **6306801971671**
Option 3 ID : **6306801971670**
Option 4 ID : **6306801971669**
Status : **Answered**
Chosen Option : **2**

FREE! Download SSC CGL, CHSL E-BOOKS CLICK HERE

CICK TO DOWNLOAD : SSC JUNIOR ENGINEER PDF NOTES

Q.15 **Select the option that is appropriate regarding the following two statements labelled Assertion and Reason.**
Assertion: A channel should be designed for a velocity that will neither deposit the sediment nor scour the bed and banks. This velocity is known as non-scouring and non-silting velocity.
Reason: If the velocity of flow is too low, the sediment held in suspension will settle down; whereas, if the velocity is too high, the water will scour the bed and sides of the canal.

Ans
✗ 1. Assertion is true, but Reason is false.
✗ 2. Both Assertion and Reason are true, but Reason is not the correct explanation of Assertion.
✓ 3. Both Assertion and Reason are true and Reason is the correct explanation of Assertion.
✗ 4. Both Assertion and Reason are false.

Question ID : **630680504322**
Option 1 ID : **6306801970851**
Option 2 ID : **6306801970850**
Option 3 ID : **6306801970849**
Option 4 ID : **6306801970852**
Status : **Answered**
Chosen Option : **3**

Q.16 **Which of the following is an efficient method of levelling that should be adopted to measure the elevation of two points when the distance between them is NOT within the visible range of the level?**

Ans
✓ 1. Differential levelling
✗ 2. Block levelling
✗ 3. Profile levelling
✗ 4. Reciprocal levelling

Question ID : **630680506228**
Option 1 ID : **6306801978429**
Option 2 ID : **6306801978432**
Option 3 ID : **6306801978431**
Option 4 ID : **6306801978430**
Status : **Answered**
Chosen Option : **1**

Q.17 **A high steep camber is NOT desirable to:**

Ans
✗ 1. prevent entry of water into bituminous pavement layers
✗ 2. prevent the entry of surface water into subgrade soil
✓ 3. transverse tilt and skid of vehicle
✗ 4. remove rain water from pavement surface

Question ID : **630680509453**
Option 1 ID : **6306801991084**
Option 2 ID : **6306801991081**
Option 3 ID : **6306801991082**
Option 4 ID : **6306801991083**
Status : **Answered**
Chosen Option : **3**

FREE! Download SSC CGL, CHSL E-BOOKS CLICK HERE

CICK TO DOWNLOAD : SSC JUNIOR ENGINEER PDF NOTES

Q.18

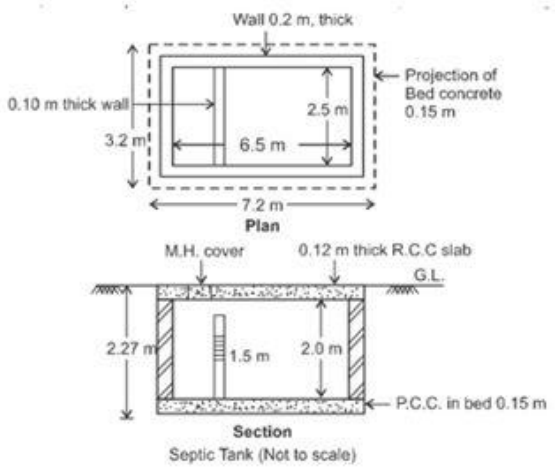

Find the quantity of brickwork for underground septic tank shown in the given figure.

Ans

✗ 1. 9.673 m^3

✗ 2. 6.415 m^3

✓ 3. 7.895 m^3

✗ 4. 10.641 m^3

Question ID : **630680339579**
Option 1 ID : **6306801320838**
Option 2 ID : **6306801320840**
Option 3 ID : **6306801320837**
Option 4 ID : **6306801320839**
Status : **Not Answered**
Chosen Option : **--**

Q.19 When an economical canal cross-section is formed partly in cutting and partly in filling, such that the quantity of earth in cutting is equal to the quantity of earth in filling, the depth of cutting under that situation is known as _____ .

Ans

✗ 1. Uniform depth

✓ 2. Balancing depth

✗ 3. Economical depth

✗ 4. Critical depth

Question ID : **630680504324**
Option 1 ID : **6306801970860**
Option 2 ID : **6306801970858**
Option 3 ID : **6306801970857**
Option 4 ID : **6306801970859**
Status : **Answered**
Chosen Option : **2**

FREE! Download SSC CGL, CHSL E-BOOKS CLICK HERE

CICK TO DOWNLOAD : SSC JUNIOR ENGINEER PDF NOTES

Q.20 **Using plinth area method, estimate the construction cost of a building having plinth area of 15 m^2, if the plinth area rate is Rs.2000/- per m^2.**

Ans
✔ 1. ₹30,000
✘ 2. ₹20,000
✘ 3. ₹25,000
✘ 4. ₹15,000

Question ID : **630680504106**
Option 1 ID : **6306801969985**
Option 2 ID : **6306801969987**
Option 3 ID : **6306801969986**
Option 4 ID : **6306801969988**
Status : **Answered**
Chosen Option : **1**

Q.21 **A material has the modulus of elasticity equal to 3 times its modulus of rigidity. Which of the following statements may be INCORRECT?**

Ans
✘ 1. Volumetric strain is equal to zero.
✘ 2. Poisson's ratio is equal to 0.5.
✘ 3. The bulk modulus is infinite.
✔ 4. There is a change in the volume of the material.

Question ID : **630680509118**
Option 1 ID : **6306801989767**
Option 2 ID : **6306801989768**
Option 3 ID : **6306801989769**
Option 4 ID : **6306801989770**
Status : **Answered**
Chosen Option : **4**

Q.22 **Calculate the hoop tension developed at the base of wall in a circular water tank, having diameter 12.6 m and depth of water storage 4m. Take specific weight of water as 10 kN/m^3.**

Ans
✘ 1. 504 kN
✘ 2. 200 kN
✔ 3. 252 kN
✘ 4. 152 kN

Question ID : **630680377305**
Option 1 ID : **6306801470283**
Option 2 ID : **6306801470285**
Option 3 ID : **6306801470286**
Option 4 ID : **6306801470284**
Status : **Not Answered**
Chosen Option : **--**

FREE! Download SSC CGL, CHSL E-BOOKS CLICK HERE

CICK TO DOWNLOAD : SSC JUNIOR ENGINEER PDF NOTES

Q.23 **The Los Angeles testing machine is commonly used to determine which property of the coarse aggregate?**

Ans
✔ 1. Abrasion resistance
✘ 2. Water absorption
✘ 3. Specific gravity
✘ 4. Density

Question ID : **630680503297**
Option 1 ID : **6306801966774**
Option 2 ID : **6306801966773**
Option 3 ID : **6306801966776**
Option 4 ID : **6306801966775**
Status : **Answered**
Chosen Option : **1**

Q.24 **The following is the data sheet from a levelling book. The INCORRECT option is _____.**

Station	BS	IS	FS	RL	Remark
Q	−3.45			150	BM
R		2.60			
S	1.60		2.25		CP
T		1.85			
U	2.15		1.70		CP
V			−2.35		

BS = Back Sight, HI=Height of instrument, IS = Intermediate Sight, FS = Fore Sight, RL =Reduced Level, BM = Bench Mark and CP = Change Point)
(All figures are in metre.)

Ans
✘ 1. RL of Station S is 144.30 m
✔ 2. RL of Station U is 142.35 m
✘ 3. HI at Station T is 145.90 m
✘ 4. HI at Station R is 146.55 m

Question ID : **630680506219**
Option 1 ID : **6306801978394**
Option 2 ID : **6306801978396**
Option 3 ID : **6306801978395**
Option 4 ID : **6306801978393**
Status : **Not Attempted and Marked For Review**
Chosen Option : **--**

Q.25 **Which of the following compounds gives rapid hardening with an early gain in strength with a higher heat of hydration in OPC Cement?**

Ans
✔ 1. C_3S
✘ 2. C_4AF
✘ 3. C_2S
✘ 4. C_3A

Question ID : **630680509699**
Option 1 ID : **6306801992003**
Option 2 ID : **6306801992001**
Option 3 ID : **6306801992002**
Option 4 ID : **6306801992004**
Status : **Answered**
Chosen Option : **1**

FREE! Download SSC CGL, CHSL E-BOOKS CLICK HERE

CICK TO DOWNLOAD : SSC JUNIOR ENGINEER PDF NOTES

Q.26 Which of the following types of soil is known for its high load-bearing capacity and stability, making it ideal for use in construction of foundations?

Ans
✗ 1. Silty soil
✓ 2. Sandy soil
✗ 3. Peat soil
✗ 4. Clay soil

Question ID : **630680357666**
Option 1 ID : **6306801392655**
Option 2 ID : **6306801392653**
Option 3 ID : **6306801392656**
Option 4 ID : **6306801392654**
Status : **Answered**
Chosen Option : **4**

Q.27 Pumping of water from earth surface to the overhead tank located at relatively higher elevation is an example for_____

Ans
✗ 1. Compressible flow
✓ 2. pressure flow
✗ 3. gravity flow
✗ 4. both gravity flow and pressure flow

Question ID : **630680506968**
Option 1 ID : **6306801981380**
Option 2 ID : **6306801981378**
Option 3 ID : **6306801981377**
Option 4 ID : **6306801981379**
Status : **Answered**
Chosen Option : **2**

Q.28 Which of the following is correct expression to find the hypotenusal allowance used to compute horizontal distance on a sloping ground?, where ϴ=Angle of sloped ground

Ans
✓ 1. Measured length on sloped ground(Secϴ -1)
✗ 2. Measured length on sloped ground$(1-\text{Sec}\theta)^2$
✗ 3. Measured length on sloped ground(1-cosϴ)
✗ 4. Measured length on sloped ground$(1-\cos\theta)^2$

Question ID : **630680163143**
Option 1 ID : **630680631796**
Option 2 ID : **630680631797**
Option 3 ID : **630680631798**
Option 4 ID : **630680631799**
Status : **Answered**
Chosen Option : **1**

FREE! Download SSC CGL, CHSL E-BOOKS CLICK HERE

CICK TO DOWNLOAD : SSC JUNIOR ENGINEER PDF NOTES

Q.29 **According to Kennedy's theory, if the velocity of the flow is such that there is no silting or scouring action in the canal bed, then that velocity is known as _____.**

Ans
- ✗ 1. mean velocity
- ✓ 2. critical velocity
- ✗ 3. absolute velocity
- ✗ 4. normal velocity

Question ID : **630680504291**
Option 1 ID : **6306801970726**
Option 2 ID : **6306801970727**
Option 3 ID : **6306801970728**
Option 4 ID : **6306801970725**
Status : **Answered**
Chosen Option : **2**

Q.30 **A simply supported RCC beam of effective length 5 m and section of size 200 mm × 300 mm is having flexural strength of18 kN-m. Calculate the maximum external udl that can be applied to the beam before failure. Take self-weight as 1 kN/m.**

Ans
- ✗ 1. 5.76 kN/m
- ✗ 2. 6.76 kN/m
- ✗ 3. 3.76 kN/m
- ✓ 4. 4.76 kN/m

Question ID : **630680509659**
Option 1 ID : **6306801991841**
Option 2 ID : **6306801991843**
Option 3 ID : **6306801991844**
Option 4 ID : **6306801991842**
Status : **Not Attempted and Marked For Review**
Chosen Option : **--**

Q.31 **In which of the following staircase classifications is the stair slab supported parallel to the riser at two or more locations, causing the slab to bend longitudinally between the supports?**

Ans
- ✗ 1. Slab cantilevered from a spandrel beam or wall
- ✓ 2. Stair slab spanning longitudinally
- ✗ 3. Slab supported between two stringer beams or walls
- ✗ 4. Slab doubly cantilevered from a central spine beam

Question ID : **630680403895**
Option 1 ID : **6306801575066**
Option 2 ID : **6306801575067**
Option 3 ID : **6306801575069**
Option 4 ID : **6306801575068**
Status : **Not Answered**
Chosen Option : **--**

FREE! Download SSC CGL, CHSL E-BOOKS CLICK HERE

CICK TO DOWNLOAD : SSC JUNIOR ENGINEER PDF NOTES

Q.32 While designing an RCC footing on soil, what should be the minimum thickness of the edge of footing as per IS 456:2000?

Ans
✗ 1. 200 mm
✗ 2. 50 mm
✓ 3. 150 mm
✗ 4. 75 mm

Question ID : **630680509653**
Option 1 ID : **6306801991820**
Option 2 ID : **6306801991817**
Option 3 ID : **6306801991819**
Option 4 ID : **6306801991818**
Status : **Answered**
Chosen Option : **3**

Q.33 What do the three Rs in the 3R Principle stand for?

Ans
✓ 1. Reduce, Reuse, Recycle
✗ 2. Reduce, Recover, Recycle
✗ 3. Reduce, Reuse, Recover
✗ 4. Recover, Reuse, Recycle

Question ID : **630680509494**
Option 1 ID : **6306801991245**
Option 2 ID : **6306801991247**
Option 3 ID : **6306801991246**
Option 4 ID : **6306801991248**
Status : **Answered**
Chosen Option : **1**

Q.34 Which of the following staff readings is/are taken at a turning point, that necesiates instruments change point in levelling work?
A)Fore sight
B)Back sight
C)Intermediate sight

Ans
✗ 1. Both A and C
✗ 2. Only B
✓ 3. Both A and B
✗ 4. Only A

Question ID : **630680382438**
Option 1 ID : **6306801490669**
Option 2 ID : **6306801490668**
Option 3 ID : **6306801490670**
Option 4 ID : **6306801490667**
Status : **Answered**
Chosen Option : **3**

FREE! Download SSC CGL, CHSL E-BOOKS CLICK HERE

CICK TO DOWNLOAD : SSC JUNIOR ENGINEER PDF NOTES

Q.35 **As per Indian Road Congress, what is the design speed adopted for Indian Expressways?, Consider the nature of terrain is 'Plain' and Cross slope of ground is less than 10%.**

Ans
- ✔ 1. 120 km/h
- ✘ 2. 80 km/h
- ✘ 3. 60 km/h
- ✘ 4. 100 km/h

Question ID : **630680198268**
Option 1 ID : **630680769244**
Option 2 ID : **630680769245**
Option 3 ID : **630680769243**
Option 4 ID : **630680769246**
Status : **Answered**
Chosen Option : **1**

Q.36 **Which of the following parts of a rebound test apparatus moves with the mass attached to the spring after bouncing back?**

Ans
- ✘ 1. Release button
- ✘ 2. Scale
- ✘ 3. Plunger
- ✔ 4. Rider

Question ID : **630680381563**
Option 1 ID : **6306801487185**
Option 2 ID : **6306801487184**
Option 3 ID : **6306801487186**
Option 4 ID : **6306801487183**
Status : **Answered**
Chosen Option : **3**

Q.37 **Identify the correct methods of surface preparation used for joining old and new concrete to each other.**
i)Sandblasting
ii)Chipping
iii)Removal of surface by grinding

Ans
- ✘ 1. Only i and ii
- ✔ 2. All of i, ii and iii
- ✘ 3. Only i
- ✘ 4. Only ii

Question ID : **630680340607**
Option 1 ID : **6306801324871**
Option 2 ID : **6306801324872**
Option 3 ID : **6306801324869**
Option 4 ID : **6306801324870**
Status : **Not Answered**
Chosen Option : **--**

FREE! Download SSC CGL, CHSL E-BOOKS CLICK HERE

CICK TO DOWNLOAD : SSC JUNIOR ENGINEER PDF NOTES

Q.38 Which of the following paints has the least adhesive power on smooth surface and is ideal for rough surfaces?

Ans
✗ 1. Luminous paint
✗ 2. Enamel paint
✗ 3. Aluminium paint
✓ 4. Cement paint

Question ID : **630680509693**
Option 1 ID : **6306801991978**
Option 2 ID : **6306801991977**
Option 3 ID : **6306801991979**
Option 4 ID : **6306801991980**
Status : **Not Attempted and Marked For Review**
Chosen Option : **--**

Q.39 Select the option that is appropriate regarding the following two statements labelled Assertion and Reason.
Assertion: A cross regulator is provided on the main canal at the downstream side of the take-off to head up the water level and to enable the off-taking channel to draw the required amount of water.
Reason: During the periods of low discharges in the parent channel, the cross regulator raises the water level of the upstream and feeds the off-take channel.

Ans
✗ 1. Both Assertion and Reason are false.
✓ 2. Both Assertion and Reason are true and Reason is the correct explanation of Assertion.
✗ 3. Both Assertion and Reason are true, but Reason is not the correct explanation of Assertion.
✗ 4. Assertion is true, but Reason is false.

Question ID : **630680504330**
Option 1 ID : **6306801970884**
Option 2 ID : **6306801970881**
Option 3 ID : **6306801970882**
Option 4 ID : **6306801970883**
Status : **Answered**
Chosen Option : **2**

Q.40 In approximate quantity method of estimation, earthwork excavation is measured in _____.

Ans
✗ 1. cubic feet
✓ 2. running metre
✗ 3. cubic metre
✗ 4. square metre

Question ID : **630680504124**
Option 1 ID : **6306801970060**
Option 2 ID : **6306801970057**
Option 3 ID : **6306801970059**
Option 4 ID : **6306801970058**
Status : **Answered**
Chosen Option : **3**

FREE! Download SSC CGL, CHSL E-BOOKS CLICK HERE

CICK TO DOWNLOAD : SSC JUNIOR ENGINEER PDF NOTES

Q.41 Which of the following is NOT a field of application of rapid-hardening cement?

Ans
✗ 1. Road repair works
✗ 2. Cold weather concreting
✗ 3. Pre-fabricated concrete production
✓ 4. Massive dams

Question ID : **630680503289**
Option 1 ID : **6306801966742**
Option 2 ID : **6306801966743**
Option 3 ID : **6306801966741**
Option 4 ID : **6306801966744**
Status : **Answered**
Chosen Option : **4**

Q.42 Magnetic bearing of a line is 10˚30' and the magnetic declination is 2˚East. If, due to seasonal variations, the magnetic declination changes to 2˚West, find the magnetic bearing of the line in quadrantal bearing system.

Ans
✗ 1. N 10˚30' W
✓ 2. N 14˚30' E
✗ 3. N14˚30'W
✗ 4. N10˚30'E

Question ID : **630680506243**
Option 1 ID : **6306801978492**
Option 2 ID : **6306801978491**
Option 3 ID : **6306801978490**
Option 4 ID : **6306801978489**
Status : **Answered**
Chosen Option : **2**

Q.43 Which type of lime is commonly used in soil stabilisation to improve the engineering properties of clay soils and enhance their load-bearing capacity?

Ans
✗ 1. Slaked lime
✗ 2. Dolomitic lime
✗ 3. Fat lime
✓ 4. Hydrated lime or Quicklime

Question ID : **630680383117**
Option 1 ID : **6306801493378**
Option 2 ID : **6306801493377**
Option 3 ID : **6306801493376**
Option 4 ID : **6306801493375**
Status : **Answered**
Chosen Option : **4**

FREE! Download SSC CGL, CHSL E-BOOKS CLICK HERE

CICK TO DOWNLOAD : SSC JUNIOR ENGINEER PDF NOTES

Q.44 **The main components of a hydrological cycle can be classified as transportation components and storage components. An example of a storage component of the hydrological cycle is _____.**

Ans
✔ 1. groundwater
✘ 2. runoff
✘ 3. transpiration
✘ 4. precipitation

Question ID : **630680504308**
Option 1 ID : **6306801970795**
Option 2 ID : **6306801970796**
Option 3 ID : **6306801970794**
Option 4 ID : **6306801970793**
Status : **Answered**
Chosen Option : **1**

Q.45 **On what principle does a reciprocating pump work?**

Ans
✘ 1. Rotation of impeller to develop lifting pressure
✘ 2. Forced vortex flow
✘ 3. Centrifugal force
✔ 4. Create a reciprocating motion by sucking and discharge of fluid by using piston

Question ID : **630680385090**
Option 1 ID : **6306801501247**
Option 2 ID : **6306801501249**
Option 3 ID : **6306801501246**
Option 4 ID : **6306801501248**
Status : **Answered**
Chosen Option : **4**

Q.46 **An oil of mass density 800 kg/m^3 is contained in a vessel. Calculate the height of water required to develop an equivalent hydrostatic pressure as that developed by oil of height 30 m. Take acceleration due to gravity as 9.81 m/sec^2**

Ans
✔ 1. 24 m
✘ 2. 42 m
✘ 3. 32 m
✘ 4. 23 m

Question ID : **630680385109**
Option 1 ID : **6306801501323**
Option 2 ID : **6306801501322**
Option 3 ID : **6306801501324**
Option 4 ID : **6306801501325**
Status : **Answered**
Chosen Option : **1**

FREE! Download SSC CGL, CHSL E-BOOKS CLICK HERE

CICK TO DOWNLOAD : SSC JUNIOR ENGINEER PDF NOTES

Q.47 **Select the option that is appropriate regarding the following two statements labelled Assertion and Reason.**
Assertion: A gravity weir is the one in which uplift pressure caused by seepage of water below the floor is resisted entirely by the weight of the floor.
Reason: In the non-gravity type weir, the floor thickness is kept relatively less and the uplift pressure is largely resisted by the bending action of the reinforced concrete floor.

Ans
✗ 1. Assertion is true, but Reason is false.
✗ 2. Both Assertion and Reason are true and Reason is the correct explanation of Assertion.
✗ 3. Both Assertion and Reason are false.
✓ 4. Both Assertion and Reason are true, but Reason is not the correct explanation of Assertion.

Question ID : **630680504318**
Option 1 ID : **6306801970835**
Option 2 ID : **6306801970833**
Option 3 ID : **6306801970836**
Option 4 ID : **6306801970834**
Status : **Marked For Review**
Chosen Option : **2**

Q.48 **What are the latitude and the departure of a 300 m traverse line with a bearing of 240°?**

Ans
✓ 1. Latitude $= -150$ m and departure $= -\frac{450}{\sqrt{3}}$ m
✗ 2. Latitude $= \frac{450}{\sqrt{3}}$ m and departure $= 150$ m
✗ 3. Latitude $= 150$ m and departure $= \frac{450}{\sqrt{3}}$ m
✗ 4. Latitude $= -\frac{450}{\sqrt{3}}$ m and departure $= -150$ m

Question ID : **630680506221**
Option 1 ID : **6306801978402**
Option 2 ID : **6306801978404**
Option 3 ID : **6306801978401**
Option 4 ID : **6306801978403**
Status : **Answered**
Chosen Option : **3**

Q.49 **How much deduction should be made in the hollows of blocks during a hollow concrete block wall construction?**

Ans
✗ 1. All openings
✗ 2. Half of the openings
✓ 3. No deduction
✗ 4. Width deduction

Question ID : **630680504091**
Option 1 ID : **6306801969927**
Option 2 ID : **6306801969928**
Option 3 ID : **6306801969925**
Option 4 ID : **6306801969926**
Status : **Answered**
Chosen Option : **3**

FREE! Download SSC CGL, CHSL E-BOOKS CLICK HERE

CICK TO DOWNLOAD : SSC JUNIOR ENGINEER PDF NOTES

Q.50 Match the following.

Treatment	Objective of Treatment
I. Skimming tank	A. To remove floating objects
II. Detritus tank	B. To remove finer particles
III. Screening	

Ans

✔ 1. I-A, II-B, III-A

✘ 2. I-B, II-B, III-A

✘ 3. I-A, II-B, III-B

✘ 4. I-A, II-A, III-A

Question ID : **630680509502**
Option 1 ID : **6306801991277**
Option 2 ID : **6306801991279**
Option 3 ID : **6306801991278**
Option 4 ID : **6306801991280**
Status : **Answered**
Chosen Option : **2**

Q.51 Which section of reinfoced concrete strcture typically does NOT experience moment reduction due to moment redistribution?

Ans

✘ 1. Beam

✘ 2. Flat slabs

✔ 3. continuous slab

✘ 4. Slab

Question ID : **630680398046**
Option 1 ID : **6306801552199**
Option 2 ID : **6306801552198**
Option 3 ID : **6306801552200**
Option 4 ID : **6306801552201**
Status : **Answered**
Chosen Option : **1**

Q.52 Consider a rectangular column cross section of size 4 m × 2 m. Identify the correct statement.

Ans

✘ 1. The point load shall be applied within the 1.5 m from the centre to avoid tension in the cross section.

✔ 2. The point load shall be applied within the rhombus located at centre with diagonals size 1.33 mx0.66m to ensure no tensile stresses developed in column cross section

✘ 3. The limit of eccentricity for axial compressive load is 1 m measured from the C.G of the cross section for not to have tensile stresses in the section.

✘ 4. The core of the section is a square of size 0.6 m.

Question ID : **630680426812**
Option 1 ID : **6306801665326**
Option 2 ID : **6306801665328**
Option 3 ID : **6306801665325**
Option 4 ID : **6306801665327**
Status : **Not Answered**
Chosen Option : **--**

FREE! Download SSC CGL, CHSL E-BOOKS CLICK HERE

CICK TO DOWNLOAD : SSC JUNIOR ENGINEER PDF NOTES

Q.53 **During the calibration of a rectangular suppressed weir in a 40 cm crest width laboratory channel, the discharge passing over the weir was measured volumetrically. What is the coefficient of discharge of the weir if it was found to pass a discharge of 0.025 m^3/sec under the head of 0.1 m?**

Ans
- ✗ 1. $C_d = 0.75$
- ✗ 2. $C_d = 0.89$
- ✓ 3. $C_d = 0.66$
- ✗ 4. $C_d = 0.92$

Question ID : **630680506984**
Option 1 ID : **6306801981443**
Option 2 ID : **6306801981441**
Option 3 ID : **6306801981442**
Option 4 ID : **6306801981444**
Status : **Answered**
Chosen Option : **3**

Q.54 **As per IS 800:2007, the slenderness ratio (λ) of a steel member is given by_____.Where, L=Effective length of member, r=Radius of gyration of member.**

Ans
- ✗ 1. $\lambda = L - r$
- ✗ 2. $\lambda = L + r$
- ✓ 3. $\lambda = L / r$
- ✗ 4. $\lambda = L \times r$

Question ID : **630680326680**
Option 1 ID : **6306801270800**
Option 2 ID : **6306801270799**
Option 3 ID : **6306801270797**
Option 4 ID : **6306801270798**
Status : **Answered**
Chosen Option : **3**

Q.55 **Which of the following statements about municipal solid waste is INCORRECT?**

Ans
- ✓ 1. It is solid waste that is transported with water as sewage.
- ✗ 2. It consists of fine dust, silt and sand.
- ✗ 3. It consists of garbage.
- ✗ 4. It includes putrescible and non-putrescible solid wastes.

Question ID : **630680509482**
Option 1 ID : **6306801991200**
Option 2 ID : **6306801991199**
Option 3 ID : **6306801991198**
Option 4 ID : **6306801991197**
Status : **Answered**
Chosen Option : **2**

FREE! Download SSC CGL, CHSL E-BOOKS CLICK HERE

CICK TO DOWNLOAD : SSC JUNIOR ENGINEER PDF NOTES

Q.56 Match the major dams of India with their types.

Dam	Type
A. Bhakra Dam	1. Arch dam
B. Idukki Dam	2. Earthen dam
C. Banasura Sagar Dam	3. Gravity dam

Ans
✗ 1. A-3, B-2, C-1
✗ 2. A-1, B-2, C-3
✓ 3. A-3, B-1, C-2
✗ 4. A-2, B-3, C-1

Question ID : **630680504293**
Option 1 ID : **6306801970733**
Option 2 ID : **6306801970736**
Option 3 ID : **6306801970734**
Option 4 ID : **6306801970735**
Status : **Answered**
Chosen Option : **3**

Q.57 Match the major dams of India with the rivers on which they are built.

Dam	River
A. Nagarjun Sagar Dam	1. Bhagirathi
B. Hirakud Dam	2. Krishna
C. Tehri Dam	3. Mahanadi

Ans
✓ 1. A-2, B-3, C-1
✗ 2. A-2, B-1, C-3
✗ 3. A-1, B-2, C-3
✗ 4. A-1, B-3, C-2

Question ID : **630680504294**
Option 1 ID : **6306801970739**
Option 2 ID : **6306801970737**
Option 3 ID : **6306801970740**
Option 4 ID : **6306801970738**
Status : **Answered**
Chosen Option : **1**

FREE! Download SSC CGL, CHSL E-BOOKS CLICK HERE

CICK TO DOWNLOAD : SSC JUNIOR ENGINEER PDF NOTES

Q.58 **Identify the correct option by considering the given statements with respect to overtaking sight distance.**
Statement A: Minimum overtaking sight distance required for the safe overtaking manoeuvre depends on skill and reaction time of driver.
Statement B: Minimum overtaking sight distance required for the safe overtaking manoeuvre depends on gradient of road.

Ans
✗ 1. Both the statements are incorrect
✗ 2. Statement A is correct, but B is incorrect
✓ 3. Both the statements are correct
✗ 4. Statement B is correct, but A is incorrect

Question ID : **630680199599**
Option 1 ID : **630680774006**
Option 2 ID : **630680774003**
Option 3 ID : **630680774005**
Option 4 ID : **630680774004**
Status : **Answered**
Chosen Option : **2**

Q.59 **Which of the following Informatory signs necessarily have rectangular/square shape with blue background and white/black letters or symbols?**
i.Speed limit signs
ii.Facility Information signs
iii.Parking signs

Ans
✗ 1. Only ii
✓ 2. Both ii and iii
✗ 3. Only i
✗ 4. Both i and ii

Question ID : **630680509073**
Option 1 ID : **6306801989588**
Option 2 ID : **6306801989590**
Option 3 ID : **6306801989587**
Option 4 ID : **6306801989589**
Status : **Answered**
Chosen Option : **1**

Q.60 **The Moody chart, a logarithmic chart between frction factor and _____for a variety of relative roughness in a pipe flow.**

Ans
✗ 1. the discharge of the flow
✗ 2. the velocity of the flow
✗ 3. the density of the fluid
✓ 4. Reynolds number

Question ID : **630680506975**
Option 1 ID : **6306801981406**
Option 2 ID : **6306801981405**
Option 3 ID : **6306801981407**
Option 4 ID : **6306801981408**
Status : **Answered**
Chosen Option : **4**

FREE! Download SSC CGL, CHSL E-BOOKS CLICK HERE

CICK TO DOWNLOAD : SSC JUNIOR ENGINEER PDF NOTES

Q.61 As per IRC specifications, the maximum spacing of contraction joints in reinforced cement concrete slab of thickness 20 cm is _____.

Ans
✗ 1. 4.5 m
✗ 2. 10 m
✓ 3. 14 m
✗ 4. 40 m

Question ID : **630680509457**
Option 1 ID : **6306801991098**
Option 2 ID : **6306801991097**
Option 3 ID : **6306801991100**
Option 4 ID : **6306801991099**
Status : **Answered**
Chosen Option : **3**

Q.62 Calculate the effective depth of a cantilever beam of span 2.5m, based on the provisions given on 'effective depth ratios for spans up to 10m' in IS 456 : 2000

Ans
✗ 1. 500 mm
✗ 2. 250 mm
✓ 3. 357.14 mm
✗ 4. 457 mm

Question ID : **630680377298**
Option 1 ID : **6306801470256**
Option 2 ID : **6306801470255**
Option 3 ID : **6306801470257**
Option 4 ID : **6306801470258**
Status : **Answered**
Chosen Option : **3**

Q.63 To obtain the liquid limit of a soil, a graph is plotted between :

Ans
✓ 1. water content and number of blows
✗ 2. volume of soil and water content
✗ 3. dry density and water content
✗ 4. void ratio of soil and number of blows.

Question ID : **630680504529**
Option 1 ID : **6306801971677**
Option 2 ID : **6306801971678**
Option 3 ID : **6306801971680**
Option 4 ID : **6306801971679**
Status : **Answered**
Chosen Option : **1**

Q.64 The _____ process is a type of process mainly used to recover energy from solids in one form or another.

Ans
✗ 1. pressure
✗ 2. chemical
✗ 3. biological
✓ 4. thermal

Question ID : **630680509491**
Option 1 ID : **6306801991234**
Option 2 ID : **6306801991236**
Option 3 ID : **6306801991235**
Option 4 ID : **6306801991233**
Status : **Answered**
Chosen Option : **4**

FREE! Download SSC CGL, CHSL E-BOOKS CLICK HERE

CICK TO DOWNLOAD : SSC JUNIOR ENGINEER PDF NOTES

Q.65 Which of the following precautions need to be adopted for concreting in sub-zero temperature?
(i) Pre-heating of materials of concrete
(ii) Economical heating of materials of concrete
(iii) Admixtures of anti-freezing materials
(iv) Electrical heating of concrete mass

Ans
✗ 1. Only (i), (ii), (iii)
✗ 2. Only (i) and (ii)
✓ 3. (i), (ii), (iii), and (iv)
✗ 4. Only (i)

Question ID : **630680503293**
Option 1 ID : **6306801966759**
Option 2 ID : **6306801966758**
Option 3 ID : **6306801966760**
Option 4 ID : **6306801966757**
Status : **Marked For Review**
Chosen Option : **1**

Q.66 Which of the following scenario explains the term 'skid' experienced by vehicles?

Ans
✗ 1. It occurs when the roads surface is rough and develop sufficient frictional resistance
✗ 2. Occurs when a wheel revolves more than the corresponding longitudinal movement.
✗ 3. Occurs when driving wheel of a vehicle rapidly accelerates from stationary position.
✓ 4. Occurs when path travelled along road surface is more than circumferential movement of the wheels due to their rotation.

Question ID : **630680397866**
Option 1 ID : **6306801551479**
Option 2 ID : **6306801551478**
Option 3 ID : **6306801551481**
Option 4 ID : **6306801551480**
Status : **Answered**
Chosen Option : **4**

Q.67 Select the option that is appropriate regarding the following two statements labelled Assertion and Reason.
Assertion: The season wherein crops are sown by the beginning of south west monsoon and harvested in autumn is called Kharif season.
Reason: The Kharif season ranges from October to March.

Ans
✗ 1. Both Assertion and Reason are false.
✗ 2. Both Assertion and Reason are true, but Reason is not the correct explanation of Assertion.
✓ 3. Assertion is true, but Reason is false.
✗ 4. Both Assertion and Reason are true and Reason is the correct explanation of Assertion.

Question ID : **630680504345**
Option 1 ID : **6306801970944**
Option 2 ID : **6306801970942**
Option 3 ID : **6306801970943**
Option 4 ID : **6306801970941**
Status : **Answered**
Chosen Option : **1**

FREE! Download SSC CGL, CHSL E-BOOKS CLICK HERE

CICK TO DOWNLOAD : SSC JUNIOR ENGINEER PDF NOTES

Q.68 Which of the following statements about carbon credits is INCORRECT?

Ans
✗ 1. Carbon credits correspond to a determined tradable quantity of greenhouse gas emissions.
✗ 2. Carbon credits are used in signatory countries to the Kyoto Protocol.
✓ 3. Carbon credits are created when greenhouse gases rise above a baseline.
✗ 4. The carbon credit system makes emissions a commodity.

Question ID : **630680509514**
Option 1 ID : **6306801991325**
Option 2 ID : **6306801991328**
Option 3 ID : **6306801991327**
Option 4 ID : **6306801991326**
Status : **Not Answered**
Chosen Option : **--**

Q.69 Following the fundamental principles of surveying, the minimum number of control points required for establishing a new station is _____.

Ans
✓ 1. 2
✗ 2. 4
✗ 3. 1
✗ 4. 3

Question ID : **630680192170**
Option 1 ID : **630680745281**
Option 2 ID : **630680745283**
Option 3 ID : **630680745284**
Option 4 ID : **630680745282**
Status : **Answered**
Chosen Option : **1**

Q.70 As per Euler's theory, for which of the following end conditions is the longest effective length of a column obtained?

Ans
✗ 1. When both the ends of the column are fixed
✗ 2. When both the ends of the column are hinged
✗ 3. When one end of the column is fixed and the other end is hinged
✓ 4. When one end of the column is fixed and the other end is free

Question ID : **630680338712**
Option 1 ID : **6306801317501**
Option 2 ID : **6306801317503**
Option 3 ID : **6306801317504**
Option 4 ID : **6306801317502**
Status : **Answered**
Chosen Option : **4**

Q.71 What are fixed time traffic signals?

Ans
✗ 1. Signals that change timing based on traffic flow
✓ 2. Signals that have a fixed duration for each phase
✗ 3. Signals that adjust timing based on weather conditions
✗ 4. Signals that are manually controlled by a traffic officer

Question ID : **630680377393**
Option 1 ID : **6306801470635**
Option 2 ID : **6306801470636**
Option 3 ID : **6306801470637**
Option 4 ID : **6306801470638**
Status : **Answered**
Chosen Option : **2**

FREE! Download SSC CGL, CHSL E-BOOKS CLICK HERE

CICK TO DOWNLOAD : SSC JUNIOR ENGINEER PDF NOTES

Q.72 Identify the INCORRECT statement with respect to concrete Stress block in compression of a singly reinforced cement concrete section.

Ans

✗ 1. The bending stress at the neutral axis of the section is zero.

✓ 2. The bending stress at extreme fibre is 0.67 f_{ck}.

✗ 3. The depth of centre of compressive force from the extreme top fibre in compression is $0.42x_u$.

✗ 4. The area of stress block is equal to $0.36f_{ck}x_u$.

Question ID : **630680218642**
Option 1 ID : **630680848476**
Option 2 ID : **630680848477**
Option 3 ID : **630680848478**
Option 4 ID : **630680848475**
Status : **Answered**
Chosen Option : **4**

Q.73 The sound pressure is measured in:

Ans

✗ 1. watt

✗ 2. decibel

✗ 3. hertz

✓ 4. N/m^2

Question ID : **630680392538**
Option 1 ID : **6306801530501**
Option 2 ID : **6306801530498**
Option 3 ID : **6306801530499**
Option 4 ID : **6306801530500**
Status : **Answered**
Chosen Option : **2**

Q.74 Ozone layer is important for us to protect us from UV rays. Which of the following is correct regarding ozone?

Ans

✓ 1. Ozone is a pollutant gas for both animals and human beings.

✗ 2. Ozone is a pollutant gas for human beings and non-pollutant gas for animals.

✗ 3. Ozone gets converted into oxygen in the human body.

✗ 4. Ozone is a non-pollutant gas.

Question ID : **630680370936**
Option 1 ID : **6306801445069**
Option 2 ID : **6306801445068**
Option 3 ID : **6306801445070**
Option 4 ID : **6306801445067**
Status : **Answered**
Chosen Option : **4**

FREE! Download SSC CGL, CHSL E-BOOKS CLICK HERE

CICK TO DOWNLOAD : SSC JUNIOR ENGINEER PDF NOTES

Q.75 In approximate quantities method of preparing approximate estimate, wall foundations are measured in _____.

Ans
✗ 1. square metre
✓ 2. metre
✗ 3. cubic metre
✗ 4. kilogram

Question ID : **630680504130**
Option 1 ID : **6306801970082**
Option 2 ID : **6306801970081**
Option 3 ID : **6306801970083**
Option 4 ID : **6306801970084**
Status : **Answered**
Chosen Option : **3**

Q.76 The capacity of doing work by a skilled labour in the form of quantity of work per day is known as _____.

Ans
✗ 1. standard work
✗ 2. extra work
✓ 3. outturn work
✗ 4. lift work

Question ID : **630680211782**
Option 1 ID : **630680821275**
Option 2 ID : **630680821276**
Option 3 ID : **630680821277**
Option 4 ID : **630680821278**
Status : **Answered**
Chosen Option : **3**

Q.77 Which of the following is the purpose of providing catch pits in a sewer system?

Ans
✓ 1. To prevent the entry of silt, grit, debris, etc. contained in the rainwater
✗ 2. To provide a connection between the high-level branch sewer to the low-level main sewer
✗ 3. To hold and throw water into the sewer
✗ 4. To exclude grease and oil from sewage

Question ID : **630680509476**
Option 1 ID : **6306801991173**
Option 2 ID : **6306801991174**
Option 3 ID : **6306801991175**
Option 4 ID : **6306801991176**
Status : **Answered**
Chosen Option : **1**

FREE! Download SSC CGL, CHSL E-BOOKS CLICK HERE

CICK TO DOWNLOAD : SSC JUNIOR ENGINEER PDF NOTES

Q.78 If a cantilever beam is subjected to an upward point load at the free end, the nature of the stresses developed will be:

Ans
✔ 1. compressive above the neutral axis and tensile below the neutral axis of the beam cross-section
✘ 2. compressive below as well as above the neutral axis of the beam cross-section
✘ 3. tensile above the neutral axis and compressive below the neutral axis of the beam cross-section
✘ 4. tensile above as well as below the neutral axis of the beam cross-section

Question ID : **630680338690**
Option 1 ID : **6306801317413**
Option 2 ID : **6306801317415**
Option 3 ID : **6306801317414**
Option 4 ID : **6306801317416**
Status : **Answered**
Chosen Option : **1**

Q.79 Which of the following statements gives an INCORRECT application of GPS?

Ans
✔ 1. GPS can be used to determine the position of a point in deep, underground mines.
✘ 2. GPS can be used to track the movement of vehicles.
✘ 3. GPS can be used to determine the time accurately.
✘ 4. GPS can be used for preparation of maps.

Question ID : **630680506216**
Option 1 ID : **6306801978383**
Option 2 ID : **6306801978384**
Option 3 ID : **6306801978382**
Option 4 ID : **6306801978381**
Status : **Answered**
Chosen Option : **3**

Q.80 _____ determines the thickness of plywood board.

Ans
✘ 1. plie length
✔ 2. number of plie layers
✘ 3. plie area
✘ 4. plie width

Question ID : **630680198677**
Option 1 ID : **630680770667**
Option 2 ID : **630680770670**
Option 3 ID : **630680770668**
Option 4 ID : **630680770669**
Status : **Answered**
Chosen Option : **2**

FREE! Download SSC CGL, CHSL E-BOOKS CLICK HERE

CICK TO DOWNLOAD : SSC JUNIOR ENGINEER PDF NOTES

Q.81 The formal acceptance of the proposal of a work by the concerned department is known as _____.

Ans
✔ 1. administrative approval
✘ 2. technical approval
✘ 3. preliminary approval
✘ 4. proposal approval

Question ID : **630680504140**
Option 1 ID : **6306801970121**
Option 2 ID : **6306801970122**
Option 3 ID : **6306801970123**
Option 4 ID : **6306801970124**
Status : **Not Answered**
Chosen Option : **--**

Q.82 Which of the following type of asphalt is better suited for surface sealing and dust control in flexible pavements?

Ans
✘ 1. Cold mix asphalt
✘ 2. Hot mix asphalt
✔ 3. Emulsified asphalt
✘ 4. Cutback asphalt

Question ID : **630680383114**
Option 1 ID : **6306801493366**
Option 2 ID : **6306801493365**
Option 3 ID : **6306801493364**
Option 4 ID : **6306801493363**
Status : **Not Answered**
Chosen Option : **--**

Q.83 Identify whether the following statements are true or false.
Statement I: Domestic sewage is a major source of water pollution.
Statement II: Water collected/available at source will always be pure.

Ans
✘ 1. Both Statements I and II are true
✔ 2. Statement I is true, but Statement II is false
✘ 3. Both Statements I and II are false
✘ 4. Statement I is false and Statement II is true

Question ID : **630680509499**
Option 1 ID : **6306801991267**
Option 2 ID : **6306801991265**
Option 3 ID : **6306801991268**
Option 4 ID : **6306801991266**
Status : **Answered**
Chosen Option : **2**

FREE! Download SSC CGL, CHSL E-BOOKS CLICK HERE

CICK TO DOWNLOAD : SSC JUNIOR ENGINEER PDF NOTES

Q.84 Self-priming pumps overshadow the function of the _____.

Ans

✗ 1. wear rate

✓ 2. self-auxiliary device

✗ 3. corrosion device

✗ 4. cavitation device

Question ID : **630680506958**
Option 1 ID : **6306801981338**
Option 2 ID : **6306801981337**
Option 3 ID : **6306801981339**
Option 4 ID : **6306801981340**
Status : **Answered**
Chosen Option : **1**

Q.85 Which of the following statements is INCORRECT?

Ans

✗ 1. The natural outflow of groundwater at the Earth's surface is said to form a spring.

✗ 2. Infiltration well is a sub-surface source of water.

✓ 3. A cavity type tube well draws water from the bottom as well as from the sides of the well.

✗ 4. Surface sources of water are generally contaminated and cannot be used without treatment.

Question ID : **630680509465**
Option 1 ID : **6306801991131**
Option 2 ID : **6306801991129**
Option 3 ID : **6306801991130**
Option 4 ID : **6306801991132**
Status : **Answered**
Chosen Option : **3**

Q.86 Two simply supported beams with central (mid span) concentrated loads have the following particulars. Compare the slope at the ends.

Particulars	Beam A	Beam B
Length of the beam	5 m	10 m
EI	EI	2EI
Value of central concentrated load	2 kN	1 kN

Ans

✗ 1. Slope of beam A > Slope of beam B

✗ 2. Slope of beam A < Slope of beam B

✓ 3. Slope of beam A = Slope of beam B

✗ 4. Insufficient data to compare the slopes

Question ID : **630680426832**
Option 1 ID : **6306801665405**
Option 2 ID : **6306801665406**
Option 3 ID : **6306801665407**
Option 4 ID : **6306801665408**
Status : **Answered**
Chosen Option : **3**

FREE! Download SSC CGL, CHSL E-BOOKS CLICK HERE

CICK TO DOWNLOAD : SSC JUNIOR ENGINEER PDF NOTES

Q.87 How does the atmospheric pressure (AP) vary with respect to the altitude?

Ans
✗ 1. It remains constant at all heights
✗ 2. AP either increases or decreases depending only on temperature
✗ 3. AP increases with increase in altitude
✓ 4. AP decreases with increase in altitude

Question ID : **630680412950**
Option 1 ID : **6306801610626**
Option 2 ID : **6306801610625**
Option 3 ID : **6306801610623**
Option 4 ID : **6306801610624**
Status : **Answered**
Chosen Option : **4**

Q.88 The priming of a centrifugal pump is necessary:

Ans
✗ 1. to reduce pressure
✗ 2. to reduce the temperature of water
✗ 3. to increase discharge
✓ 4. to remove air from the parts of the pump

Question ID : **630680385082**
Option 1 ID : **6306801501217**
Option 2 ID : **6306801501215**
Option 3 ID : **6306801501216**
Option 4 ID : **6306801501214**
Status : **Answered**
Chosen Option : **4**

Q.89 For a given soil sample, with increase in compaction effort, the Optimum Moisture Content (OMC) ..... (Assume all other factors remain the same)

Ans
✗ 1. first increases and then, decreases
✓ 2. Decreases
✗ 3. first decreases and then, increases
✗ 4. Increases

Question ID : **630680181940**
Option 1 ID : **630680704996**
Option 2 ID : **630680704994**
Option 3 ID : **630680704997**
Option 4 ID : **630680704995**
Status : **Answered**
Chosen Option : **1**

Q.90 Which of the following is NOT the main criterion for selection of hydraulic pumps?

Ans
✗ 1. Pressure at inlet and outlet of the pump
✗ 2. Flow rate requirement
✓ 3. atmospheric pressure
✗ 4. Viscocity of fluid to be pumped

Question ID : **630680506954**
Option 1 ID : **6306801981324**
Option 2 ID : **6306801981321**
Option 3 ID : **6306801981322**
Option 4 ID : **6306801981323**
Status : **Answered**
Chosen Option : **3**

FREE! Download SSC CGL, CHSL E-BOOKS CLICK HERE

CICK TO DOWNLOAD : SSC JUNIOR ENGINEER PDF NOTES

Q.91 Tellurometer, a long-range EDM, uses _____ for distance measurement.

Ans
- ✗ 1. visible light waves
- ✓ 2. microwaves
- ✗ 3. ultraviolet waves
- ✗ 4. infrared waves

Question ID : **630680506237**
Option 1 ID : **6306801978466**
Option 2 ID : **6306801978465**
Option 3 ID : **6306801978468**
Option 4 ID : **6306801978467**
Status : **Answered**
Chosen Option : **2**

Q.92 Which of the following types of fibre is classified as a synthetic fibre?

Ans
- ✗ 1. Jute fibre
- ✗ 2. Basalt fibre
- ✗ 3. Steel fibre
- ✓ 4. Polyester fibre

Question ID : **630680357695**
Option 1 ID : **6306801392769**
Option 2 ID : **6306801392772**
Option 3 ID : **6306801392770**
Option 4 ID : **6306801392771**
Status : **Answered**
Chosen Option : **4**

Q.93 As per the Indian standard code (2470 - 1985, Part 1), the minimum width of the septic tank assumed for design purpose is _____.

Ans
- ✗ 1. 100 cm
- ✗ 2. 125 cm
- ✗ 3. 50 cm
- ✓ 4. 75 cm

Question ID : **630680339568**
Option 1 ID : **6306801320795**
Option 2 ID : **6306801320796**
Option 3 ID : **6306801320793**
Option 4 ID : **6306801320794**
Status : **Answered**
Chosen Option : **4**

FREE! Download SSC CGL, CHSL E-BOOKS CLICK HERE

CICK TO DOWNLOAD : SSC JUNIOR ENGINEER PDF NOTES

Q.94 In a falling head test, the initial head level is 100 cm and the head level after 100 seconds is 10 cm. The area of cross-section of stand-pipe is 10 cm^2, and the area of cross-section of soil sample is 100 cm^2. Find the permeability of soil sample if the length of sample is 20 cm.

Ans
- ✗ 1. 0.023 cm/s
- ✗ 2. 2.3 cm/s
- ✓ 3. 0.046 cm/s
- ✗ 4. 4.6 cm/s

Question ID : **630680504539**
Option 1 ID : **6306801971718**
Option 2 ID : **6306801971720**
Option 3 ID : **6306801971717**
Option 4 ID : **6306801971719**
Status : **Not Attempted and Marked For Review**
Chosen Option : **--**

Q.95 What is the by-product that is formed by smelting Pig iron at 1500°C?

Ans
- ✗ 1. Silica fume
- ✗ 2. Surkhi
- ✓ 3. Blast furnace slag
- ✗ 4. Fly ash

Question ID : **630680509705**
Option 1 ID : **6306801992025**
Option 2 ID : **6306801992028**
Option 3 ID : **6306801992026**
Option 4 ID : **6306801992027**
Status : **Answered**
Chosen Option : **4**

Q.96 which of the following IS sieve size is used, to check the fineness of cement by sieve test?

Ans
- ✗ 1. 37.5 μm
- ✗ 2. 15 μm
- ✗ 3. 20 μm
- ✓ 4. 90 μm

Question ID : **630680205207**
Option 1 ID : **630680795689**
Option 2 ID : **630680795687**
Option 3 ID : **630680795688**
Option 4 ID : **630680795690**
Status : **Answered**
Chosen Option : **4**

FREE! Download SSC CGL, CHSL E-BOOKS CLICK HERE

CICK TO DOWNLOAD : SSC JUNIOR ENGINEER PDF NOTES

Q.97 Timber can be treated to make it fire-resistant by which of the following processes?

Ans
✗ 1. Seasoning process
✗ 2. Applying creosote oil into timber
✗ 3. Coating with tar paint
✓ 4. Soaking it in ammonium sulphate

Question ID : **630680504079**
Option 1 ID : **6306801969879**
Option 2 ID : **6306801969880**
Option 3 ID : **6306801969878**
Option 4 ID : **6306801969877**
Status : **Answered**
Chosen Option : **4**

Q.98 Which of the following laws states that the compressive strength of hardened concrete is inversely proportional to the water-cement ratio, when the concrete mix is of workable consistency?

Ans
✗ 1. Archimede's Law
✓ 2. Abram's Law
✗ 3. Coulomb's Law
✗ 4. Avogadro's Law

Question ID : **630680160619**
Option 1 ID : **630680621849**
Option 2 ID : **630680621848**
Option 3 ID : **630680621851**
Option 4 ID : **630680621850**
Status : **Answered**
Chosen Option : **2**

Q.99 A sample of soil failed in a triaxial test under a deviator stress of 200 kN/m^2 when the confining pressure was 100 kN/m^2. For the sample, if the confining pressure had been 200 kN/m^2, what would have been the deviator stress at failure? Assume c = 0.

Ans
✗ 1. 600 kN/m^2
✓ 2. 400 kN/m^2
✗ 3. 500 kN/m^2
✗ 4. 100 kN/m^2

Question ID : **630680504513**
Option 1 ID : **6306801971613**
Option 2 ID : **6306801971614**
Option 3 ID : **6306801971616**
Option 4 ID : **6306801971615**
Status : **Answered**
Chosen Option : **2**

FREE! Download SSC CGL, CHSL E-BOOKS CLICK HERE

CICK TO DOWNLOAD : SSC JUNIOR ENGINEER PDF NOTES

Q.100 Compaction Test 1- Weight of hammer = 10 kg, Height of fall = 500 mm, Number of layers = 3, Number of blows per layer = 25.
Compaction Test 2- Weight of hammer = 5 kg, Height of fall = 250 mm, Number of layers = 6, Number of blows per layer = 25.
The ratio of compactive energy of compaction test 1 to that of compaction test 2 is:

Ans

✗ 1. 8

✓ 2. 2

✗ 3. 4

✗ 4. 0.5

Question ID : **630680504544**
Option 1 ID : **6306801971739**
Option 2 ID : **6306801971737**
Option 3 ID : **6306801971738**
Option 4 ID : **6306801971740**
Status : **Answered**
Chosen Option : **3**

FREE! Download SSC CGL, CHSL E-BOOKS CLICK HERE