Downloaded From :http://sscportal.in/

Section : **General Intelligence**

Q.1 Select the correct mirror image of the given combination when the mirror is placed to the right side of it.

MuNICiPalItY

Ans

✔ 1. 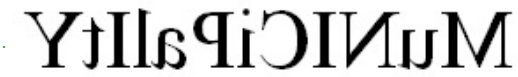

✘ 2. 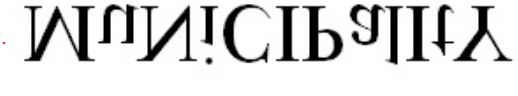

✘ 3. 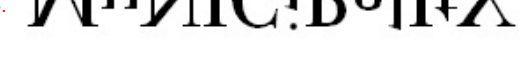

✘ 4. 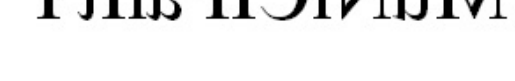

Question ID : **6549788190**
Status : **Answered**
Chosen Option : **1**

Downloaded From FREE! Download SSC CGL, CHSL E-BOOKS CLICK HERE Courtesy : CHSL

Downloaded From : http://sscportal.in/

Q.2 **Select the correct option that indicates the arrangement of the given words in the order in which they appear in an English dictionary.**

1. Permanent
2. Pedagogy
3. Permutation
4. Pensioner
5. Peculation

Ans
✗ 1. 2, 5, 3, 1, 4
✗ 2. 5, 4, 2, 1, 3
✓ 3. 5, 2, 4, 1, 3
✗ 4. 2, 5, 1, 4, 3

Question ID : **6549786558**
Status : **Answered**
Chosen Option : **3**

Q.3 **Select the combination of letters that when sequentially placed in the blanks of the given series will complete the series.**

K _ N U M _ L _ U M K L N _ _

Ans
✓ 1. L K N U M
✗ 2. U N K M L
✗ 3. K U N L M
✗ 4. K N U M L

Question ID : **6549789791**
Status : **Answered**
Chosen Option : **1**

Q.4 **Select the correct combination of mathematical signs to sequentially replace the * signs and balance the given equation.**

2 * 400 * 7605 * 9 * 45 = 0

Ans
✗ 1. −,×, ÷, +
✗ 2. ×, ÷,−, +
✓ 3. ×, −, ÷, +
✗ 4. −,×, +, ÷

Question ID : **6549788168**
Status : **Answered**
Chosen Option : **3**

Q.5 **'Orthopaedician' is related to 'Bones' and 'Dermatologist' is related to 'Skin' in the same way as 'Neonatologist' is related to '_____'.**

Ans
✓ 1. Infants
✗ 2. Hormones
✗ 3. Nervous system
✗ 4. Immunity

Question ID : **6549788178**
Status : **Answered**
Chosen Option : **4**

Downloaded From FREE! Download SSC CGL, CHSL E-BOOKS CLICK HERE Courtesy : CHSL

Downloaded From : http://sscportal.in/

Q.6

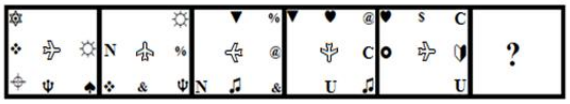

Select the figure from among the given options that can replace the question mark (?) in the following series.

Ans

✔ 1.

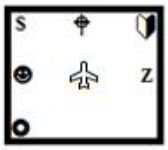

✘ 2.

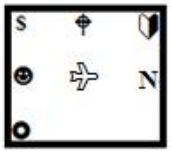

✘ 3.

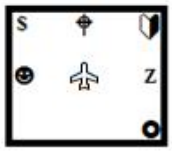

✘ 4.

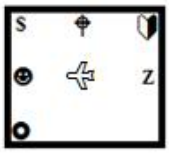

Question ID : **6549786570**
Status : **Answered**
Chosen Option : **1**

Q.7 **Select the option that is related to the third letter-cluster in the same way as the second letter-cluster is related to the first letter-cluster.**

FLORA : AFLOR : : ALTER : ?

Ans

✘ 1. RTALE

✘ 2. RATLE

✘ 3. AERLT

✔ 4. AELRT

Question ID : **6549788177**
Status : **Marked For Review**
Chosen Option : **2**

Downloaded From FREE! Download SSC CGL, CHSL E-BOOKS CLICK HERE Courtesy : CHSL

Downloaded From : http://sscportal.in/

Q.8

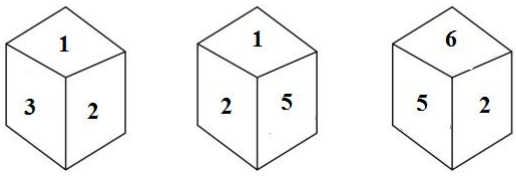

Three different positions of the same dice are shown. Select the number that will be on the face opposite to the face showing '6'.

Ans
1. 3
2. 4
3. 1 ✔
4. 2

Question ID : **6549786569**
Status : **Answered**
Chosen Option : **3**

Q.9 **Three of the following four words are alike in a certain way and one is different. Select the odd one.**

Ans
1. Grunt ✔
2. Cygnet
3. Nymph
4. Fawn

Question ID : **6549788183**
Status : **Not Answered**
Chosen Option : **--**

Q.10

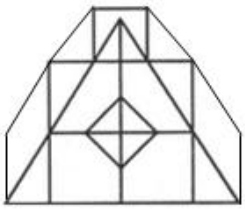

Find the number of triangles in the given figure.

Ans
1. 21
2. 23 ✔
3. 20
4. 22

Question ID : **6549786571**
Status : **Not Attempted and Marked For Review**
Chosen Option : **--**

Downloaded From FREE! Download SSC CGL, CHSL E-BOOKS CLICK HERE Courtesy : CHSL

Downloaded From : http://sscportal.in/

Q.11 **In a certain code language, LOCATE is coded as 243024264022 and POETRY is coded as 323022403650. How will AVOID be coded in that language?**

Ans
✔ 1. 2644301823
✘ 2. 2441632803
✘ 3. 2643408132
✘ 4. 2446180323

Question ID : **6549786560**
Status : **Marked For Review**
Chosen Option : **2**

Q.12 **Four letter-clusters have been given, out of which three are alike in some manner and one is different. Select the letter-cluster that is different.**

Ans
✔ 1. PBGF
✘ 2. MNBS
✘ 3. HJDT
✘ 4. LKHZ

Question ID : **6549786566**
Status : **Answered**
Chosen Option : **4**

Q.13 **Select the number that can replace the question mark (?) in the following series.**

23, 29, 31, 37, 41, 43, 47, ?

Ans
✘ 1. 49
✘ 2. 59
✘ 3. 51
✔ 4. 53

Question ID : **6549788172**
Status : **Answered**
Chosen Option : **4**

Q.14 **In a code language, SILVER is written as JDQMXQ and WISDOM is written as IDRJXR. How will KENSTAR be written as in that language?**

Ans
✘ 1. FZPWINY
✘ 2. FZWIPYN
✔ 3. FZPIWNY
✘ 4. FPZWINY

Question ID : **6549788175**
Status : **Not Attempted and Marked For Review**
Chosen Option : **--**

Downloaded From FREE! Download SSC CGL, CHSL E-BOOKS CLICK HERE Courtesy : CHSL

Downloaded From : http://sscportal.in/

Q.15 **Four numbers have been given, out of which three are alike in some manner and one is different. Select the number that is different.**

Ans

✗ 1. 5378

✗ 2. 8276

✓ 3. 6394

✗ 4. 7286

Question ID : **6549786557**
Status : **Answered**
Chosen Option : **3**

Q.16 **In the following question, the second number is related to the first number in some way, choose the alternative which is similarly related to the third number.**

64 : 729 : : 49 : ?

Ans

✓ 1. 512

✗ 2. 645

✗ 3. 489

✗ 4. 558

Question ID : **6549786553**
Status : **Answered**
Chosen Option : **1**

Downloaded From FREE! Download SSC CGL, CHSL E-BOOKS CLICK HERE Courtesy : CHSL

Downloaded From : http://sscportal.in/

Q.17

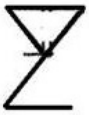

Select the option in which the given figure is embedded (rotation is NOT allowed).

Ans

✗ 1.

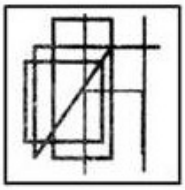

✗ 2.

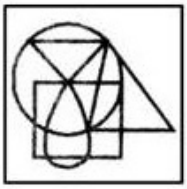

✓ 3.

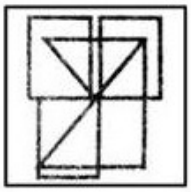

✗ 4.

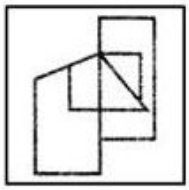

Question ID : **6549788188**
Status : **Answered**
Chosen Option : **3**

Q.18 The ratio of the monthly incomes of three employees, Saloni, Reema and Kalyani, is 54 : 21 : 59, respectively. If Reema's annual income is ₹5,04,000, what is the sum of Saloni's and Kalyani's annual income?

Ans

✗ 1. ₹27,21,000

✓ 2. ₹27,12,000

✗ 3. ₹21,27,000

✗ 4. ₹21,72,000

Question ID : **6549786551**
Status : **Answered**
Chosen Option : **2**

Downloaded From FREE! Download SSC CGL, CHSL E-BOOKS CLICK HERE Courtesy : CHSL

Downloaded From : http://sscportal.in/

Q.19 **Three statements are given, followed by four conclusions numbered I, II, III and IV. Assuming the statements to be true, even if they seem to be at variance with commonly known facts, decide which of the conclusions logically follow(s) from the statements.**

Statements:
All books are pens.
All pens are erasers.
All erasers are files.

Conclusions :
I. All pens are files.
II. All pens are books.
III. All files are books.
IV. All files are pens.

Ans

✗ 1. Both conclusions II and IV follow

✓ 2. Only conclusion I follows

✗ 3. Only conclusion III follows

✗ 4. Neither conclusion I nor II follows

Question ID : **6549788184**
Status : **Answered**
Chosen Option : **2**

Q.20 Select the Venn diagram that best represents the relationship between the following classes.

Parabola, Polygon, Hexagon

Ans

✗ 1. 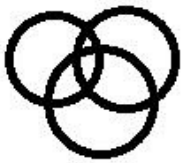

✗ 2. 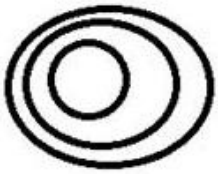

✗ 3. 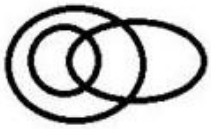

✓ 4. 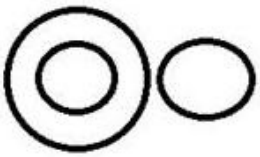

Question ID : **6549786575**
Status : **Answered**
Chosen Option : **4**

Downloaded From FREE! Download SSC CGL, CHSL E-BOOKS CLICK HERE Courtesy : CHSL

Downloaded From : http://sscportal.in/

Q.21 **Select the option in which the words share the same relationship as that shared by the given pair of words.**

Bind : Release

Ans

✗ 1. Gorgeous : Dazzling

✗ 2. Cunning : Smart

✓ 3. Genuine : Spurious

✗ 4. Blame : Criticism

Question ID : **6549786565**
Status : **Answered**
Chosen Option : **3**

Q.22 **Study the given pattern carefully and select the number that can replace the question mark (?) in it.**

10 58 4
8 34 2
6 90 ?

Ans

✗ 1. 14

✗ 2. 8

✓ 3. 12

✗ 4. 10

Question ID : **6549786555**
Status : **Not Attempted and Marked For Review**
Chosen Option : **--**

Q.23 **Select the set in which the numbers are related in the same way as are the numbers of the following set.**

(19, 53, 215)

Ans

✓ 1. (13, 35, 143)

✗ 2. (15, 49, 199)

✗ 3. (18, 50, 230)

✗ 4. (17, 47,112)

Question ID : **6549788170**
Status : **Not Attempted and Marked For Review**
Chosen Option : **--**

Downloaded From FREE! Download SSC CGL, CHSL E-BOOKS CLICK HERE Courtesy : CHSL

Downloaded From : http://sscportal.in/

Q.24

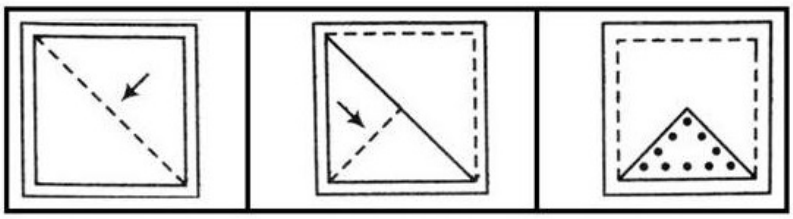

A paper is folded and cut as shown below. How will it appear when unfolded?

Ans

✗ 1.

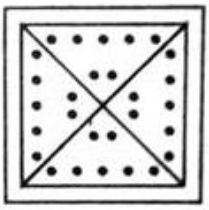

✓ 2.

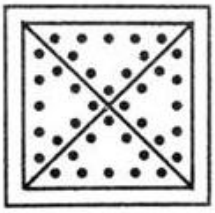

✗ 3.

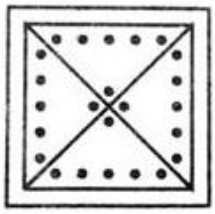

✗ 4.

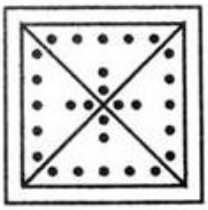

Question ID : **6549788189**
Status : **Answered**
Chosen Option : **2**

Q.25 If 'A & B' means 'A is the brother of B', 'A # B' means 'A is the daughter of B', and 'A @ B' means 'A is the wife of B', then how is K related to Z in the following expression?

'Z @ R & T # H @ K'

Ans

✓ 1. Father-in-law

✗ 2. Paternal grandfather

✗ 3. Paternal uncle

✗ 4. Father

Question ID : **6549787372**
Status : **Not Attempted and Marked For Review**
Chosen Option : **--**

Downloaded From FREE! Download SSC CGL, CHSL E-BOOKS CLICK HERE Courtesy : CHSL