Download From : www.sscportal.in

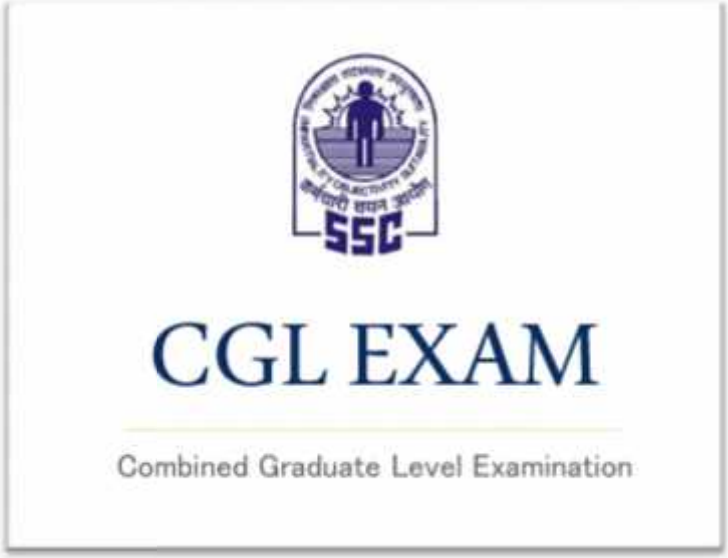


# SSC CGL (Tier - 1) Online Exam Paper - 2016 "held on 10 September 2016" (Reasoning)

**EXAM DATE : 10 September 2016**

**EXAM NAME : SSC Examination 2016**

**TOTAL MARKS : 200**

**Question 1.Select the related word/letters/numbers from the given alternatives:**

**Cytology : Cells :: ? : Birds**

**Options:**

1) Odontology

2) Mycology

3) Etymology

4) Ornithology

**Correct Answer: Ornithology**

**Question 2.Select the related word/letters/numbers from the given alternatives:**

**RIGT : WDBY :: FUSH : ?**

**Options:**

1) PKJQ

2) BYWD

3) DXWB

4) QKJR

**Correct Answer: BYWD**

Download From : www.sscportal.in COURTESY : SSC

Download From : www.sscportal.in

**Question 3.Select the related word/letters/numbers from the given alternatives:**

**42 : 56 :: 110 : ?**

**Options:**

1) 18

2) 132

3) 136

4) 140

**Correct Answer: 132**

**Question 4. For the following questions**

**Find the odd word/letters/number from the given alternatives.**

**Options:**

1) Rupee

2) Pound

3) Yen

4) Currency

**Correct Answer: Currency**

**Question 5. For the following questions**

**Find the odd word/letters/number from the given alternatives.**

**Options:**

1) DAEH

2) KIMP

3) HEIL

4) FCGJ

**Correct Answer: KIMP**

**Question 6. For the following questions**

**Find the odd word/letters/number from the given alternatives.**

**Options:**

1) 436

2) 284

3) 507

4) 365

**Correct Answer: 284**

**Question 7.Arrange the following words as per order in the dictionary**

**1. Direction 2. Directed 3. Director 4.Directing**

**Options:**

Download From : www.sscportal.in COURTESY : SSC

Download From : www.sscportal.in

1) 1, 4, 3, 2

2) 2, 4, 1, 3

3) 4, 2, 3, 1

4) 4, 1, 2, 3

**Correct Answer: 2, 4, 1, 3**

**Question 8.A series is given, with one term missing. Choose the correct alternative from the given ones that will complete the series.**

**IGT, JHS, KIR, LJQ, MKP, ?**

**Options:**

1) LOP

2) NOP

3) NLO

4) LNO

**Correct Answer: NLO**

**Question 9.A series is given, with one term missing. Choose the correct alternative from the given ones that will complete the series.**

**6, 10, 18, 34, ?, 130**

**Options:**

1) 78

2) 52

3) 66

4) 94

**Correct Answer: 66**

**Question 10.Introducing Reeta, Monica said, "She is the only daughter of my father's only daughter." How is Monica related to Reeta?**

**Options:**

1) Aunt

2) Niece

3) Cousin

4) Mother

**Correct Answer: Mother**

**Question 11.In a row of students, if John , who is 16th from the left, and Johnson, who is 8th from the right, interchange their positions, John becomes 33rd from left. How many students are there in a row?**

**Options:**

1) 38

2) 39

Download From : www.sscportal.in COURTESY : SSC

Download From : www.sscportal.in

3) 40

4) 41

**Correct Answer: 40**

**Question 12.From the given alternative words, select the word which cannot be formed using the letters of the given word:**

**ADMISSION**

**Options:**

1) MISSION

2) DISMISS

3) MASONS

4) NOMADS

**Correct Answer: DISMISS**

**Question 13.If in a certain language TEACHER is coded as QBXZEBO, then how is STUDENT coded in the same language?**

**Options:**

1) PQRBAQK

2) PQRABKQ

3) PQRKBAQ

4) PRKQBAQ

**Correct Answer: PQRABKQ**

**Question 14.If 'x' means addition, '' means division, '÷' means subtraction and '+' means multiplication, then which of the equations is correct?**

**Options:**

1) 16 x 5 ÷ 10 + 4 3= 19

2) 16 + 5 ÷ 10 x 4 3 = 9

3) 16 + 5 10 x 4 ÷ 3 = 9

4) 16 5 x 10 ÷ 4 + 3 = 12

**Correct Answer: 16 + 5 10 x 4 ÷ 3 = 9**

**Question 15.If 4 x 5 x 2 = 524, 3 x 7 x 2 = 723 and 6 x 8 x 7 = 876 then 9 x 4 x 5 = ?**

**Options:**

1) 495

2) 459

3) 549

4) 954

**Correct Answer: 459**

**Question 16.Select the missing numbers from the given responses**

Download From : www.sscportal.in COURTESY : SSC

Download From : www.sscportal.in


# SSC Constable (GD) Exam Study Kit

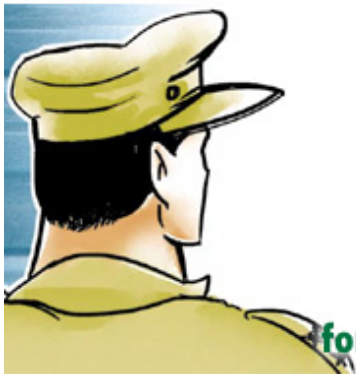

- 100% Written Exam Syllabus
- 700+ Pages, Printed Books
- 1500 MCQ, 8 Books
- Practice Question Papers
- 1 Year Current Affairs

50% OFF

~~₹ 3,200/-~~

₹ 1599/-

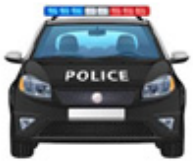


100% SAFE

for Exam Help Call Us at: +91 8800734161

IAS EXAM PORTAL

## What you will get:

- 100% Syllabus Covered
- 8 Booklets
- 700+ Pages
- Five Practice Papers
- One Year Current Affairs
- Current Affairs for Exam
- Guidance & Support from Our Experts

**Price of the Kit:**

~~Rs. 3,200~~

**Rs. 1,599/-**

*(Limited time Offer)*

Buy Online

VISA Maestro MasterCard RuPay

Net Banking

## Order Online (100% Safe)

Click here for Other Payment Options (Cash/NEFT/etc)

FOR MORE DETAILS CLICK HERE

50% OFF


Download From : www.sscportal.in COURTESY : SSC

Download From : www.sscportal.in

| | | |
|---|---|---|
| 43 | 25 | ? |
| 21 | 40 | 35 |
| 35 | 34 | 28 |

**Options:**

1) 36

2) 46

3) 40

4) 26

**Correct Answer: 36**

**Question 17.Johnson left for his office in his car. He drove 15km towards North and then 10km towards West. He then turned to the South and covered 5km. Further he turned to East & moved 8km. Finally he turned right and moved 10km. How far & in which direction is he from his starting point?**

**Options:**

1) 2 km, West

2) 5 km, East

3) 3 km, North

4) 3 km, South

**Correct Answer: 2 km, West**

**Question 18.**

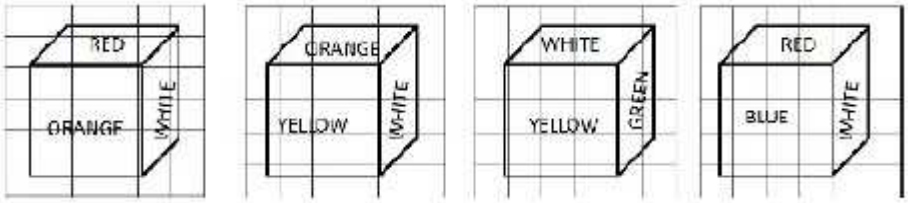

**Consider the given statement/s to be true and decide which of the given conclusions/assumptions can definitely be drawn from the given statement.**

**Statements:**

1. All stenographers are lazy.

2. Some men are stenographers.

**Conclusions:**

I. All lazy people are men.

II. Some men are lazy.

**Options:**

Download From : www.sscportal.in COURTESY : SSC

Download From : www.sscportal.in

1) Only conclusion I follows

2) Only conclusion II follows

3) Both conclusion I and conclusion II follow

4) Neither conclusion I nor conclusion II follows

**Correct Answer: Only conclusion II follows**

**Question 19.Four positions of a cube are shown below. Which color is opposite to white color in the given cubes?**

**Options:**

1) Orange

2) Blul

3) Red

4) Yellow

**Correct Answer: Blue**

**Question 20.Which one of the following figures best represents the relationship among Kitchen, House and Garden?**

**Options:**

Download From : www.sscportal.in COURTESY : SSC

Download From : www.sscportal.in

1)

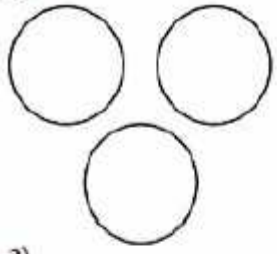

2)

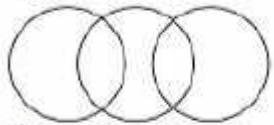

3)

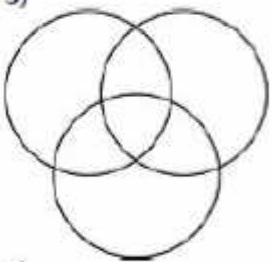

4)

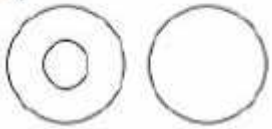

Correct Answer:

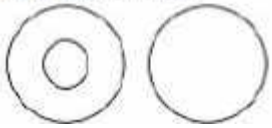

**Question 21.**

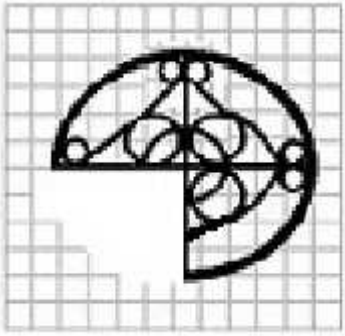

**Which answer figure will complete the pattern in the question figure?**

**Options:**

Download From : www.sscportal.in COURTESY : SSC

Download From : www.sscportal.in

1)

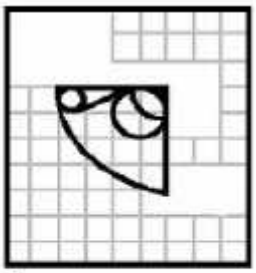

2)

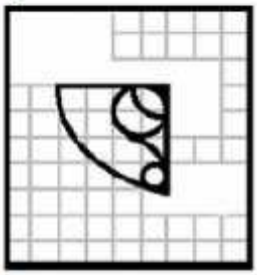

3)

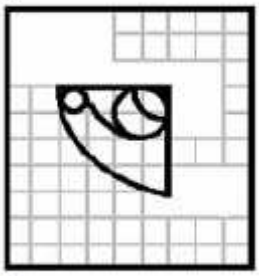

4)

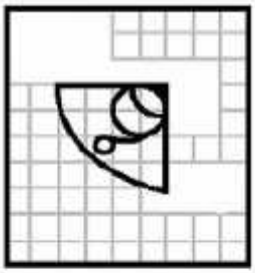

Correct Answer:

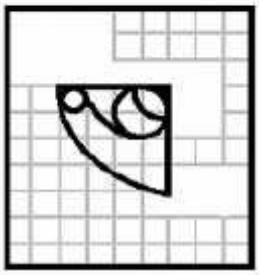

**Question 22.**

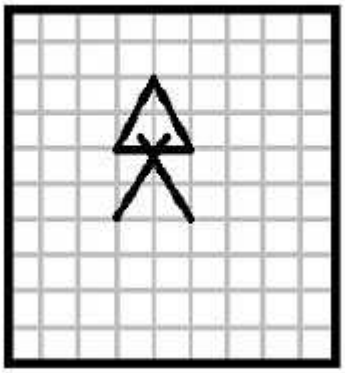

**From the given answer figures, select the one in which the question figure is hidden/embedded**

Download From : www.sscportal.in COURTESY : SSC

Download From : www.sscportal.in

Options:

1)

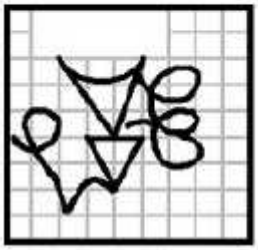

2)

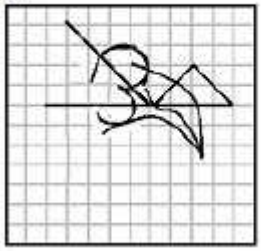

3)

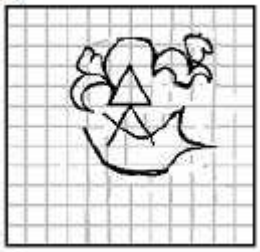

4)

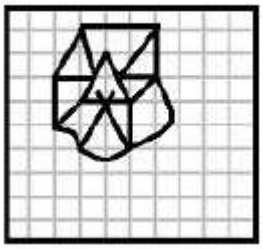

Download From : www.sscportal.in COURTESY : SSC

Download From : www.sscportal.in


# SSC Junior Engineer Exam Printed Study Kit

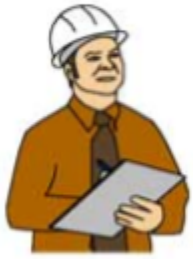

- 100% Syllabus Covered (Paper-1)
- 3 Books, 500+ Pages
- 2,000+ MCQs
- 5 Practice Tests (PDF Copy)
- 1 Year Current Affairs (PDF Copy)

50% OFF

~~₹ 3,000/-~~

₹ 1,499/-

FREE SHIPPING

Click Here for More Details

SSCPORTAL.IN

## What you will get:

- 100% Syllabus Covered
- 5 Booklets (Paper-1)
- 520+ Pages
- 2,000+ MCQs
- Five Practice Papers
- One Year Current Affairs
- Guidance & Support from Our Experts

**Price of the Kit:**

~~Rs. 3,000~~

**Rs. 1,499/-**

*(Limited time Offer)*

Buy Online

VISA Maestro MasterCard RuPay

Net Banking

## FOR MORE DETAILS CLICK HERE

## Order Online (100% Safe)

Click here for Other Payment Options (Cash/NEFT/etc)

50% OFF

CLICK HERE


Download From : www.sscportal.in COURTESY : SSC

Download From : www.sscportal.in

Correct Answer:

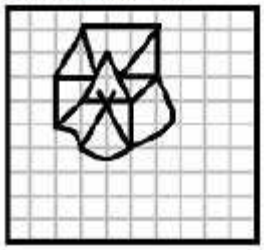

**Question 23.**

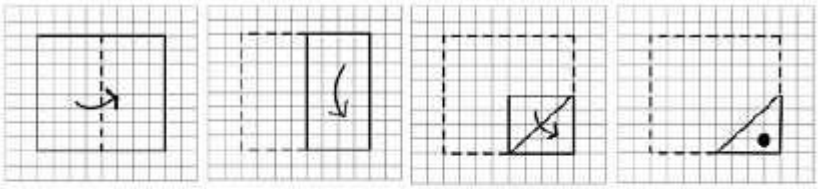

**A piece of paper is folded and cut as shown below in the question figures. From the given answer figures, indicate how it will appear when opened.**

Download From : www.sscportal.in COURTESY : SSC

Download From : www.sscportal.in

Options:

1)

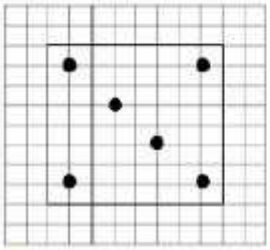

2)

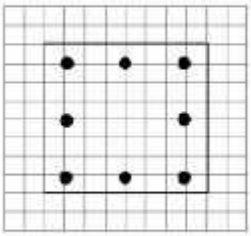

3)

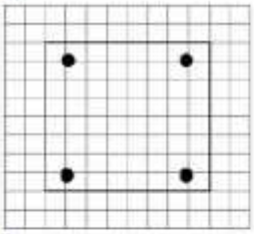

4)

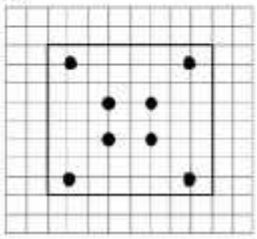

Correct Answer:

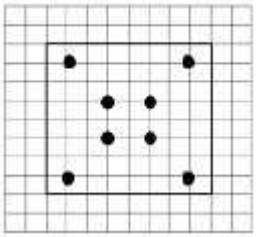

Download From : www.sscportal.in COURTESY : SSC

Download From : www.sscportal.in

**Question 24.**

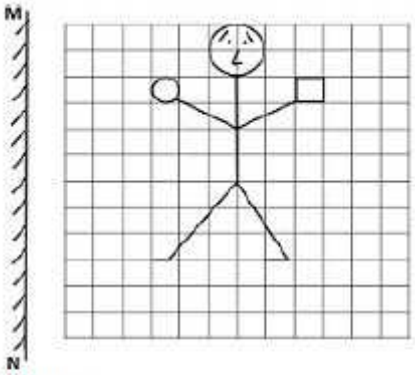

**If a mirror is placed on the line MN, then which of the answer figures is the right image of the given figure?**

**Options:**

1)

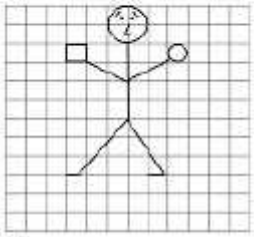

2)

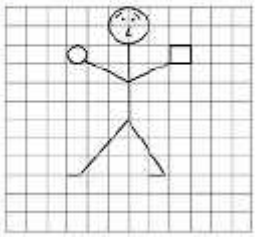

3)

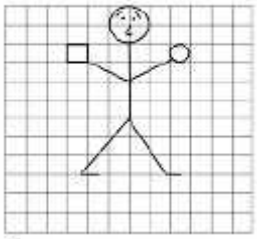

4)

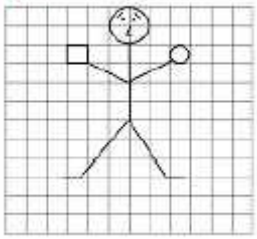

Download From : www.sscportal.in COURTESY : SSC

Download From : www.sscportal.in

Correct Answer:

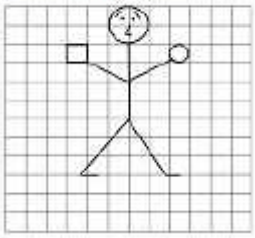

**Question 25.In the question, a word is represented by only one set of numbers as given in any one of the alternatives. The sets of numbers given in the alternatives are represented by two classes of alphabets as in two matrices given below. The columns and rows of Matrix I are numbered from 0 to 4 and that of Matrix II are numbered from 5 to 9. A letter from these matrices can be represented first by its row and next by its column, e.g., 'P' can be represented by 02, 13, etc., and 'A' can be represented by 57, 68, etc. Similarly you have to identify the set for the word 'GUNS'**

| | 0 | 1 | 2 | 3 | 4 |
|---|---|---|---|---|---|
| 0 | S | U | P | E | R |
| 1 | R | S | U | P | E |
| 2 | E | R | S | U | P |
| 3 | P | E | R | S | U |
| 4 | U | P | E | R | S |

| | 5 | 6 | 7 | 8 | 9 |
|---|---|---|---|---|---|
| 5 | G | L | A | N | D |
| 6 | D | G | L | A | N |
| 7 | N | D | G | L | A |
| 8 | A | N | D | G | L |
| 9 | L | A | N | D | G |

**Options:**

1) 88, 23, 59, 33

2) 66, 40, 67, 11

3) 55, 34, 77, 44

4) 99, 12, 86, 22

**Correct Answer: 99, 12, 86, 22**

Download From : www.sscportal.in COURTESY : SSC

Download From : www.sscportal.in

CGL EXAM

Combined Graduate Level Examination

# SSC EXAMS
## PRINTED STUDY NOTES

| | | |
|---|---|---|
| Study Material for SSC CGL (Tier-1) Examination | English | CLICK HERE |
| Study Kit for SSC CGL (Tier-2) Exam | English | CLICK HERE |
| Study Kit for SSC CHSL (10+2) Examination | English | CLICK HERE |
| Study Kit for SSC Stenographers (Grade 'C' & 'D') | English | CLICK HERE |
| Study Kit for Multitasking (Non-Technical) - MTS | English | CLICK HERE |
| Study Kit for SSC Constables (GD) Exam | English | CLICK HERE |
| Study Kit For SSC Sub-Inspectors in Delhi Police, CAPFs, CISF | English | CLICK HERE |
| Study Kit for SSC Junior Engineer Exam (Paper-1) | English | CLICK HERE |
| **IAS EXAMS STUDY MATERIALS** | | |
| Study Kit for IAS (Pre) GENERAL STUDIES Paper-1 (GS) | English | CLICK HERE |
| Study Kit for IAS (Pre) CSAT Paper-2(Aptitude) | English | CLICK HERE |
| सामान्य अध्ययन (GS) प्रारंभिक परीक्षा (Pre) पेपर-1 | हिन्दी | CLICK HERE |
| आई. ए. एस. (सी-सैट) प्रारंभिक परीक्षा पेपर -2 | हिन्दी | CLICK HERE |
| Gist of NCERT Study Kit For UPSC Exams | English | CLICK HERE |
| यूपीएससी परीक्षा के लिए एनसीईआरटी अध्ययन सामग्री | हिन्दी | CLICK HERE |

Download From : www.sscportal.in COURTESY : SSC