CICK TO DOWNLOAD : SSC CGL TIER-1 PDF NOTES

Combined Graduate Level Examination 2024 Tier I

Roll Number	
Candidate Name	
Venue Name	
Exam Date	19/09/2024
Exam Time	12:30 PM - 1:30 PM
Subject	Combined Graduate Level Examination Tier I

Section : **General Intelligence and Reasoning**

Q.1 In a certain code,

'it is raining' is coded as 'dy po ko',
'is raining now' is coded as 'po jo ko' and
'is now it' is coded as 'po jo dy'.

(All the codes are two-letter codes only.)

What is the code for 'raining'?

Ans
✔ 1. ko
✘ 2. dy
✘ 3. jo
✘ 4. po

Question ID : **630680797067**
Option 1 ID : **6306803123224**
Option 2 ID : **6306803123225**
Option 3 ID : **6306803123227**
Option 4 ID : **6306803123226**
Status : **Answered**
Chosen Option : **1**

Q.2 Select the number from among the given options that can replace the question mark (?) in the following series.
625, 382, 301, 274, 265, ?

Ans
✘ 1. 258
✔ 2. 262
✘ 3. 248
✘ 4. 260

Question ID : **630680411903**
Option 1 ID : **6306801606448**
Option 2 ID : **6306801606449**
Option 3 ID : **6306801606450**
Option 4 ID : **6306801606447**
Status : **Answered**
Chosen Option : **2**

FREE! Download SSC CGL, CHSL E-BOOKS CLICK HERE

CICK TO DOWNLOAD : SSC CGL TIER-1 PDF NOTES

Q.3 Select the figure from among the given option that can replace the question mark (?) in the following series.

		6			C			1			2	
2	=	1	M	6	P	P	M	6	C	1	=	?
P	C	M	1	=	2	=	2	C	6	M	P	

Ans

✗ 1.

		C
1	=	2
P	6	M

✗ 2.

		P
=	C	1
2	6	M

✗ 3.

		6
M	=	1
P	C	2

✓ 4.

		6
=	C	1
M	P	2

Question ID : **630680283524**
Option 1 ID : **6306801102217**
Option 2 ID : **6306801102218**
Option 3 ID : **6306801102216**
Option 4 ID : **6306801102215**
Status : **Answered**
Chosen Option : **4**

Q.4

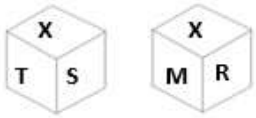

Six letters X, T, S, M, R and O are written on different faces of a dice. Two positions of this dice are shown in the figures below. Find the letter on the face opposite to R.

Ans

✓ 1. S

✗ 2. M

✗ 3. O

✗ 4. T

Question ID : **630680222370**
Option 1 ID : **630680863311**
Option 2 ID : **630680863314**
Option 3 ID : **630680863313**
Option 4 ID : **630680863312**
Status : **Answered**
Chosen Option : **1**

FREE! Download SSC CGL, CHSL E-BOOKS CLICK HERE

CICK TO DOWNLOAD : SSC CGL TIER-1 PDF NOTES

Q.5 **In this question, three statements are given, followed by two conclusions numbered I and II. Assuming the statements to be true, even if they seem to be at variance with commonly known facts, decide which of the conclusion(s) logically follows/follow from the statements.**
Statements:
All teachers are dancers.
All dancers are engineers.
Some engineers are beautiful.
Conclusions:
I. All teachers are beautiful.
II. Some dancers are beautiful.

Ans
✔ 1. Neither conclusion I nor II follows.
✘ 2. Only conclusion II follows.
✘ 3. Both conclusions I and II follow.
✘ 4. Only conclusion I follows.

Question ID : **630680416137**
Option 1 ID : **6306801623314**
Option 2 ID : **6306801623312**
Option 3 ID : **6306801623313**
Option 4 ID : **6306801623311**
Status : **Answered**
Chosen Option : **1**

FREE! Download SSC CGL, CHSL E-BOOKS CLICK HERE

CICK TO DOWNLOAD : SSC CGL TIER-1 PDF NOTES

Q.6

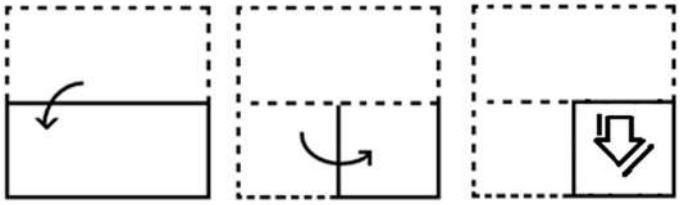

The sequence of folding a piece of paper and the manner in which the folded paper has been cut is shown in the following figures. How would this paper look when unfolded?

Ans

✔ 1.

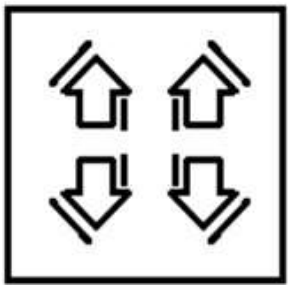

✘ 2.

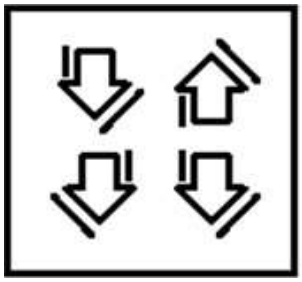

✘ 3.

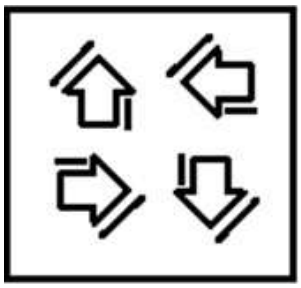

✘ 4.

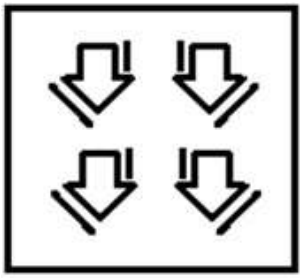

Question ID : **630680105031**
Option 1 ID : **630680408238**
Option 2 ID : **630680408237**
Option 3 ID : **630680408235**
Option 4 ID : **630680408236**
Status : **Answered**
Chosen Option : **1**

FREE! Download SSC CGL, CHSL E-BOOKS CLICK HERE

CICK TO DOWNLOAD : SSC CGL TIER-1 PDF NOTES

Q.7

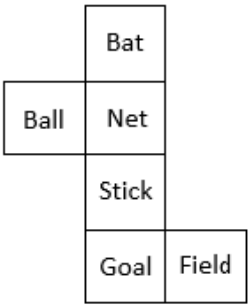

A cube is constructed by folding the given sheet along the lines shown. In the cube so formed, what would be the word on the opposite side of 'Ball'?

Ans
✗ 1. Bat
✗ 2. Stick
✗ 3. Goal
✓ 4. Field

Question ID : **630680318342**
Option 1 ID : **6306801238445**
Option 2 ID : **6306801238446**
Option 3 ID : **6306801238448**
Option 4 ID : **6306801238447**
Status : **Answered**
Chosen Option : **4**

Q.8 **13 is related to 119 following a certain logic. Following the same logic, 9 is related to 31. To which of the following is 8 related, following the same logic?**
(NOTE : Operations should be performed on the whole numbers, without breaking down the numbers into its constituent digits. E.g. 13 – Operations on 13 such as adding /deleting /multiplying etc., to 13 can be performed. Breaking down 13 into 1 and 3 and then performing mathematical operations on 1 and 3 is not allowed.)

Ans
✓ 1. 14
✗ 2. 27
✗ 3. 24
✗ 4. 10

Question ID : **630680344259**
Option 1 ID : **6306801339351**
Option 2 ID : **6306801339352**
Option 3 ID : **6306801339350**
Option 4 ID : **6306801339349**
Status : **Answered**
Chosen Option : **1**

Q.9 **Select the correct combination of mathematical signs to sequentially place from left to right in the blanks below to balance the given equation.**
8 _ 27 _ 9 _ 6 _ 5 = 0

Ans
✗ 1. −, ÷, +, +
✗ 2. ÷, +, −, +
✓ 3. +, ÷, −, −
✗ 4. −, +, ÷, +

Question ID : **630680411780**
Option 1 ID : **6306801605957**
Option 2 ID : **6306801605956**
Option 3 ID : **6306801605955**
Option 4 ID : **6306801605958**
Status : **Answered**
Chosen Option : **3**

FREE! Download SSC CGL, CHSL E-BOOKS CLICK HERE

SSC CGL (Tier-1) STUDY NOTES

- 100% CGL Exam Syllabus Covered
- 12 Books, 1300+ Pages
- 5600+ MCQs
- Previous Year Papers & Mocks
- 1 Year Current Affairs
- Support & Guidance

50% OFF

100% SAFE

FREE SHIPPING

SSCPORTAL.IN

SSC CGL

PDF NOTES

100% Syllabus | 1300+ Pages

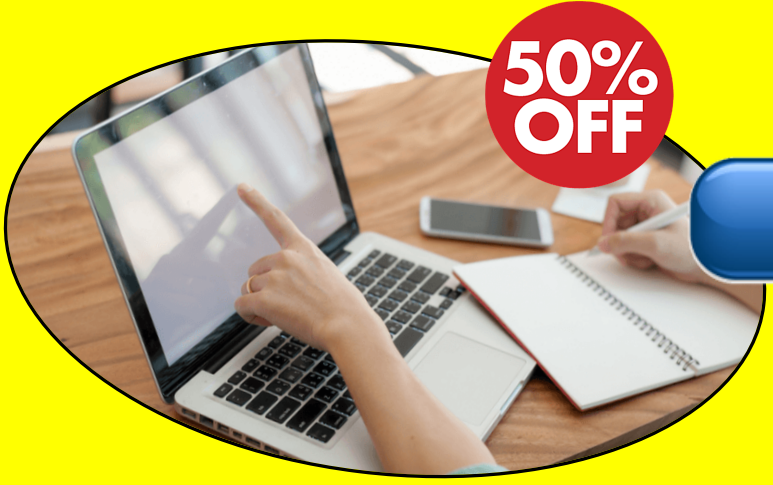

50% OFF

CLICK HERE

CICK TO DOWNLOAD : SSC CGL TIER-1 PDF NOTES

Q.10 **Which of the following terms will replace the question mark (?) in the given series?**
ABNI, DAQH, ?, JYWF

Ans
✗ 1. CAYG
✗ 2. TGZG
✓ 3. GZTG
✗ 4. GTZG

Question ID : **630680416958**
Option 1 ID : **6306801626598**
Option 2 ID : **6306801626597**
Option 3 ID : **6306801626595**
Option 4 ID : **6306801626596**
Status : **Answered**
Chosen Option : **3**

Q.11 **What will come in place of the question mark (?) in the following equation if '+' and '×' are interchanged and '–' and '÷' are interchanged?**

16 − 2 × 42 + 13 ÷ 12 = ?

Ans
✗ 1. 560
✓ 2. 542
✗ 3. 950
✗ 4. 762

Question ID : **630680327810**
Option 1 ID : **6306801275209**
Option 2 ID : **6306801275210**
Option 3 ID : **6306801275212**
Option 4 ID : **6306801275211**
Status : **Answered**
Chosen Option : **2**

Q.12 **In a certain code language, 'MAIN' is written as 'OHBL' and 'MAIL' is written as 'MHBL'. How will 'MANY' be written in that language?**

Ans
✗ 1. ZBLM
✗ 2. ZMLB
✓ 3. ZMBL
✗ 4. ZLMB

Question ID : **630680416250**
Option 1 ID : **6306801623766**
Option 2 ID : **6306801623763**
Option 3 ID : **6306801623764**
Option 4 ID : **6306801623765**
Status : **Answered**
Chosen Option : **3**

FREE! Download SSC CGL, CHSL E-BOOKS CLICK HERE

CICK TO DOWNLOAD : SSC CGL TIER-1 PDF NOTES

Q.13 **Four letter-clusters have been given, out of which three are alike in some manner and one is different. Select the one that is different.**
Note :The odd one out is not based on the number of consonants/vowels or their position in the letter cluster

Ans
✗ 1. LKM
✗ 2. HGI
✗ 3. TSU
✓ 4. XYW

Question ID : **63068062110**
Option 1 ID : **630680239758**
Option 2 ID : **630680239760**
Option 3 ID : **630680239759**
Option 4 ID : **630680239761**
Status : **Answered**
Chosen Option : **4**

Q.14 **Select the word-pair that best represents a similar relationship to the one expressed in the pair of words given below.**
(The words must be considered as meaningful English words and must NOT be related to each other based on the number of letters/number of consonants/vowels in the word)
New Zealand : Wellington

Ans
✗ 1. South Korea : Suwon Si
✗ 2. China : Hong Kong
✗ 3. Egypt : Tunis
✓ 4. Ethiopia : Addis Ababa

Question ID : **630680417414**
Option 1 ID : **6306801628422**
Option 2 ID : **6306801628419**
Option 3 ID : **6306801628421**
Option 4 ID : **6306801628420**
Status : **Not Answered**
Chosen Option : **--**

FREE! Download SSC CGL, CHSL E-BOOKS CLICK HERE

CICK TO DOWNLOAD : SSC CGL TIER-1 PDF NOTES

Q.15

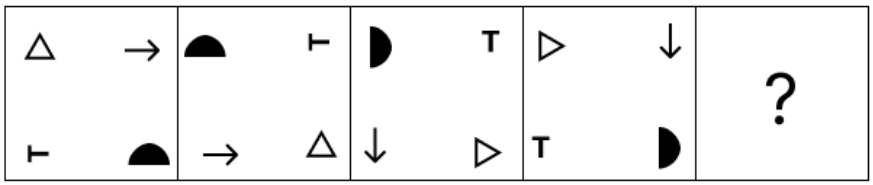

Identify the figure given in the options which when put in place of the question mark (?) will logically complete the series?

Ans

✗ 1.

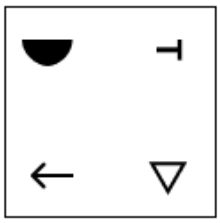

✓ 2.

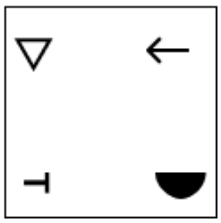

✗ 3.

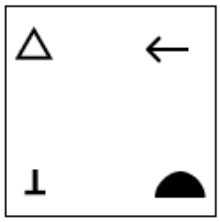

✗ 4.

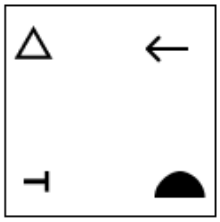

Question ID : **630680471499**
Option 1 ID : **6306801841711**
Option 2 ID : **6306801841710**
Option 3 ID : **6306801841713**
Option 4 ID : **6306801841712**
Status : **Answered**
Chosen Option : **2**

Q.16 **The second number in the given number-pairs is obtained by performing certain mathematical operation(s) on the first number. The same operation(s) is/are followed in all the number-pairs, except one. Find that odd number-pair.**
(NOTE: The relation should be found without breaking down the numbers into its constituent digits)

Ans

✗ 1. 1521 : 1600

✗ 2. 1764 : 1849

✗ 3. 1156 : 1225

✓ 4. 784 : 961

Question ID : **630680412044**
Option 1 ID : **6306801607011**
Option 2 ID : **6306801607014**
Option 3 ID : **6306801607013**
Option 4 ID : **6306801607012**
Status : **Answered**
Chosen Option : **4**

FREE! Download SSC CGL, CHSL E-BOOKS CLICK HERE

CICK TO DOWNLOAD : SSC CGL TIER-1 PDF NOTES

Q.17 **In a certain code language, 'toys are gadgets' is coded as 'dj sq ty' and 'gadgets are machines' is coded as 'mp ty dj'. What is code for 'gadgets' in that language?**

Ans
✗ 1. either 'ty' or 'mp'
✓ 2. either 'ty' or 'dj'
✗ 3. sq
✗ 4. dj

Question ID : **630680137034**
Option 1 ID : **630680530737**
Option 2 ID : **630680530735**
Option 3 ID : **630680530736**
Option 4 ID : **630680530734**
Status : **Answered**
Chosen Option : **2**

Q.18 **Select the option in which the numbers share the same relationship as that shared by the given pair of numbers.**

(NOTE: Operations should be performed on the whole numbers, without breaking down the numbers into its constituent digits. E.g. 13 – Operations on 13 such as adding/deleting/multiplying etc. to 13 can be performed. Breaking down 13 into 1 and 3 and then performing mathematical operations on 1 and 3 is not allowed.)

13 : 55
23 : 105

Ans
✗ 1. 29 : 113
✗ 2. 7 : 26
✗ 3. 11 : 51
✓ 4. 31 : 145

Question ID : **630680327804**
Option 1 ID : **6306801275185**
Option 2 ID : **6306801275188**
Option 3 ID : **6306801275187**
Option 4 ID : **6306801275186**
Status : **Answered**
Chosen Option : **4**

Q.19 **Select the option that represents the letters that when sequentially placed from left to right in the blanks below will complete the letter series.**

_ B _ _ _ A L _ _ L _ _

Ans
✗ 1. BLABBALL
✗ 2. BBALLBAA
✗ 3. LBAALLBA
✓ 4. LALBBABA

Question ID : **630680262383**
Option 1 ID : **6306801019172**
Option 2 ID : **6306801019174**
Option 3 ID : **6306801019173**
Option 4 ID : **6306801019171**
Status : **Answered**
Chosen Option : **4**

FREE! Download SSC CGL, CHSL E-BOOKS CLICK HERE

CICK TO DOWNLOAD : SSC CGL TIER-1 PDF NOTES

Q.20

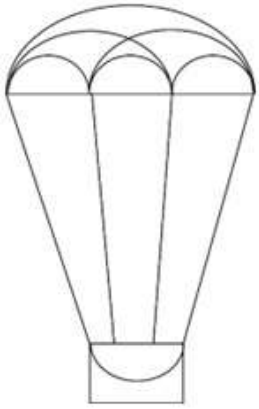

How many semicircles are there in the given figure?

Ans
✗ 1. 6
✗ 2. 5
✓ 3. 7
✗ 4. 8

Question ID : **630680296587**
Option 1 ID : **6306801154000**
Option 2 ID : **6306801153999**
Option 3 ID : **6306801154001**
Option 4 ID : **6306801154002**
Status : **Answered**
Chosen Option : **3**

Q.21 'NQRP' is related to 'RUVT' in a certain way based on the English alphabetical order. In the same way, 'DGLF' is related to 'HKPJ'. To which of the following is 'KCUM' related, following the same logic?

Ans
✗ 1. PHYR
✗ 2. PGZR
✗ 3. OHZQ
✓ 4. OGYQ

Question ID : **630680416367**
Option 1 ID : **6306801624234**
Option 2 ID : **6306801624233**
Option 3 ID : **6306801624232**
Option 4 ID : **6306801624231**
Status : **Answered**
Chosen Option : **4**

Q.22 97 is related to 49 following a certain logic. Following the same logic, 115 is related to 58. To which of the following is 133 related to, following the same logic? (NOTE : Operations should be performed on the whole numbers, without breaking down the numbers into its constituent digits. E.g. 13 – Operations on 13 such as adding /deleting /multiplying etc., to 13 can be performed. Breaking down 13 into 1 and 3 and then performing mathematical operations on 1 and 3 is not allowed.)

Ans
✗ 1. 89
✗ 2. 82
✗ 3. 64
✓ 4. 67

Question ID : **630680344255**
Option 1 ID : **6306801339336**
Option 2 ID : **6306801339335**
Option 3 ID : **6306801339333**
Option 4 ID : **6306801339334**
Status : **Answered**
Chosen Option : **4**

FREE! Download SSC CGL, CHSL E-BOOKS CLICK HERE

CICK TO DOWNLOAD : SSC CGL TIER-1 PDF NOTES

Q.23 **Each vowel in the word 'ISOLATED' is changed to the following letter in the English alphabetical order and each consonant is changed to the preceding letter in the English alphabetical order. How many letters are there in the English alphabetical order between the letter which is the third from the left end and the second from the left end in the group of letters thus formed?**

Ans
✗ 1. Three
✗ 2. Four
✓ 3. One
✗ 4. Two

Question ID : **630680313409**
Option 1 ID : **6306801219502**
Option 2 ID : **6306801219501**
Option 3 ID : **6306801219504**
Option 4 ID : **6306801219503**
Status : **Answered**
Chosen Option : **4**

Q.24 **In a certain code language,**
'A ! B' means 'A is the father of B',
'A & B' means 'A is the brother of B',
'A * B' means 'A is the wife of B' and
'A # B' means 'A is the daughter of B'.
Which of the following means that S is the husband's brother's wife of M?

Ans
✗ 1. S & F * J ! I # M
✗ 2. S & F ! J * I # M
✓ 3. S * F & J ! I # M
✗ 4. S & F # J ! I * M

Question ID : **630680797546**
Option 1 ID : **6306803125140**
Option 2 ID : **6306803125142**
Option 3 ID : **6306803125141**
Option 4 ID : **6306803125143**
Status : **Not Answered**
Chosen Option : **--**

Q.25

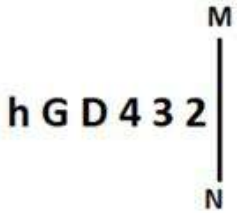

Select the correct mirror image of the given figure when the mirror is placed at MN as shown below.

Ans
✓ 1. 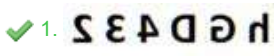
✗ 2. 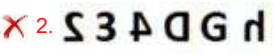
✗ 3. 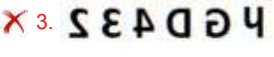
✗ 4. 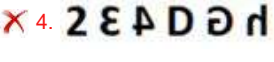

Question ID : **630680356658**
Option 1 ID : **6306801388633**
Option 2 ID : **6306801388634**
Option 3 ID : **6306801388635**
Option 4 ID : **6306801388636**
Status : **Answered**
Chosen Option : **1**

FREE! Download SSC CGL, CHSL E-BOOKS CLICK HERE

CICK TO DOWNLOAD : SSC CGL TIER-1 PDF NOTES

Section : **General Awareness**

Q.1 Which Indian musician and sitar player is the founder of the National Orchestra of India ?

Ans
1. Ayyagari Syamasundaram
2. Kishan Maharaj
3. Shahid Parvez Khan
4. Ravi Shankar ✔

Question ID : **630680560748**
Option 1 ID : **6306802191975**
Option 2 ID : **6306802191973**
Option 3 ID : **6306802191972**
Option 4 ID : **6306802191974**
Status : **Not Attempted and Marked For Review**
Chosen Option : **--**

Q.2 What is the disinvestment target of the Finance Ministry for the year 2023-24?

Ans
1. ₹54,000 crore
2. ₹50,000 crore
3. ₹51,000 crore ✔
4. ₹53,000 crore

Question ID : **630680413060**
Option 1 ID : **6306801611066**
Option 2 ID : **6306801611065**
Option 3 ID : **6306801611064**
Option 4 ID : **6306801611063**
Status : **Not Answered**
Chosen Option : **--**

Q.3 Where was the first official summit of the Non-Aligned movement held?

Ans
1. India
2. Egypt
3. Yugoslavia ✔
4. New York

Question ID : **630680511550**
Option 1 ID : **6306801999322**
Option 2 ID : **6306801999323**
Option 3 ID : **6306801999325**
Option 4 ID : **6306801999324**
Status : **Not Answered**
Chosen Option : **--**

FREE! Download SSC CGL, CHSL E-BOOKS CLICK HERE

CICK TO DOWNLOAD : SSC CGL TIER-1 PDF NOTES

Q.4 **Gandharva Mahavidyalaya, which was founded by Pandit Vinaya Chandra Maudgalya, is located at _____.**

Ans
✔ 1. New Delhi
✘ 2. Kolkata
✘ 3. Pune
✘ 4. Mumbai

Question ID : **630680309167**
Option 1 ID : **6306801202848**
Option 2 ID : **6306801202847**
Option 3 ID : **6306801202845**
Option 4 ID : **6306801202846**
Status : **Not Answered**
Chosen Option : **--**

Q.5 **For a chemical reaction with rise in temperature by 10°, the rate constant becomes nearly _____.**

Ans
✘ 1. Triple
✘ 2. half
✔ 3. Double
✘ 4. one-fourth

Question ID : **63068052321**
Option 1 ID : **630680201389**
Option 2 ID : **630680201386**
Option 3 ID : **630680201387**
Option 4 ID : **630680201388**
Status : **Not Answered**
Chosen Option : **--**

Q.6 **Which of the following is an example of joint sector industry?**

Ans
✘ 1. Steel Authority of India Limited
✘ 2. Bharat Heavy Electricals Limited
✔ 3. Oil India Limited
✘ 4. Tata Iron and Steel Company

Question ID : **630680327628**
Option 1 ID : **6306801274509**
Option 2 ID : **6306801274510**
Option 3 ID : **6306801274512**
Option 4 ID : **6306801274511**
Status : **Not Attempted and Marked For Review**
Chosen Option : **--**

FREE! Download SSC CGL, CHSL E-BOOKS CLICK HERE

CICK TO DOWNLOAD : SSC CGL TIER-1 PDF NOTES

Q.7 **Which is the joint digital skills initiative for employability through digital skills by National Career Service and Microsoft India?**

Ans
- ✗ 1. Shiksha Vani
- ✗ 2. Vidyadaan
- ✗ 3. Swayam
- ✓ 4. Digisaksham

Question ID : **630680183662**
Option 1 ID : **630680711658**
Option 2 ID : **630680711659**
Option 3 ID : **630680711657**
Option 4 ID : **630680711660**
Status : **Not Answered**
Chosen Option : **--**

Q.8 **Which of the following commissions/committees identified the existence of legal provisions for implementation of some of the Fundamental Duties?**

Ans
- ✗ 1. Rajamannar Commission
- ✓ 2. Justice Verma Committee
- ✗ 3. Sarkaria Commission
- ✗ 4. Vasantrao Naik Committee

Question ID : **630680305668**
Option 1 ID : **6306801189046**
Option 2 ID : **6306801189045**
Option 3 ID : **6306801189047**
Option 4 ID : **6306801189048**
Status : **Answered**
Chosen Option : **2**

Q.9 **Pandwani singer Usha Barle was conferred with which of the following awards by the Government of India in 2023?**

Ans
- ✗ 1. Padma Bhushan
- ✗ 2. Bharat Ratna
- ✓ 3. Padma Shri
- ✗ 4. Padma Vibhushan

Question ID : **630680415815**
Option 1 ID : **6306801622029**
Option 2 ID : **6306801622027**
Option 3 ID : **6306801622030**
Option 4 ID : **6306801622028**
Status : **Answered**
Chosen Option : **3**

Q.10 **Articles 245 to 255 in Part XI of the Indian Constitution deal with the _____.**

Ans
- ✗ 1. emergency provisions
- ✗ 2. financial relations between the Centre and the states
- ✓ 3. legislative relations between the Centre and the states
- ✗ 4. tribunals

Question ID : **630680326536**
Option 1 ID : **6306801270232**
Option 2 ID : **6306801270230**
Option 3 ID : **6306801270229**
Option 4 ID : **6306801270231**
Status : **Marked For Review**
Chosen Option : **3**

FREE! Download SSC CGL, CHSL E-BOOKS CLICK HERE

CICK TO DOWNLOAD : SSC CGL TIER-1 PDF NOTES

Q.11 **In peninsular India, which of the following kingdoms was the local power that ruled over northern Maharashtra and Vidarbha?**

Ans
✗ 1. Chalukyas
✗ 2. Maitrakas
✓ 3. Vakatakas
✗ 4. Maukharis

Question ID : **630680412523**
Option 1 ID : **6306801608915**
Option 2 ID : **6306801608918**
Option 3 ID : **6306801608916**
Option 4 ID : **6306801608917**
Status : **Marked For Review**
Chosen Option : **1**

Q.12 **In chess, which of the following may only move forward to the unoccupied square immediately in front of it?**

Ans
✓ 1. The Pawn
✗ 2. The Queen
✗ 3. The Bishop
✗ 4. The Rook

Question ID : **630680510774**
Option 1 ID : **6306801996226**
Option 2 ID : **6306801996229**
Option 3 ID : **6306801996228**
Option 4 ID : **6306801996227**
Status : **Answered**
Chosen Option : **1**

Q.13 **In which group of states does the Luni River flow?**

Ans
✗ 1. Maharashtra and Karnataka
✓ 2. Rajasthan and Gujarat
✗ 3. Bihar and West Bengal
✗ 4. Andhra Pradesh and Telangana

Question ID : **630680328131**
Option 1 ID : **6306801276495**
Option 2 ID : **6306801276493**
Option 3 ID : **6306801276494**
Option 4 ID : **6306801276496**
Status : **Answered**
Chosen Option : **2**

Q.14 **_____ is the provision of small credit to those who would have no other access to financial services.**

Ans
✗ 1. Homeloan
✓ 2. Microfinance
✗ 3. Pradhan Mantri Awas Yojana
✗ 4. Microloan

Question ID : **630680127431**
Option 1 ID : **630680493986**
Option 2 ID : **630680493984**
Option 3 ID : **630680493987**
Option 4 ID : **630680493985**
Status : **Marked For Review**
Chosen Option : **2**

FREE! Download SSC CGL, CHSL E-BOOKS CLICK HERE

CICK TO DOWNLOAD : SSC CGL TIER-1 PDF NOTES

Q.15 Agricultural shot is a term used in which of the following sports?

Ans
✗ 1. Football
✗ 2. Table Tennis
✓ 3. Cricket
✗ 4. Lawn Tennis

Question ID : **630680510813**
Option 1 ID : **6306801996382**
Option 2 ID : **6306801996384**
Option 3 ID : **6306801996383**
Option 4 ID : **6306801996385**
Status : **Not Answered**
Chosen Option : **--**

Q.16 Which of the following is an example of prokaryotic cells?

Ans
✗ 1. Plasmodium
✗ 2. Yeast
✗ 3. Leishmania
✓ 4. Bacteria

Question ID : **630680113756**
Option 1 ID : **630680440550**
Option 2 ID : **630680440552**
Option 3 ID : **630680440553**
Option 4 ID : **630680440551**
Status : **Answered**
Chosen Option : **4**

Q.17 The variation between a high air temperature and a low temperature that occurs during the same day is called _____ temperature.

Ans
✗ 1. wet bulb
✓ 2. diurnal
✗ 3. annual
✗ 4. durian

Question ID : **63068099315**
Option 1 ID : **630680385966**
Option 2 ID : **630680385965**
Option 3 ID : **630680385964**
Option 4 ID : **630680385967**
Status : **Answered**
Chosen Option : **2**

Q.18 As per Mendeleev's prediction, atomic mass of eka-aluminium was:

Ans
✗ 1. 72
✗ 2. 100
✓ 3. 68
✗ 4. 44

Question ID : **63068094251**
Option 1 ID : **630680365701**
Option 2 ID : **630680365702**
Option 3 ID : **630680365700**
Option 4 ID : **630680365699**
Status : **Not Answered**
Chosen Option : **--**

FREE! Download SSC CGL, CHSL E-BOOKS CLICK HERE

CICK TO DOWNLOAD : SSC CGL TIER-1 PDF NOTES

Q.19 Which of the following documents provides a framework, rules and regulations for setting up public and private industries in India?

Ans
✗ 1. Annual report of the trade union
✗ 2. Union Budget
✗ 3. Company's financial statement
✓ 4. Industrial policy

Question ID : **630680410798**
Option 1 ID : **6306801601954**
Option 2 ID : **6306801601953**
Option 3 ID : **6306801601952**
Option 4 ID : **6306801601951**
Status : **Answered**
Chosen Option : **4**

Q.20 Which of the following is the best definition of ecological efficiency?

Ans
✗ 1. The ratio between the mass and the energy flow at different trophic levels in a food chain
✓ 2. The ratio between energy flows at different points in a food chain
✗ 3. The amount of energy stored at different trophic levels in a food chain
✗ 4. The amount of energy utilised at different trophic levels in a food chain

Question ID : **630680199651**
Option 1 ID : **630680774214**
Option 2 ID : **630680774212**
Option 3 ID : **630680774211**
Option 4 ID : **630680774213**
Status : **Marked For Review**
Chosen Option : **4**

Q.21 Which state Chief Minister launched the 'Kaushalya Matritva Yojana' in 2022, which provides financial assistance of ₹5,000 to women giving birth to a second girl child for safe motherhood?

Ans
✗ 1. Rajasthan
✗ 2. Uttar Pradesh
✓ 3. Chhattisgarh
✗ 4. Gujarat

Question ID : **630680413082**
Option 1 ID : **6306801611152**
Option 2 ID : **6306801611153**
Option 3 ID : **6306801611151**
Option 4 ID : **6306801611154**
Status : **Not Answered**
Chosen Option : **--**

FREE! Download SSC CGL, CHSL E-BOOKS CLICK HERE

कर्मचारी चयन आयोग (CGL) परीक्षा अध्ययन सामग्री

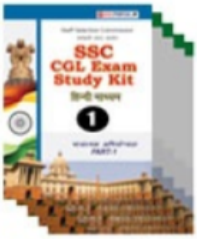

- 100% Syllabus Covered
- 9 Books, 1000+ Pages - PRINT COPY
- 3000+ MCQs - PRINT COPY
- 08 Year Solved Papers & Mock Tests (PDF Copy)
- One Year Current Affairs (PDF Copy)

हिन्दी माध्यम

50% OFF

FREE SHIPPING

SSCPORTAL.IN

SSC CGL HINDI

PDF NOTES

100% Syllabus | 1,000+ Pages

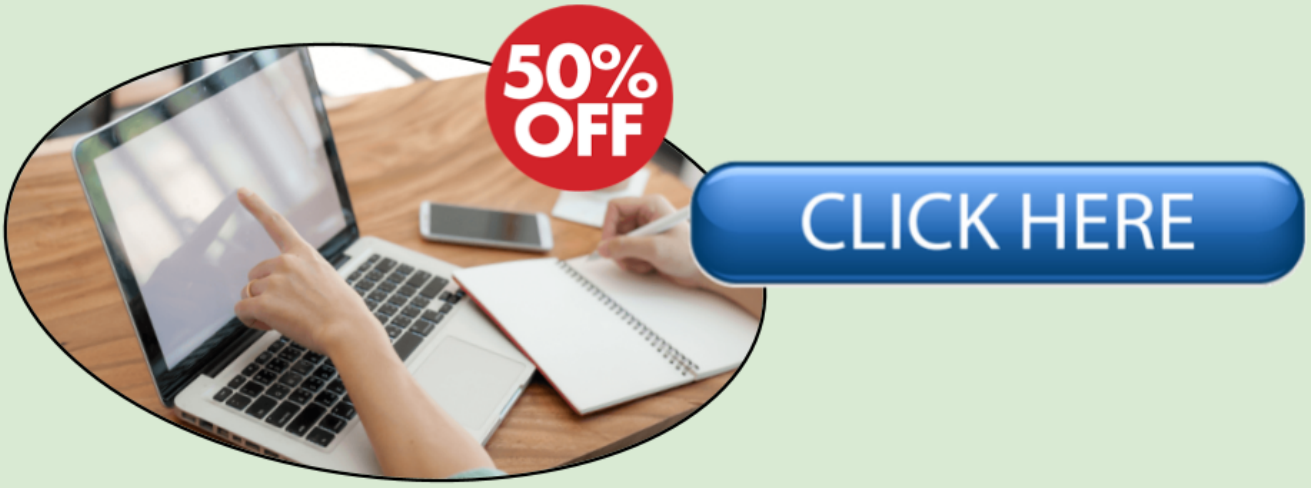

https://sscportal.in/study-kit/cgl/tier-1-hindi

CICK TO DOWNLOAD : SSC CGL TIER-1 PDF NOTES

Q.22 **In which of the following states is Me-dam-me-phi festival primarily celebrated?**

Ans
✗ 1. Bihar
✗ 2. Nagaland
✓ 3. Assam
✗ 4. Odisha

Question ID : **630680164569**
Option 1 ID : **630680637393**
Option 2 ID : **630680637394**
Option 3 ID : **630680637392**
Option 4 ID : **630680637395**
Status : **Marked For Review**
Chosen Option : **2**

Q.23 **Mulayam Singh Yadav, who passed away in October 2022, served as the Chief Minister of which state?**

Ans
✗ 1. Madhya Pradesh
✓ 2. Uttar Pradesh
✗ 3. Gujarat
✗ 4. Bihar

Question ID : **630680413029**
Option 1 ID : **6306801610941**
Option 2 ID : **6306801610942**
Option 3 ID : **6306801610940**
Option 4 ID : **6306801610939**
Status : **Answered**
Chosen Option : **2**

Q.24 **In 10th century India, Queen Didda became the ruler of which of the following regions of north India?**

Ans
✗ 1. Kannauj
✗ 2. Delhi
✗ 3. Malwa
✓ 4. Kashmir

Question ID : **630680412416**
Option 1 ID : **6306801608489**
Option 2 ID : **6306801608488**
Option 3 ID : **6306801608487**
Option 4 ID : **6306801608490**
Status : **Not Answered**
Chosen Option : **--**

Q.25 **In which of the following years was VD Savarkar sent to Andaman Jail by the British?**

Ans
✗ 1. 1923
✗ 2. 1922
✗ 3. 1910
✓ 4. 1911

Question ID : **630680412311**
Option 1 ID : **6306801608067**
Option 2 ID : **6306801608068**
Option 3 ID : **6306801608070**
Option 4 ID : **6306801608069**
Status : **Not Answered**
Chosen Option : **--**

FREE! Download SSC CGL, CHSL E-BOOKS CLICK HERE

CICK TO DOWNLOAD : SSC CGL TIER-1 PDF NOTES

Section : **Quantitative Aptitude**

Q.1

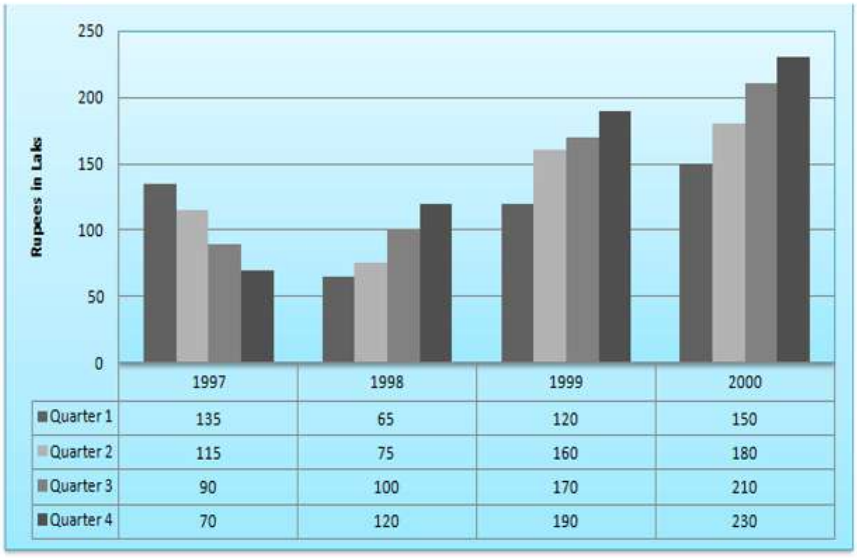

Study the given bar graph and answer the question that follows.

The following bar graph shows the quarterly profit (in lakhs) of a departmental store from 1997 to 2000.

	1997	1998	1999	2000
Quarter 1	135	65	120	150
Quarter 2	115	75	160	180
Quarter 3	90	100	170	210
Quarter 4	70	120	190	230

What was the percentage increase in annual profit of the departmental store from 1997 to 2000?

Ans

✔ 1. $87\frac{33}{41}\%$

✘ 2. $84\frac{33}{41}\%$

✘ 3. $83\frac{33}{41}\%$

✘ 4. $85\frac{33}{41}\%$

Question ID : **630680428035**
Option 1 ID : **6306801670184**
Option 2 ID : **6306801670186**
Option 3 ID : **6306801670187**
Option 4 ID : **6306801670185**
Status : **Answered**
Chosen Option : **1**

Q.2 **A quadrilateral PQRS is inscribed in a circle of centre O, such that PQ is a diameter and $\angle PSR = 120^{\circ}$. Find the value of $\angle QPR$.**

Ans

✘ 1. 50°

✘ 2. 60°

✘ 3. 40°

✔ 4. 30°

Question ID : **630680401713**
Option 1 ID : **6306801566628**
Option 2 ID : **6306801566629**
Option 3 ID : **6306801566627**
Option 4 ID : **6306801566626**
Status : **Answered**
Chosen Option : **4**

FREE! Download SSC CGL, CHSL E-BOOKS CLICK HERE

CICK TO DOWNLOAD : SSC CGL TIER-1 PDF NOTES

Q.3 Simplify $\left[1-\sin^2 32^\circ+\frac{1}{1+\tan^2 58^\circ}\right]$.

Ans
✗ 1. $\sqrt{3}$
✗ 2. $\frac{1}{2}$
✓ 3. 1
✗ 4. sin32°

Question ID : **630680396998**
Option 1 ID : **6306801548048**
Option 2 ID : **6306801548051**
Option 3 ID : **6306801548050**
Option 4 ID : **6306801548049**
Status : **Answered**
Chosen Option : **3**

Q.4 **ΔABC and ΔDEF are two triangles such that ΔABC≅ΔFDE. If AB=17 cm, ∠B=52° and ∠A=95°, then which of the following options is true?**

Ans
✗ 1. DE=17 cm,∠E=33°
✗ 2. DE=17 cm,∠F=33°
✗ 3. DF=17 cm,∠D=33°
✓ 4. DF=17 cm,∠E=33°

Question ID : **630680380384**
Option 1 ID : **6306801482534**
Option 2 ID : **6306801482531**
Option 3 ID : **6306801482533**
Option 4 ID : **6306801482532**
Status : **Answered**
Chosen Option : **4**

Q.5

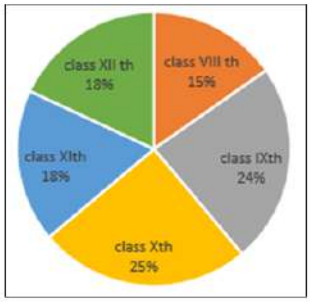

The given pie chart shows the number of students admitted in to different classes of a school in the academic year 2022-23.

How many students were more in Class 10 than in Class 12 if 600 students were admitted in to Class 8?

Ans
✗ 1. 298
✗ 2. 240
✗ 3. 295
✓ 4. 280

Question ID : **630680428148**
Option 1 ID : **6306801670639**
Option 2 ID : **6306801670636**
Option 3 ID : **6306801670638**
Option 4 ID : **6306801670637**
Status : **Answered**
Chosen Option : **4**

FREE! Download SSC CGL, CHSL E-BOOKS CLICK HERE

CICK TO DOWNLOAD : SSC CGL TIER-1 PDF NOTES

Q.6 **Three years ago, the age of a person was six times the age of his younger brother. Eight years later, the age of the person will be three years less than twice the age of his younger brother. Find the present ages of the person and his younger brother.**

Ans
- ✗ 1. 4 years and 12 years
- ✗ 2. 12 years and 4 years
- ✗ 3. 5 years and 15 years
- ✓ 4. 15 years and 5 years

Question ID : **630680285539**
Option 1 ID : **6306801110126**
Option 2 ID : **6306801110124**
Option 3 ID : **6306801110123**
Option 4 ID : **6306801110125**
Status : **Not Answered**
Chosen Option : **--**

Q.7 **An article marked for ₹275 is sold at 5% discount. The seller still gains 4.5%. What did he pay for it?**

Ans
- ✓ 1. ₹250
- ✗ 2. ₹200
- ✗ 3. ₹225
- ✗ 4. ₹125

Question ID : **630680239487**
Option 1 ID : **630680928901**
Option 2 ID : **630680928900**
Option 3 ID : **630680928902**
Option 4 ID : **630680928899**
Status : **Answered**
Chosen Option : **1**

Q.8 **At a school building, there is an overhead tank. To fill this tank 50 buckets of water are required. Assume that the capacity of the bucket is reduced to two-fifth of the present. How many buckets of water are required to fill the same tank?**

Ans
- ✗ 1. 62.5
- ✗ 2. 20
- ✓ 3. 125
- ✗ 4. 60

Question ID : **6306801047987**
Option 1 ID : **6306804113992**
Option 2 ID : **6306804113993**
Option 3 ID : **6306804113990**
Option 4 ID : **6306804113991**
Status : **Answered**
Chosen Option : **2**

FREE! Download SSC CGL, CHSL E-BOOKS CLICK HERE

CICK TO DOWNLOAD : SSC CGL TIER-1 PDF NOTES

Q.9 **A shopkeeper sells rice at the rate of ₹44 per kg whose cost price is ₹40 per kg. Not satisfied with this, he tries to increase his profit by removing 200 grams of rice from each packet. What is the shopkeeper's overall gain percentage?**

Ans

✗ 1. 35%

✓ 2. 37.5%

✗ 3. 37%

✗ 4. 35.5%

Question ID : **630680429047**
Option 1 ID : **6306801674232**
Option 2 ID : **6306801674235**
Option 3 ID : **6306801674234**
Option 4 ID : **6306801674233**
Status : **Answered**
Chosen Option : **2**

Q.10

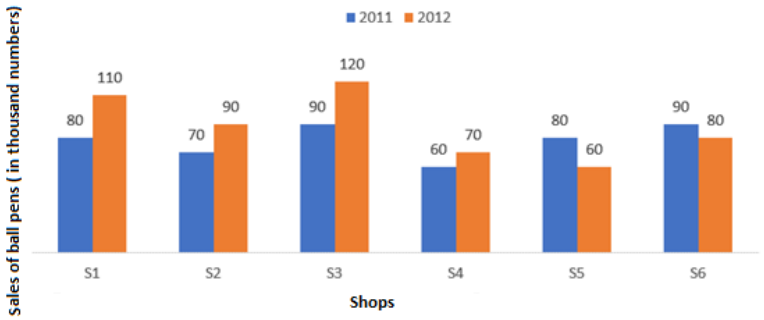

The bar graph given below shows the sales of ball pens (in thousand numbers) from six shops S1, S2, S3, S4, S5, and S6, during two consecutive years, 2011 and 2012.

What's is the ratio of the total sales of shop S2 for both years to the total sales of Shop S5 for both years?

Ans

✗ 1. 5 : 8

✗ 2. 3 : 7

✗ 3. 7 : 5

✓ 4. 8 : 7

Question ID : **630680397950**
Option 1 ID : **6306801551815**
Option 2 ID : **6306801551814**
Option 3 ID : **6306801551817**
Option 4 ID : **6306801551816**
Status : **Answered**
Chosen Option : **4**

FREE! Download SSC CGL, CHSL E-BOOKS CLICK HERE

CICK TO DOWNLOAD : SSC CGL TIER-1 PDF NOTES

Q.11

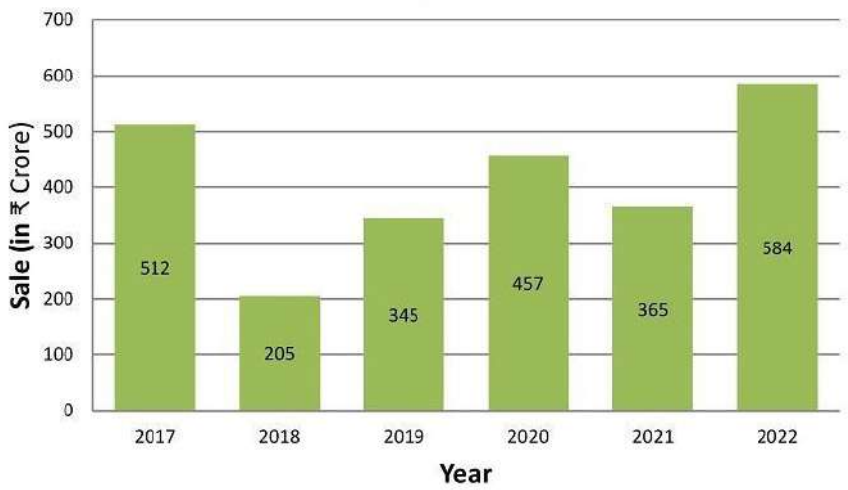

The following bar graph shows the sales of a company (in₹ crore) in different years. Study the graph and answer the question.

The mean of the highest and lowest sales (in₹ crore) is:

Ans
✔ 1. 394.5
✘ 2. 326.7
✘ 3. 484.2
✘ 4. 412.3

Question ID : **630680403244**
Option 1 ID : **6306801572475**
Option 2 ID : **6306801572476**
Option 3 ID : **6306801572473**
Option 4 ID : **6306801572474**
Status : **Answered**
Chosen Option : **1**

Q.12
The value of the expression $\frac{1-\sin(2t)}{1+\sin(2t)} \times \frac{\cos(t)+\sin(t)}{\cos(t)-\sin(t)}$ is

Ans
✘ 1. $\frac{1+2\tan(t)}{1-2\tan(t)}$
✔ 2. $\frac{1-\tan(t)}{1+\tan(t)}$
✘ 3. $\frac{1-2\tan(t)}{1+2\tan(t)}$
✘ 4. $\frac{1+\tan(t)}{1-\tan(t)}$

Question ID : **630680373885**
Option 1 ID : **6306801456813**
Option 2 ID : **6306801456814**
Option 3 ID : **6306801456812**
Option 4 ID : **6306801456811**
Status : **Not Answered**
Chosen Option : **--**

FREE! Download SSC CGL, CHSL E-BOOKS CLICK HERE

CICK TO DOWNLOAD : SSC CGL TIER-1 PDF NOTES

Q.13 **The base radius of a circular cylinder is 10.5 cm. If the area of its curved surface is 792 cm^2, then what is the volume of the cylinder?**

Ans

✗ 1. 4152 cm^3

✓ 2. 4158 cm^3

✗ 3. 4518 cm^3

✗ 4. 4185 cm^3

Question ID : **630680421535**
Option 1 ID : **6306801644603**
Option 2 ID : **6306801644605**
Option 3 ID : **6306801644604**
Option 4 ID : **6306801644606**
Status : **Answered**
Chosen Option : **2**

Q.14 **A and B can do a work in 12 days and 16 days, respectively. If they work together for 6 days, then the fraction of the work left is _____.**

Ans

✗ 1. $\frac{7}{8}$

✗ 2. $\frac{5}{7}$

✗ 3. $\frac{1}{7}$

✓ 4. $\frac{1}{8}$

Question ID : **630680381423**
Option 1 ID : **6306801486631**
Option 2 ID : **6306801486632**
Option 3 ID : **6306801486633**
Option 4 ID : **6306801486634**
Status : **Answered**
Chosen Option : **4**

Q.15 **Simplify the following expression.**

$25 \div 5 + 3 \text{ of } 2 - 4 + 6 \text{ of } 3 \div 2 - 8 + 4$

Ans

✗ 1. 8

✗ 2. 16

✓ 3. 12

✗ 4. 4

Question ID : **630680421213**
Option 1 ID : **6306801643328**
Option 2 ID : **6306801643330**
Option 3 ID : **6306801643329**
Option 4 ID : **6306801643327**
Status : **Answered**
Chosen Option : **3**

FREE! Download SSC CGL, CHSL E-BOOKS CLICK HERE

CICK TO DOWNLOAD : SSC CGL TIER-1 PDF NOTES

Q.16 **The radius of the circle is 10 cm and the perpendicular distance from the chord to the centre is 6 cm. The length of the chord is:**

Ans
✗ 1. 12 cm
✗ 2. 18 cm
✓ 3. 16 cm
✗ 4. 14 cm

Question ID : **630680196686**
Option 1 ID : **630680763043**
Option 2 ID : **630680763046**
Option 3 ID : **630680763045**
Option 4 ID : **630680763044**
Status : **Answered**
Chosen Option : **3**

Q.17 **The average score of a batsman in twenty matches is 15 and in twenty-five other matches is 24. Find the average score in all the forty-five matches.**

Ans
✗ 1. 21
✓ 2. 20
✗ 3. 19.5
✗ 4. 22

Question ID : **630680397312**
Option 1 ID : **6306801549306**
Option 2 ID : **6306801549305**
Option 3 ID : **6306801549304**
Option 4 ID : **6306801549307**
Status : **Answered**
Chosen Option : **2**

Q.18 **A thief is spotted by a policeman from a distance of 200 metres. When the policeman starts the chase, the thief also starts running. If the speed of the thief is 9 km/h and that of the policeman 10 km/h, how far will the thief have to run before he is overtaken?**

Ans
✓ 1. 1.8 km
✗ 2. 1.4 km
✗ 3. 1.6 km
✗ 4. 1.2 km

Question ID : **630680428343**
Option 1 ID : **6306801671419**
Option 2 ID : **6306801671417**
Option 3 ID : **6306801671418**
Option 4 ID : **6306801671416**
Status : **Answered**
Chosen Option : **1**

FREE! Download SSC CGL, CHSL E-BOOKS CLICK HERE

CICK TO DOWNLOAD : SSC CGL TIER-1 PDF NOTES

Q.19 From the given numbers A, B, C and D, which number is NOT divisible by 11?
A = 712712
B = 177210
C = 64614
D = 756148

Ans
✔ 1. D
✘ 2. C
✘ 3. B
✘ 4. A

Question ID : **630680121148**
Option 1 ID : **630680469557**
Option 2 ID : **630680469556**
Option 3 ID : **630680469555**
Option 4 ID : **630680469554**
Status : **Answered**
Chosen Option : **1**

Q.20 If $\left(x+\frac{1}{x}\right)=7, x>0$. The positive value of $\left(x-\frac{1}{x}\right)$ is:

Ans
✘ 1. $5\sqrt{4}$
✔ 2. $3\sqrt{5}$
✘ 3. $5\sqrt{5}$
✘ 4. $4\sqrt{5}$

Question ID : **630680413495**
Option 1 ID : **6306801612807**
Option 2 ID : **6306801612804**
Option 3 ID : **6306801612806**
Option 4 ID : **6306801612805**
Status : **Answered**
Chosen Option : **2**

Q.21 The maximum value of $(2\sin\theta+3\cos\theta)$ is:

Ans
✘ 1. 9
✘ 2. $\sqrt{17}$
✘ 3. $\sqrt{11}$
✔ 4. $\sqrt{13}$

Question ID : **630680526473**
Option 1 ID : **6306802057959**
Option 2 ID : **6306802057960**
Option 3 ID : **6306802057958**
Option 4 ID : **6306802057961**
Status : **Answered**
Chosen Option : **4**

FREE! Download SSC CGL, CHSL E-BOOKS CLICK HERE

CICK TO DOWNLOAD : SSC CGL TIER-1 PDF NOTES

Q.22 **The price of an item is increased twice successively. The final price is ₹2,295 and initial price was ₹1,000. The percentage increment the second time was twice the percentage increment the first time. By what percentage was the price increased the second time?**

Ans
✔ 1. 70%
✘ 2. 65%
✘ 3. 35%
✘ 4. 25%

Question ID : **630680427978**
Option 1 ID : **6306801669959**
Option 2 ID : **6306801669958**
Option 3 ID : **6306801669957**
Option 4 ID : **6306801669956**
Status : **Answered**
Chosen Option : **1**

Q.23 **The sum of the ages of 6 children born at the interval of two years each is 90 years. What is the age (in years) of the eldest child?**

Ans
✘ 1. 10
✘ 2. 16
✘ 3. 14
✔ 4. 20

Question ID : **630680285564**
Option 1 ID : **6306801110223**
Option 2 ID : **6306801110225**
Option 3 ID : **6306801110224**
Option 4 ID : **6306801110226**
Status : **Answered**
Chosen Option : **4**

Q.24 **PQ and RS are common tangents to two circles intersecting at A and B. A and B, when produced on both the sides, meet the tangents PQ and RS at X and Y, respectively. If AB = 3 cm and XY = 5 cm, then PQ is _____.**

Ans
✘ 1. 6 cm
✔ 2. 4 cm
✘ 3. 5 cm
✘ 4. 3 cm

Question ID : **630680285537**
Option 1 ID : **6306801110118**
Option 2 ID : **6306801110116**
Option 3 ID : **6306801110117**
Option 4 ID : **6306801110115**
Status : **Answered**
Chosen Option : **2**

FREE! Download SSC CGL, CHSL E-BOOKS CLICK HERE

CICK TO DOWNLOAD : SSC CGL TIER-1 PDF NOTES

Q.25 **A sum of ₹1,456, when invested for ten years, amounts to ₹2,366 on maturity. Find the rate of simple interest per annum that was to be paid on the sum invested.**

Ans
- ✗ 1. 5.75%
- ✓ 2. 6.25%
- ✗ 3. 6.15%
- ✗ 4. 6.5%

Question ID : **63068070516**
Option 1 ID : **630680272687**
Option 2 ID : **630680272689**
Option 3 ID : **630680272686**
Option 4 ID : **630680272688**
Status : **Answered**
Chosen Option : **2**

Section : **English Comprehension**

Q.1 **Parts of a sentence are given below in jumbled order. Arrange the parts in the correct order to form a meaningful sentence.**
(A) a lot
(B) my daily routine
(C) i have missed
(D) since my retirement
(E) at the workplace

Ans
- ✗ 1. BEADC
- ✗ 2. BACED
- ✓ 3. CBEAD
- ✗ 4. BADEC

Question ID : **630680360057**
Option 1 ID : **6306801402173**
Option 2 ID : **6306801402176**
Option 3 ID : **6306801402174**
Option 4 ID : **6306801402175**
Status : **Answered**
Chosen Option : **3**

Q.2 **Select the correctly spelled sentence.**

Ans
- ✗ 1. The athlete's acheivements are impressive.
- ✓ 2. The athlete's achievements are impressive.
- ✗ 3. The athletees achievements are impressive.
- ✗ 4. The athlete's achievements are imprressive.

Question ID : **630680377274**
Option 1 ID : **6306801470159**
Option 2 ID : **6306801470162**
Option 3 ID : **6306801470161**
Option 4 ID : **6306801470160**
Status : **Answered**
Chosen Option : **2**

FREE! Download SSC CGL, CHSL E-BOOKS CLICK HERE

CICK TO DOWNLOAD : SSC CGL TIER-1 PDF NOTES

Q.3 **Parts of a sentence are given below in jumbled order. Arrange the parts in the correct order to form a meaningful sentence.**
A. all the plants and animals of today
B. it is written that Brahma is the God of creation
C. and it is He who has made
D. in the book of Hindu mythology

Ans
✔ 1. DBCA
✘ 2. DACB
✘ 3. CABD
✘ 4. DCBA

Question ID : **630680166070**
Option 1 ID : **630680643252**
Option 2 ID : **630680643255**
Option 3 ID : **630680643254**
Option 4 ID : **630680643253**
Status : **Answered**
Chosen Option : **1**

Q.4 **The following sentence has been split into four segments. Identify the segment that contains a spelling error.**
Big Data has inandated / the education industry. / It has transformed it / by leaps and bounds.

Ans
✔ 1. Big Data has inandated
✘ 2. It has transformed it
✘ 3. by leaps and bounds
✘ 4. the education industry

Question ID : **630680409962**
Option 1 ID : **6306801598677**
Option 2 ID : **6306801598679**
Option 3 ID : **6306801598680**
Option 4 ID : **6306801598678**
Status : **Answered**
Chosen Option : **1**

Q.5 **Select the option that expresses the following sentence in active voice.**
The concert tickets were bought by my friend

Ans
✘ 1. My friend has bought the concert tickets.
✘ 2. My friend buys the concert tickets.
✘ 3. My friend is buying the concert tickets.
✔ 4. My friend bought the concert tickets.

Question ID : **630680415303**
Option 1 ID : **6306801619960**
Option 2 ID : **6306801619959**
Option 3 ID : **6306801619961**
Option 4 ID : **6306801619962**
Status : **Answered**
Chosen Option : **4**

FREE! Download SSC CGL, CHSL E-BOOKS CLICK HERE

CICK TO DOWNLOAD : SSC CGL TIER-1 PDF NOTES

Q.6 **Select the option that can be used as a one-word substitute for the underlined group of words.**
In industries, it is very common to observe that people show <u>undue favour to one's own relative during the hiring process</u>.

Ans
✔ 1. nepotism
✘ 2. liberalism
✘ 3. racism
✘ 4. communism

Question ID : **630680158617**
Option 1 ID : **630680613962**
Option 2 ID : **630680613960**
Option 3 ID : **630680613961**
Option 4 ID : **630680613963**
Status : **Answered**
Chosen Option : **1**

Q.7 **Select the most appropriate option that can substitute the underlined segment in the given sentence.**
She was foolish enough to think that she <u>be completely safe</u> now.

Ans
✔ 1. is completely safe
✘ 2. have been completely safe
✘ 3. has being completely safe
✘ 4. were completely safe

Question ID : **630680159749**
Option 1 ID : **630680618459**
Option 2 ID : **630680618457**
Option 3 ID : **630680618458**
Option 4 ID : **630680618456**
Status : **Answered**
Chosen Option : **1**

Q.8 **Select the most appropriate synonym of the underlined word.**

It takes time to <u>adapt</u> to a new environment.

Ans
✘ 1. Apply
✔ 2. Adjust
✘ 3. Understand
✘ 4. Control

Question ID : **630680360820**
Option 1 ID : **6306801405155**
Option 2 ID : **6306801405154**
Option 3 ID : **6306801405156**
Option 4 ID : **6306801405153**
Status : **Answered**
Chosen Option : **2**

FREE! Download SSC CGL, CHSL E-BOOKS CLICK HERE

CICK TO DOWNLOAD : SSC CGL TIER-1 PDF NOTES

Q.9 **The following sentence has been divided into three segments. One of them may contain an error. Select the option that has the segment with the error. If you don't find any error, select 'No error' as your answer.**
Mr. Ali's shop / is further to / the hospital.

Ans
✗ 1. No error
✗ 2. Mr. Ali's shop
✓ 3. is further to
✗ 4. the hospital.

Question ID : **630680206701**
Option 1 ID : **630680801406**
Option 2 ID : **630680801403**
Option 3 ID : **630680801404**
Option 4 ID : **630680801405**
Status : **Answered**
Chosen Option : **3**

Q.10 **Select the most appropriate meaning of the underlined idiom/phrase.**

I had heard of <u>henpecked husbands</u> and now, I felt that I saw one.

Ans
✓ 1. Oppressed husband
✗ 2. Dominating husbands
✗ 3. Bossy husbands
✗ 4. Controlling husband

Question ID : **630680119690**
Option 1 ID : **630680463843**
Option 2 ID : **630680463845**
Option 3 ID : **630680463842**
Option 4 ID : **630680463844**
Status : **Answered**
Chosen Option : **4**

Q.11 **Identity the most appropriate ANTONYM of the underlined word in the following sentence.**
I love the <u>stunning</u> view of the mountain.

Ans
✗ 1. Superfluous
✗ 2. Smashing
✗ 3. Toxic
✓ 4. Mundane

Question ID : **630680374325**
Option 1 ID : **6306801458491**
Option 2 ID : **6306801458493**
Option 3 ID : **6306801458494**
Option 4 ID : **6306801458492**
Status : **Answered**
Chosen Option : **4**

FREE! Download SSC CGL, CHSL E-BOOKS CLICK HERE

CICK TO DOWNLOAD : SSC CGL TIER-1 PDF NOTES

Q.12 **Select the option that can be used as a one-word substitute for the given group of words.**

The statistical study of human populations.

Ans
✗ 1. Photography
✗ 2. Astronomy
✓ 3. Demography
✗ 4. Palaeography

Question ID : **630680414694**
Option 1 ID : **6306801617521**
Option 2 ID : **6306801617519**
Option 3 ID : **6306801617522**
Option 4 ID : **6306801617520**
Status : **Answered**
Chosen Option : **3**

Q.13 **Select the option that can be used as a one-word substitute for the given group of words.**

One who tends to look at the dark side of things

Ans
✓ 1. Pessimist
✗ 2. Polemist
✗ 3. Dynamist
✗ 4. Optimist

Question ID : **630680129474**
Option 1 ID : **630680501514**
Option 2 ID : **630680501516**
Option 3 ID : **630680501517**
Option 4 ID : **630680501515**
Status : **Answered**
Chosen Option : **1**

Q.14 **Select the most appropriate ANTONYM of the given word.**
Hinder

Ans
✓ 1. Facilitate
✗ 2. Block
✗ 3. Praise
✗ 4. Joy

Question ID : **630680517557**
Option 1 ID : **6306802022626**
Option 2 ID : **6306802022627**
Option 3 ID : **6306802022625**
Option 4 ID : **6306802022624**
Status : **Answered**
Chosen Option : **1**

FREE! Download SSC CGL, CHSL E-BOOKS CLICK HERE

CICK TO DOWNLOAD : SSC CGL TIER-1 PDF NOTES

Q.15 **Identify from the given options the word which is similar in meaning to the following word.**
Morbid

Ans
✗ 1. Grand
✓ 2. Gloomy
✗ 3. Bet
✗ 4. Blithe

Question ID : **630680360070**
Option 1 ID : **6306801402225**
Option 2 ID : **6306801402226**
Option 3 ID : **6306801402228**
Option 4 ID : **6306801402227**
Status : **Answered**
Chosen Option : **2**

Q.16 **Select the most appropriate ANTONYM of the given word.**
Inevitable

Ans
✗ 1. Confident
✓ 2. Avoidable
✗ 3. Clear
✗ 4. Inexorable

Question ID : **630680517369**
Option 1 ID : **6306802021873**
Option 2 ID : **6306802021874**
Option 3 ID : **6306802021872**
Option 4 ID : **6306802021875**
Status : **Answered**
Chosen Option : **2**

Q.17 **Select the most appropriate idiom that can substitute the underlined segment in the given sentence.**
Roshan, it's time for you to give your speech to the whole school, <u>wishing you luck to do well.</u>

Ans
✓ 1. break a leg
✗ 2. hands down
✗ 3. high five
✗ 4. down in the dumps

Question ID : **630680375538**
Option 1 ID : **6306801463307**
Option 2 ID : **6306801463310**
Option 3 ID : **6306801463308**
Option 4 ID : **6306801463309**
Status : **Answered**
Chosen Option : **1**

FREE! Download SSC CGL, CHSL E-BOOKS CLICK HERE

CICK TO DOWNLOAD : SSC CGL TIER-1 PDF NOTES

Q.18 **Select the option that expresses the given sentence in passive voice.**
Inayat did not greet her.

Ans
✔ 1. She was not greeted by Inayat.
✘ 2. She was not going to be greeted by Inayat.
✘ 3. She was not at all greeted by Inayat.
✘ 4. She was not being greeted by Inayat.

Question ID : **630680206653**
Option 1 ID : **630680801214**
Option 2 ID : **630680801213**
Option 3 ID : **630680801212**
Option 4 ID : **630680801211**
Status : **Answered**
Chosen Option : **1**

Q.19 **Parts of the following sentence have been given as options. Select the option that contains an error.**
It rain a lot in this part of the country.

Ans
✘ 1. of the country
✘ 2. a lot
✔ 3. It rain
✘ 4. in this part

Question ID : **630680514368**
Option 1 ID : **6306802010100**
Option 2 ID : **6306802010098**
Option 3 ID : **6306802010097**
Option 4 ID : **6306802010099**
Status : **Answered**
Chosen Option : **3**

Q.20 **Select the most appropriate synonym of the underlined word in the given sentence.**
She is a very <u>creative</u> artist and one can see that in her paintings.

Ans
✘ 1. Likeable
✘ 2. Good
✔ 3. Innovative
✘ 4. Pedantic

Question ID : **630680129933**
Option 1 ID : **630680503321**
Option 2 ID : **630680503320**
Option 3 ID : **630680503318**
Option 4 ID : **630680503319**
Status : **Answered**
Chosen Option : **3**

FREE! Download SSC CGL, CHSL E-BOOKS CLICK HERE

CICK TO DOWNLOAD : SSC CGL TIER-1 PDF NOTES

Comprehension:

In the following passage, some words have been deleted. Read the passage carefully and select the most appropriate option to fill in each blank.
Recently, the (1)_____ of heart-attacks in young Indians (2)_____ increased tremendously. Doctors are surprised to note that young men and women with seemingly healthy lifestyle are suffering deadly heart attacks. (3)_____ diet and exercise play a (4)_____ role in a person's overall wellbeing, mental health is also a valuable factor. The (5)_____ urban lifestyle is causing anxiety and depression in young Indians which may be a major factor behind the increased numbers.

SubQuestion No : 21

Q.21 Select the most appropriate option to fill in blank number 1.

Ans
✔ 1. number
✘ 2. percent
✘ 3. height
✘ 4. amount

Question ID : **630680146350**
Option 1 ID : **630680566282**
Option 2 ID : **630680566284**
Option 3 ID : **630680566285**
Option 4 ID : **630680566283**
Status : **Answered**
Chosen Option : **1**

Comprehension:

In the following passage, some words have been deleted. Read the passage carefully and select the most appropriate option to fill in each blank.
Recently, the (1)_____ of heart-attacks in young Indians (2)_____ increased tremendously. Doctors are surprised to note that young men and women with seemingly healthy lifestyle are suffering deadly heart attacks. (3)_____ diet and exercise play a (4)_____ role in a person's overall wellbeing, mental health is also a valuable factor. The (5)_____ urban lifestyle is causing anxiety and depression in young Indians which may be a major factor behind the increased numbers.

SubQuestion No : 22

Q.22 Select the most appropriate option to fill in blank number 2.

Ans
✘ 1. have
✘ 2. have been
✘ 3. had
✔ 4. has

Question ID : **630680146351**
Option 1 ID : **630680566287**
Option 2 ID : **630680566289**
Option 3 ID : **630680566288**
Option 4 ID : **630680566286**
Status : **Answered**
Chosen Option : **4**

FREE! Download SSC CGL, CHSL E-BOOKS CLICK HERE

CICK TO DOWNLOAD : SSC CGL TIER-1 PDF NOTES

Comprehension:

In the following passage, some words have been deleted. Read the passage carefully and select the most appropriate option to fill in each blank.
Recently, the (1)_____ of heart-attacks in young Indians (2)_____ increased tremendously. Doctors are surprised to note that young men and women with seemingly healthy lifestyle are suffering deadly heart attacks. (3)_____ diet and exercise play a (4)_____ role in a person's overall wellbeing, mental health is also a valuable factor. The (5)_____ urban lifestyle is causing anxiety and depression in young Indians which may be a major factor behind the increased numbers.

SubQuestion No : 23

Q.23 Select the most appropriate option to fill in blank number 3.

Ans
✗ 1. However
✗ 2. Since
✓ 3. Although
✗ 4. In spite of

Question ID : **630680146352**
Option 1 ID : **630680566292**
Option 2 ID : **630680566293**
Option 3 ID : **630680566291**
Option 4 ID : **630680566290**
Status : **Marked For Review**
Chosen Option : **3**

Comprehension:

In the following passage, some words have been deleted. Read the passage carefully and select the most appropriate option to fill in each blank.
Recently, the (1)_____ of heart-attacks in young Indians (2)_____ increased tremendously. Doctors are surprised to note that young men and women with seemingly healthy lifestyle are suffering deadly heart attacks. (3)_____ diet and exercise play a (4)_____ role in a person's overall wellbeing, mental health is also a valuable factor. The (5)_____ urban lifestyle is causing anxiety and depression in young Indians which may be a major factor behind the increased numbers.

SubQuestion No : 24

Q.24 Select the most appropriate option to fill in blank number 4.

Ans
✗ 1. increased
✗ 2. epic
✗ 3. historic
✓ 4. monumental

Question ID : **630680146353**
Option 1 ID : **630680566294**
Option 2 ID : **630680566295**
Option 3 ID : **630680566297**
Option 4 ID : **630680566296**
Status : **Answered**
Chosen Option : **1**

FREE! Download SSC CGL, CHSL E-BOOKS CLICK HERE

SSC CGL (Tier-1) STUDY NOTES

- 100% CGL Exam Syllabus Covered
- 12 Books, 1300+ Pages
- 5600+ MCQs
- Previous Year Papers & Mocks
- 1 Year Current Affairs
- Support & Guidance

50% OFF

100% SAFE

FREE SHIPPING

SSCPORTAL.IN

SSC CGL

PDF NOTES

100% Syllabus | 1300+ Pages

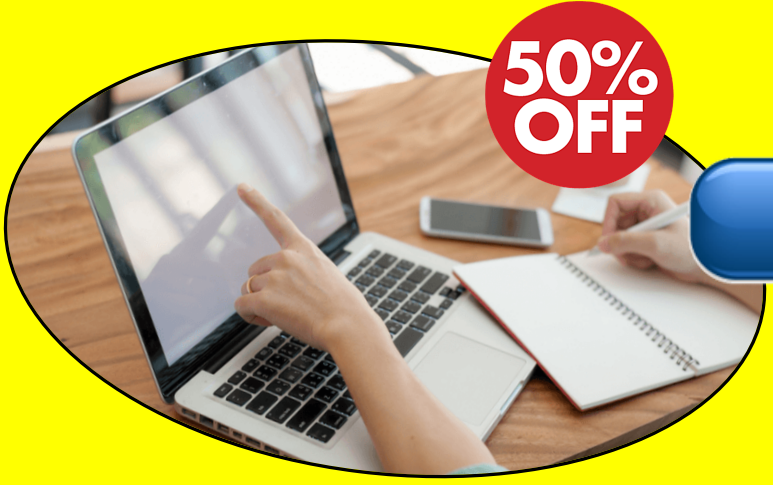

50% OFF

CLICK HERE

CICK TO DOWNLOAD : SSC CGL TIER-1 PDF NOTES

Comprehension:

In the following passage, some words have been deleted. Read the passage carefully and select the most appropriate option to fill in each blank.
Recently, the (1)_____ of heart-attacks in young Indians (2)_____ increased tremendously. Doctors are surprised to note that young men and women with seemingly healthy lifestyle are suffering deadly heart attacks. (3)_____ diet and exercise play a (4)_____ role in a person's overall wellbeing, mental health is also a valuable factor. The (5)_____ urban lifestyle is causing anxiety and depression in young Indians which may be a major factor behind the increased numbers.

SubQuestion No : 25

Q.25 Select the most appropriate option to fill in blank number 5.

Ans

✗ 1. wilderness

✗ 2. cosmic

✗ 3. rapidly

✓ 4. fast-paced

Question ID : **630680146354**
Option 1 ID : **630680566298**
Option 2 ID : **630680566300**
Option 3 ID : **630680566299**
Option 4 ID : **630680566301**
Status : **Answered**
Chosen Option : **4**

FREE! Download SSC CGL, CHSL E-BOOKS CLICK HERE