Downloaded From : http://sscportal.in/

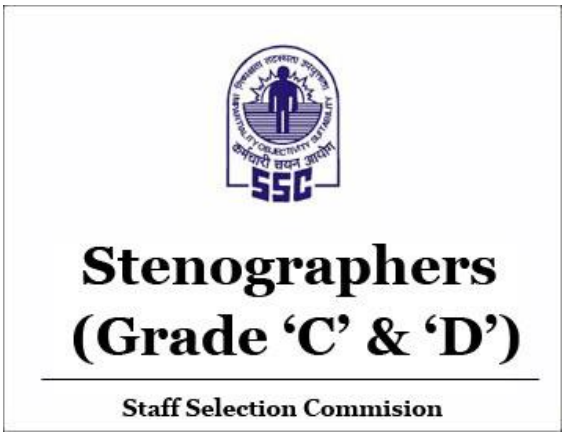

SSC Stenographers Grade C&D Exam 2017 : Held on 12-Sept-2017 Shift-2

(General Intelligence & Reasoning)

QID : 201 - In the following question, select the missing number from the given series.

11, 12, 14, 17, 21, ?

Options:

1) 23

2) 29

3) 24

4) 26

Correct Answer: 26

QID : 202 - In the following question, select the missing number from the given series.

11, 12, 20, 57, 121, ?

Options:

1) 246

2) 260

3) 256

4) 276

Correct Answer: No Correct Answer (Benefit to all)

QID : 203 - In the following question, select the missing number from the given series.

12, 25, 52, 107, 218, ?

Options:

1) 529

2) 441

3) 484

Downloaded From : http://sscportal.in/ Courtesy : SSC

Downloaded From : http://sscportal.in/

4) 361

Correct Answer: 441

QID : 204 - In the following question, select the missing number from the given series.

27, 55, 112, 227, 458, ?

Options:

1) 689

2) 792

3) 921

4) 864

Correct Answer: 921

QID : 205 - A series is given with one term missing. Select the correct alternative from the given ones that will complete the series.

DM, FO, HQ, JS, ?

Options:

1) UL

2) LU

3) LM

4) ST

Correct Answer: LU

QID : 206 - A series is given with one term missing. Select the correct alternative from the given ones that will complete the series.
QLM, VQR, AVW, ?

Options:

1) FAB

2) ABG

3) FAF

4) ABF

Correct Answer: FAB

QID : 207 - A series is given with one term missing. Select the correct alternative from the given ones that will complete the series.

F4H, I9K, L16N, ?

Options:

1) O36Q

Downloaded From : http://sscportal.in/ Courtesy : SSC

Downloaded From : http://sscportal.in/

2) P25R

3) O36R

4) O25Q

Correct Answer: O25Q

QID : 208 - Arrange the given words in the sequence in which they occur in the dictionary.

1. Quiet
2. Quake
3. Quiny
4. Quirk
5. Quadra

Options:

1) 51243

2) 52134

3) 51234

4) 52143

Correct Answer: 52134

QID : 209 - Arrange the given words in the sequence in which they occur in the dictionary.

1. Victor
2. Victory
3. Vampire
4. Vast
5. Vandle

Options:

1) 53421

2) 35412

3) 53412

4) 35421

Correct Answer: 35412

QID : 210 - Which word will appear third when arranged in order of dictionary?

1. Tangible
2. Triple
3. Temple
4. Toast
5. Tight

Downloaded From : http://sscportal.in/ Courtesy : SSC

Downloaded From : http://sscportal.in/

Options:

1) Triple

2) Tight

3) Toast

4) Temple

Correct Answer: Tight

QID : 211 - Which word will appear last when arranged in order of dictionary?

Options:

1) Winner

2) Waned

3) Worst

4) Wager

Correct Answer: Worst

QID : 212 - In the following question, select the odd number pair from the given alternatives.

Options:

1) 223 – 12

2) 342 – 24

3) 643 – 72

4) 864 – 96

Correct Answer: 864 – 96

QID : 213 - In the following question, select the odd number pair from the given alternatives.

Options:

1) 10 – 99

2) 12 – 143

3) 14 – 195

4) 8 – 65

Correct Answer: 8 – 65

QID : 214 - In the following question, select the odd letters from the given alternatives.

Options:

1) RQP

2) LKJ

3) GFD

Downloaded From : http://sscportal.in/ Courtesy : SSC

Downloaded From : http://sscportal.in/

4) DCB

Correct Answer: GFD

QID : 215 - In the following question, select the odd letters from the given alternatives.

Options:

1) DG

2) LP

3) TW

4) WZ

Correct Answer: LP

QID : 216 - In the following question, select the odd word from the given alternatives.

Options:

1) Air

2) Water

3) Forest

4) Building

Correct Answer: Building

QID : 217 - In the following question, select the odd word pair from the given alternatives.

Options:

1) Reptile – Snake

2) Mammal – Whale

3) Vehicle – Car

4) Pen – Writing

Correct Answer: Pen – Writing

QID : 218 - In the following question, select the odd word pair from the given alternatives.

Options:

1) Artist – Painting

2) President – Country

3) Teacher – Teaching

4) Coach – Training

Correct Answer: President – Country

QID : 219 - In the following question, select the related number pair from the given alternatives.

99 : 10000 : : ? : ?

Downloaded From : http://sscportal.in/ Courtesy : SSC

Downloaded From : http://sscportal.in/

Options:

1) 100 : 10002

2) 101 : 10404

3) 100 : 10204

4) 101 : 10204

Correct Answer: 101 : 10404

QID : 220 - In the following question, select the related number from the given alternatives.

11 : 1728 : : 10 : ?

Options:

1) 1000

2) 1331

3) 1961

4) 8000

Correct Answer: 1331

QID : 221 - In the following question, select the related number pair from the given alternatives.

7 : 81 : : ? : ?

Options:

1) 10 : 144

2) 12 : 169

3) 9 : 131

4) 11 : 225

Correct Answer: 10 : 144

QID : 222 - In the following question, select the related letters from the given alternatives.

HANGER : GBMHDS : : GARDEN : ?

Options:

1) FBQEDO

2) FBQFDO

3) FBREDP

4) FCQEDP

Correct Answer: FBQEDO

QID : 223 - In the following question, select the related letters from the given alternatives.

ROAMING : ILZNRMT : : CELLULAR : ?

Downloaded From : http://sscportal.in/ Courtesy : SSC

Downloaded From : http://sscportal.in/

Options:

1) XVOOFOZI

2) XVOOEOZI

3) XVOOEOYI

4) XUOOEOZI

Correct Answer: XVOOFOZI

QID : 224 - In the following question, select the related letters from the given alternatives.

GOING : HPJOH : : WHERE : ?

Options:

1) XIFSF

2) XIGSF

3) XIHSF

4) XIFTG

Correct Answer: XIFSF

QID : 225 - In the following question, select the related word from the given alternatives.

Fish : Swim : : Bird : ?

Options:

1) Fly

2) Crawl

3) Sleep

4) Thin

Correct Answer: Fly

QID : 226 - In the following question, select the related word from the given alternatives.

Onion : Vegetable : : Apple : ?

Options:

1) Fruit

2) Red

3) Root

4) Sphere

Correct Answer: Fruit

QID : 227 - In the following question, select the related word pair from the given alternatives.

Pen : Writer : : ? : ?

Downloaded From : http://sscportal.in/ Courtesy : SSC

Downloaded From : http://sscportal.in/

Options:

1) Saw : Carpenter

2) Needle : Teacher

3) Injection : Cobbler

4) Wrench : Doctor

Correct Answer: Saw : Carpenter

QID : 228 - If 53 x 61 x 9 = 123 and 34 x 43 x 24 = 101, then 41 x 16 x 71 = ?

Options:

1) 128

2) 130

3) 134

4) 138

Correct Answer: 128

QID : 229 - By interchanging which two numbers the equation will be correct?

9 x 3 + 6 ÷ 2 – 4 = 6

Options:

1) 4 and 6

2) 9 and 3

3) 4 and 9

4) 2 and 3

Correct Answer: 4 and 9

QID : 230 - In the following question, select the word which cannot be formed using the letters of the given word.

COMMUNICATIONS

Options:

1) MINTS

2) MUNICH

3) COINS

4) ACTS

Correct Answer: MUNICH

QID : 231 - In the following question, select the word which cannot be formed using the letters of the given word.

OPERATING

Options:

1) GRIEF

2) OPERA

Downloaded From : http://sscportal.in/ Courtesy : SSC

Downloaded From : http://sscportal.in/

3) RATE
4) RATION
Correct Answer: GRIEF

QID : 232 - In the following question below are given some statements followed by some conclusions. Taking the given statements to be true even if they seem to be at variance from commonly known facts, read all the conclusions and then decide which of the given conclusion logically follows the given statements.
Statements:
I. Some pens are cups.
II. All cups are plates.
Conclusions:
I. All pens are plates.
II. No plate is pen.
III. All cups are pens.
Options:
1) Only I
2) Only II
3) Only III
4) None follows
Correct Answer: None follows

QID : 233 - In the following question below are given some statements followed by some conclusions. Taking the given statements to be true even if they seem to be at variance from commonly known facts, read all the conclusions and then decide which of the given conclusion logically follows the given statements.
Statements:
I. All plates are cups.
II. Some cups are red.
III. All red are black.
Conclusions:
I. Some plates are black.
II. All black are cups.
III. Some cups are red and some cups are plates.
Options:
1) Only I
2) Only II
3) Both I and II
4) None of the these
Correct Answer: None of the these

Downloaded From : http://sscportal.in/ Courtesy : SSC

Downloaded From : http://sscportal.in/

QID : 234 - In a certain code language, “STALL” is written as “192011212” and “FREAK” is written as “6185111”. How is “CHIPS” written in that code language?

Options:

1) 2015739

2) 1689319

3) 1916983

4) 3891619

Correct Answer: 3891619

QID : 235 - In a certain code language, “STORM” is written as “170” and “FRAIL” is written as “92”. How is “STROLL” written in that code language?

Options:

1) 172

2) 134

3) 192

4) 184

Correct Answer: 192

QID : 236 -

In the following question, select the number which can be placed at the sign of question mark (?) from the given alternatives.

निम्नलिखित प्रश्न में दिए गए विकल्पों में से प्रश्न चिह्न (?) के स्थान पर आने वाली संख्या को चुनिए।

6	4	2	48
5	1	4	20
2	3	9	?

Options:

1) 36

2) 54

3) 27

Downloaded From : http://sscportal.in/ Courtesy : SSC

SSC Constable (GD) Exam Study Kit

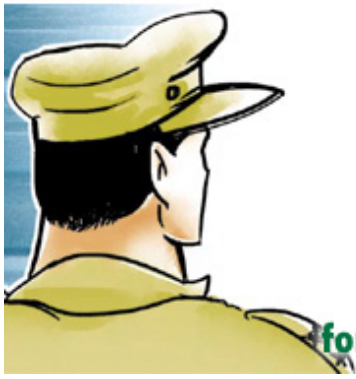

- 100% Written Exam Syllabus
- 700+ Pages, Printed Books
- 1500 MCQ, 8 Books
- Practice Question Papers
- 1 Year Current Affairs

50% OFF

~~₹ 3,200/-~~

₹ 1599/-

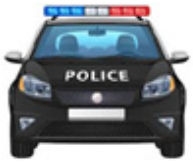

100% SAFE

for Exam Help Call Us at: +91 8800734161

IAS EXAM PORTAL

What you will get:

- 100% Syllabus Covered
- 8 Booklets
- 700+ Pages
- Five Practice Papers
- One Year Current Affairs
- Current Affairs for Exam
- Guidance & Support from Our Experts

Price of the Kit:

~~Rs. 3,200~~

Rs. 1,599/-

(Limited time Offer)

Buy Online

VISA Maestro MasterCard RuPay

Net Banking

Order Online (100% Safe)

Click here for Other Payment Options (Cash/NEFT/etc)

FOR MORE DETAILS CLICK HERE

50% OFF

Downloaded From : http://sscportal.in/

4) 63

Correct Answer: 54

QID : 237 -

In the following question, select the number which can be placed at the sign of question mark (?) from the given alternatives.

निम्नलिखित प्रश्न में दिए गए विकल्पों में से प्रश्न चिह्न (?) के स्थान पर आने वाली संख्या को चुनिए।

3	4
8	89

5	4
2	45

8	3
2	?

Options:

1) 50

2) 64

3) 72

4) 77

Correct Answer: 77

QID : 238 -

In the following question, select the number which can be placed at the sign of question mark (?) from the given alternatives.

निम्नलिखित प्रश्न में दिए गए विकल्पों में से प्रश्न चिह्न (?) के स्थान पर आने वाली संख्या को चुनिए।

4	6	3	27
9	2	4	22
3	2	5	?

Options:

1) 11

Downloaded From : http://sscportal.in/ Courtesy : SSC

Downloaded From : http://sscportal.in/

2) 18

3) 29

4) 8

Correct Answer: 11

QID : 239 -

In the following question, select the number which can be placed at the sign of question mark (?) from the given alternatives.

निम्नलिखित प्रश्न में दिए गए विकल्पों में से प्रश्न चिह्न (?) के स्थान पर आने वाली संख्या को चुनिए।

9	2	4	?
5	7	8	20
3	4	9	16

Options:

1) 17

2) 13

3) 15

4) 27

Correct Answer: 15

QID : 240 - Ashish walks 20 km towards north. He turns right and walks another 20 km. He turns right and walks another 20 km. In which direction is he from his starting point?

Options:

1) North

2) South

3) East

4) West

Correct Answer: East

Downloaded From : http://sscportal.in/ Courtesy : SSC

Downloaded From : http://sscportal.in/

QID : 241 - A is 2 years older to B. B is 5 years younger to C. C is 3 years older to D. D is 6 years younger to E. Who is the eldest?

Options:

1) B

2) C

3) D

4) E

Correct Answer: E

QID : 242 - Among four bags, B1 is twice the weight of B2. B3 is half of the weight of B2. B4 is 10 kg heavier to B2, but 10 kg lighter to B1. What is the weight (in kg) of B4?

Options:

1) 10

2) 20

3) 30

4) 40

Correct Answer: 30

QID : 243 - Rohan is 13th from top and Raman is 36th from bottom in the list of passed students. There are 5 students between Raman and Rohan. 9 students failed. How many minimum students are there?

Options:

1) 51

2) 63

3) 58

4) 68

Correct Answer: No Correct Answer (Benefit to all)

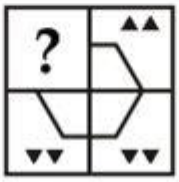

QID : 244 -

Downloaded From : http://sscportal.in/ Courtesy : SSC

Downloaded From : http://sscportal.in/

Which answer figure will complete the pattern in the question figure?

कौन सी उत्तर आकृति प्रश्न आकृति के प्रतिरूप को पूरा करेगी?

Options:

1)
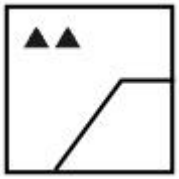

2)
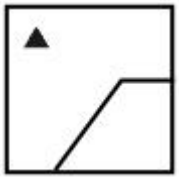

3)
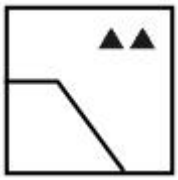

4)
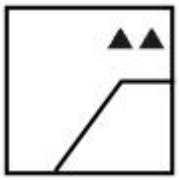

Correct Answer:

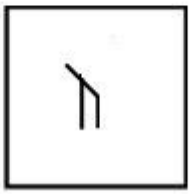

QID : 245 -

Downloaded From : http://sscportal.in/ Courtesy : SSC

Downloaded From : http://sscportal.in/

From the given answer figures, select the one in which the question figure is hidden/embedded.

दी गई उत्तर आकृतियों में से उस उत्तर आकृति को चुनिए जिस में प्रश्न आकृति निहित है।

Options:

1)

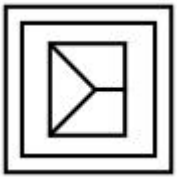

2)

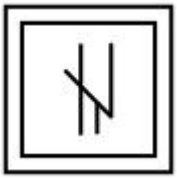

3)

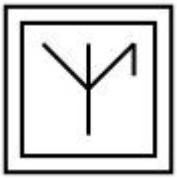

4)

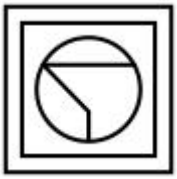

Correct Answer:

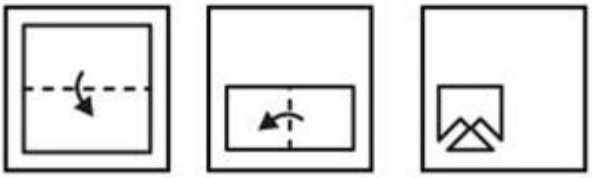

QID : 246 -

Downloaded From : http://sscportal.in/ Courtesy : SSC

Downloaded From : http://sscportal.in/

A piece of paper is folded and cut as shown below in the question figures. From the given answer figures, indicate how it will appear when opened?

नीचे के प्रश्न आकृतियों में दिखाए अनुसार कागज को मोड़कर काटने तथा खोलने के बाद वह किस उत्तर आकृति जैसा दिखाई देगा?

Options:

1)
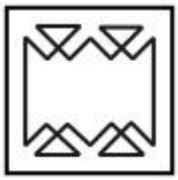

2)
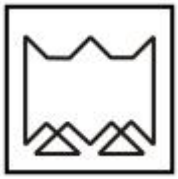

3)
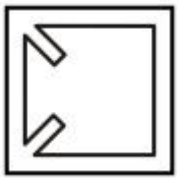

4)
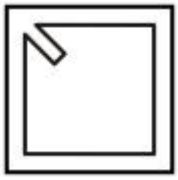

Correct Answer:

QID : 247 -

Downloaded From : http://sscportal.in/ Courtesy : SSC

Downloaded From : http://sscportal.in/

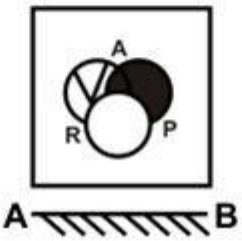

If a mirror is placed on the line AB, then which of the answer figures is the right image of the given figure?

यदि एक दर्पण को AB रेखा पर रखा जाए, तो दी गई उत्तर आकृतियों में से कौन सी आकृति प्रश्न आकृति की सही प्रतिबिम्ब होगी?

Options:

1)
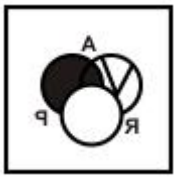

2)
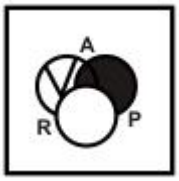

3)
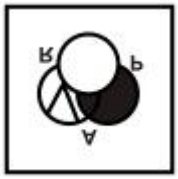

4)
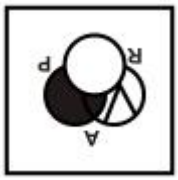

Correct Answer:

QID : 248 -

Downloaded From : http://sscportal.in/ Courtesy : SSC

Downloaded From : http://sscportal.in/

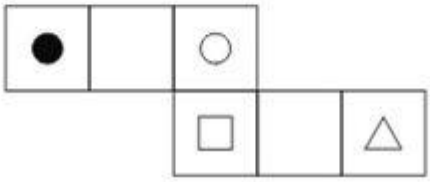

From the given options, which answer figure can be formed by folding the figure given in the question?

निम्नलिखित विकल्पों में से कौन सी उत्तर आकृति प्रश्न में दी गई आकृति को मोड़कर बनाई जा सकती है?

Options:

1)

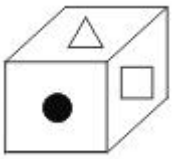

2)

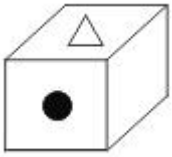

3)

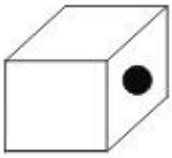

4)

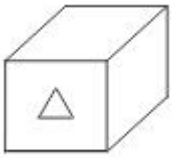

Correct Answer:

QID : 249 -

Downloaded From : http://sscportal.in/ Courtesy : SSC

Downloaded From : http://sscportal.in/

A word is represented by only one set of numbers as given in any one of the alternatives. The sets of numbers given in the alternatives are represented by two classes of alphabets as shown in the given two matrices. The columns and rows of **Matrix-I** are numbered from 0 to 4 and that of **Matrix-II** are numbered from 5 to 9. A letter from these matrices can be represented first by its row and next by its column, for example, **'Q'** can be represented by 42, 77, etc., and **'R'** can be represented by 04, 89, etc. Similarly, you have to identify the set for the word **"RITE"**.

एक शब्द केवल एक संख्या-समूह द्वारा दर्शाया गया है, जैसा कि विकल्पों में से किसी एक में दिया गया है। विकल्पों में दिए गए संख्या-समूह अक्षरों के दो वर्गों द्वारा दर्शाए गए हैं, जैसा कि दिए गए दो आव्यूहों में है। **आव्यूह-I** के स्तम्भ और पंक्ति की संख्या 0 से 4 है और **आव्यूह-II** की 5 से 9। इन आव्यूहों से एक अक्षर को पहले उसकी पंक्ति और बाद में स्तम्भ संख्या द्वारा दर्शाया जा सकता है। उदाहरण के लिए **'Q'** को 42, 77 आदि द्वारा दर्शाया जा सकता है तथा **'R'** को 04, 89, आदि द्वारा दर्शाया जा सकता है। इसी तरह से आपको प्रश्न में दिए शब्द **"RITE"** के लिए समूह को पहचानना है।

Matrix-I
आव्यूह-I

	0	1	2	3	4
0	D	G	W	I	R
1	Y	M	B	T	S
2	L	P	Z	Y	D
3	F	E	J	T	N
4	U	I	Q	V	X

Matrix-II
आव्यूह-II

	5	6	7	8	9
5	B	E	T	A	N
6	K	M	I	C	S
7	U	E	Q	V	X
8	D	G	W	L	R
9	K	B	J	C	S

Options:

1) 04, 03, 33, 31

2) 89, 41, 02, 04

3) 67, 03, 86, 56

4) 89, 67, 68, 76

Correct Answer: 04, 03, 33, 31

QID : 250 -

Downloaded From : http://sscportal.in/ Courtesy : SSC

Downloaded From : http://sscportal.in/

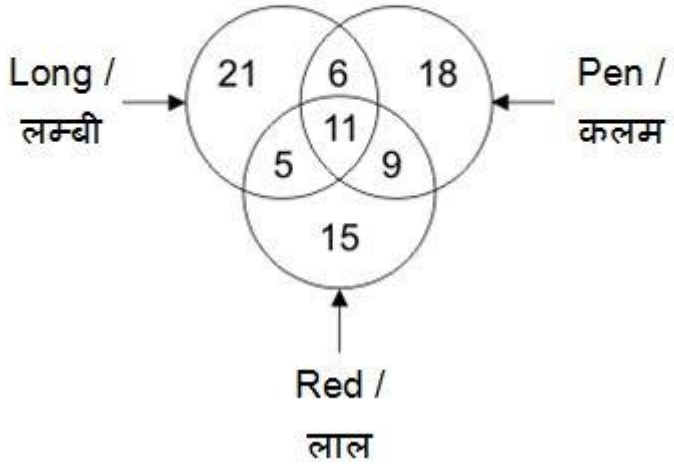

In the given figure, how many long pens are red?

दी गई आकृति में, कितनी लम्बी कलमें लाल हैं?

Options:

1) 11

2) 5

3) 9

4) 6

Correct Answer: 11

Downloaded From : http://sscportal.in/ Courtesy : SSC

CGL EXAM

Combined Graduate Level Examination

SSC EXAMS
PRINTED STUDY NOTES

Study Material for SSC CGL (Tier-1) Examination	English	CLICK HERE
Study Kit for SSC CGL (Tier-2) Exam	English	CLICK HERE
Study Kit for SSC CHSL (10+2) Examination	English	CLICK HERE
Study Kit for SSC Stenographers (Grade 'C' & 'D')	English	CLICK HERE
Study Kit for Multitasking (Non-Technical) - MTS	English	CLICK HERE
Study Kit for SSC Constables (GD) Exam	English	CLICK HERE
Study Kit For SSC Sub-Inspectors in Delhi Police, CAPFs, CISF	English	CLICK HERE
Study Kit for SSC Junior Engineer Exam (Paper-1)	English	CLICK HERE
IAS EXAMS STUDY MATERIALS		
Study Kit for IAS (Pre) GENERAL STUDIES Paper-1 (GS)	English	CLICK HERE
Study Kit for IAS (Pre) CSAT Paper-2(Aptitude)	English	CLICK HERE
सामान्य अध्ययन (GS) प्रारंभिक परीक्षा (Pre) पेपर-1	हिन्दी	CLICK HERE
आई. ए. एस. (सी-सैट) प्रांरभिक परीक्षा पेपर -2	हिन्दी	CLICK HERE
Gist of NCERT Study Kit For UPSC Exams	English	CLICK HERE
यूपीएससी परीक्षा के लिए एनसीईआरटी अध्ययन सामग्री	हिन्दी	CLICK HERE