Downloaded From :http://sscportal.in/

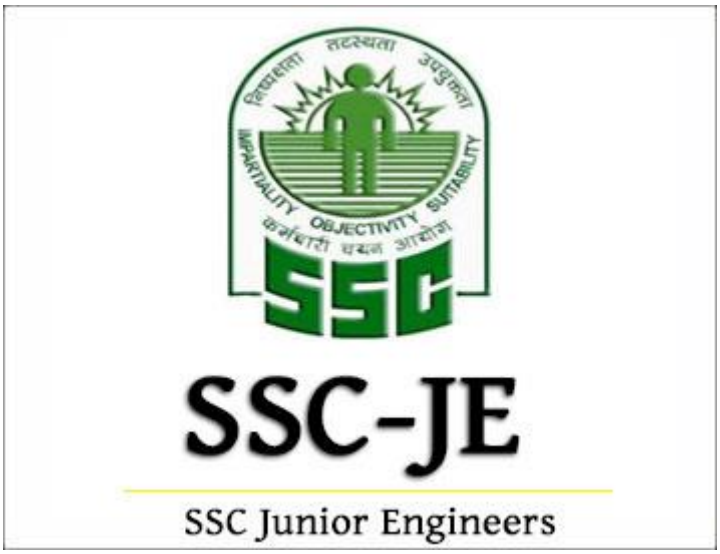

(Papers) SSC Junior Engineer Exam Paper - 2016 "held on 04 March 2017 "Afternoon Shift(General Intelligence & Reasoning)

QID : 701 - Select the related word/letters/number from the given alternatives.

Brick : Mortar :: Body : ?

Options:
1) Life
2) Flesh
3) Soul
4) Blood
Correct Answer: Soul
QID : 702 - Select the related word/letters/number from the given alternatives.

Cheer : Cheerfully :: Act : ?

Options:
1) Action
2) Active
3) Activity
4) Actively

Downloaded From :http://sscportal.in/ Courtesy : SSC

Downloaded From :http://sscportal.in/

Correct Answer: Actively

QID : 703 - Select the related word/letters/number from the given alternatives.

Back : Forth :: ?

Options:

1) Rise : Shine

2) Forgive : Forget

3) Rise : Fall

4) Sun : Shine

Correct Answer: Rise : Fall

QID : 704 - Select the related word/letters/number from the given alternatives.

QPO : RST :: IHG : ?

Options:

1) JKL

2) PON

3) HIJ

4) EDC

Correct Answer: JKL

QID : 705 - Select the related word/letters/number from the given alternatives.

Veal : Allele :: Mead : ?

Options:

1) Dairy

2) Dammed

3) Dead

4) Dame

Correct Answer: Dammed

QID : 706 - Select the related word/letters/number from the given alternatives.

Cured : Redye :: Alum : ?

Options:

Downloaded From :http://sscportal.in/ Courtesy : SSC

Downloaded From : http://sscportal.in/

1) Lumen
2) Redraw
3) Redeem
4) Lump
Correct Answer: Lump
QID : 707 - Select the related word/letters/number from the given alternatives.

2 : 8 :: 5 : ?

Options:
1) 12
2) 25
3) 125
4) 40
Correct Answer: 125
QID : 708 - Select the related word/letters/number from the given alternatives.

999 : 1001 :: 99 : ?

Options:
1) 110
2) 101
3) 111
4) 1010
Correct Answer: 101
QID : 709 - Select the related word/letters/number from the given alternatives.

1/3 : 3 :: 2/5 : ?

Options:
1) 2/3
2) 5/2
3) 3/2
4) 3/5
Correct Answer: 5/2

Downloaded From : http://sscportal.in/ Courtesy : SSC

Downloaded From : http://sscportal.in/

QID : 710 - Select the odd word/letters/number/word pair/number pair from the given alternatives.

Options:
1) smile
2) giggle
3) cry
4) laugh
Correct Answer: cry
QID : 711 - Select the odd word/letters/number/word pair/number pair from the given alternatives.

Options:
1) tossed and turned
2) rise and fall
3) run and jog
4) slip and skid
Correct Answer: rise and fall
QID : 712 - Select the odd word/letters/number/word pair/number pair from the given alternatives.

Options:
1) Pepper and Salt
2) Napkin and Glass
3) Glass and Fork
4) Plate and Knife
Correct Answer: Pepper and Salt
QID : 713 - Select the odd word/letters/number/word pair/number pair from the given alternatives.

Options:
1) MP

2) BF

3) OS

Downloaded From : http://sscportal.in/ Courtesy : SSC

Downloaded From :http://sscportal.in/

4) SW
Correct Answer: MP
QID : 714 - Select the odd word/letters/number/word pair/number pair from the given alternatives.

Options:
1) Career

2) Medicare

3) Scarecrow

4) Caramel
Correct Answer: Caramel
QID : 715 - Select the odd word/letters/number/word pair/number pair from the given alternatives.

Options:
1) HUIN

2) ASDE

3) KOIB

4) CEOP
Correct Answer: ASDE
QID : 716 - Select the odd word/letters/number/word pair/number pair from the given alternatives.

Options:
1) 135

2) 357

3) 246

Downloaded From :http://sscportal.in/ Courtesy : SSC

SSC Junior Engineer Exam Printed Study Kit

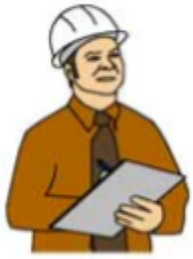

- 100% Syllabus Covered (Paper-1)
- 3 Books, 500+ Pages
- 2,000+ MCQs
- 5 Practice Tests (PDF Copy)
- 1 Year Current Affairs (PDF Copy)

50% OFF

~~₹ 3,000/-~~

₹ 1,499/-

FREE SHIPPING

Click Here for More Details

SSCPORTAL.IN

What you will get:

- 100% Syllabus Covered
- 5 Booklets (Paper-1)
- 520+ Pages
- 2,000+ MCQs
- Five Practice Papers
- One Year Current Affairs
- Guidance & Support from Our Experts

Price of the Kit:

~~Rs. 3,000~~

Rs. 1,499/-

(Limited time Offer)

Buy Online

VISA Maestro MasterCard RuPay

Net Banking

FOR MORE DETAILS CLICK HERE

Order Online (100% Safe)

Click here for Other Payment Options (Cash/NEFT/etc)

50% OFF

CLICK HERE

Downloaded From :http://sscportal.in/

4) 579
Correct Answer: 246
QID : 717 - Select the odd word/letters/number/word pair/number pair from the given alternatives.

Options:
1) 46

2) 64

3) 33

4) 55
Correct Answer: 33
QID : 718 - Select the odd word/letters/number/word pair/number pair from the given alternatives.

Options:
1) 11, 80

2) 13, 94

3) 18, 131

4) 24, 173
Correct Answer: 24, 173
QID : 719 - In the given series one word/one term/one number is missing. Select the correct alternative from the given ones that will complete the series.

FGRTEE, GHTJJR, SDVVTF, GAAWES, ?

Options:
1) YYCVSD
2) RFDSWW

Downloaded From :http://sscportal.in/ Courtesy : SSC

Downloaded From :http://sscportal.in/

3) WEEDRK
4) DERRTL
Correct Answer: YYCVSD
QID : 720 - In the given series one word/one term/one number is missing. Select the correct alternative from the given ones that will complete the series.

Chair, Iron, Once, Cellular, ?

Options:
1) Collar
2) Ardent
3) Filler
4) Scent
Correct Answer: Ardent
QID : 721 - In the given series one word/one term/one number is missing. Select the correct alternative from the given ones that will complete the series.

pig, mead, poise, snarls, ?

Options:
1) garnets
2) permuted
3) bouffant
4) heaths
Correct Answer: garnets
QID : 722 - In the given series one word/one term/one number is missing. Select the correct alternative from the given ones that will complete the series.

F, I, L, O, ?

Options:
1) R
2) Q
3) P
4) S
Correct Answer: R

Downloaded From :http://sscportal.in/ Courtesy : SSC

Downloaded From :http://sscportal.in/

QID : 723 - In the given series one word/one term/one number is missing. Select the correct alternative from the given ones that will complete the series.

qlg, rmh, sni, toj, ?

Options:
1) ukp
2) kpu
3) kup
4) upk
Correct Answer: upk
QID : 724 - In the given series one word/one term/one number is missing. Select the correct alternative from the given ones that will complete the series.

XXOXXX, XXXOXX, XXXXOX, XXXXXO, ?

Options:
1) XXOXXX
2) OXXXXX
3) XXOXXX
4) XXXOXX
Correct Answer: OXXXXX
QID : 725 - In the given series one word/one term/one number is missing. Select the correct alternative from the given ones that will complete the series.

7, ?, -2, -8, -15

Options:
1) 4
2) 2
3) 3
4) 0
Correct Answer: 3
QID : 726 - In the given series one word/one term/one number is missing. Select the correct alternative from the given ones that will complete the series.

Downloaded From :http://sscportal.in/ Courtesy : SSC

Downloaded From :http://sscportal.in/

3/2, 2/3, ?, -1, -11/6

Options:
1) 1/3
2) 1/6
3) -1/3
4) -1/6
Correct Answer: -1/6
QID : 727 - In the given series one word/one term/one number is missing. Select the correct alternative from the given ones that will complete the series.

37, 41, ?, 47, 53

Options:
1) 40
2) 44
3) 45
4) 43
Correct Answer: 43
QID : 728 - If j < k, l > k , k < i , which of the following must be true?
I. j < l
II. i > j

Options:
1) Both I and II
2) Only II
3) Neither I nor II
4) Only I
Correct Answer: Both I and II
QID : 729 - The weights of five boxes are 30, 40, 50, 70 & 90 kilograms. Which of the following cannot be the total weight, in kilograms, of any combination of these boxes?

Options:
1) 210

2) 220

Downloaded From :http://sscportal.in/ Courtesy : SSC

Downloaded From : http://sscportal.in/

3) 200

4) 190
Correct Answer: 220
QID : 730 - If the letters H, C, R, A, I, Y & T are numbered 1, 2, 3, 4, 5, 6 & 7 respectively. Select that combination of numbers so that letters arranged accordingly, form a meaningful word.

Options:
1) 1524673
2) 3167245
3) 3526417
4) 2143576
Correct Answer: 2143576
QID : 731 - If ANTIQUES is coded as DQWLTXHV, then how will FOX be coded as?

Options:
1) IRA

2) IKM

3) KLP

4) SDC
Correct Answer: IRA
QID : 732 - In a certain code language, 426 means 'board is black', 213 means 'chalk is white', 523 means 'black or white'. Find the code for 'or'.

Options:
1) 8

2) 1

3) 3

Downloaded From : http://sscportal.in/ Courtesy : SSC

Downloaded From :http://sscportal.in/

4) 5
Correct Answer: 5
QID : 733 - In a certain code language, '+' represents 'x', '-' represents '+', 'x' represents '÷' and '÷' represents '-'. Find out the answer to the following question.

0.125 + 32 - 54 x 3 = ?

Options:
1) 22
2) -14
3) 22
4) 4
Correct Answer: 22
QID : 734 - If A % B means A is mother of B, A & B means A is father of B and if A $ B means A is daughter of B, then what does P % Q $ R & S mean?

Options:
1) S is brother of P
2) P is mother of S
3) S is aunt of P
4) S is mother of P
Correct Answer: P is mother of S
QID : 735 - If 97%61 = 7, 64%52 = 5 then find the value of 92%65 = ?

Options:
1) 5

2) 6

3) 9

4) 8
Correct Answer: 8
QID : 736 - Which of the following words follows the trend of the given list?
Animate, Aerate, Caste, Setup, Items, ?

Downloaded From :http://sscportal.in/ Courtesy : SSC

Downloaded From : http://sscportal.in/

Options:
1) Attack

2) Batch

3) Tough

4) Cutter
Correct Answer: Tough
QID : 737 - Which of the following terms follows the trend of the given list?
OUO, OOUOO, OOOUOOO, ?

Options:
1) OOOOUOOO

2) OOOOUOOOO

3) OOOUOOOO

4) OOOUUOOO
Correct Answer: OOOOUOOOO
QID : 738 - A man walks 7 km North, then turns West and walks 3 km, then turns South and walks 7 km, then turns to his right and walks 5 kms. Where is he now with reference to his starting position?

Options:
1) 2 km to the West of the starting point.
2) 8 km to the East of the starting point.
3) 8 km to the West of the starting point.
4) 2 km to the East of the starting point.
Correct Answer: 8 km to the West of the starting point.
QID : 739 - Two women start walking from the same point. Woman A walks 3 m West. Then she turns to her left and walks 10 m, then she turns to her left again and walks 9 m. At the same time, B has walked 6 m East, then she turns to her right and walks 2 m. Where is B now with respect to the position of A?

Downloaded From : http://sscportal.in/ Courtesy : SSC

SSC CHSL(10+2) परीक्षा अध्ययन सामग्री

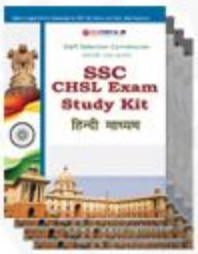

- 100% CHSL Exam Syllabus Covered
- 5 Books, 900+ Pages
- 2500+ MCQs
- 1 Year Current Affairs (PDF Copy)
- Support & Guidance

50% OFF

~~₹ 4,000/-~~

₹ 1,999/-

FREE SHIPPING

for Exam Help Call Us at: +91 8800734161

SSCPORTAL.IN

आप क्या प्राप्त करेंगे?

- माध्यमः हिन्दी
- 100 प्रतिशत पाठयक्रम
- 900 से अधिक पृष्ठ
- 2500 से अधिक वस्तुनिष्ठ प्रश्न
- कुल 5 पुस्तिकायें
- अध्यायवार M.C.Q
- गणित एवं तार्किक क्षमता को हल करने की सरल विधि
- 5 अभ्यास प्रश्न पत्र (PDF Copy)
- हमारे विशेषज्ञों द्वारा मार्गदर्शन और सहायता

Price of the Kit:

~~Rs. 4,200~~

Rs. 1,999/-

(Limited time Offer)

Buy Online

VISA Maestro MasterCard RuPay

Net Banking

Order Online (100% Safe)

Click here for Other Payment Options (Cash/NEFT/etc)

FOR MORE DETAILS CLICK HERE

50% OFF

Downloaded From :http://sscportal.in/

Options:
1) B is 12 m to the North of A
2) B is 8 m to the North of A
3) B is 8 m to the South of A
4) B is 12 m to the South of A
Correct Answer: B is 8 m to the North of A
QID : 740 - In the question two statements are given, followed by two conclusions, I and II. You have to consider the statements to be true even if it seems to be at variance from commonly known facts. You have to decide which of the given conclusions, if any, follows from the given statements.

Statement 1 : All bridges are bricks.
Statement 2 : No Stones are bridges.

Conclusion I : Some bricks are stones. Conclusion II : Some stones are bridges.

Options:
1) Only conclusion I follows
2) Only conclusion II follows
3) Neither I nor II follows
4) Either I or II follows
Correct Answer: Neither I nor II follows
QID : 741 - In the question a statement is given, followed by two arguments, I and II. You have to consider the statement to be true even if it seems to be at variance from commonly known facts. You have to decide which of the given arguments, if any, is a strong argument.

Statement : Should cameras be installed in public school class-rooms to monitor teachers?

Argument I : No, This will violate privacy norms.
Argument II : Yes, This will make teachers more accountable, increasing their productivity.

Options:

Downloaded From :http://sscportal.in/ Courtesy : SSC

Downloaded From :http://sscportal.in/

1) if only argument I is strong.
2) if neither I nor II is strong.
3) If both I and II are strong.
4) if only argument II is strong.
Correct Answer: if only argument II is strong.

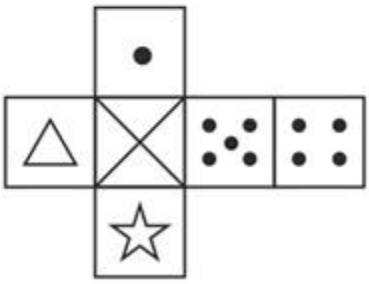

QID : 742 -

Which of the following cube in the answer figure cannot be made based on the unfolded cube in the question figure?

निम्नलिखित उत्तर आकृति में से कौन सा घन दिए गए प्रश्न आकृति में से खुले घन से बनाया नहीं जा सकता?

Options:

1)

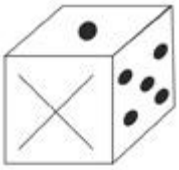

2)

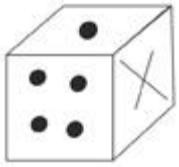

3)

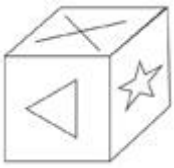

Downloaded From :http://sscportal.in/ Courtesy : SSC

Downloaded From :http://sscportal.in/

4)

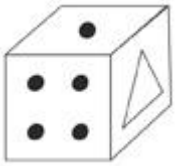

Correct Answer:

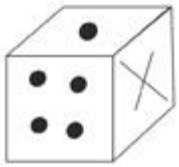

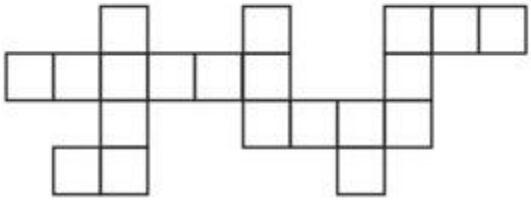

QID : 743 -

Which of the following answer figure patterns can be combined to make the question figure?

निम्नलिखित उत्तर आकृति में से कौन से प्रतिरूपों को जोड़कर दिए गए प्रश्न आकृति को बनाया जा सकता है?

Options:

1)

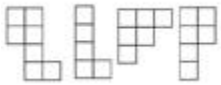

2)

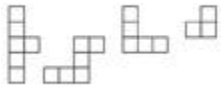

3)

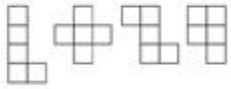

4)

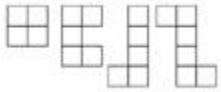

Downloaded From :http://sscportal.in/ Courtesy : SSC

Downloaded From : http://sscportal.in/

Correct Answer:

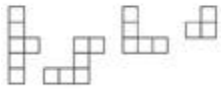

QID : 744 - Which of the following diagrams represent the relationship between Actors, Actresses and Producers?

Options:

1)

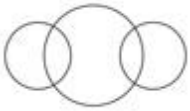

2)

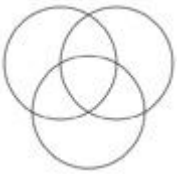

3)

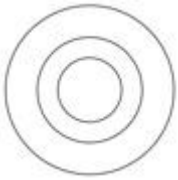

4)

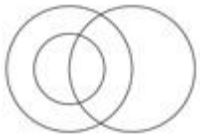

Correct Answer:

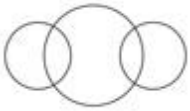

Downloaded From : http://sscportal.in/ Courtesy : SSC

Downloaded From : http://sscportal.in/

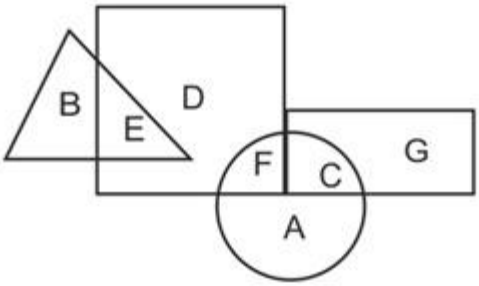

QID : 745 -

In the following figure, square represents men, triangle represents judo players, circle represents karate players and rectangle represents women. Which set of letters represents men who are karate players and Judo players who are not men?

निम्नलिखित आकृत में वर्ग पुरुषों को दर्शाता है, त्रिकोण जूडो खिलाड़ियों को दर्शाता है, वृत्त कराटे खिलाड़ियों को दर्शाता है और आयत महिलाओं को दर्शाता है। वर्णों का कौन सा समूह पुरुषों को दर्शाता है जो कराटे खिलाडी हैं और जूडो खिलाडी जो पुरुष नहीं हैं?

Options:

1) B and C

2) E and F

3) E and B

4) B and F

Correct Answer: B and F

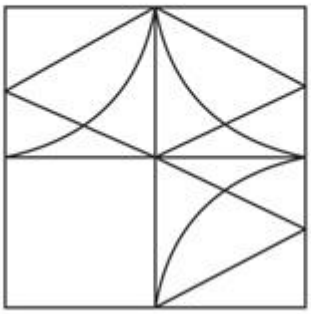

QID : 746 -

Which answer figure will complete the pattern in the question figure?

निम्नलिखित में से कौन-सी उत्तर आकृति प्रश्न आकृति के प्रतिरूप को पूरा करेगी?

Options:

1)

Downloaded From : http://sscportal.in/ Courtesy : SSC

SSC Constable (GD) Exam Study Kit

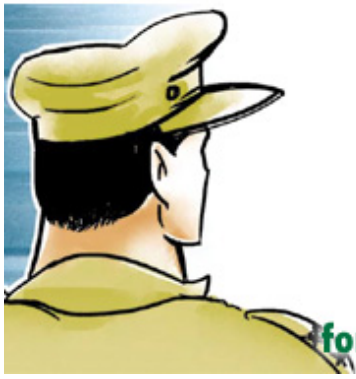

- 100% Written Exam Syllabus
- 700+ Pages, Printed Books
- 1500 MCQ, 8 Books
- Practice Question Papers
- 1 Year Current Affairs

50% OFF

~~₹ 3,200/-~~

₹ 1599/-

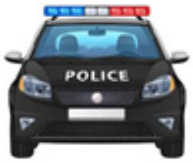

100% SAFE

for Exam Help Call Us at: +91 8800734161

IAS EXAM PORTAL

What you will get:

- 100% Syllabus Covered
- 8 Booklets
- 700+ Pages
- Five Practice Papers
- One Year Current Affairs
- Current Affairs for Exam
- Guidance & Support from Our Experts

Price of the Kit:

~~Rs. 3,200~~

Rs. 1,599/-

(Limited time Offer)

Buy Online

VISA Maestro MasterCard RuPay

Net Banking

Order Online (100% Safe)

Click here for Other Payment Options (Cash/NEFT/etc)

FOR MORE DETAILS CLICK HERE

50% OFF

Downloaded From :http://sscportal.in/

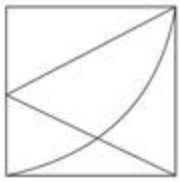

2)

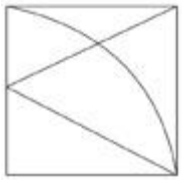

3)

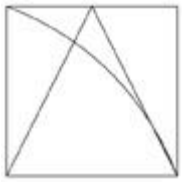

4)

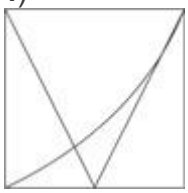

Correct Answer:

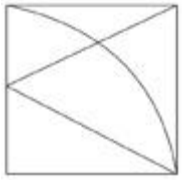

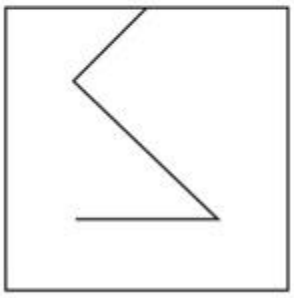

QID : 747 -

From the given answer figures, select the one in which the question figure is hidden/embedded.

दी गई उत्तर आकृतियों में से उस आकृति को चुनिए जिसमें प्रश्न आकृति निहित है|

Downloaded From :http://sscportal.in/ Courtesy : SSC

Downloaded From :http://sscportal.in/

Options:

1)

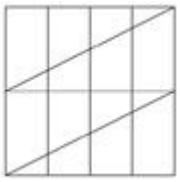

2)

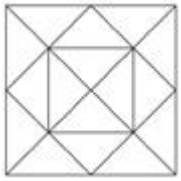

3)

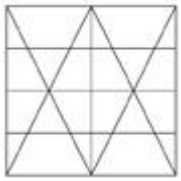

4)

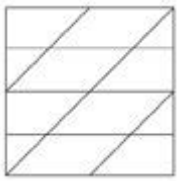

Correct Answer:

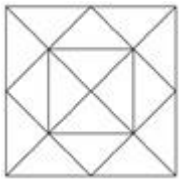

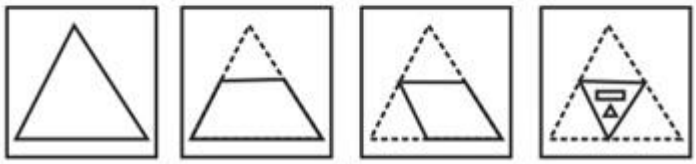

QID : 748 -

A piece of paper is folded and punched as shown below in the question figures. From the given answer figures, indicate how it will appear when opened.

प्रश्न आकृतियों में दिखाए अनुसार कागज को मोड़कर उसमें छेद करने तथा खोलने के बाद वह किस उत्तर आकृति जैसा दिखाई देगा?

Downloaded From :http://sscportal.in/ Courtesy : SSC

Downloaded From :http://sscportal.in/

Options:

1)

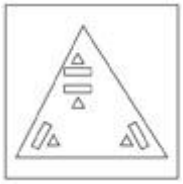

2)

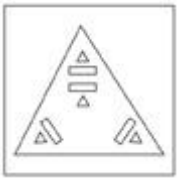

3)

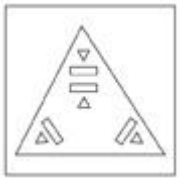

4)

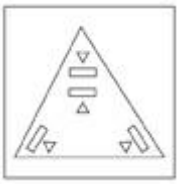

Correct Answer:

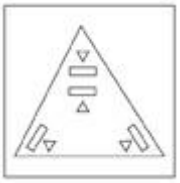

Downloaded From :http://sscportal.in/ Courtesy : SSC

Downloaded From :http://sscportal.in/

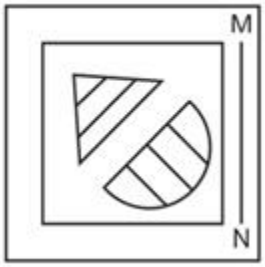

QID : 749 -

If a mirror is placed on the line MN, then which of the answer figures is the right image of the given figure?

यदि एक दर्पण को MN रेखा पर रखा जाए तो दी गई उत्तर आकृतियों में से कौन-सी आकृति प्रशन आकृति का सही प्रतिबिम्ब होगी?

Options:

1)

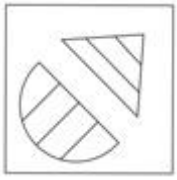

2)

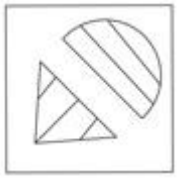

3)

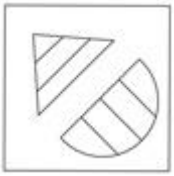

4)

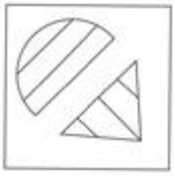

Downloaded From :http://sscportal.in/ Courtesy : SSC

Downloaded From :http://sscportal.in/

Correct Answer:

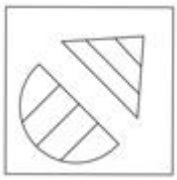

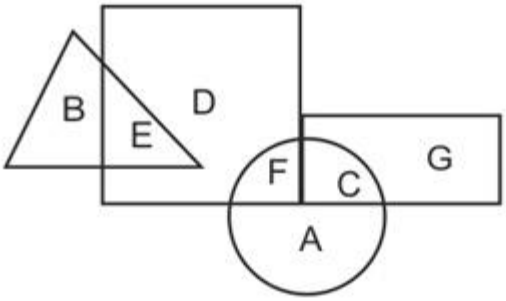

QID : 750 -

In the following figure, square represents men, triangle represents judo players, circle represents karate players and rectangle represents women. Which set of letters represents men who are karate players and Judo players who are not men?

निम्नलिखित आकृत में वर्ग पुरुषों को दर्शाता है, त्रिकोण जूडो खिलाड़ियों को दर्शाता है, वृत्त कराटे खिलाड़ियों को दर्शाता है और आयत महिलाओं को दर्शाता है। वर्णों का कौन सा समूह पुरुषों को दर्शाता है जो कराटे खिलाडी हैं और जूडो खिलाडी जो पुरुष नहीं हैं?

Options:

1) 21,24,89,77,20

2) 01,34,22,10,75

3) 40,31,41,68,01

4) 24,20,40,31,76

Correct Answer: 24,20,40,31,76

Downloaded From :http://sscportal.in/ Courtesy : SSC

CGL EXAM

Combined Graduate Level Examination

SSC EXAMS
PRINTED STUDY NOTES

Study Material for SSC CGL (Tier-1) Examination	English	CLICK HERE
Study Kit for SSC CGL (Tier-2) Exam	English	CLICK HERE
Study Kit for SSC CHSL (10+2) Examination	English	CLICK HERE
Study Kit for SSC Stenographers (Grade 'C' & 'D')	English	CLICK HERE
Study Kit for Multitasking (Non-Technical) - MTS	English	CLICK HERE
Study Kit for SSC Constables (GD) Exam	English	CLICK HERE
Study Kit For SSC Sub-Inspectors in Delhi Police, CAPFs, CISF	English	CLICK HERE
Study Kit for SSC Junior Engineer Exam (Paper-1)	English	CLICK HERE
IAS EXAMS STUDY MATERIALS		
Study Kit for IAS (Pre) GENERAL STUDIES Paper-1 (GS)	English	CLICK HERE
Study Kit for IAS (Pre) CSAT Paper-2(Aptitude)	English	CLICK HERE
सामान्य अध्ययन (GS) प्रारंभिक परीक्षा (Pre) पेपर-1	हिन्दी	CLICK HERE
आई. ए. एस. (सी-सैट) प्रांरभिक परीक्षा पेपर -2	हिन्दी	CLICK HERE
Gist of NCERT Study Kit For UPSC Exams	English	CLICK HERE
यूपीएससी परीक्षा के लिए एनसीईआरटी अध्ययन सामग्री	हिन्दी	CLICK HERE