Downloaded From : http://sscportal.in/

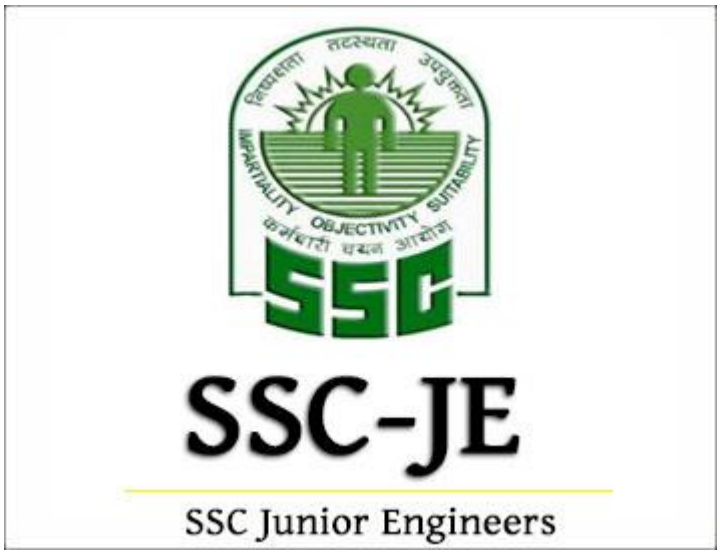

(Paper) SSC Junior Engineers (JE) Exam - 2016 "held on 02 March 2017" Afternoon Shift (General Intelligence & Reasoning)

QID : 301 - Select the related word/letters/number from the given alternatives.

Red : Colour :: French : ?

Options:

1) foreign

2) language

3) European

4) Country

Correct Answer: language

QID : 302 - Select the related word/letters/number from the given alternatives.

Chips : Potatoes :: Soda : ?

Options:

1) Fizz

2) Bottle

3) Lemon

4) Water

Correct Answer: Water

QID : 303 - Select the related word/letters/number from the given alternatives.

Quadrilateral : Four :: ?

Downloaded From : http://sscportal.in/ Courtesy : SSC

Downloaded From : http://sscportal.in/

Options:

1) Cylinder : Circle

2) Cube : Square

3) Triangle : 180

4) Hexagon : Six

Correct Answer: Hexagon : Six

QID : 304 - Select the related word/letters/number from the given alternatives.

FGI : HIK :: STV : ?

Options:

1) UVW

2) VWY

3) XYZ

4) UVX

Correct Answer: UVX

QID : 305 - Select the related word/letters/number from the given alternatives.

Dream : Area :: Frame : ?

Options:

1) Farmer

2) Ear

3) Fare

4) Freer

Correct Answer: Fare

QID : 306 - Select the related word/letters/number from the given alternatives.

Brine : Inert :: Beware : ?

Options:

1) Arenas

2) Declare

3) Spare

4) Area

Correct Answer: Arenas

QID : 307 - Select the related word/letters/number from the given alternatives.

169 : 13 :: 225 : ?

Options:

1) 22

Downloaded From : http://sscportal.in/ Courtesy : SSC

Downloaded From : http://sscportal.in/

2) 25

3) 20

4) 15

Correct Answer: 15

QID : 308 - Select the related word/letters/number from the given alternatives.

159 : 840 :: 345 : ?

Options:

1) 654

2) 765

3) 876

4) 987

Correct Answer: 654

QID : 309 - Select the related word/letters/number from the given alternatives.

761 : 928 :: 651 : ?

Options:

1) 765

2) 753

3) 807

4) 951

Correct Answer: 807

QID : 310 - Select the odd word/letters/number/word pair/number pair from the given alternatives.

Options:

1) kilometres

2) feet

3) grams

4) micrometers

Correct Answer: grams

QID : 311 - Select the odd word/letters/number/word pair/number pair from the given alternatives.

Options:

1) pros and cons

2) dead or alive

3) null and void

4) sooner or later

Downloaded From : http://sscportal.in/ Courtesy : SSC

Downloaded From : http://sscportal.in/

Correct Answer: null and void

QID : 312 - Select the odd word/letters/number/word pair/number pair from the given alternatives.

Options:

1) Crayon and Marker

2) Pen and Eraser

3) Book and Diary

4) Pen and Marker

Correct Answer: Book and Diary

QID : 313 - Select the odd word/letters/number/word pair/number pair from the given alternatives.

Options:

1) OU

2) YC

3) IA

4) EO

Correct Answer: YC

QID : 314 - Select the odd word/letters/number/word pair/number pair from the given alternatives.

Options:

1) Cuisine

2) Business

3) Disinterested

4) Noisiness

Correct Answer: Business

QID : 315 - Select the odd word/letters/number/word pair/number pair from the given alternatives.

Options:

1) DRGK

2) WMUI

3) OHAU

4) XHTV

Correct Answer: DRGK

QID : 316 - Select the odd word/letters/number/word pair/number pair from the given alternatives.

Options:

1) 7531

2) 2468

3) 9753

4) 8642

Downloaded From : http://sscportal.in/ Courtesy : SSC

Downloaded From : http://sscportal.in/

Correct Answer: 2468

QID : 317 - Select the odd word/letters/number/word pair/number pair from the given alternatives.

Options:

1) 15

2) 25

3) 53

4) 45

Correct Answer: 53

QID : 318 - Select the odd word/letters/number/word pair/number pair from the given alternatives.

Options:

1) 108, 132

2) 114, 156

3) 136, 152

4) 120, 138

Correct Answer: 136, 152

QID : 319 - In the given series one word/one term/one number is missing. Select the correct alternative from the given ones that will complete the series.

Cremation, Accolade, Maestro, Chrome, ?

Options:

1) Very

2) Zebra

3) Virtual

4) Time

Correct Answer: Zebra

QID : 320 - In the given series one word/one term/one number is missing. Select the correct alternative from the given ones that will complete the series.

Toxic, Icon, Onto, Tomorrow,?

Options:

1) Owl

2) Wet

3) Rat

4) Borrow

Correct Answer: Owl

Downloaded From : http://sscportal.in/ Courtesy : SSC

Downloaded From : http://sscportal.in/

QID : 321 - In the given series one word/one term/one number is missing. Select the correct alternative from the given ones that will complete the series.
age, dire, genre, stumpy, ?

Options:
1) splayed
2) secretes
3) preacher
4) shooed
Correct Answer: splayed
QID : 322 - In the given series one word/one term/one number is missing. Select the correct alternative from the given ones that will complete the series.

L, J, H, F, ?

Options:
1) E
2) G
3) D
4) I
Correct Answer: D
QID : 323 - In the given series one word/one term/one number is missing. Select the correct alternative from the given ones that will complete the series.
eca, fdb, gec, hfd, ?

Options:
1) ige
2) ieg
3) gei
4) egi
Correct Answer: ige
QID : 324 - In the given series one word/one term/one number is missing. Select the correct alternative from the given ones that will complete the series.
XXXXOXO, XXXXOOX, XXXXOOX, XXXOXOX, ?

Options:
1) XOXXOXX
2) XXXXOXO
3) XXXXOOX
4) XXOXXOX

Downloaded From : http://sscportal.in/ Courtesy : SSC

Downloaded From : http://sscportal.in/

Correct Answer: XXOXXOX

QID : 325 - In the given series one word/one term/one number is missing. Select the correct alternative from the given ones that will complete the series.

-2, 1, 5, ?, 16

Options:

1) 9

2) 10

3) 11

4) 13

Correct Answer: 10

QID : 326 - In the given series one word/one term/one number is missing. Select the correct alternative from the given ones that will complete the series.

-10/3, ?, -2/3, 2/3, 2

Options:

1) -2

2) 2

3) -1/3

4) 1/3

Correct Answer: -2

QID : 327 - In the given series one word/one term/one number is missing. Select the correct alternative from the given ones that will complete the series.

23, 29, ?, 37, 41

Options:

1) 30

2) 33

3) 31

4) 35

Correct Answer: 31

QID : 328 - If a < b, d > c and a < d, which of the following is true?

I. b < c

II. c > a

Options:

1) Only I

2) Neither I nor II

Downloaded From : http://sscportal.in/ Courtesy : SSC

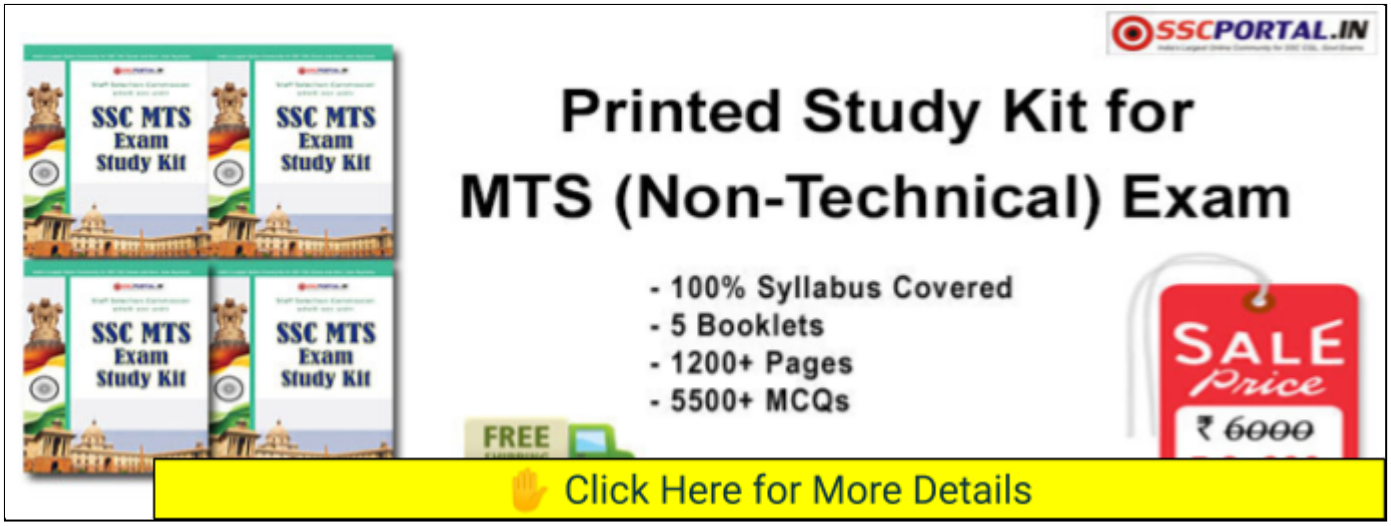

What you will get:

- 100% Syllabus Covered
- 5 Booklets
- 1,200+ Pages
- 5,600+ MCQs
- Five Practice Papers
- One Year Current Affairs
- Guidance & Support from Our Experts

Price of the Kit:

~~Rs. 6,000~~

Rs. 2,999/-

(Limited time Offer)

Buy Online

VISA Maestro MasterCard RuPay

Net Banking

50% OFF

CLICK HERE

FOR MORE DETAILS CLICK HERE

Order Online (100% Safe)

Downloaded From : http://sscportal.in/

3) Only II

4) Both I and II

Correct Answer: Neither I nor II

QID : 329 - The weights of five boxes are 10, 30, 40, 70 & 70 kilograms. Which of the following cannot be the total weight (in kilograms) of any combination of these boxes?

Options:

1) 190

2) 180

3) 210

4) 200

Correct Answer: 200

QID : 330 - If the letters Q, B, T, A, U, E & N are numbered 1, 2, 3, 4, 5, 6 & 7 respectively. Select that combination of numbers so that letters arranged accordingly, form a meaningful word.

Options:

1) 5617312

2) 5447134

3) 2471563

4) 3242637

Correct Answer: 2471563

QID : 331 - If PROXIMAL is coded as KILCRNZO, then how will WHY be coded as?

Options:

1) DSB

2) EDC

3) CDE

4) BNM

Correct Answer: DSB

QID : 332 - In a certain code language, 531 means 'boy is shy', 346 means 'girl is bold', 256 means 'shy or bold'. Find the code for 'or'.

Options:

1) 1

2) 2

3) 3

4) 5

Correct Answer: 2

Downloaded From : http://sscportal.in/ Courtesy : SSC

Downloaded From : http://sscportal.in/

QID : 333 - In a certain code language, '+' represents 'x', '-' represents '+', 'x' represents '÷' and '÷' represents '-'. Find out the answer to the following question.
0.1 + 500 - 240 x 6 = ?

Options:
1) 90
2) 10
3) 1.25
4) 108
Correct Answer: 90
QID : 334 - If A @ B means A is father of B, A # B means A is sister of B and A ! B means A is son of B, then what does E @ F ! G # H mean, if H is a male?

Options:
1) H is brother of E
2) H is father of E
3) H is son of E
4) H is E's wife's brother
Correct Answer: H is E's wife's brother
QID : 335 - If 45@23 = 14, 76@22 = 17, then find the value of 55@10 = ?
Options:
1) 8
2) 11
3) 15
4) 5
Correct Answer: 11
QID : 336 - Which of the following words follow the trend of the given list?
Zonal, Tzars, Wizen, Seize, Waltz, ?

Options:
1) Unitize
2) Ablaze
3) Azure
4) Sanza
Correct Answer: Unitize
QID : 337 - Which of the following terms follows the trend of the given list?
ABC, BCAB, CABCA, _____.

Downloaded From : http://sscportal.in/ Courtesy : SSC

Downloaded From : http://sscportal.in/

Options:

1) BCABCA

2) CABCAB

3) ABCCBA

4) ABCABC

Correct Answer: ABCABC

QID : 338 - A girl walks 3 km East starting from her home. She then turns South and walks 2 km, then she turns West and walks 7 km, then she turns to her right and walks 2 km. Where is she now from her starting position?

Options:

1) 10 km to the West from her home.

2) 4 km to the East from her home.

3) 10 km to the East from her home.

4) 4 km to the West from her home.

Correct Answer: 4 km to the West from her home.

QID : 339 - A is standing 6 m to the East of B. A walks 9 m South, then turns to his right and walks 7 m. At the same time, B has walked 3 m West, then he turned South and walked 9 m, then he turned to his left and walked 5 m. Where is B now with respect to the position of A?

Options:

1) B is 12 m to the East of A

2) B is 3 m to the West of A

3) B is 3 m to the East of A

4) B is 12 m to the West of A

Correct Answer: B is 3 m to the East of A

QID : 340 - In the question two statements are given, followed by two conclusions, I and II. You have to consider the statements to be true even if it seems to be at variance from commonly known facts. You have to decide which of the given conclusions, if any, follows from the mentioned statements.

Statement 1: All huts are made of mud.

Statement 2: Things made of mud are not b.

Conclusion I: All huts are b.

Conclusion II: Mud huts are not b.

Options:

1) Only conclusion I follows

2) Either I or II follows

3) Neither I nor II follows

4) Only conclusion II follows

Downloaded From : http://sscportal.in/ Courtesy : SSC

Downloaded From : http://sscportal.in/

Correct Answer: Only conclusion II follows

QID : 341 - In the question a statement is given, followed by two arguments, I and II. You have to consider the statement to be true even if it seems to be at variance from commonly known facts. You have to decide which of the given arguments, if any, is a b argument.

Statement : Should teachers be permitted to cane unruly children?

Argument I : No, this will teach them that physical violence is an acceptable means of social behaviour.

Argument II : Yes, children taught in a strict atmosphere are more successful.

Options:

1) only argument II is b

2) neither argument I nor II is b

3) both argument I and II are b

4) only argument I is b

Correct Answer: only argument I is b

QID : 342 -

Options:

1)

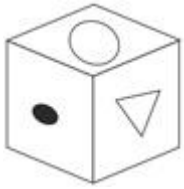

2)

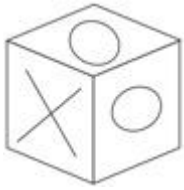

3)

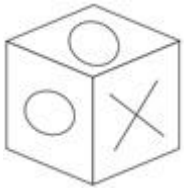

4)

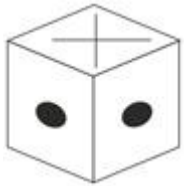

Downloaded From : http://sscportal.in/ Courtesy : SSC

Downloaded From : http://sscportal.in/

Correct Answer:

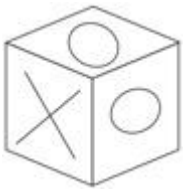

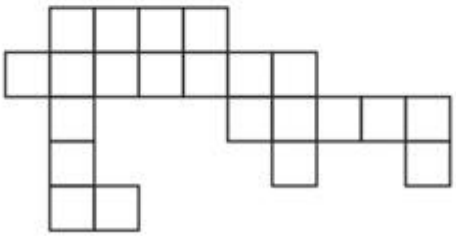

QID : 343 -

Which of the following answer figure patterns can be combined to make the question figure?

निम्नलिखित उत्तर आकृति में से कौन से प्रतिरूपों को जोड़कर दिए गए प्रश्न आकृति को बनाया जा सकता है?

Options:

1)

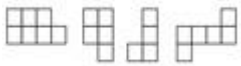

2)

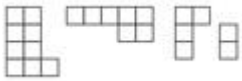

3)

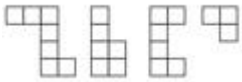

4)

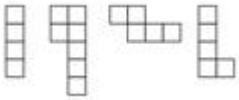

Correct Answer:

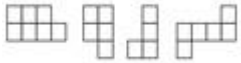

QID : 344 - Which of the following diagrams represent the relationship between Engineers, Software Engineers and Chemical Engineers?

Options:

1)

Downloaded From : http://sscportal.in/ Courtesy : SSC

Downloaded From : http://sscportal.in/

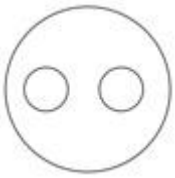

2)

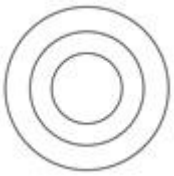

3)

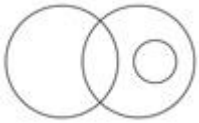

4)

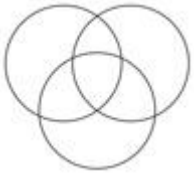

Correct Answer:

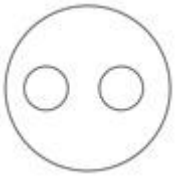

QID : 345 -

Options:

1) E, F and B

2) A, E and F

3) B, A and E

4) G, F and A

Correct Answer: G, F and A

QID : 346 -

Options:

1)

2)

Downloaded From : http://sscportal.in/ Courtesy : SSC

Downloaded From : http://sscportal.in/

3)

4)

Correct Answer:

QID : 347 -

Options:
1)

2)

3)

4)

Correct Answer:

QID : 348 -

Options:
1)

2)

3)

4)

Correct Answer:

Downloaded From : http://sscportal.in/ Courtesy : SSC

Downloaded From : http://sscportal.in/

QID : 349 -

Options:

1)

2)

3)

4)

Correct Answer:

QID : 350 -

Options:

1) 21,40,04,69,01

2) 12,13,41,55,69

3) 11,41,44,85,22

4) 31,01,65,58,41

Correct Answer: 11,41,44,85,22

Downloaded From : http://sscportal.in/ Courtesy : SSC

CGL EXAM

Combined Graduate Level Examination

SSC EXAMS
PRINTED STUDY NOTES

Study Material for SSC CGL (Tier-1) Examination	English	CLICK HERE
Study Kit for SSC CGL (Tier-2) Exam	English	CLICK HERE
Study Kit for SSC CHSL (10+2) Examination	English	CLICK HERE
Study Kit for SSC Stenographers (Grade 'C' & 'D')	English	CLICK HERE
Study Kit for Multitasking (Non-Technical) - MTS	English	CLICK HERE
Study Kit for SSC Constables (GD) Exam	English	CLICK HERE
Study Kit For SSC Sub-Inspectors in Delhi Police, CAPFs, CISF	English	CLICK HERE
Study Kit for SSC Junior Engineer Exam (Paper-1)	English	CLICK HERE
IAS EXAMS STUDY MATERIALS		
Study Kit for IAS (Pre) GENERAL STUDIES Paper-1 (GS)	English	CLICK HERE
Study Kit for IAS (Pre) CSAT Paper-2(Aptitude)	English	CLICK HERE
सामान्य अध्ययन (GS) प्रारंभिक परीक्षा (Pre) पेपर-1	हिन्दी	CLICK HERE
आई. ए. एस. (सी-सैट) प्रांरभिक परीक्षा पेपर -2	हिन्दी	CLICK HERE
Gist of NCERT Study Kit For UPSC Exams	English	CLICK HERE
यूपीएससी परीक्षा के लिए एनसीईआरटी अध्ययन सामग्री	हिन्दी	CLICK HERE