Downloaded From :http://sscportal.in/

SSC MTS
(Non-Technical)
Staff Selection Commission

SSC MTS 2017 RE-EXAM PAPER : Held on 21-SEPTEMBER-2017 Shift-2

::General Intelligence & Reasoning::

QID : 101 -

In the following question, select the number which can be placed at the sign of question mark (?) from the given alternatives.

निम्नलिखित प्रश्न में दिए गए विकल्पों में से प्रश्न चिह्न (?) के स्थान पर आने वाली संख्या को चुनिए।

8	2	4	14
7	6	5	18
4	2	5	?

1) 9
2) 10
3) 11
4) 12

Downloaded From :http://sscportal.in/ Courtesy : SSC

Downloaded From :http://sscportal.in/

Correct Answer: 11

QID : 102 -

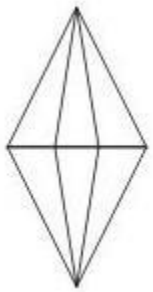

How many triangles are there in the given figure?

दी गई आकृति में कितने त्रिभुज हैं?

1) 8
2) 10
3) 12
4) 14

Correct Answer: 12

QID : 103 -

Downloaded From :http://sscportal.in/ Courtesy : SSC

Downloaded From :http://sscportal.in/

A word is represented by only one set of numbers as given in any one of the alternatives. The sets of numbers given in the alternatives are represented by two classes of alphabets as shown in the given two matrices. The columns and rows of **Matrix-I** are numbered from 0 to 4 and that of **Matrix-II** are numbered from 5 to 9. A letter from these matrices can be represented first by its row and next by its column, for example, **'C'** can be represented by 11, 67, etc., and **'T'** can be represented by 30, 66, etc. Similarly, you have to identify the set for the word **"TRADE"**.

एक शब्द केवल एक संख्या-समूह द्वारा दर्शाया गया है, जैसा कि विकल्पों में से किसी एक में दिया गया है। विकल्पों में दिए गए संख्या-समूह अक्षरों के दो वर्गों द्वारा दर्शाए गए हैं, जैसा कि दिए गए दो आव्यूहों में है। **आव्यूह-I** के स्तम्भ और पंक्ति की संख्या 0 से 4 है और **आव्यूह-II** की 5 से 9। इन आव्यूहों से एक अक्षर को पहले उसकी पंक्ति और बाद में स्तम्भ संख्या द्वारा दर्शाया जा सकता है। उदाहरण के लिए **'C'** को 11, 67, आदि द्वारा दर्शाया जा सकता है तथा **'T'** को 30, 66, आदि द्वारा दर्शाया जा सकता है। इसी तरह से आपको प्रश्न में दिए शब्द **"TRADE"** के लिए समूह को पहचानना है।

Matrix-I
आव्यूह-I

	0	1	2	3	4
0	A	K	S	Y	D
1	F	C	M	U	B
2	N	H	E	O	W
3	T	P	J	G	Q
4	X	V	R	L	I

Matrix-II
आव्यूह-II

	5	6	7	8	9
5	B	L	V	E	O
6	J	T	C	M	W
7	H	R	A	K	U
8	F	P	Z	I	S
9	D	N	X	G	Q

1) 30, 42, 01, 96, 58
2) 30, 76, 78, 04, 22
3) 66, 42, 00, 95, 58
4) 66, 77, 00, 95, 31

Correct Answer: 66, 42, 00, 95, 58

QID : 104 -

Downloaded From :http://sscportal.in/ Courtesy : SSC

Downloaded From :http://sscportal.in/

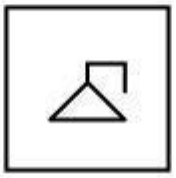

From the given answer figures, select the one in which the question figure is hidden/embedded.

दी गई उत्तर आकृतियों में से उस उत्तर आकृति को चुनिए जिस में प्रश्न आकृति निहित है।

1)

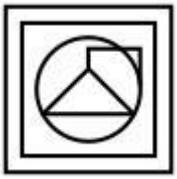

2)

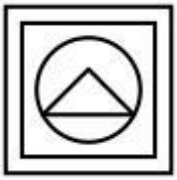

3)

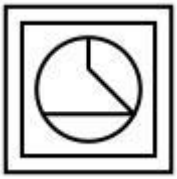

4)

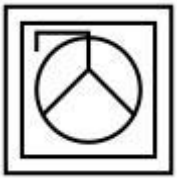

Correct Answer: 1

QID : 105 -

Downloaded From :http://sscportal.in/ Courtesy : SSC

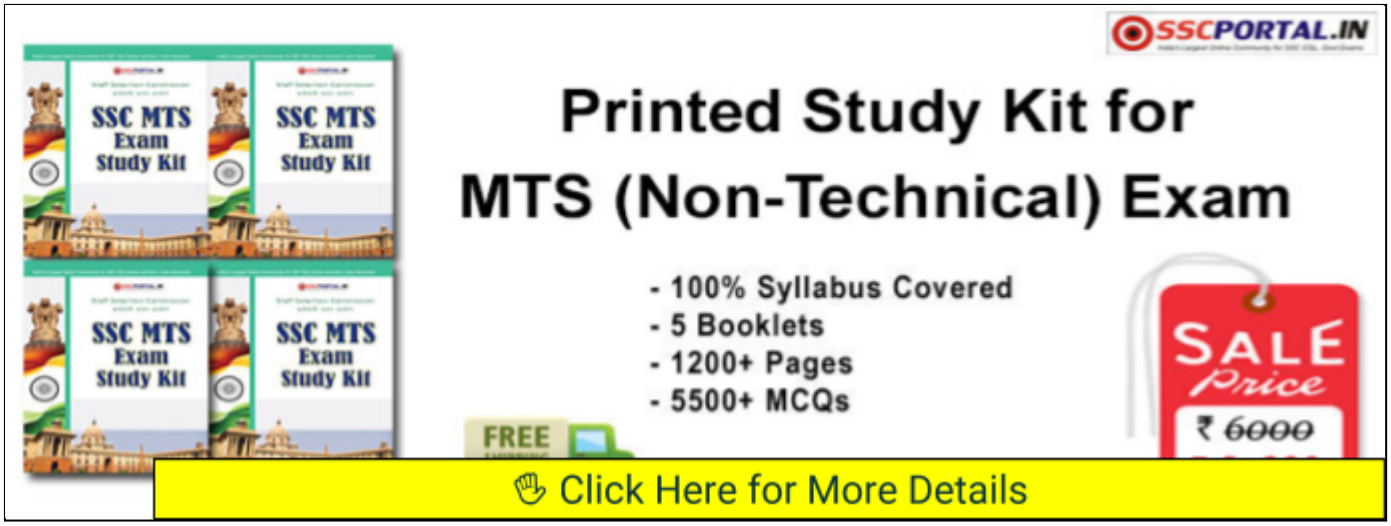

What you will get:

- 100% Syllabus Covered
- 5 Booklets
- 1,200+ Pages
- 5,600+ MCQs
- Five Practice Papers
- One Year Current Affairs
- Guidance & Support from Our Experts

Price of the Kit:

~~Rs. 6,000~~

Rs. 2,999/-

(Limited time Offer)

Buy Online

VISA Maestro MasterCard RuPay

Net Banking

FOR MORE DETAILS CLICK HERE

Order Online (100% Safe)

Click here for Other Payment Options (Cash/NEFT/etc)

50% OFF

CLICK HERE

Downloaded From :http://sscportal.in/

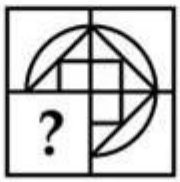

Which answer figure will complete the pattern in the question figure?

कौन सी उत्तर आकृति प्रश्न आकृति के प्रतिरूप को पूरा करेगी?

1)

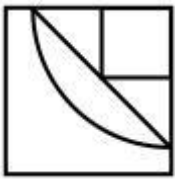

2)

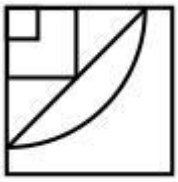

3)

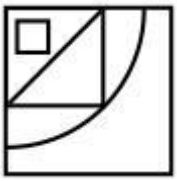

4)

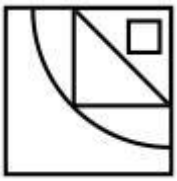

Correct Answer: 1

QID : 106 -

Downloaded From :http://sscportal.in/ Courtesy : SSC

Downloaded From :http://sscportal.in/

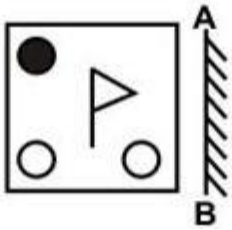

If a mirror is placed on the line AB, then which of the answer figures is the right image of the given figure?

यदि एक दर्पण को AB रेखा पर रखा जाए, तो दी गई उत्तर आकृतियों में से कौन सी आकृति प्रश्न आकृति की सही प्रतिबिम्ब होगी?

1)

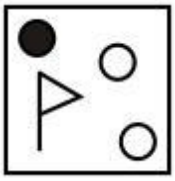

2)

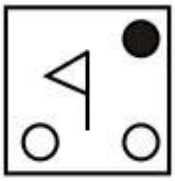

3)

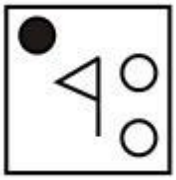

4)

Downloaded From :http://sscportal.in/ Courtesy : SSC

Downloaded From :http://sscportal.in/

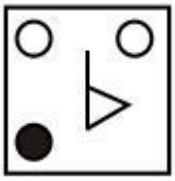

Correct Answer: 2

QID : 107 -

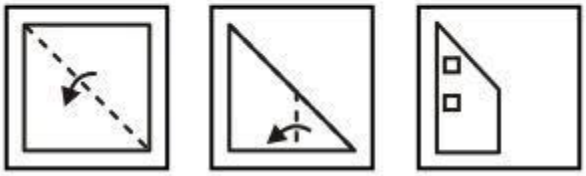

A piece of paper is folded and punched as shown below in the question figures. From the given answer figures, indicate how it will appear when opened?

नीचे के प्रश्न आकृतियों में दिखाए अनुसार कागज को मोड़कर छेदने तथा खोलने के बाद वह किस उत्तर आकृति जैसा दिखाई देगा?

1)

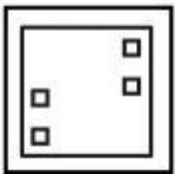

2)

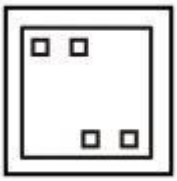

3)

Downloaded From :http://sscportal.in/ Courtesy : SSC

SSC Junior Engineer Exam Printed Study Kit

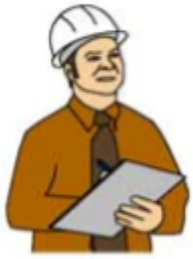

- 100% Syllabus Covered (Paper-1)
- 3 Books, 500+ Pages
- 2,000+ MCQs
- 5 Practice Tests (PDF Copy)
- 1 Year Current Affairs (PDF Copy)

50% OFF

~~₹ 3,000/-~~

₹ 1,499/-

FREE SHIPPING

Click Here for More Details

SSCPORTAL.IN

What you will get:

- 100% Syllabus Covered
- 5 Booklets (Paper-1)
- 520+ Pages
- 2,000+ MCQs
- Five Practice Papers
- One Year Current Affairs
- Guidance & Support from Our Experts

Price of the Kit:

~~Rs. 3,000~~

Rs. 1,499/-

(Limited time Offer)

Buy Online

VISA Maestro MasterCard RuPay

Net Banking

FOR MORE DETAILS CLICK HERE

Order Online (100% Safe)

Click here for Other Payment Options (Cash/NEFT/etc)

50% OFF

CLICK HERE

Downloaded From :http://sscportal.in/

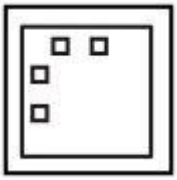

4)

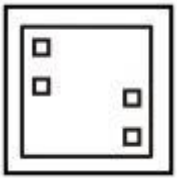

Correct Answer: 3

QID : 108 - If '+' means '÷', '÷' means '–', '–' means '×' and '×' means '+', then 24 + 12 ÷ 6 – 4 = ?

1) – 22
2) 22
3) – 29
4) 32

Correct Answer: – 22

QID : 109 - If 3 + 6 + 1 = 163 and 5 + 4 + 9 = 945, then 4 + 2 + 3 = ?

1) 432
2) 243
3) 234
4) 324

Correct Answer: 324

QID : 110 - Arrange the given words in the sequence in which they occur in the dictionary.

1. Crying
2. Crypt
3. Cooled
4. Cooking
5. Captain

1) 53421
2) 54312
3) 54132
4) 53412

Downloaded From :http://sscportal.in/ Courtesy : SSC

Downloaded From :http://sscportal.in/

Correct Answer: 54312

QID : 111 - In the following question,select the missing number from the given alternatives.

4, 8, 16, ?, 64, 128

1) 30
2) 28
3) 24
4) 32

Correct Answer: 32

QID : 112 - A series is given with one term missing. Select the correct alternative from the given ones that will complete the series.

TVU, WYX, ZBA, ?

1) DEC
2) DCE
3) CED
4) CDE

Correct Answer: CED

QID : 113 - In the following question, select the odd word pair from the given alternatives.

1) Tall : Short
2) Above : Top
3) Laugh : Cry
4) Fat : Thin

Correct Answer: Above : Top

QID : 114 - In the following question, select the odd number from the given alternatives.

1) 26
2) 64
3) 36
4) 144

Correct Answer: 26

QID : 115 - In the following question, select the odd letters from the given alternatives.

1) AC
2) PR

Downloaded From :http://sscportal.in/ Courtesy : SSC

Downloaded From :http://sscportal.in/

3) TU

4) JL

Correct Answer: TU

QID : 116 - Identify the diagram that best represents the relationship among the given classes.

Four wheelers, Jeep, Car

1)

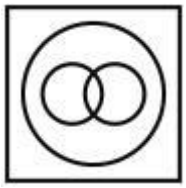

2)

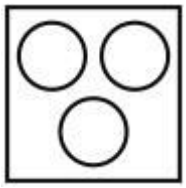

3)

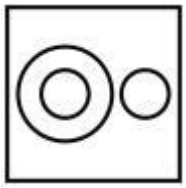

4)

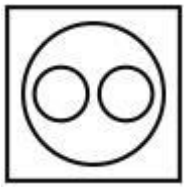

Correct Answer: 4

QID : 117 - In the following question, select the related word pair from the given alternatives.

Bird : Fly : : Fish : ?

1) Swim

2) Crawl

3) Running

4) Walking

Downloaded From :http://sscportal.in/ Courtesy : SSC

Downloaded From :http://sscportal.in/

Correct Answer: Swim

QID : 118 - In the following question, select the related number from the given alternatives.

4 : 16 : : 9 : ?

1) 64

2) 81

3) 72

4) 90

Correct Answer: 81

QID : 119 - In the following question, select the related letters from the given alternatives.

ACE : BEH : : BUS : ?

1) CWV

2) CWU

3) CXV

4) CWX

Correct Answer: CWV

QID : 120 - In the following question, select the word which cannot be formed using the letters of the given word.

HOWLINGS

1) WINS

2) HONS

3) SLIP

4) SING

Correct Answer: SLIP

QID : 121 - A walks 5 km toward west. He turns right and walks 10 km. He again turns right and walks 15 km. how far (in km) is he from his starting point?

1) $10\sqrt{2}$

2) $10\sqrt{3}$

3) 20

4) 10

Correct Answer: $10\sqrt{2}$

QID : 122 - A, B, C, D and E are standing in line facing north. C stands in the middle. B and E cannot stand with C. A is not standing to the right of C. Who is standing second from left end?

Downloaded From :http://sscportal.in/ Courtesy : SSC

Downloaded From : http://sscportal.in/

1) D
2) A
3) B
4) Cannot be determined

Correct Answer: A

QID : 123 - In the following question below are given some statements followed by some conclusions. Taking the given statements to be true even if they seem to be at variance from commonly known facts, read all the conclusions and then decide which of the given conclusion logically follows the given statements.

Statements:

I. All chairs are cups.
II. Some chairs are tables.

Conclusions:

I. Some tables are chairs.
II. Some tables are cups.

Options:

1) Only conclusion (I) follows.
2) Only conclusion (II) follows.
3) Both conclusion follow.
4) Neither conclusion (I) nor conclusion (II) follows.

Correct Answer: Both conclusion follow.

QID : 124 - In a certain code language, "STAMP" is written as "UVCOR". How is "PAPER" written in that code language?

1) RCRGT
2) RCRGU
3) RDRGT
4) RBRGT

Correct Answer: RCRGT

QID : 125 - In a certain code language, "PIN" is written as "78" and "SIN" is written as "84". How is "BIN" written in that code language?

1) 25
2) 50
3) 75
4) 30

Correct Answer: 50

Downloaded From : http://sscportal.in/ Courtesy : SSC

CGL EXAM

Combined Graduate Level Examination

SSC EXAMS
PRINTED STUDY NOTES

Study Material for SSC CGL (Tier-1) Examination	English	CLICK HERE
Study Kit for SSC CGL (Tier-2) Exam	English	CLICK HERE
Study Kit for SSC CHSL (10+2) Examination	English	CLICK HERE
Study Kit for SSC Stenographers (Grade 'C' & 'D')	English	CLICK HERE
Study Kit for Multitasking (Non-Technical) - MTS	English	CLICK HERE
Study Kit for SSC Constables (GD) Exam	English	CLICK HERE
Study Kit For SSC Sub-Inspectors in Delhi Police, CAPFs, CISF	English	CLICK HERE
Study Kit for SSC Junior Engineer Exam (Paper-1)	English	CLICK HERE
IAS EXAMS STUDY MATERIALS		
Study Kit for IAS (Pre) GENERAL STUDIES Paper-1 (GS)	English	CLICK HERE
Study Kit for IAS (Pre) CSAT Paper-2(Aptitude)	English	CLICK HERE
सामान्य अध्ययन (GS) प्रारंभिक परीक्षा (Pre) पेपर-1	हिन्दी	CLICK HERE
आई. ए. एस. (सी-सैट) प्रांरभिक परीक्षा पेपर -2	हिन्दी	CLICK HERE
Gist of NCERT Study Kit For UPSC Exams	English	CLICK HERE
यूपीएससी परीक्षा के लिए एनसीईआरटी अध्ययन सामग्री	हिन्दी	CLICK HERE