Downloaded From : http://sscportal.in

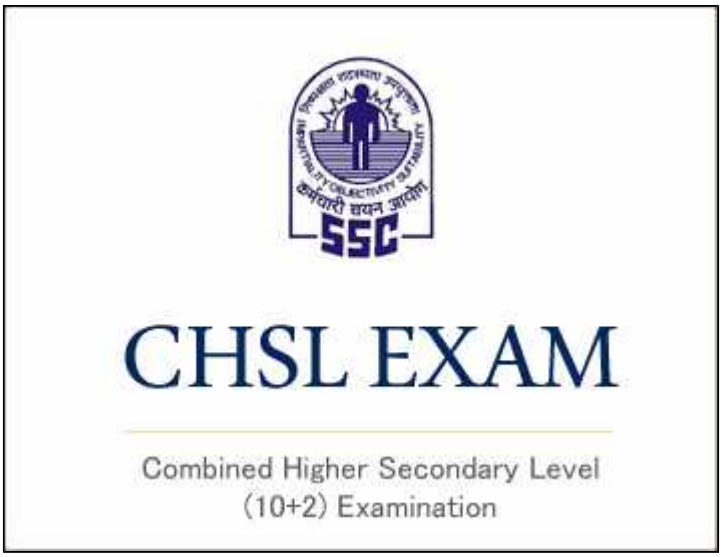

SSC CHSL (Tier - 1) Online Exam Paper - 2017 "held on 23 March 2018"

Morning Shift (Reasoning)

QID : 1 - In the following question, select the related word pair from the given alternatives.

Army : Soldier : : ? : ?

Options:

1) Troupe : Artist
2) Principal : School
3) Tyre : Car
4) Minister : Council

Correct Answer: Troupe : Artist

QID : 2 - In the following question, select the related number from the given alternatives.

354 : 351 : : 478 : ?

Options:

1) 481
2) 447
3) 475
4) 477

Downloaded From : http://sscportal.in COURTESY : SSC

Downloaded From : http://sscportal.in

Correct Answer: 475

QID : 3 - In the following question, select the related letter/letters from the given alternatives.

PTY : DHM : : SQZ : ?

Options:

1) IEO
2) GEN
3) GFN
4) IFP

Correct Answer: GEN

QID : 4 - In the following question, select the odd word pair from the given alternatives.

Options:

1) Table Tennis – Indoor
2) Cricket – Outdoor
3) Football – Outdoor
4) Indoor – Chess

Correct Answer: Indoor – Chess

QID : 5 - In the following question, four number pairs are given. The number on left side of (–) is related to the number on the right side of (–) with some Logic/Rule/Relation. Three are similar on basis of same Logic/Rule/Relation. Select the odd one out from the given alternatives.

Options:

1) 33 – 40
2) 31 – 38
3) 21 – 28
4) 23 – 28

Correct Answer: 23 – 28

QID : 6 - In the following question, select the odd letter/letters from the given alternatives.

Options:

1) IQY
2) CKT
3) EMU
4) HPX

Correct Answer: CKT

Downloaded From : http://sscportal.in COURTESY : SSC

Downloaded From : http://sscportal.in

QID : 7 - Arrange the given words in the sequence in which they occur in the dictionary.

1. Infect
2. Inferior
3. Indulge
4. Induce
5. Indirect

Options:

1) 52143
2) 12453
3) 54312
4) 14532

Correct Answer: 54312

QID : 8 - In the following question, select the missing number from the given series.

23, 28, 34, 41, 49, ?

Options:

1) 57
2) 59
3) 56
4) 58

Correct Answer: 58

QID : 9 - A series is given with one term missing. Select the correct alternative from the given ones that will complete the series.

AFMG, CHOI, EJQK, GLSM, ?

Options:

1) HMVP
2) IOUH
3) MOUP
4) INUO

Correct Answer: INUO

QID : 10 - Rahul is taller than Richa but not shorter than Mita. Mita and Mukesh are of same height. Rahul is shorter than Raju. Amongst the students, who is the second tallest?

Options:

1) Mita

Downloaded From : http://sscportal.in COURTESY : SSC

Downloaded From : http://sscportal.in

2) Rahul
3) Mukesh
4) Cannot be determined

Correct Answer: Cannot be determined

QID : 11 - From the given alternatives, select the word which CANNOT be formed using the letters of the given word.

Benevolent

Options:

1) Been
2) Nevin
3) Lent
4) Ben

Correct Answer: Nevin

QID : 12 - In a certain code language, “FLUTE” is written as “UOFGV”. How is “LAMPS” written in that code language?

Options:

1) ONKPT
2) OZNPS
3) OSNPZ
4) OZNKH

Correct Answer: OZNKH

QID : 13 - In a certain code language, '÷' represents '+', '-' represents 'x', '+' represents '÷' and 'x' represents '-'. Find out the answer to the following question.

6 x 20 ÷ 5 - 20 + 4 = ?

Options:

1) 11
2) 37
3) 14
4) 35

Correct Answer: 11

QID : 14 - The following equation is incorrect. Which two signs should be interchanged to correct the equation?

16 - 2 ÷ 40 + 4 x 18 = 40

Downloaded From : http://sscportal.in COURTESY : SSC

Downloaded From : http://sscportal.in

SSC CHSL (10+2) Printed Study Kit

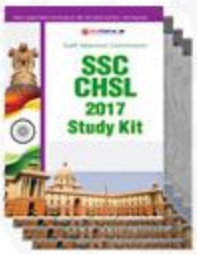

- 100% CHSL Exam Syllabus Covered
- 5 Books, 1000+ Pages
- 4500+ MCQs
- Solved Papers & Mock Tests (PDF Copy)
- 1 Year Current Affairs (PDF Copy)

50% OFF

~~₹ 4,000/-~~

₹ 1,999/-

FREE SHIPPING

for Exam Help Call Us at: +91 8800734161

SSCPORTAL.IN

What you will get:

- 100% CHSL Exam Syllabus Covered
- 5 Booklets
- More Than 1000+ Pages
- 4500+ MCQs
- Previous Solved Papers
- Current Affairs for Exam
- Guidance & Support from Our Experts

Price of the Kit:

~~Rs. 4,000~~

Rs. 1,999/-

(Limited time Offer)

Buy Online

VISA Maestro MasterCard RuPay

Net Banking

Order Online (100% Safe)

Click here for Other Payment Options (Cash/NEFT/etc)

FOR MORE DETAILS CLICK HERE

50% OFF

Downloaded From : http://sscportal.in COURTESY : SSC

Downloaded From : http://sscportal.in

Options:

1) ÷ and -
2) + and x
3) + and ÷
4) - and +

Correct Answer: ÷ and -

QID : 15 - If 1!9 = 20, 9!5 = 28 and 5!5 = 20, then find the value of 7!3 = ?

Options:

1) 20
2) 15
3) 22
4) 24

Correct Answer: 20

QID : 16 - Which of the following terms follows the trend of the given list?

PQPQPRRQ, PQPQRRPQ, PQPRRQPQ, PQRRPQPQ, PRRQPQPQ, _____.

Options:

1) PQPQPQRR
2) RRPQPQPQ
3) PQPQPRRQ
4) PQPQRRPQ

Correct Answer: RRPQPQPQ

QID : 17 - A cross-country race route starts and goes 2 km East, then there is a turn towards North where the route goes on for 10 km, then there is a turn towards East where the route goes on for 7 km, then there is a right turn from where the route goes on 10 km to reach the end. What is the position of the end with respect to that start?

Options:

1) 5 km East
2) 9 km West
3) 5 km West
4) 9 km East

Correct Answer: 9 km East

QID : 18 - In the question two statements are given, followed by two conclusions, I and II. You have to consider the statements to be true even if it seems to be at variance from commonly known facts. You have to decide which of the given conclusions, if any, follows from the given statements.

Downloaded From : http://sscportal.in COURTESY : SSC

Downloaded From : http://sscportal.in

Statement I: All chains are ropes
Statement II: Some links are chains

Conclusion I: Some ropes are links
Conclusion II: All links are ropes

Options:

1) Only conclusion I follows
2) Only conclusion II follows
3) Both conclusions I and II follow
4) Neither conclusion I nor conclusion II follows

Correct Answer: Only conclusion I follows

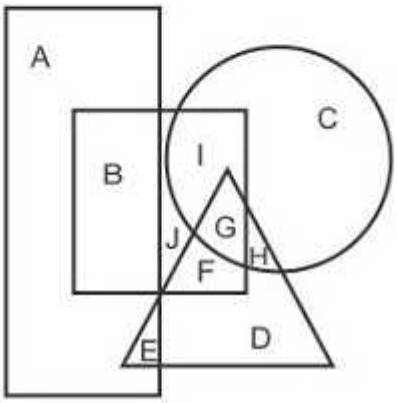

QID : 19 -

In the following figure, rectangle represents Paramedics, circle represents Athletes, triangle represents Poets and square represents Gymnasts. Which set of letters represents Gymnasts who are both Athletes as well as Poets?

निम्नलिखित आकृति में, आयत पराचिकित्सक को प्रदर्शित करता है, वृत्त एथलीट्स को प्रदर्शित करता है, त्रिभुज कवियों को प्रदर्शित करता है और वर्ग जिम्नास्ट्स को प्रदर्शित करता है। अक्षरों का कौन सा समूह उन जिम्नास्ट्स को प्रदर्शित करता है जो एथलीट्स और कवि दोनों है?

Options:

1) G
2) GH
3) IG
4) IGH

Downloaded From : http://sscportal.in COURTESY : SSC

Downloaded From : http://sscportal.in

Correct Answer: G

QID : 20 - A series is given with one term missing. Select the correct alternative from the given ones that will complete the series.

HAT, MFY, RKD, WPI, ?

Options:

1) YRK
2) AWO
3) AVM
4) BUN

Correct Answer: BUN

QID : 21 - In the following question, select the missing number from the given series.

669, 660, 651, 642, 633, ?

Options:

1) 622
2) 620
3) 624
4) 618

Correct Answer: 624

QID : 22 - In the following question, four groups of three numbers are given. In each group the second and third number are related to the first number by a Logic/Rule/Relation. Three are similar on basis of same Logic/Rule/Relation. Select the odd one out from the given alternatives.

Options:

1) (49, 45, 39)
2) (73, 68, 63)
3) (94, 89, 84)
4) (66, 61, 56)

Correct Answer: (49, 45, 39)

QID : 23 -

Downloaded From : http://sscportal.in COURTESY : SSC

Downloaded From : http://sscportal.in

SSC CHSL(10+2) परीक्षा अध्ययन सामग्री

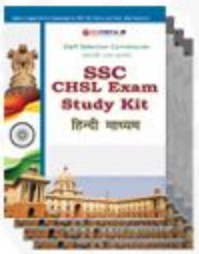

- 100% CHSL Exam Syllabus Covered
- 5 Books, 900+ Pages
- 2500+ MCQs
- 1 Year Current Affairs (PDF Copy)
- Support & Guidance

50% OFF

~~₹ 4,000/-~~

₹ 1,999/-

FREE SHIPPING

for Exam Help Call Us at: +91 8800734161

SSCPORTAL.IN

आप क्या प्राप्त करेंगे?

- माध्यमः हिन्दी
- 100 प्रतिशत पाठयक्रम
- 900 से अधिक पृष्ठ
- 2500 से अधिक वस्तुनिष्ठ प्रश्न
- कुल 5 पुस्तिकायें
- अध्यायवार M.C.Q
- गणित एवं तार्किक क्षमता को हल करने की सरल विधि
- 5 अभ्यास प्रश्न पत्र (PDF Copy)
- हमारे विशेषज्ञों द्वारा मार्गदर्शन और सहायता

Price of the Kit:

~~Rs. 4,200~~

Rs. 1,999/-

(Limited time Offer)

Buy Online

VISA Maestro MasterCard RuPay

Net Banking

Order Online (100% Safe)

Click here for Other Payment Options (Cash/NEFT/etc)

FOR MORE DETAILS CLICK HERE

50% OFF

Downloaded From : http://sscportal.in COURTESY : SSC

Downloaded From : http://sscportal.in

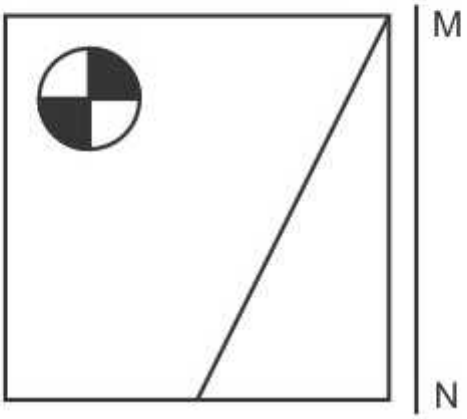

If a mirror is placed on the line MN, then which of the answer figures is the right image of the given figure?

यदि एक दर्पण को MN रेखा पर रखा जाए तो दी गयी उत्तर आकृतियों में से कौन-सी आकृति प्रश्न आकृति का सही प्रतिबिम्ब होगी?

Options:

1)

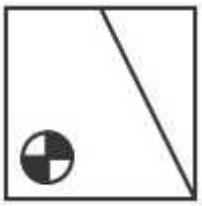

2)

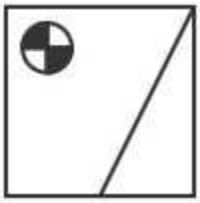

3)

Downloaded From : http://sscportal.in COURTESY : SSC

Downloaded From : http://sscportal.in

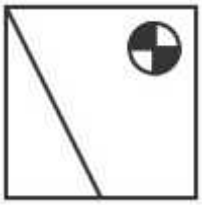

4)

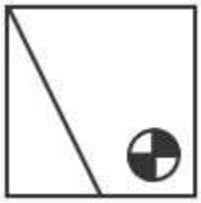

Correct Answer:

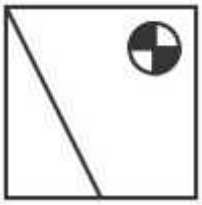

QID : 24 -

Downloaded From : http://sscportal.in COURTESY : SSC

Downloaded From : http://sscportal.in

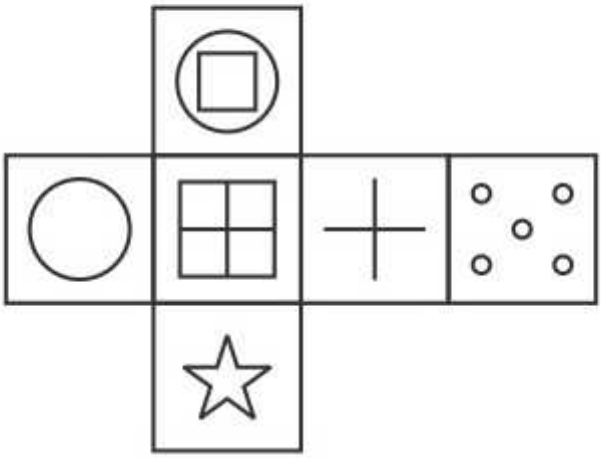

Which of the following cube in the answer figure cannot be made based on the unfolded cube in the question figure?

निम्नलिखित उत्तर आकृति में से कौन सा घन दिए गए प्रश्न आकृति में से खुले घन से बनाया नहीं जा सकता?

Options:

1)

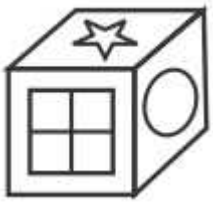

2)

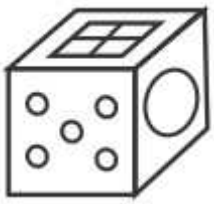

3)

Downloaded From : http://sscportal.in COURTESY : SSC

Downloaded From : http://sscportal.in

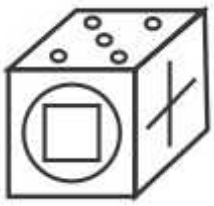

4)

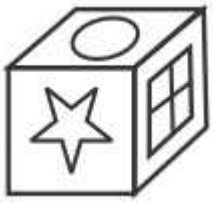

Correct Answer:

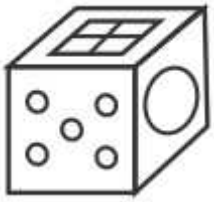

QID : 25 -

Downloaded From : http://sscportal.in COURTESY : SSC

Downloaded From : http://sscportal.in

A word is represented by only one set of numbers as given in any one of the alternatives. The sets of numbers given in the alternatives are represented by two classes of alphabets as shown in the given two matrices. The columns and rows of Matrix-I are numbered from 0 to 4 and that of Matrix-II are numbered from 5 to 9. A letter from these matrices can be represented first by its row and next by its column, for example 'C' can be represented by 30, 43 etc and 'S' can be represented by 86, 97 etc. Similarly, you have to identify the set for the word 'VOLT'.

एक शब्द केवल एक संख्या-समूह द्वारा दर्शाया गया है, जैसा कि विकल्पों में से किसी एक में दिया गया है। विकल्पों में दिए गए संख्या-समूह अक्षरों के दो वर्गों द्वारा दर्शाए गए हैं, जैसा कि दिए गए दो आव्यूहों में है। आव्यूह-I के स्तम्भ और पंक्ति की संख्या 0 से 4 और आव्यूह-II की 5 से 9 है। इन आव्यूहों से एक अक्षर को पहले उसकी पंक्ति और बाद में स्तम्भ संख्या द्वारा दर्शाया जा सकता है। उदहारण के लिए 'C' को 30, 43 आदि द्वारा दर्शाया जा सकता है तथा 'S' को 86, 97 आदि द्वारा दर्शाया जा सकता है। इसी तरह से आपको प्रश्न में दिए शब्द 'VOLT' के लिए समूह को पहचानना है।

Matrix I
आव्यूह - I

	0	1	2	3	4
0	A	F	B	I	M
1	F	C	J	C	B
2	B	G	F	F	F
3	C	L	E	J	B
4	K	A	M	C	E

Matrix II
आव्यूह - II

	5	6	7	8	9
5	V	U	X	Q	X
6	T	V	V	Q	X
7	W	Y	T	X	W
8	Z	S	N	Z	T
9	N	O	S	N	X

Options:

1) 67,96,31,65
2) 20,89,14,59
3) 43,58,31,65
4) 30,57,30,68

Correct Answer: 67,96,31,65

Downloaded From : http://sscportal.in COURTESY : SSC

Downloaded From : http://sscportal.in

CGL EXAM

Combined Graduate Level Examination

SSC EXAMS
PRINTED STUDY NOTES

Study Material for SSC CGL (Tier-1) Examination	English	CLICK HERE
Study Kit for SSC CGL (Tier-2) Exam	English	CLICK HERE
Study Kit for SSC CHSL (10+2) Examination	English	CLICK HERE
Study Kit for SSC Stenographers (Grade 'C' & 'D')	English	CLICK HERE
Study Kit for Multitasking (Non-Technical) - MTS	English	CLICK HERE
Study Kit for SSC Constables (GD) Exam	English	CLICK HERE
Study Kit For SSC Sub-Inspectors in Delhi Police, CAPFs, CISF	English	CLICK HERE
Study Kit for SSC Junior Engineer Exam (Paper-1)	English	CLICK HERE
IAS EXAMS STUDY MATERIALS		
Study Kit for IAS (Pre) GENERAL STUDIES Paper-1 (GS)	English	CLICK HERE
Study Kit for IAS (Pre) CSAT Paper-2(Aptitude)	English	CLICK HERE
सामान्य अध्ययन (GS) प्रारंभिक परीक्षा (Pre) पेपर-1	हिन्दी	CLICK HERE
आई. ए. एस. (सी-सैट) प्रारंभिक परीक्षा पेपर -2	हिन्दी	CLICK HERE
Gist of NCERT Study Kit For UPSC Exams	English	CLICK HERE
यूपीएससी परीक्षा के लिए एनसीईआरटी अध्ययन सामग्री	हिन्दी	CLICK HERE

Downloaded From : http://sscportal.in COURTESY : SSC