Downloaded From : http://sscportal.in

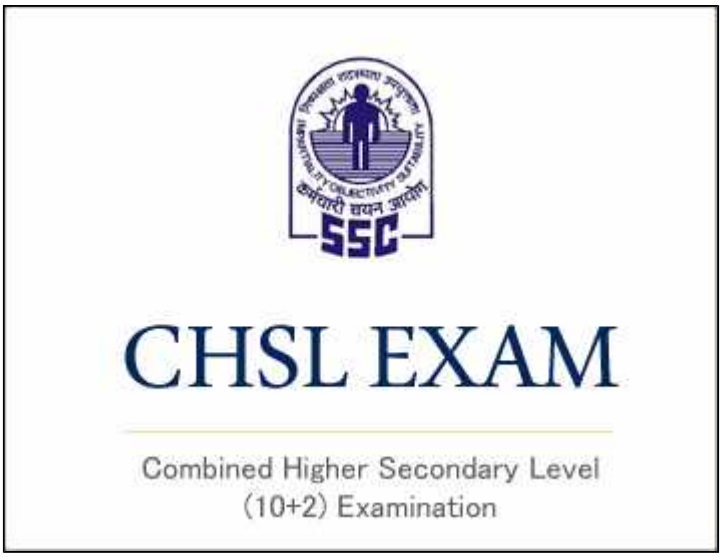

SSC CHSL (Tier - 1) Online Exam Paper - 2017 "held on 20 March 2018"

Morning Shift (Reasoning)

QID : 1 - In the following question, select the related word pair from the given alternatives.

Editor : Newspaper : : ? : ?

Options:

1) Farmer : Sell
2) Wall : Mason
3) Chef : Knife
4) Poet : Poem

Correct Answer: Poet : Poem

QID : 2 - In the following question, select the related number from the given alternatives.

52 : 57 : : 46 : ?

Options:

1) 53
2) 49
3) 55
4) 51

Downloaded From : http://sscportal.in COURTESY : SSC

Downloaded From : http://sscportal.in

Correct Answer: 51

QID : 3 - In the following question, select the related letter/letters from the given alternatives.

CEG : IKM : : FHJ : ?

Options:

1) LNP
2) KMO
3) LNO
4) KMN

Correct Answer: LNP

QID : 4 - In the following question, select the odd word pair from the given alternatives.

Options:

1) Sister – Female
2) Male – Father
3) Brother – Male
4) Grandmother – Female

Correct Answer: Male – Father

QID : 5 - In the following question, four number pairs are given. The number on left side of (–) is related to the number on the right side of (–) with some Logic/Rule/Relation. Three are similar on basis of same Logic/Rule/Relation. Select the odd one out from the given options.

Options:

1) 14 – 28
2) 16 – 32
3) 18 – 36
4) 12 – 34

Correct Answer: 12 – 34

QID : 6 - In the following question, select the odd letter/letters from the given alternatives.

Options:

1) PNLJ
2) USQO
3) MKIG
4) QNKH

Correct Answer: QNKH

Downloaded From : http://sscportal.in COURTESY : SSC

Downloaded From : http://sscportal.in

QID : 7 - Arrange the given words in the sequence in which they occur in the dictionary.

1. Vicinity
2. Victory
3. Vanity
4. Vapour
5. Variety

Options:

1) 34512
2) 12345
3) 54231
4) 42315

Correct Answer: 34512

QID : 8 - In the following question, select the missing number from the given series.

13, 16, 20, 23, 27, ?

Options:

1) 30
2) 29
3) 31
4) 33

Correct Answer: 30

QID : 9 - A series is given with one term missing. Select the correct alternative from the given ones that will complete the series.

BM, FQ, JU, ?, RC

Options:

1) MX
2) MZ
3) NY
4) OY

Correct Answer: NY

QID : 10 - Present age of Ashok is twice the present age of Kishan. After 7 years the Kishan's age will be 4 times of the Kartik's present age. If Kartik celebrated his 9th birthday 3 years ago, then what will be the present age (in years) of Ashok?

Options:

Downloaded From : http://sscportal.in COURTESY : SSC

Downloaded From : http://sscportal.in

1) 82
2) 78
3) 72
4) 84

Correct Answer: 82

QID : 11 - From the given alternatives, select the word which CANNOT be formed using the letters of the given word.

Disbursement

Options:

1) Burst
2) Sent
3) Barn
4) Reid

Correct Answer: Barn

QID : 12 - In a certain code language, “TURTLE” is written as “RRNRIA”. How is “LOYALS” written in that code language?

Options:

1) ULJOPY
2) JLUYIO
3) YOKLJV
4) VJLOIP

Correct Answer: JLUYIO

QID : 13 - In a certain code language, 'x' represents '+', '÷' represents 'x', '-' represents '÷' and '+' represents '-'. Find out the answer to the following question.

8 x 10 ÷ 20 - 5 + 14 = ?

Options:

1) 34
2) 27
3) 45
4) 9

Correct Answer: 34

QID : 14 - The following equation is incorrect. Which two signs should be interchanged to correct the equation?

Downloaded From : http://sscportal.in COURTESY : SSC

Downloaded From : http://sscportal.in

14 + 18 x 40 - 10 ÷ 20 = 66

Options:

1) + and x
2) + and ÷
3) - and +
4) ÷ and -

Correct Answer: ÷ and -

QID : 15 - If 7 6 = 84, 8 7 = 112 and 8 4 = 64, then find the value of 3 4 = ?

Options:

1) 24
2) 12
3) 4
4) 20

Correct Answer: 24

QID : 16 - Which of the following terms follows the trend of the given list?

CCABABAB, ACCBABAB, ABCCABAB, ABACCBAB, ABABCCAB, _____.

Options:

1) ABABABCC
2) CCABABAB
3) ABABACCB
4) ACCBABAB

Correct Answer: ABABACCB

QID : 17 - A leopard is chasing a prey. The leopard runs 2 km South, then turns West and runs 2.5 km, then turns North and runs 1.5 km, then it turns to its right and runs 2.5 km. Where is it now with respect to the starting position?

Options:

1) 3.5 km South
2) 0.5 km North
3) 0.5 km South
4) 3.5 km North

Correct Answer: 0.5 km South

QID : 18 - In the question two statements are given, followed by two conclusions, I and II. You have to consider the statements to be true even if it seems to be at variance from commonly known

Downloaded From : http://sscportal.in COURTESY : SSC

Downloaded From : http://sscportal.in

facts. You have to decide which of the given conclusions, if any, follows from the given statements.

Statement I: No medals are trophies
Statement II: No badges are medals

Conclusion I: All trophies are badges
Conclusion II: Some badges are trophies

Options:

1) Only conclusion I follows
2) Only conclusion II follows
3) Both conclusions I and II follow
4) Neither conclusion I nor conclusion II follows

Correct Answer: Neither conclusion I nor conclusion II follows

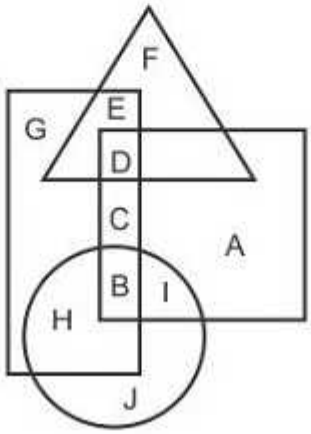

QID : 19 -

In the following figure, rectangle represents Actors, circle represents Curators, triangle represents Poets and square represents Fathers. Which set of letters represents Poets who are not Fathers?

निम्नलिखित आकृति में, आयत अभिनेता को प्रदर्शित करता है, वृत्त निरीक्षकों को प्रदर्शित करता है, त्रिभुज कवियों को प्रदर्शित करता है और वर्ग पिताओं को प्रदर्शित करता है। अक्षरों का कौन सा समूह उन कवियों को प्रदर्शित करता है जो पिता नहीं है?

Options:

1) BI
2 FE

Downloaded From : http://sscportal.in COURTESY : SSC

Downloaded From : http://sscportal.in

SSC CHSL (10+2) Printed Study Kit

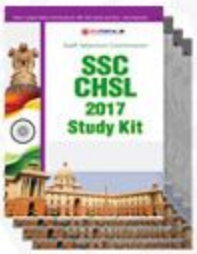

- 100% CHSL Exam Syllabus Covered
- 5 Books, 1000+ Pages
- 4500+ MCQs
- Solved Papers & Mock Tests (PDF Copy)
- 1 Year Current Affairs (PDF Copy)

50% OFF

~~₹ 4,000/-~~

₹ 1,999/-

FREE SHIPPING

for Exam Help Call Us at: +91 8800734161

SSCPORTAL.IN

What you will get:

- 100% CHSL Exam Syllabus Covered
- 5 Booklets
- More Than 1000+ Pages
- 4500+ MCQs
- Previous Solved Papers
- Current Affairs for Exam
- Guidance & Support from Our Experts

Price of the Kit:

~~Rs. 4,000~~

Rs. 1,999/-

(Limited time Offer)

Buy Online

VISA Maestro MasterCard RuPay

Net Banking

Order Online (100% Safe)

Click here for Other Payment Options (Cash/NEFT/etc)

FOR MORE DETAILS CLICK HERE

50% OFF

Downloaded From : http://sscportal.in COURTESY : SSC

Downloaded From : http://sscportal.in

3) HB
4) DC

Correct Answer: FE

QID : 20 - A series is given with one term missing. Select the correct alternative from the given ones that will complete the series.

VXK, QSF, LNA, GIV, ?

Options:

1) DFS
2) ACP
3) CER
4) BDQ

Correct Answer: BDQ

QID : 21 - In the following question, select the missing number from the given series.

15, 22, 31, 42, 55, ?

Options:

1) 60
2) 68
3) 70
4) 74

Correct Answer: 70

QID : 22 - In the following question, four groups of three numbers are given. In each group the second and third number are related to the first number by a Logic/Rule/Relation. Three are similar on basis of same Logic/Rule/Relation. Select the odd one out from the given alternatives.

Options:

1) (14, 42, 59)
2) (15, 45, 61)
3) (13, 39, 53)
4) (12, 36, 49)

Correct Answer: (14, 42, 59)

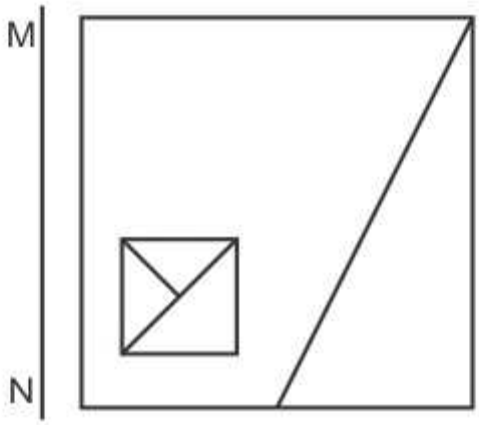

QID : 23 -

Downloaded From : http://sscportal.in COURTESY : SSC

Downloaded From : http://sscportal.in

If a mirror is placed on the line MN, then which of the answer figures is the right image of the given figure?

यदि एक दर्पण को MN रेखा पर रखा जाए तो दी गयी उत्तर आकृतियों में से कौन-सी आकृति प्रश्न आकृति का सही प्रतिबिम्ब होगी?

Options:

1)

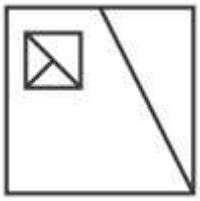

2)

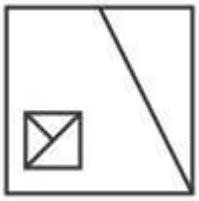

3)

Downloaded From : http://sscportal.in COURTESY : SSC

Downloaded From : http://sscportal.in

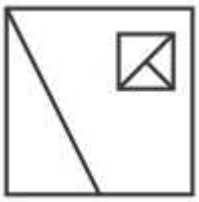

4)

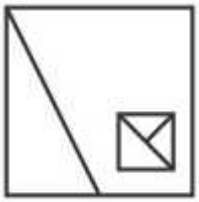

Correct Answer:

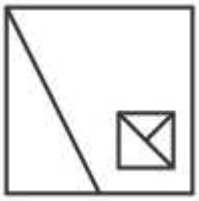

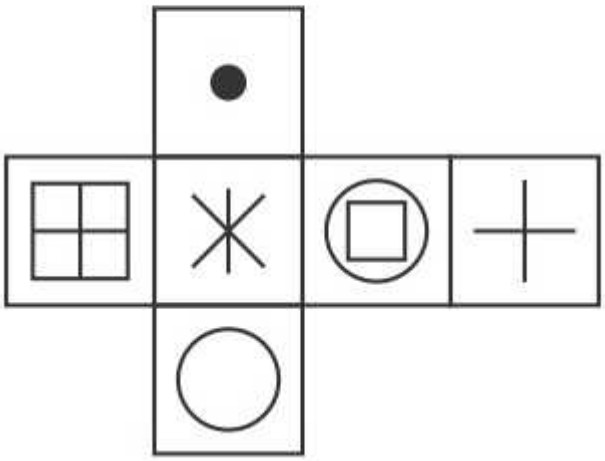

QID : 24 -

Which of the following cube in the answer figure cannot be made based on the unfolded cube in the question figure?

निम्नलिखित उत्तर आकृति में से कौन सा घन दिए गए प्रश्न आकृति में से खुले घन से बनाया नहीं जा सकता?

Downloaded From : http://sscportal.in COURTESY : SSC

Downloaded From : http://sscportal.in

Options:

1)

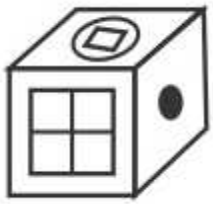

2)

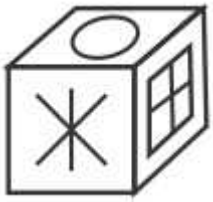

3)

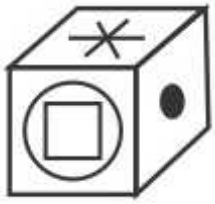

4)

Correct Answer:

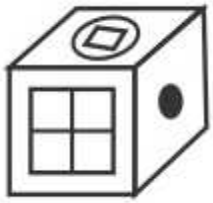

QID : 25 -

Options:

1) 41,67,20,88
2) 99,77,86,41

Downloaded From : http://sscportal.in COURTESY : SSC

Downloaded From : http://sscportal.in

3) 44,65,40,98
4) 23,95,14,89

Correct Answer: 99,77,86,41

Downloaded From : http://sscportal.in COURTESY : SSC

Downloaded From : http://sscportal.in

CGL EXAM

Combined Graduate Level Examination

SSC EXAMS
PRINTED STUDY NOTES

Study Material for SSC CGL (Tier-1) Examination	English	CLICK HERE
Study Kit for SSC CGL (Tier-2) Exam	English	CLICK HERE
Study Kit for SSC CHSL (10+2) Examination	English	CLICK HERE
Study Kit for SSC Stenographers (Grade 'C' & 'D')	English	CLICK HERE
Study Kit for Multitasking (Non-Technical) - MTS	English	CLICK HERE
Study Kit for SSC Constables (GD) Exam	English	CLICK HERE
Study Kit For SSC Sub-Inspectors in Delhi Police, CAPFs, CISF	English	CLICK HERE
Study Kit for SSC Junior Engineer Exam (Paper-1)	English	CLICK HERE
IAS EXAMS STUDY MATERIALS		
Study Kit for IAS (Pre) GENERAL STUDIES Paper-1 (GS)	English	CLICK HERE
Study Kit for IAS (Pre) CSAT Paper-2(Aptitude)	English	CLICK HERE
सामान्य अध्ययन (GS) प्रारंभिक परीक्षा (Pre) पेपर-1	हिन्दी	CLICK HERE
आई. ए. एस. (सी-सैट) प्रारंभिक परीक्षा पेपर -2	हिन्दी	CLICK HERE
Gist of NCERT Study Kit For UPSC Exams	English	CLICK HERE
यूपीएससी परीक्षा के लिए एनसीईआरटी अध्ययन सामग्री	हिन्दी	CLICK HERE

Downloaded From : http://sscportal.in COURTESY : SSC