DOWNLOAD FROM: https://sscportal.in

CHSL EXAM

Combined Higher Secondary Level
(10+2) Examination

SSC CHSL (Tier - 1) Online Exam Paper - 2018 "held on 05 July 2019"

Evening Shift (Reasoning)

Q1.

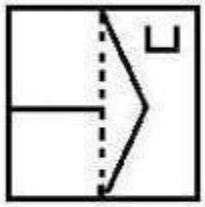

A figure of transparent sheet with a pattern is given below. Select the option that shows how the pattern would appear when the transparent sheet is folded at the dotted line.

DOWNLOAD FROM: https://sscportal.in COURTESY : SSC

DOWNLOAD FROM: https://sscportal.in

Options:

a. 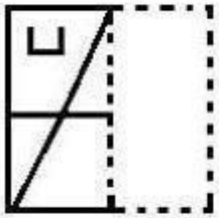 b. 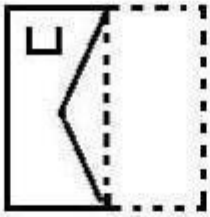 c. 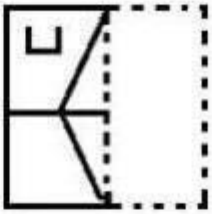 d. 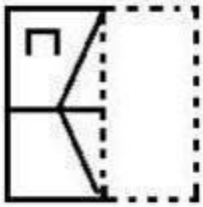

Correct answer : 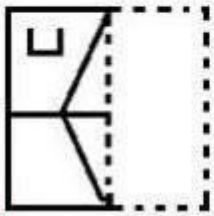

Q2.

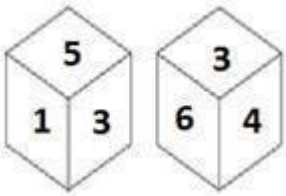

Two different positions of the same dice are shown below, the six faces of which are numbered 1 to 6. Find the number opposite to the face having 3.

Options:

1. 2
2. 4
3. 1
4. 6

Correct answer : 2

DOWNLOAD FROM: https://sscportal.in COURTESY : SSC

DOWNLOAD FROM: https://sscportal.in

Q3. In a code language, PROMOTE is written as QTROGVQ. How will LICENSE be written as in that language?

Options:

1. EKNGGUP
2. EKMHHUP
3. EKNGPUG
4. NKEGGUP

Correct answer : EKNGGUP

Q4. Select the word-pair in which the two words are related in the same way as are the two words in the following word-pair.
Architect : House map

Options:

1. Lawyer : Court
2. Carpenter : Furniture
3. Doctor : Hospital
4. Teacher : Writer

Correct answer : Carpenter : Furniture

Q5.

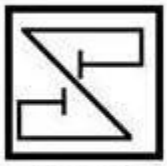

Figure-X

Select the option in which Figure- X is embedded. (Rotation is not allowed)

DOWNLOAD FROM: https://sscportal.in COURTESY : SSC

DOWNLOAD FROM: https://sscportal.in

Options:

a. 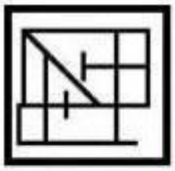 b. 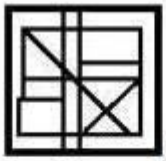 c. 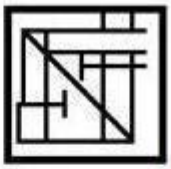 d. 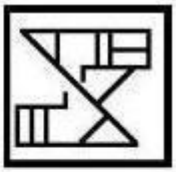

Correct answer: 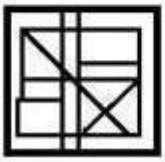

Q6.

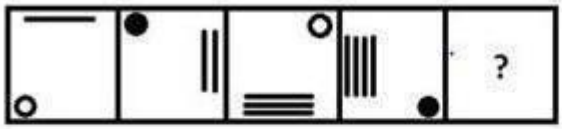

Select the figure that will come next in the following figure series.

Options:

a. 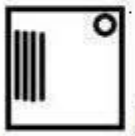 b. 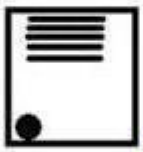 c. 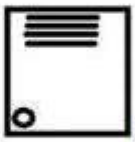 d. 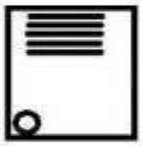

Correct answer: 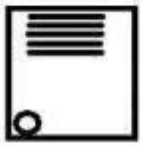

DOWNLOAD FROM: https://sscportal.in COURTESY : SSC

DOWNLOAD FROM: https://sscportal.in

Q7. 'Disease' is related to 'Diabetes' in the same way as 'Vehicle' is related to '_____'.

Options:

1. Driver
2. Chassis
3. Fuel
4. Car

Correct answer : Car

Q8. Select the Venn diagram that best illustrated the relationship between the following classes.
Metal, Iron, Mercury

Options:

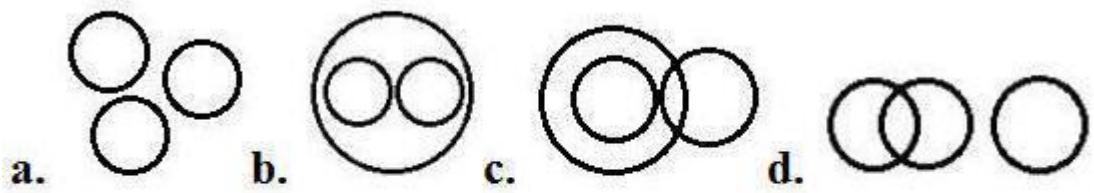

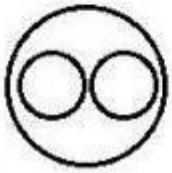

Correct answer:

Q9. Select the set in which the numbers are related in the same way as are the numbers of the following set.
(88, 56, 72)

Options:

1. (34, 28, 21)
2. (62, 48, 52)
3. (66, 48, 57)
4. (18, 24, 28)

Correct answer : (66, 48, 57)

DOWNLOAD FROM: https://sscportal.in COURTESY : SSC

DOWNLOAD FROM: https://sscportal.in

SSC CHSL (10+2) Printed Study Kit

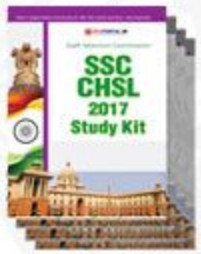

- 100% CHSL Exam Syllabus Covered
- 5 Books, 1000+ Pages
- 4500+ MCQs
- Solved Papers & Mock Tests (PDF Copy)
- 1 Year Current Affairs (PDF Copy)

50% OFF

~~₹ 4,000/-~~

₹ 1,999/-

FREE SHIPPING

for Exam Help Call Us at: +91 8800734161

SSCPORTAL.IN

What you will get:

- 100% CHSL Exam Syllabus Covered
- 5 Booklets
- More Than 1000+ Pages
- 4500+ MCQs
- Previous Solved Papers
- Current Affairs for Exam
- Guidance & Support from Our Experts

Price of the Kit:

~~Rs. 4,000~~

Rs. 1,999/-

(Limited time Offer)

Buy Online

VISA Maestro MasterCard RuPay

Net Banking

Order Online (100% Safe)

Click here for Other Payment Options (Cash/NEFT/etc)

FOR MORE DETAILS CLICK HERE

50% OFF

DOWNLOAD FROM: https://sscportal.in COURTESY : SSC

DOWNLOAD FROM: https://sscportal.in

Q10. Which two signs should be interchanged in the following equation to make it correct?
211 × 14 + 627 ÷ 33 – 17 = 520

Options:

1. × and –
2. + and –
3. + and ÷
4. ÷ and ×

Correct answer : × and –

Q11.

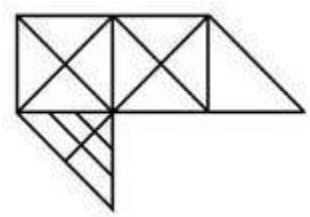

How many triangles are present in the given figure?

Options:

1. 31
2. 30
3. 32
4. 29

Correct answer : 30

Q12. Select the correct mirror image of the given figure when the mirror is placed to the right of the figure.

DOWNLOAD FROM: https://sscportal.in COURTESY : SSC

DOWNLOAD FROM: https://sscportal.in

Options:

4 R F 8 9 3 Z f k 2

a. 2 k f Z 3 9 8 F R 4

b. 2 k f Z 3 6 8 F R 4

c. 2 k f Z 3 9 8 F R 4

d. 2 k f Z 3 9 8 F R 4

Correct answer : 2 k f Z 3 9 8 F R 4

Q13. Three of the following four words are alike in a certain way and one is different. Pick the odd word out.

Options:

1. Circle
2. Rectangle
3. Triangle
4. Diagram

Correct answer : Diagram

Q14. Select the number-pair in which the two numbers are related in the same way as are the two numbers of the following number-pair.
2 : 8

Options:

1. 8 : 502
2. 11 : 1321
3. 7 : 343
4. 9 : 629

DOWNLOAD FROM: https://sscportal.in COURTESY : SSC

DOWNLOAD FROM: https://sscportal.in

Correct answer : 7 : 343

Q15. Two statements are given, followed by three conclusions numbered I, II and III. Assuming the statements to be true, even if they seem to be at variance with commonly known facts, decide which of the conclusions logically follow(s) from the statements.

Statements:
All ice creams are juices.
No juice is chocolate.

Conclusions:
I. Some chocolates are ice-creams.
II. Some juices are ice-creams.
III. No ice-cream is chocolate.

Options:

1. Only conclusions II and III follow.
2. Only conclusions I and III follow.
3. Only conclusions I and II follow.
4. Either conclusion I or III follows.

Correct answer : Only conclusions II and III follow.

Q16. Which number will replace the question mark (?) in the following series?
28, 32, 41, 57, 82, ?

Options:

1. 118
2. 120
3. 122
4. 116

Correct answer : 118

Q17. Arrange the following activities in a logical and meaningful order.

DOWNLOAD FROM: https://sscportal.in COURTESY : SSC

DOWNLOAD FROM: https://sscportal.in

1. Television audio defect
2. Restart enjoying
3. Contact mechanic
4. Television repair done
5. Switch on television

Options:

1. 4, 5, 1, 3, 2
2. 5, 1, 4, 2, 3
3. 5, 1, 3, 4, 2
4. 3, 5, 1, 2, 4

Correct answer : 5, 1, 3, 4, 2

Q18. Three of the following four letter-clusters are alike in a certain way and one is different. Pick the odd one out.

Options:

1. AFIM
2. IMQU
3. SWAE
4. UYCG

Correct answer : AFIM

Q19. A + B means 'A is son of B'
A – B means 'A is husband of B'
A × B means 'A is sister of B'
A ÷ B means 'A is daughter of B'

If F × R × S ÷ G – P ÷ X, then how is X related to R?

Options:

1. Father or mother
2. Grandson or granddaughter
3. Maternal grandfather or maternal grandmother
4. Paternal grandfather or paternal grandmother

Correct answer : Maternal grandfather or maternal grandmother

DOWNLOAD FROM: https://sscportal.in COURTESY : SSC

DOWNLOAD FROM: https://sscportal.in

SSC CHSL(10+2) परीक्षा अध्ययन सामग्री

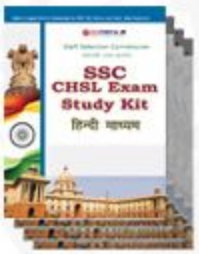

- 100% CHSL Exam Syllabus Covered
- 5 Books, 900+ Pages
- 2500+ MCQs
- 1 Year Current Affairs (PDF Copy)
- Support & Guidance

50% OFF

~~₹ 4,000/-~~

₹ 1,999/-

FREE SHIPPING

for Exam Help Call Us at: +91 8800734161

SSCPORTAL.IN

आप क्या प्राप्त करेंगे?

- माध्यमः हिन्दी
- 100 प्रतिशत पाठयक्रम
- 900 से अधिक पृष्ठ
- 2500 से अधिक वस्तुनिष्ठ प्रश्न
- कुल 5 पुस्तिकायें
- अध्यायवार M.C.Q
- गणित एवं तार्किक क्षमता को हल करने की सरल विधि
- 5 अभ्यास प्रश्न पत्र (PDF Copy)
- हमारे विशेषज्ञों द्वारा मार्गदर्शन और सहायता

Price of the Kit:

~~Rs. 4,200~~

Rs. 1,999/-

(Limited time Offer)

Buy Online

VISA Maestro MasterCard RuPay

Net Banking

Order Online (100% Safe)

Click here for Other Payment Options (Cash/NEFT/etc)

FOR MORE DETAILS CLICK HERE

50% OFF

DOWNLOAD FROM: https://sscportal.in COURTESY : SSC

DOWNLOAD FROM: https://sscportal.in

Q20. Select the combination of letters that when sequentially placed in the gaps of the given letter series will complete the series.
x q _ _ m c c _ _ q p f m _ _ b x _ _ f m c _ b

Options:

1. sfbcccqpc
2. pfbxcxqpc
3. pfbxccqpc
4. qfbxccqpc

Correct answer : pfbxccqpc

Q21. Select the option that is related to the third letter-cluster in the same way as the second letter-cluster is related to the first letter-cluster.
GSDL : JPGI : : UCWF : ?

Options:

1. XZZC
2. YZZD
3. WZZB
4. XYYC

Correct answer : XZZC

Q22. Select the set in which the numbers are related in the same way as are the numbers of the following set.
(4, 9, 16)

Options:

1. (16, 36, 49)
2. (25, 36, 64)
3. (49, 64, 81)
4. (36, 81, 100)

Correct answer : (49, 64, 81)

DOWNLOAD FROM: https://sscportal.in COURTESY : SSC

DOWNLOAD FROM: https://sscportal.in

Q23. Three of the following four numbers are alike in a certain way and one is different. Pick the number that is different from the rest.

Options:

1. 129
2. 127
3. 118
4. 130

Correct answer :127

Q24. If LUCRATIVE is coded as 333912945, then how will AMSTERDAM be coded as?

Options:

1. 141248414
2. 131458311
3. 149248414
4. 141259414

Correct answer : 141259414

Q25. Three persons A, B and C have different amounts of rupees with them. If A takes ₹ 12 from C, A will have equal amount as B has. A and B together have total ₹ 102. How many rupees does A have?

Options:

1. 57
2. 55
3. 45
4. 50

Correct answer : 45

DOWNLOAD FROM: https://sscportal.in COURTESY : SSC

DOWNLOAD FROM: https://sscportal.in

CGL EXAM

Combined Graduate Level Examination

SSC EXAMS
PRINTED STUDY NOTES

Study Material for SSC CGL (Tier-1) Examination	English	CLICK HERE
Study Kit for SSC CGL (Tier-2) Exam	English	CLICK HERE
Study Kit for SSC CHSL (10+2) Examination	English	CLICK HERE
Study Kit for SSC Stenographers (Grade 'C' & 'D')	English	CLICK HERE
Study Kit for Multitasking (Non-Technical) - MTS	English	CLICK HERE
Study Kit for SSC Constables (GD) Exam	English	CLICK HERE
Study Kit For SSC Sub-Inspectors in Delhi Police, CAPFs, CISF	English	CLICK HERE
Study Kit for SSC Junior Engineer Exam (Paper-1)	English	CLICK HERE
IAS EXAMS STUDY MATERIALS		
Study Kit for IAS (Pre) GENERAL STUDIES Paper-1 (GS)	English	CLICK HERE
Study Kit for IAS (Pre) CSAT Paper-2(Aptitude)	English	CLICK HERE
सामान्य अध्ययन (GS) प्रारंभिक परीक्षा (Pre) पेपर-1	हिन्दी	CLICK HERE
आई. ए. एस. (सी-सैट) प्रारंभिक परीक्षा पेपर -2	हिन्दी	CLICK HERE
Gist of NCERT Study Kit For UPSC Exams	English	CLICK HERE
यूपीएससी परीक्षा के लिए एनसीईआरटी अध्ययन सामग्री	हिन्दी	CLICK HERE

DOWNLOAD FROM: https://sscportal.in COURTESY : SSC